How Many Grams?

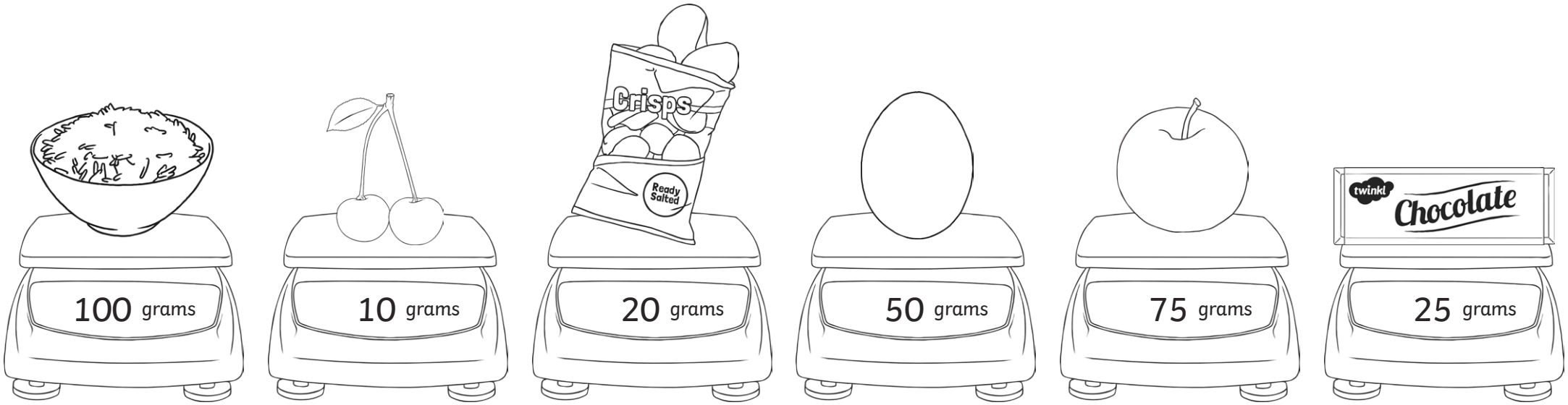

I can measure weight using standard units.

_____ g _____ g _____ g _____ g _____ g _____ g

How Many Grams?

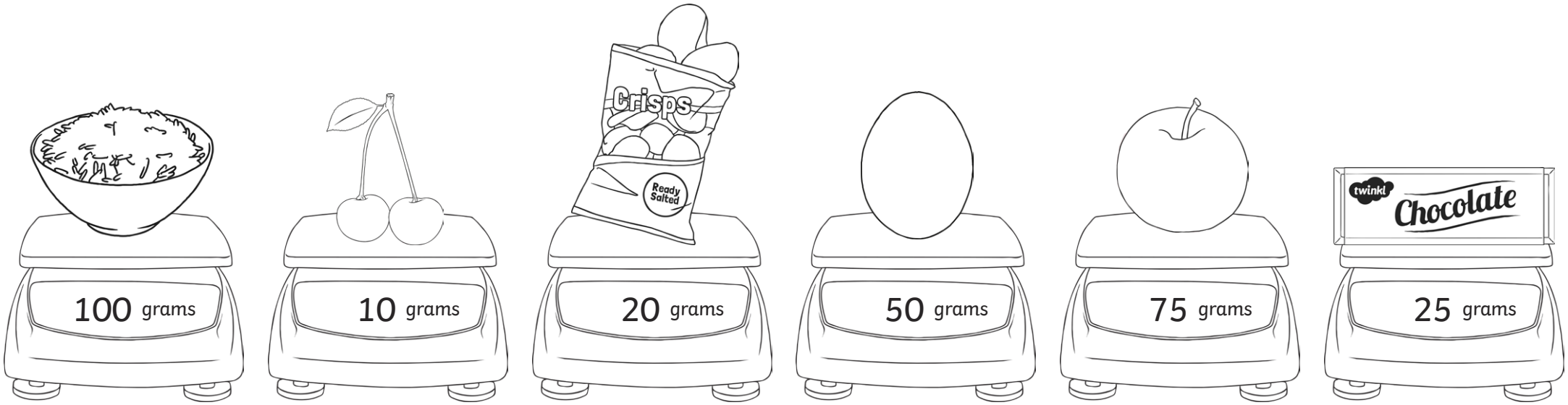

I can measure weight using standard units.

100 g **10** g **20** g **50** g **75** g **25** g