Pocket Money!

Using only the coins shown, what is the fewest number of each coin you need to make the total amount?

1.

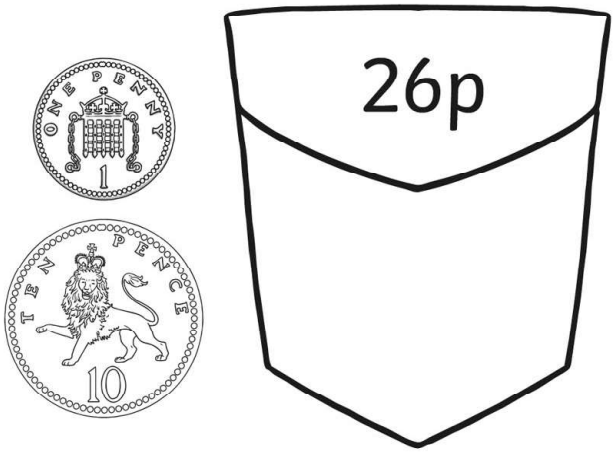

2.

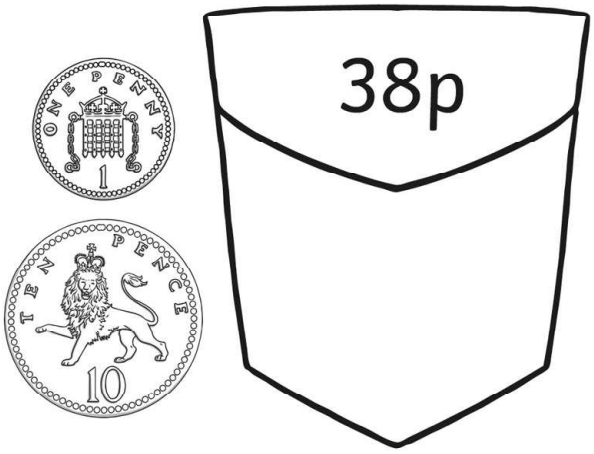

3.

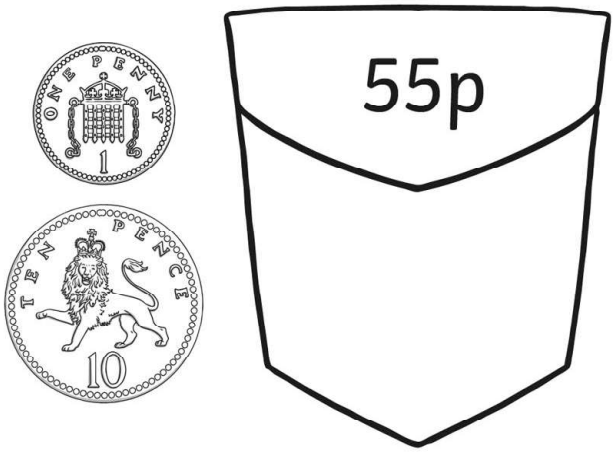

4.

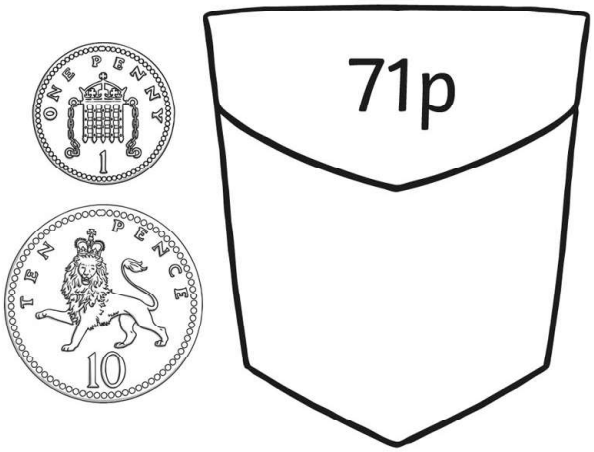

5.

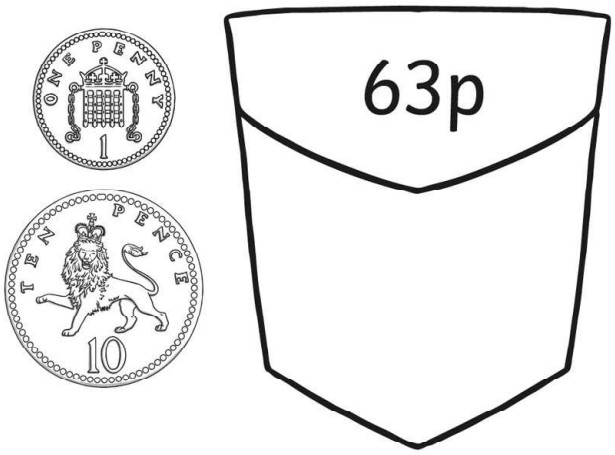

6.

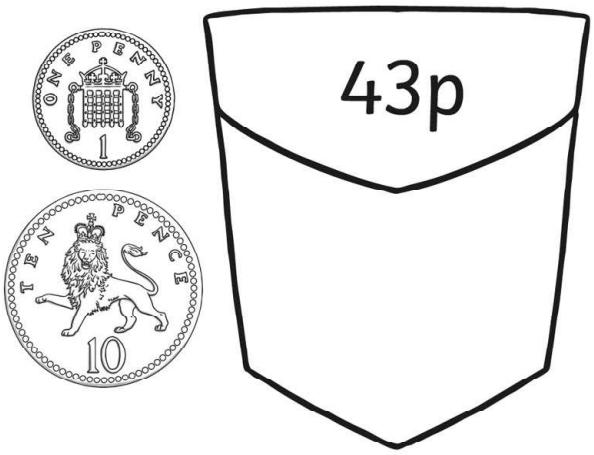

Pocket Money!

Using only the coins shown, what is the fewest number of each coin you need to make the total amount?

1.

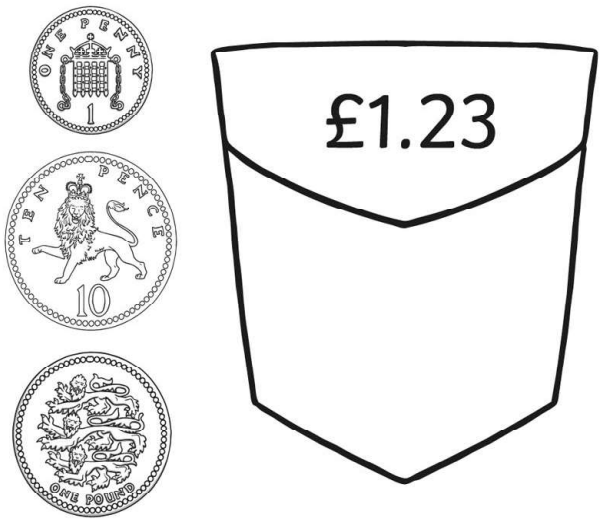

2.

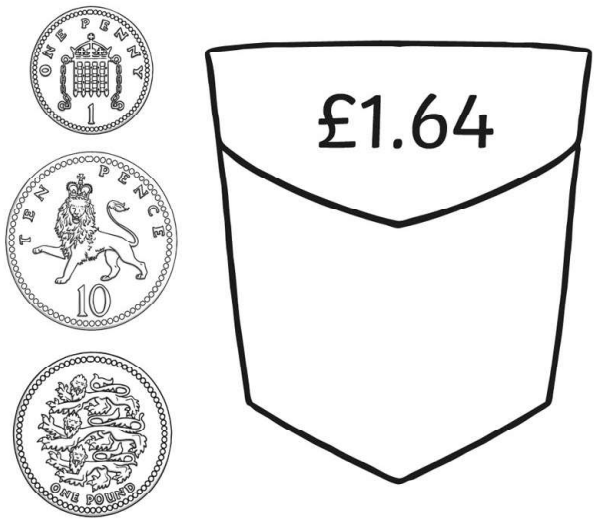

3.

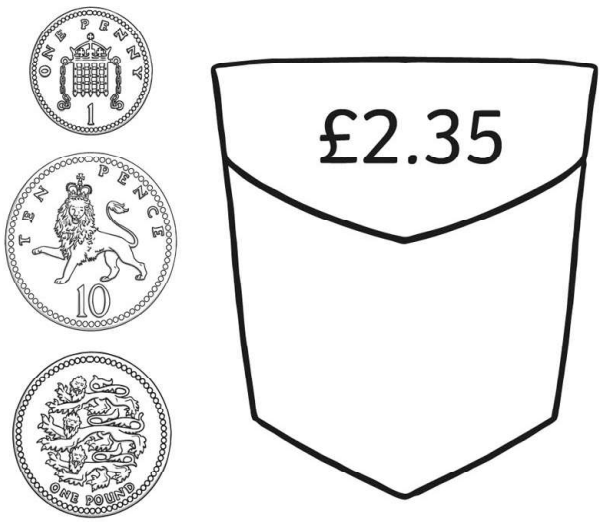

4.

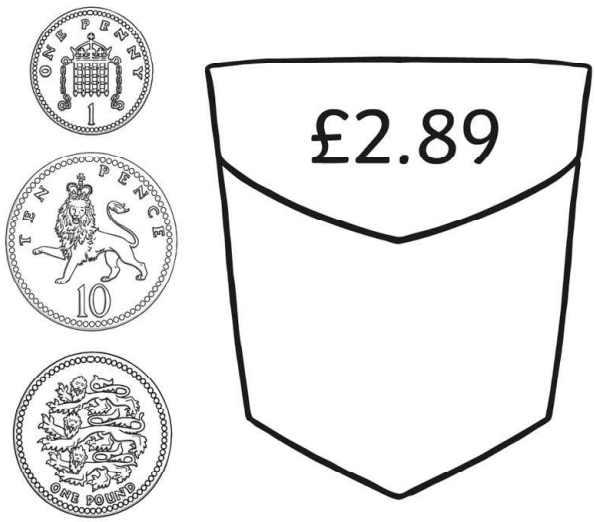

5.

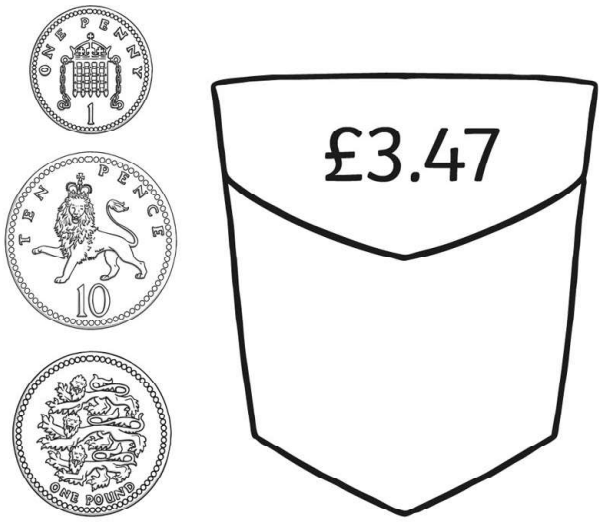

6.

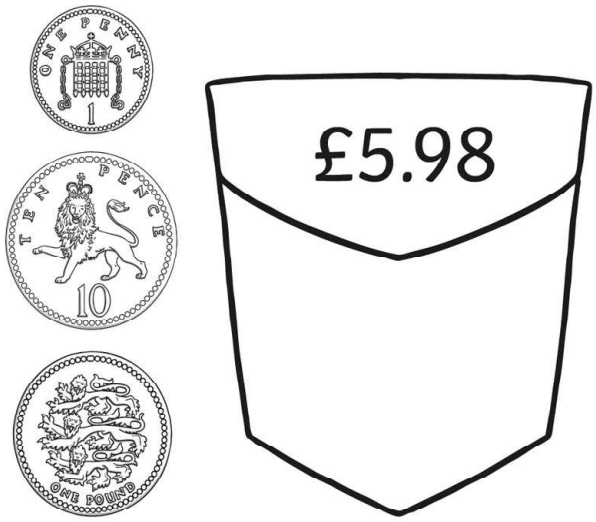

Pocket Money!

Using only the coins shown, what is the fewest number of each coin you need to make the total amount?

1.

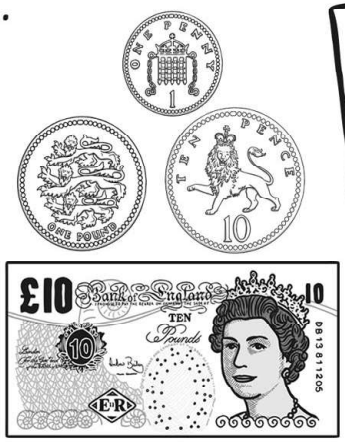

£10.57

2.

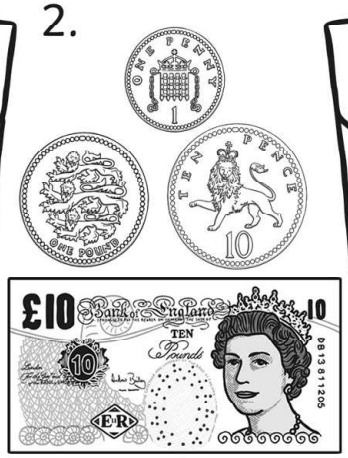

£12.46

3.

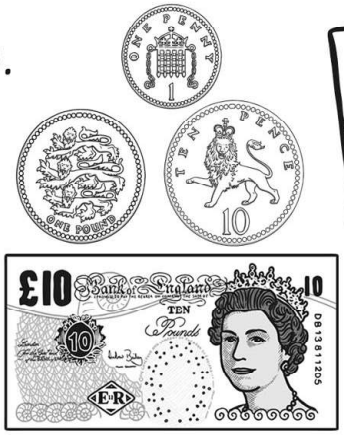

£23.01

4.

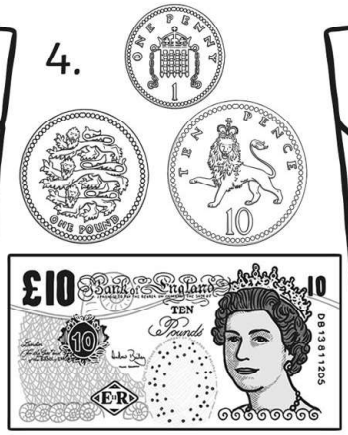

£27.99

5.

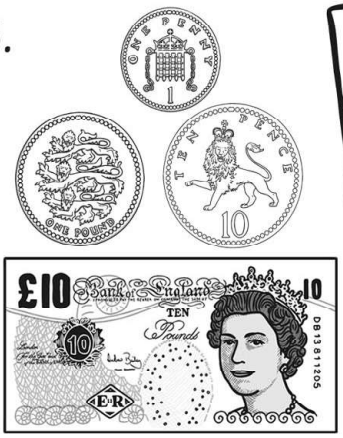

£30.30

6.

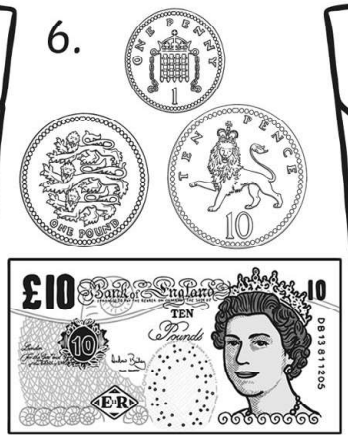

£105.82