Corbettmaths
primary

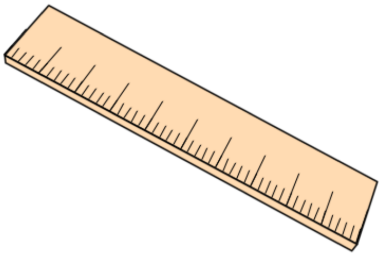

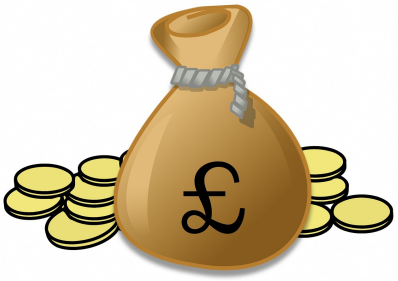

Bar Charts

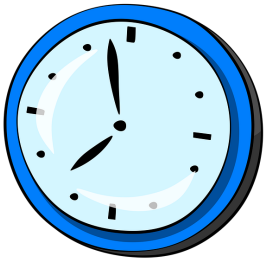

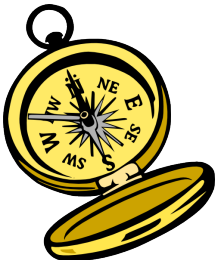

Tips

- Read each question carefully
- Attempt every question.
- Check your answers seem right.
- Always show your workings

Recap

Remember

- There are daily questions found at
  www.corbettmathsprimary.com/5-a-day/

© Corbettmaths 2018

1.

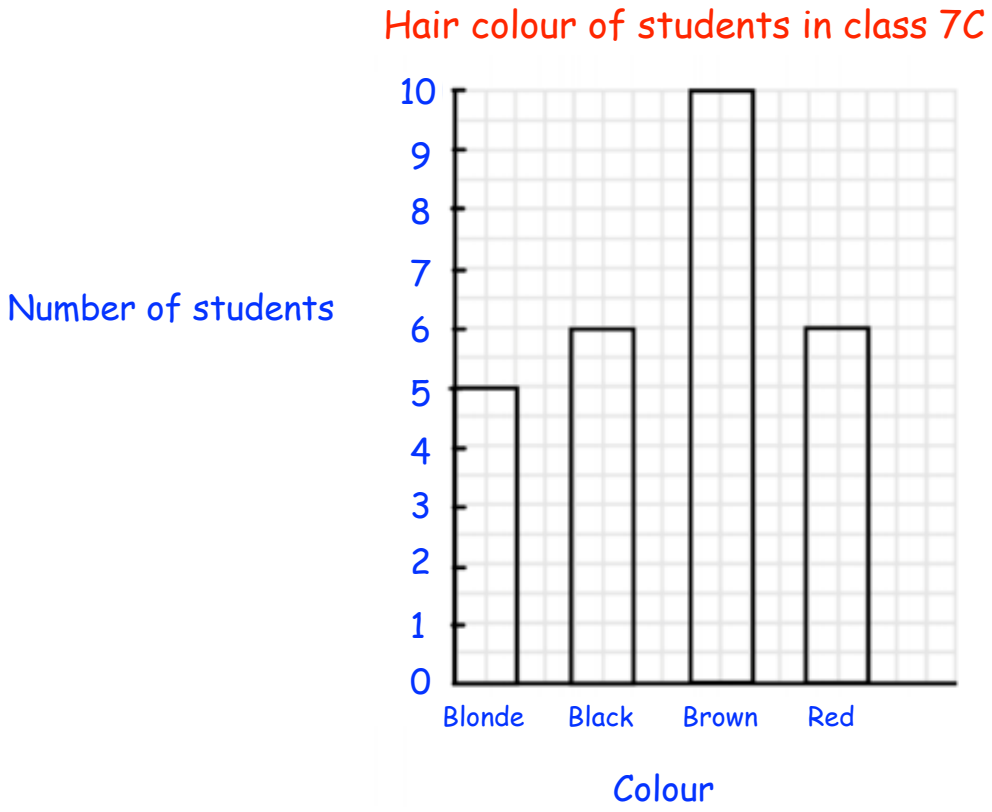

Chloe asks all the students in class 7C what colour hair they have.

This graph shows the results

How many students have blonde hair?

Altogether, how many students are there in class 7C?

© Corbettmaths 2018

2.

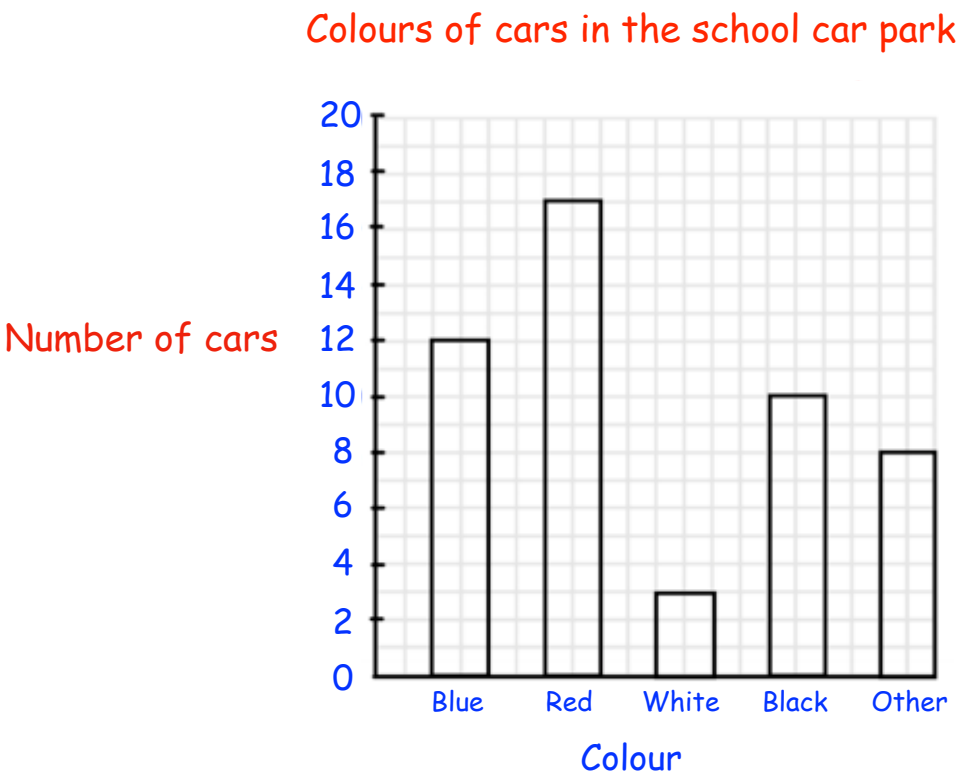

Denzil records all the colours of the cars in his school's car park.

Here are the results.

What is the most common colour of car?

How many more **blue cars** than **white cars** are there?

© Corbettmaths 2018

3.

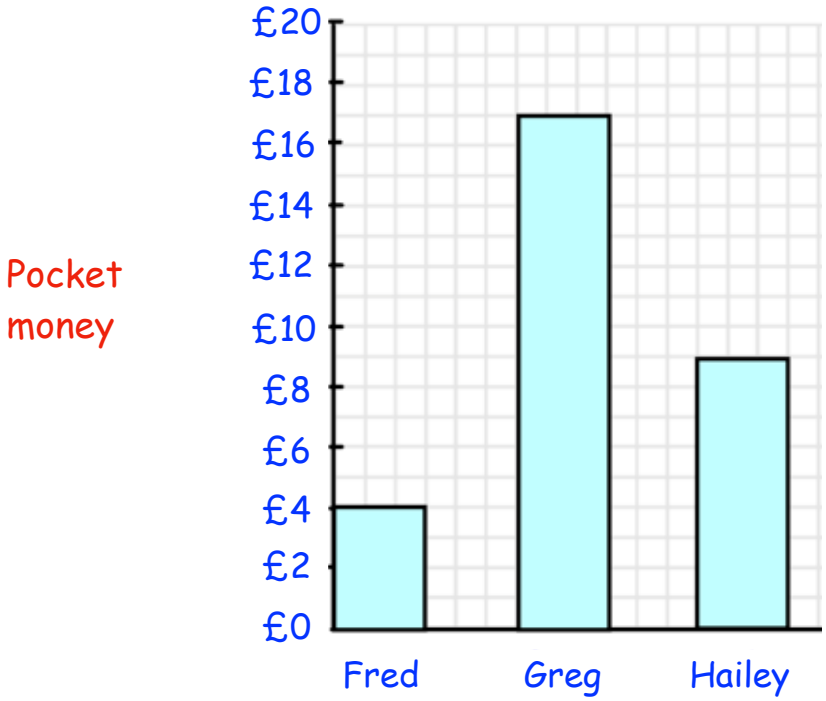

The graph shows how much pocket money three friends are given.

How much pocket money does Hailey get?

£

How much more pocket money does Greg get than Fred?

£

© Corbettmaths 2018

4.

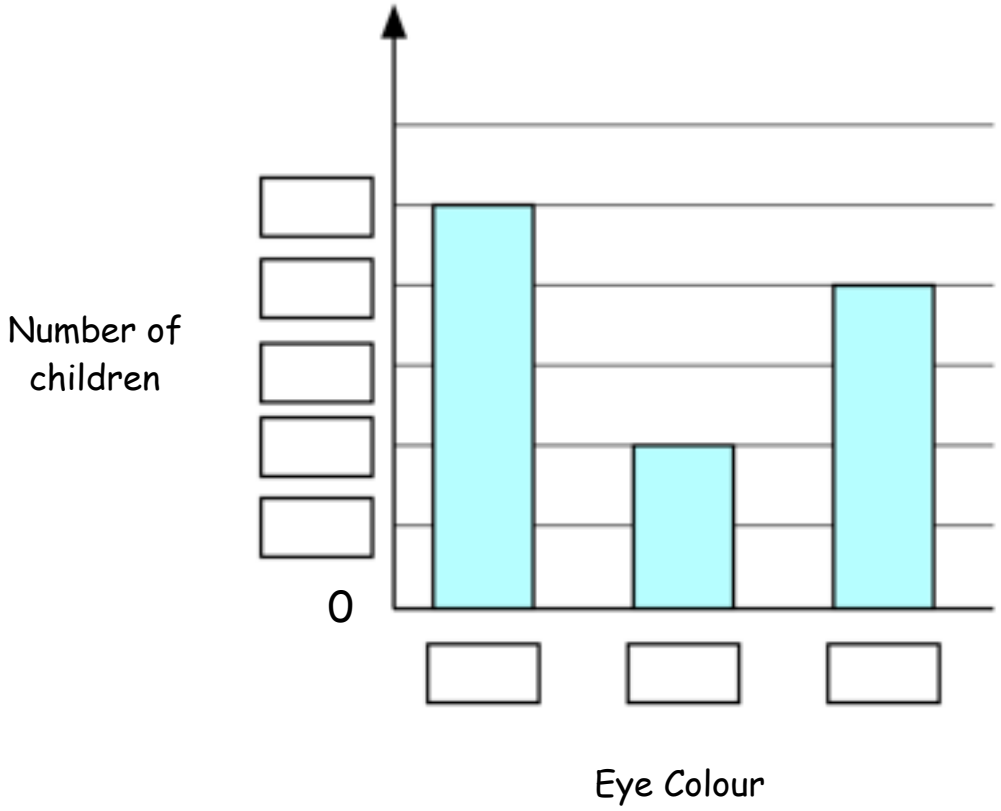

Sarah collected information about her friends' eye colour.

Here are her results.

Eye Colour	Number of Children
Brown	8
Blue	10
Green	4

Fill in **all** the missing labels

© Corbettmaths 2018

5.

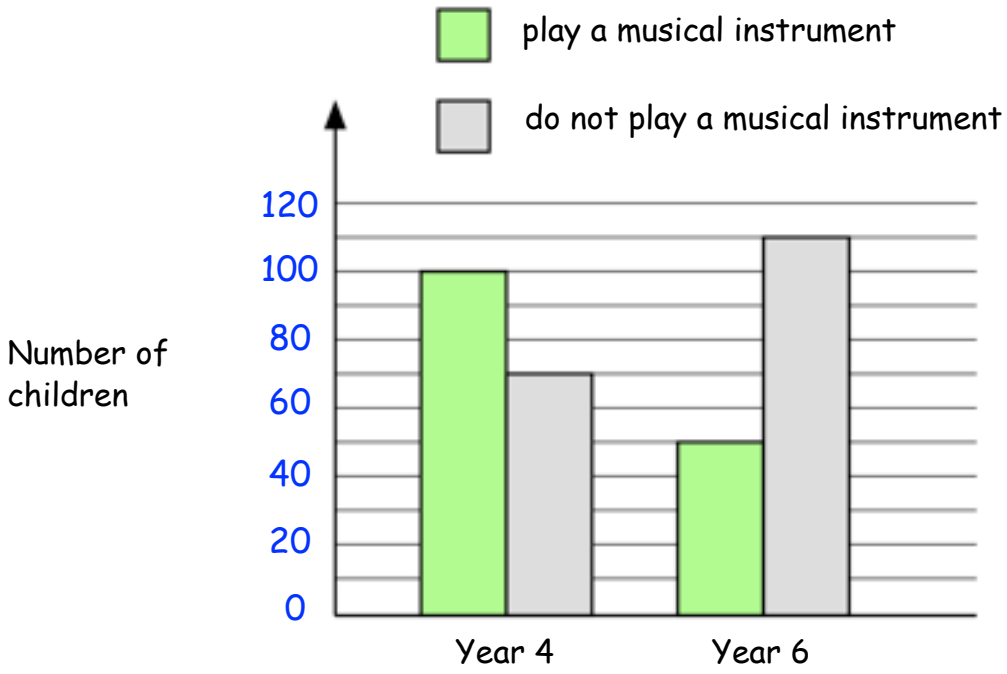

Duncan asks the children in Year 4 and Year 6 if they play a musical instrument.

This graph shows the results

Altogether, how many children **play** a musical instrument

How many **more** children are there in Year 4 than Year 6?

© Corbettmaths 2018

6.

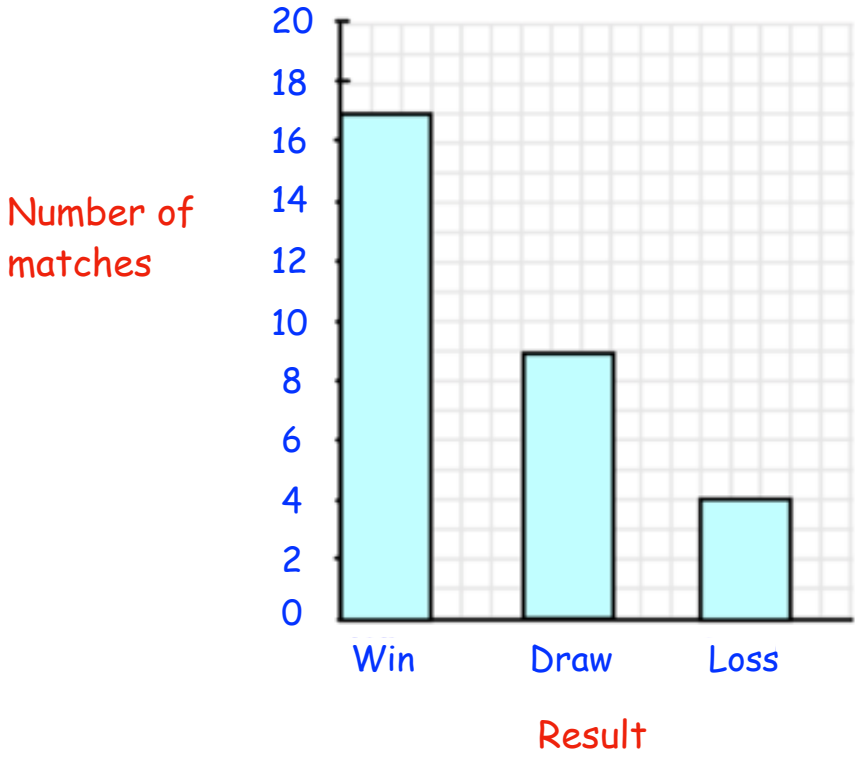

The graph shows a football team's results

A win is worth 3 points.
A draw is worth 1 point.
A loss is worth 0 points.

How many points does the team score in total?

© Corbettmaths 2018

7.

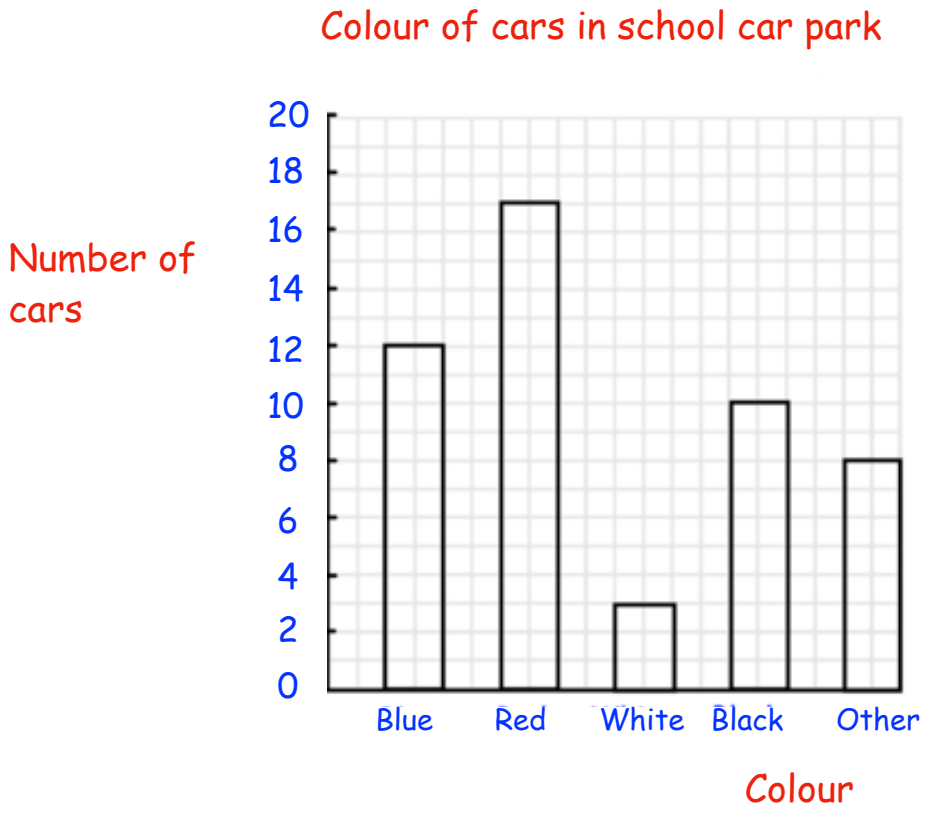

Bethany writes down the colours of cars in her school car park

Jack says there are 10 green cars in the school car park.

Is Jack correct?
Explain why.

Yes / No

.....

.....

© Corbettmaths 2018

8.

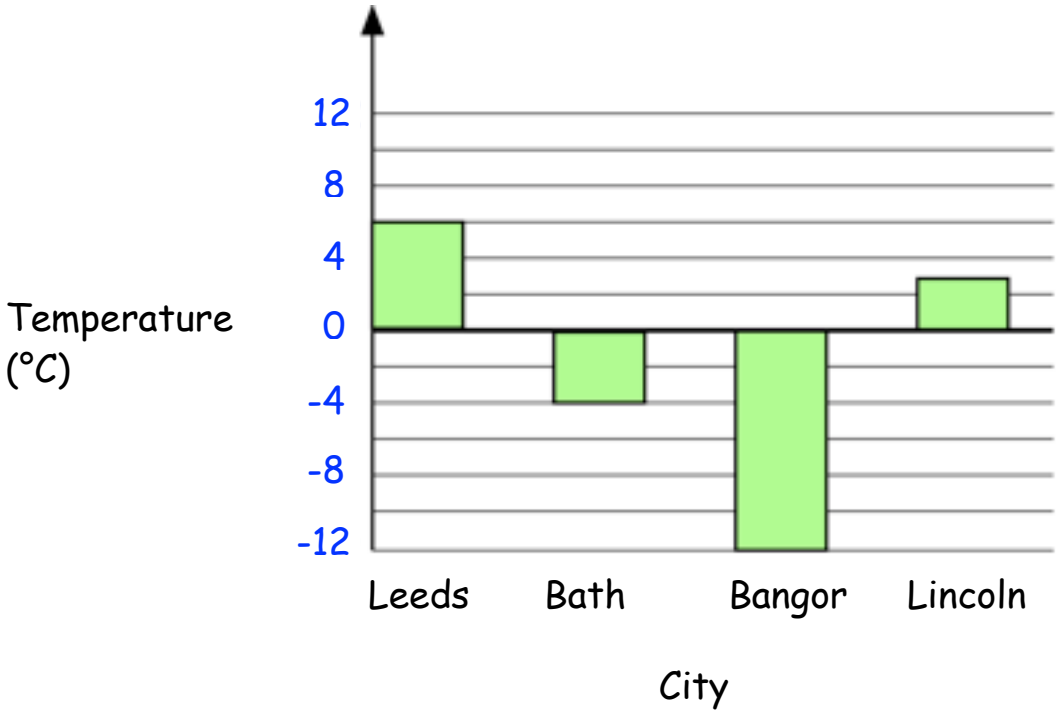

This graph shows the temperature in four cities on one day in March.

What is the temperature in Leeds?

°C

How much warmer is the temperature in Bath than Bangor?

°C

© Corbettmaths 2018

9.

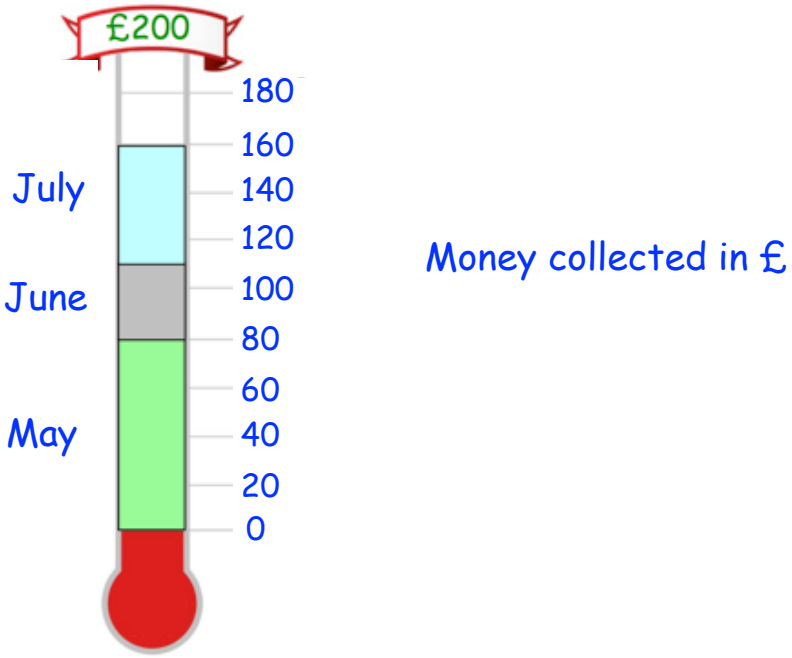

A youth club plans to collect £200 between the start of May and the end of August.

How much money does the youth club need to collect in August to reach their £200 target?

£

How much more money was collected in May than June?

£

© Corbettmaths 2018

10.

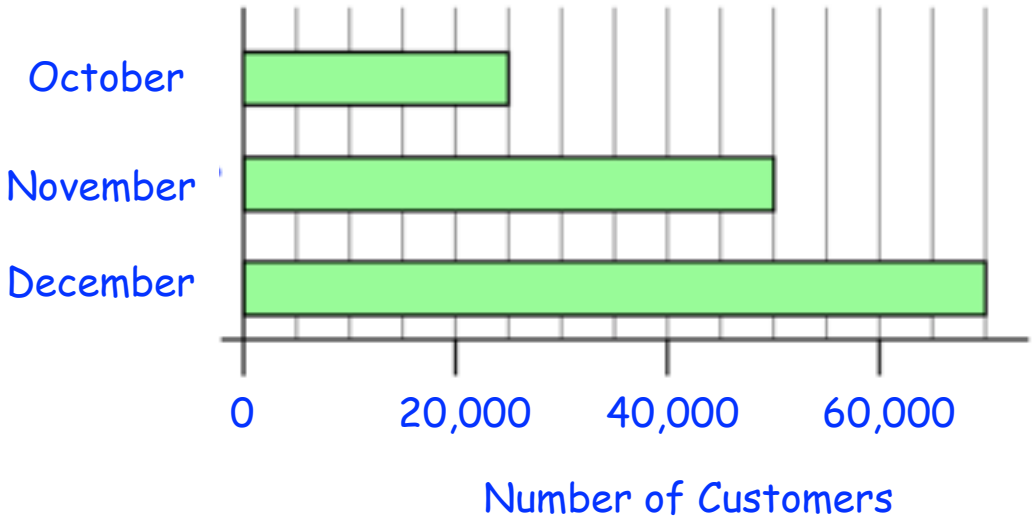

This chart shows the number of customers that a shop had in 3 months.

How many customers did the shop have in total during the 3 months?

Josie says
"In November there are twice as many customers than in October."

Is Josie correct?
Explain why.

Yes / No

© Corbettmaths 2018

11.

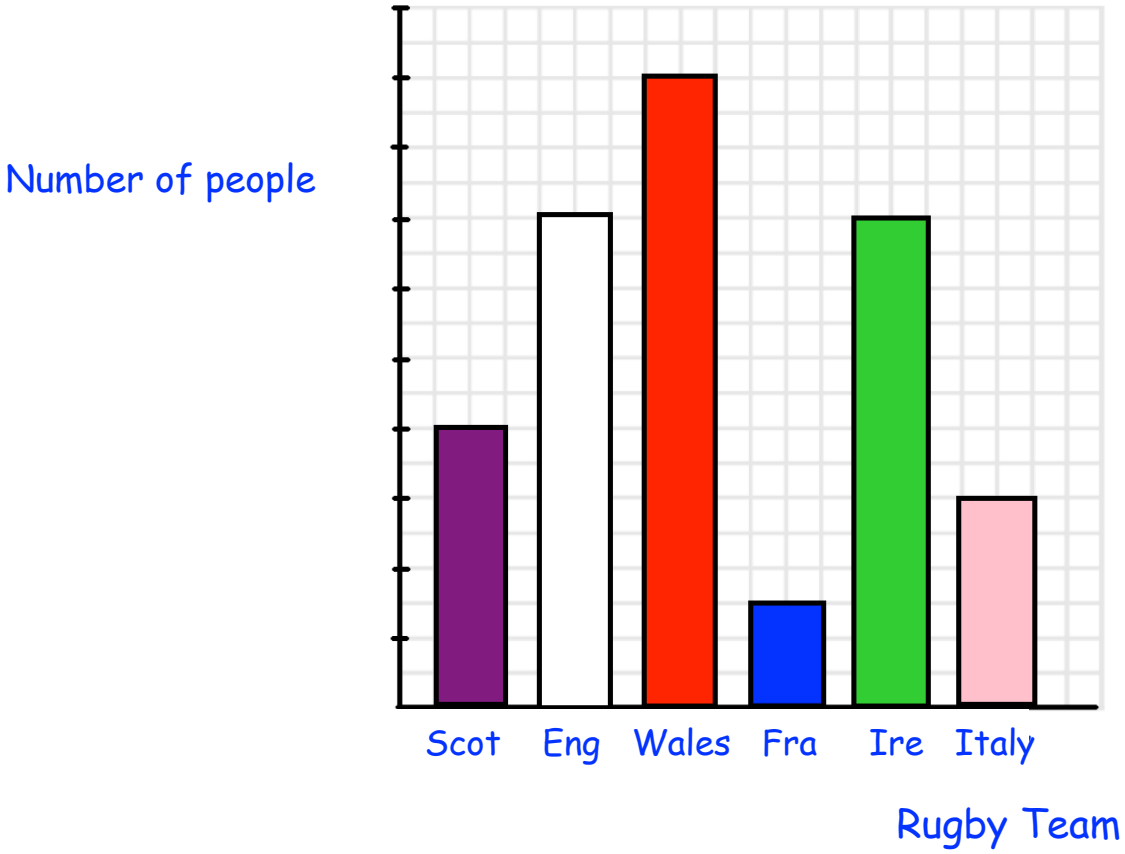

Jonathan asked his friends which country they support in rugby.
He has shown the results in a bar chart.

Jonathan has drawn the bar chart accurately, but he has forgotten to label the number of people.

Find the missing numbers

Rugby Team	Number of people
Scotland	
England	
Wales	
France	9
Ireland	
Italy	

© Corbettmaths 2018