# Monsters Number Recognition

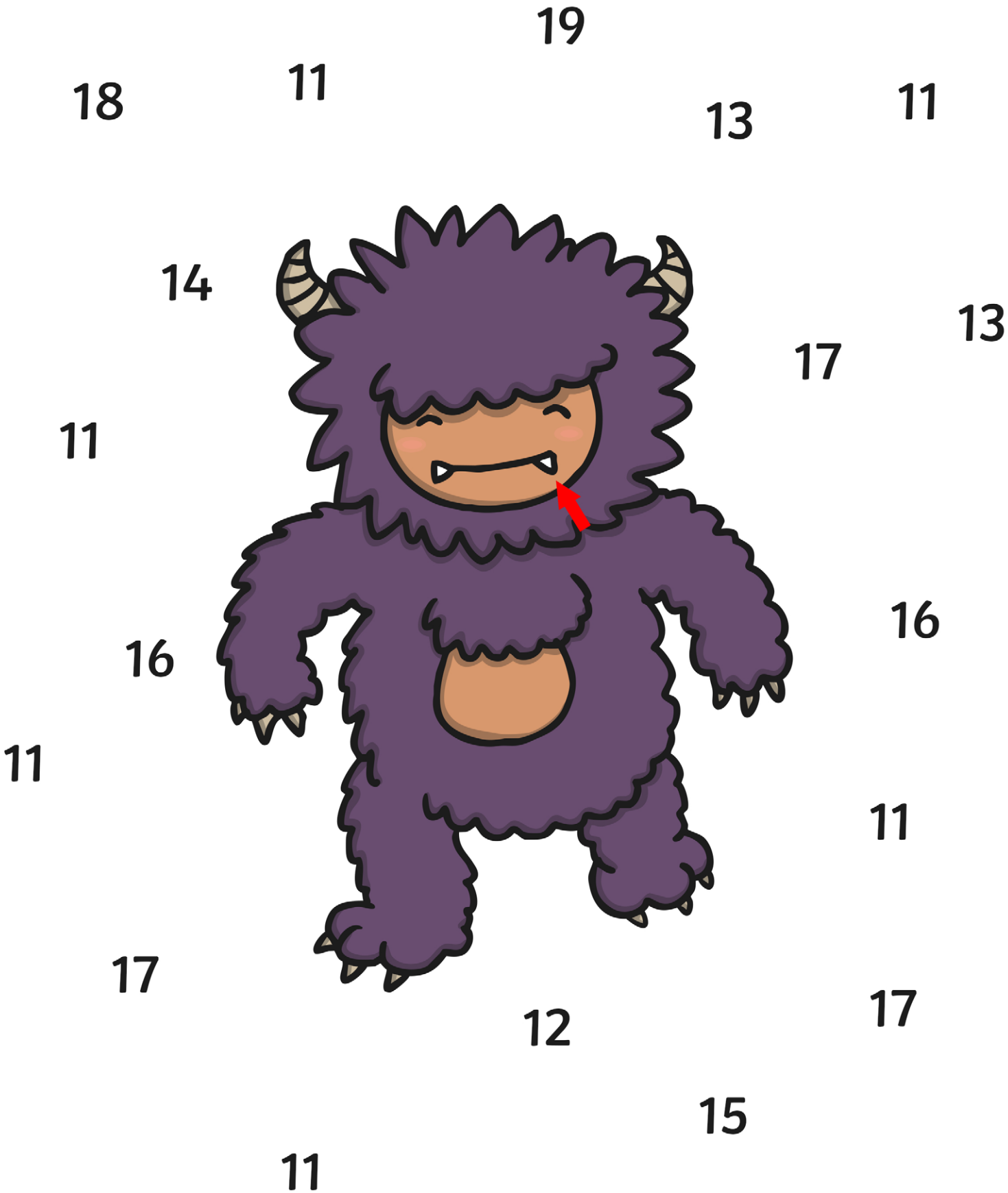

This monster likes to eat the number 11. Can you draw a line from all of the number 11's into the monsters mouth?

# Monsters Number Recognition

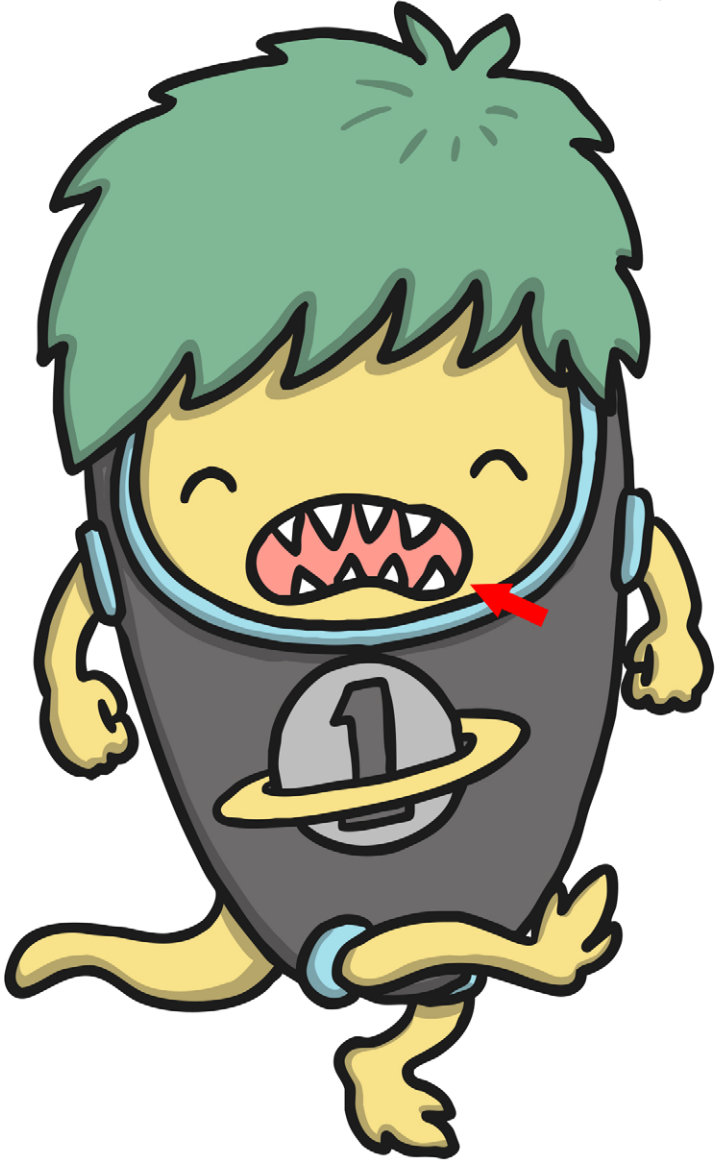

This monster likes to eat the number 12. Can you draw a line from all of the number 12's into the monsters mouth?

12

18 11 11

19

14 12

17

12

16 16

12 11

15 12 12

19

13

# Monsters Number Recognition

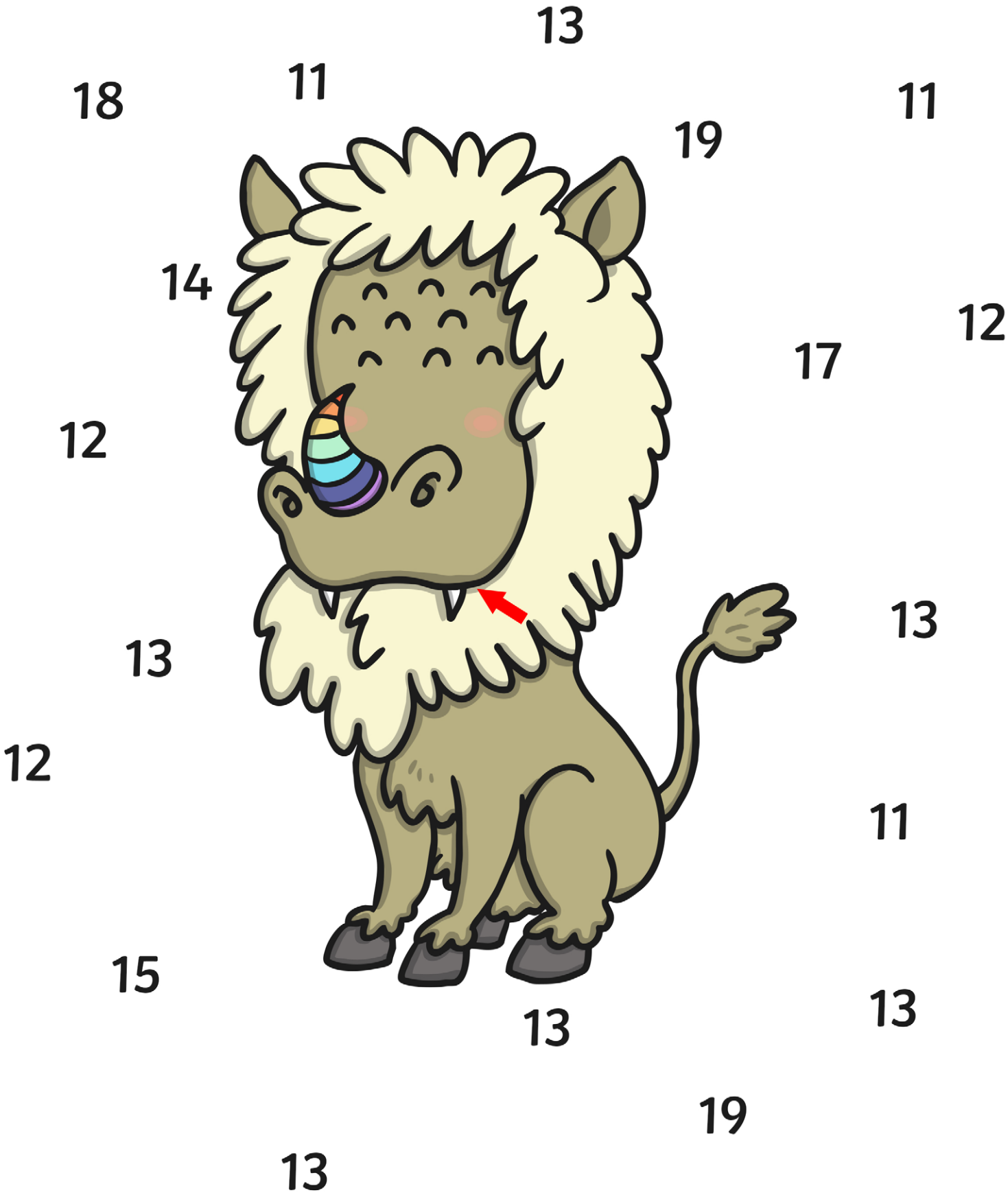

This monster likes to eat the number 13. Can you draw a line from all of the number 13's into the monsters mouth?

# Monsters Number Recognition

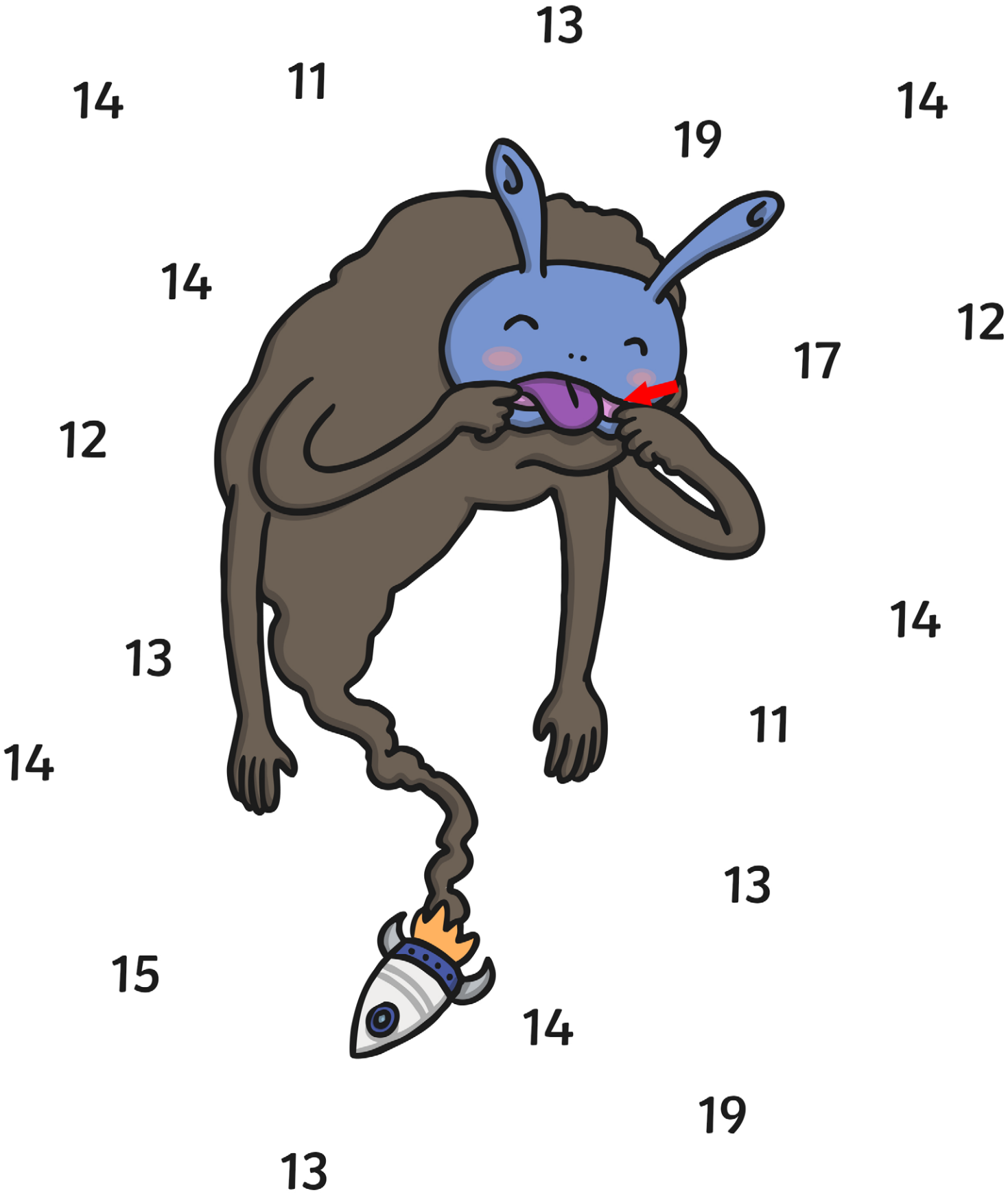

This monster likes to eat the number 14. Can you draw a line from all of the number 14's into the monsters mouth?

# Monsters Number Recognition

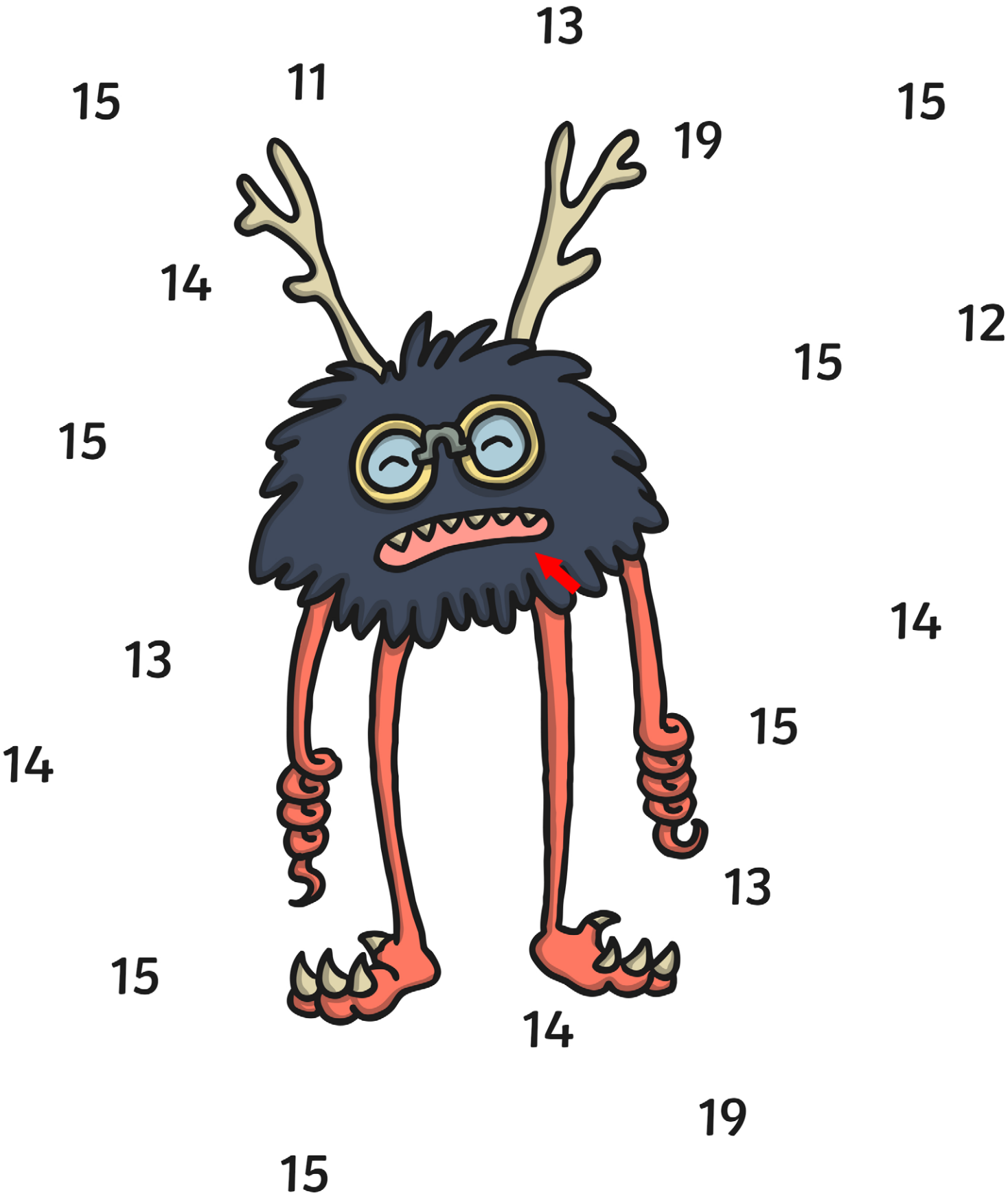

This monster likes to eat the number 15. Can you draw a line from all of the number 15's into the monsters mouth?

# Monsters Number Recognition

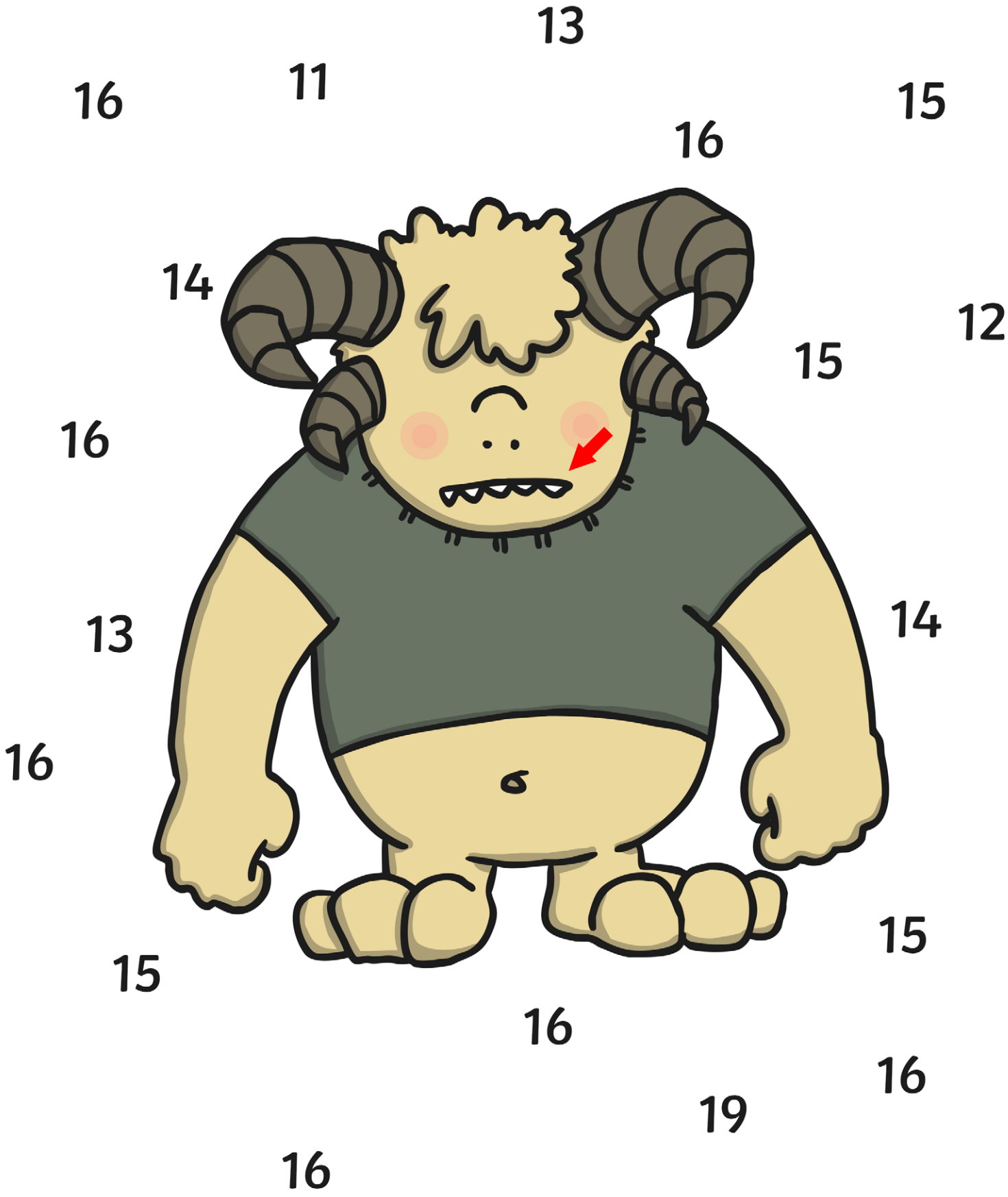

This monster likes to eat the number 16. Can you draw a line from all of the number 16's into the monsters mouth?

# Monsters Number Recognition

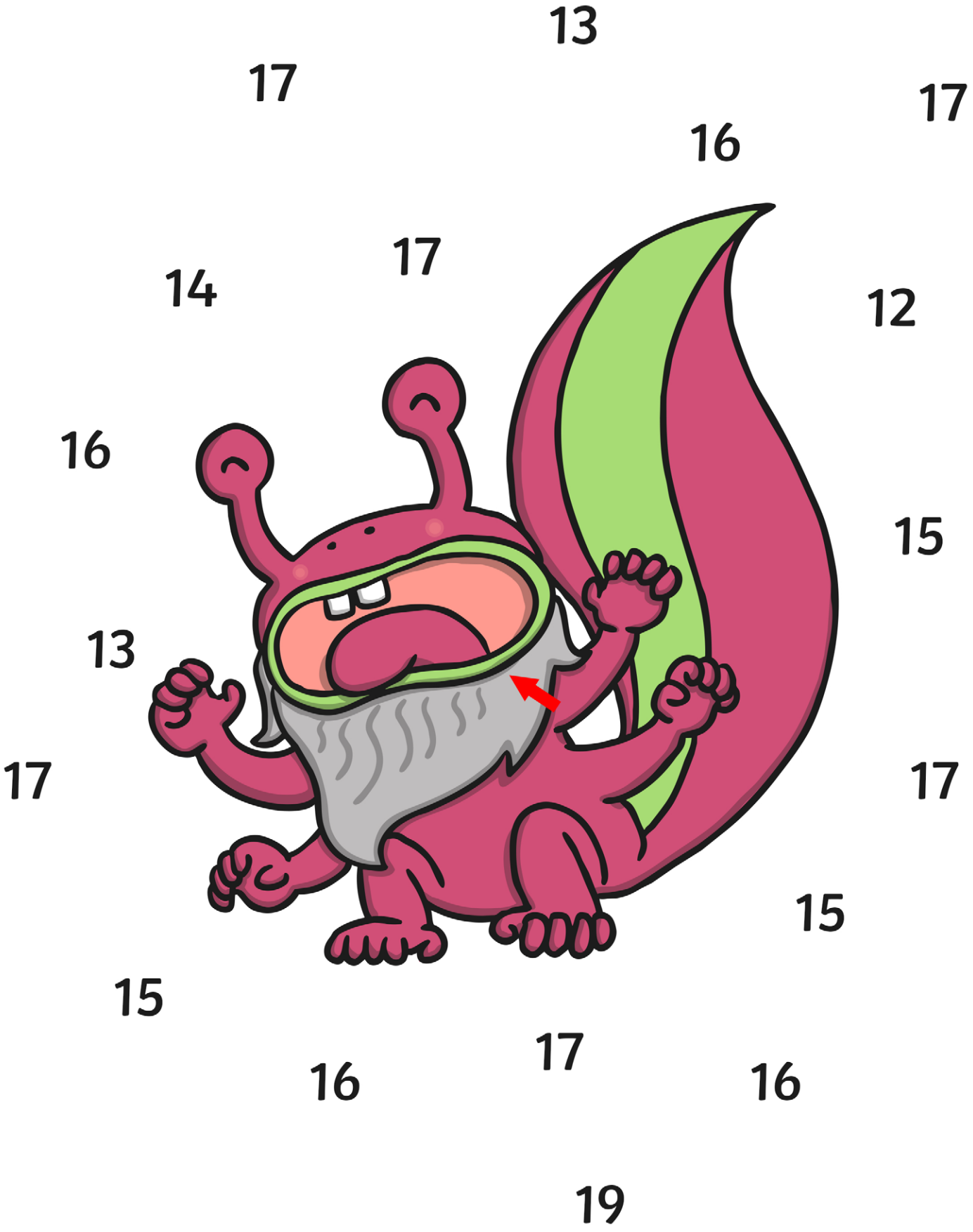

This monster likes to eat the number 17. Can you draw a line from all of the number 17's into the monsters mouth?

# Monsters Number Recognition

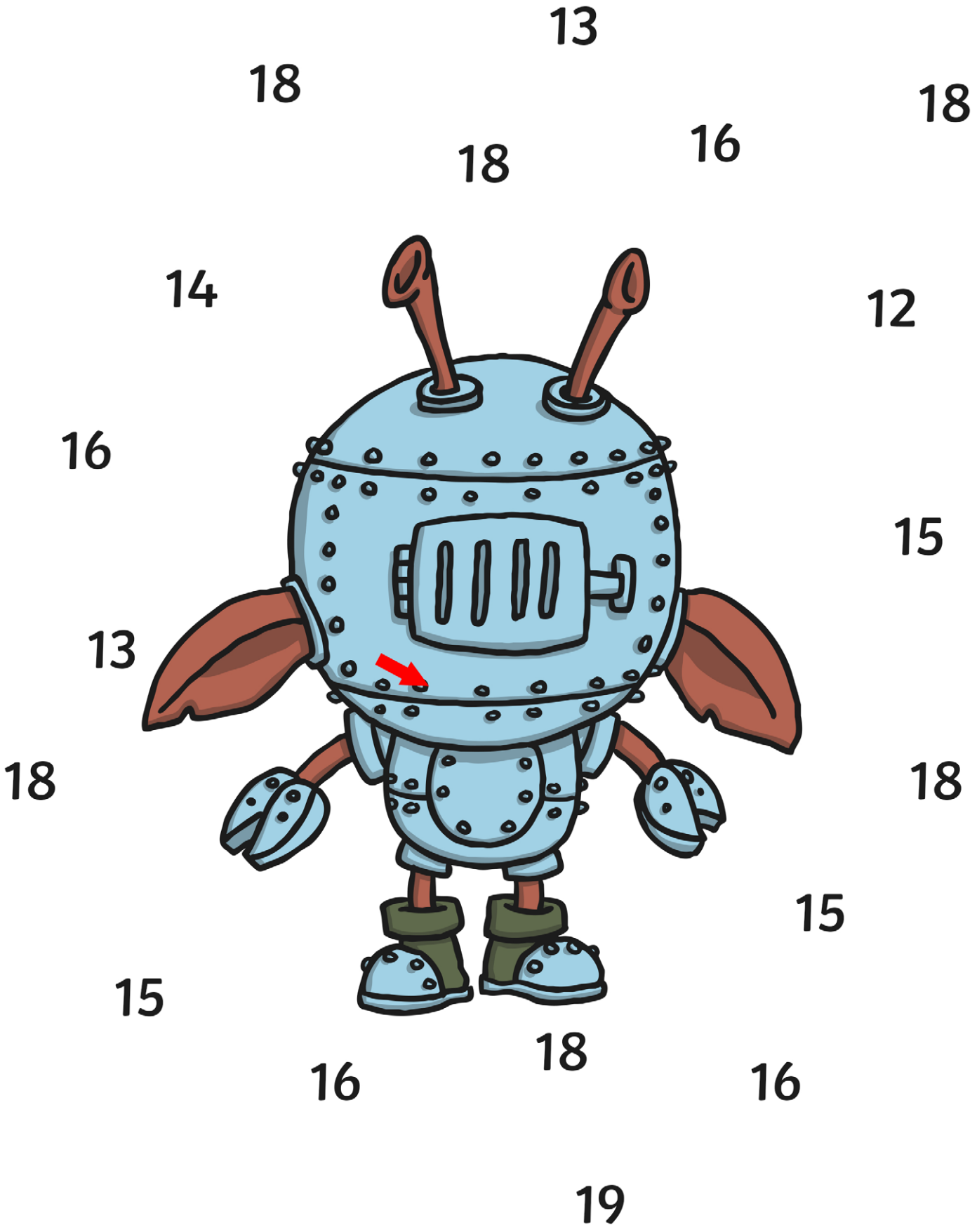

This monster likes to eat the number 18. Can you draw a line from all of the number 18's into the monsters mouth?

# Monsters Number Recognition

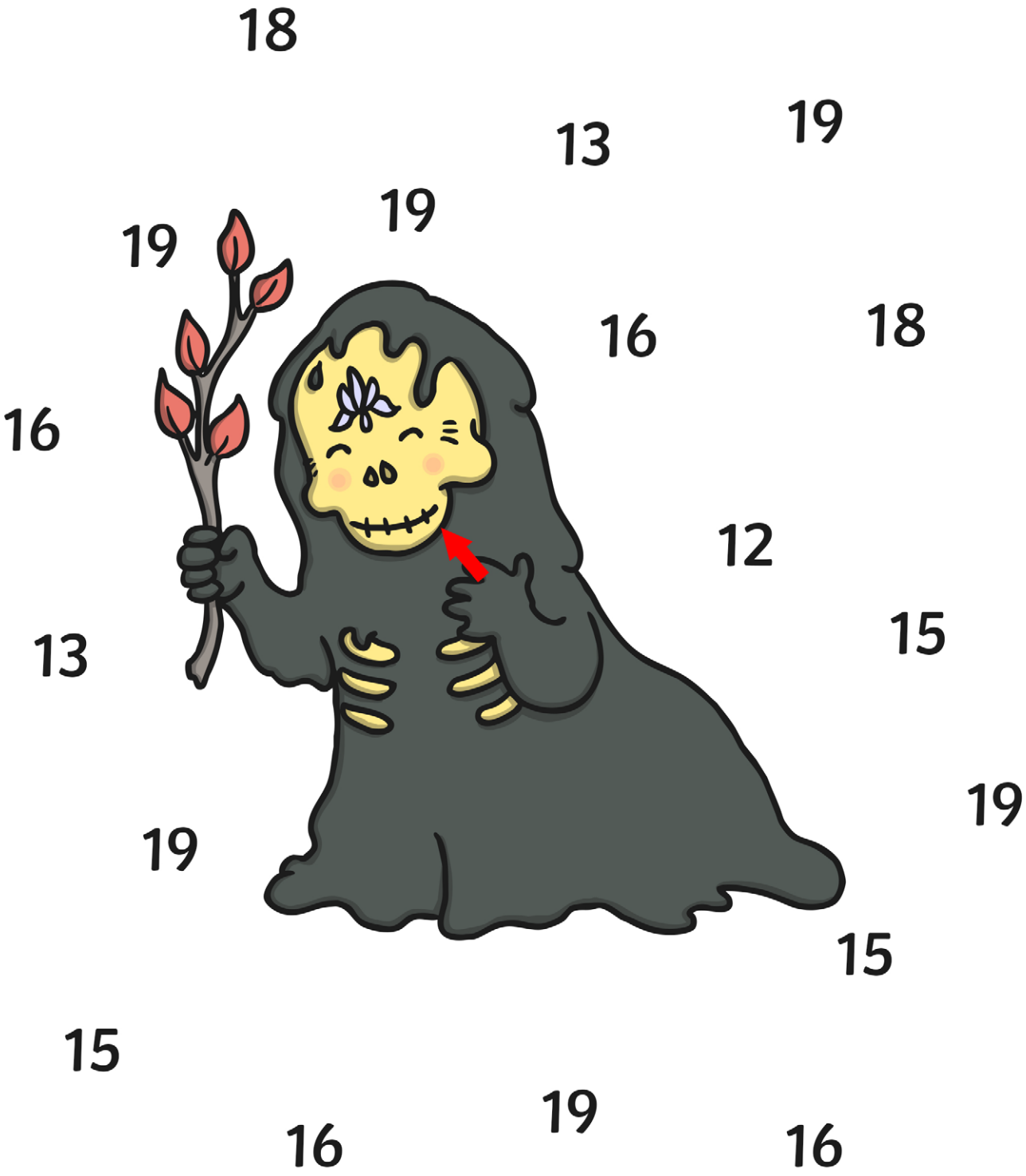

This monster likes to eat the number 19. Can you draw a line from all of the number 19's into the monsters mouth?