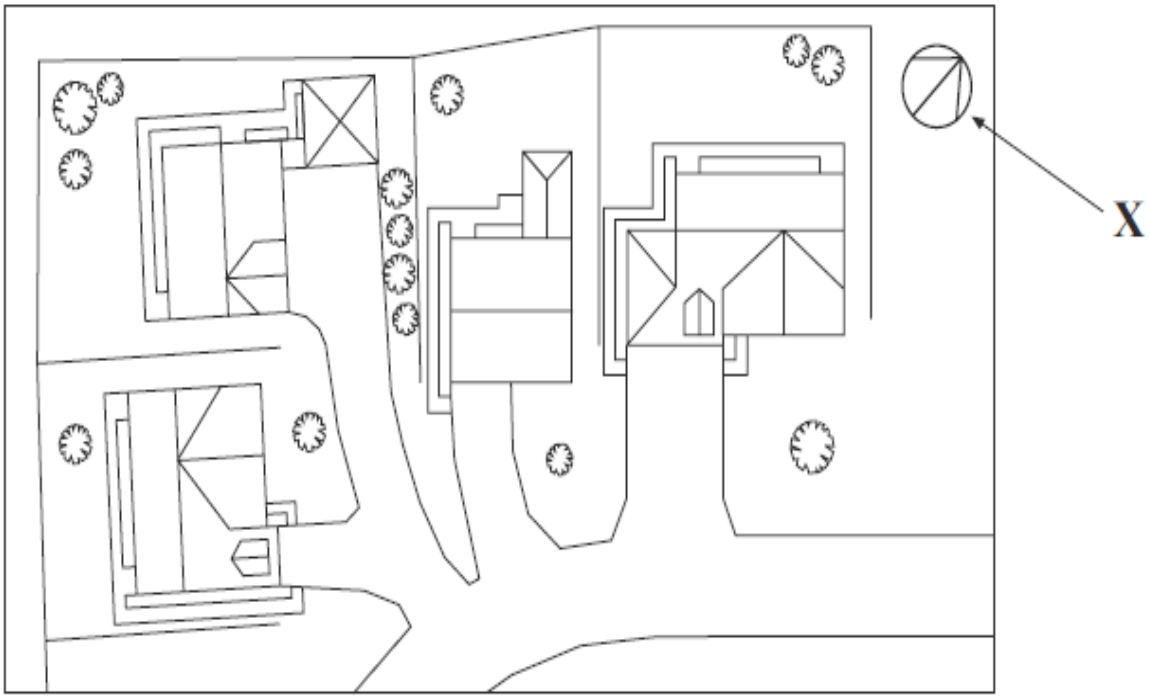

A new housing development is planned. One of the architect's plans is shown below.

(*a*) State the name given to this type of plan.

.....

(*b*) State **one** use for this type of plan.

.....

(*c*) State the appropriate scale for this type of plan.

.....

(*d*) State the purpose of symbol **X**.

.....

(4 marks)

3

Identify the architectural symbols shown below.

(*a*) 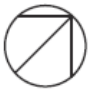 .....

(*b*) 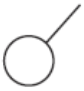 .....

(*c*) 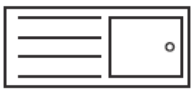 .....

(*d*) 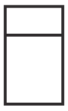 .....

(4 marks)

4

State what material each of the following British Standard symbols represent.

(*a*) 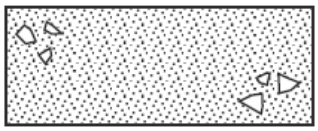

.....

(*b*) 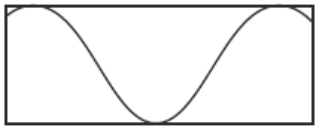

.....

(*c*) 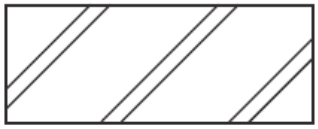

.....

(*d*) 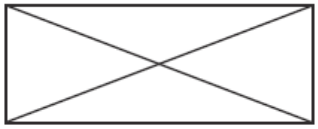

.....

(4 marks)

1

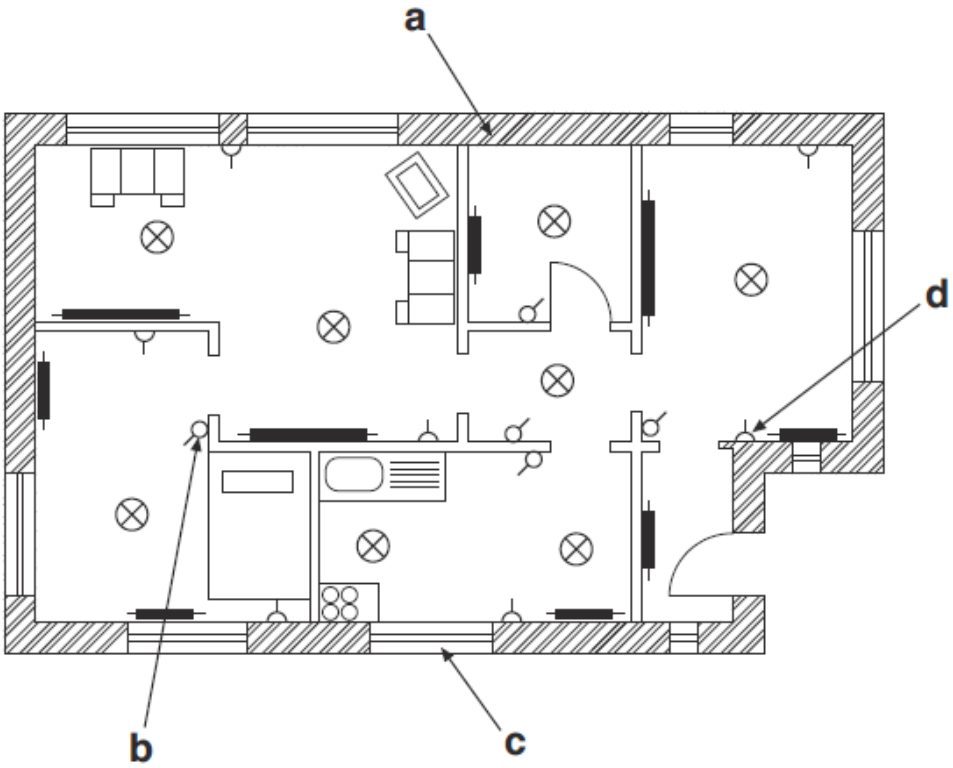

A floorplan of a new house is shown below.

State the British Standard symbols shown at **a**, **b**, **c** and **d**.

a ..... **(1)**

b ..... **(1)**

c ..... **(1)**

d ..... **(1)**

(4 marks)

2

Describe **three** advantages of using a CAD package over manual drawing methods in the production of architectural drawings.

1 .....

..... **(1)**

2 .....

..... **(1)**

3 .....

..... **(1)**

(3 marks)

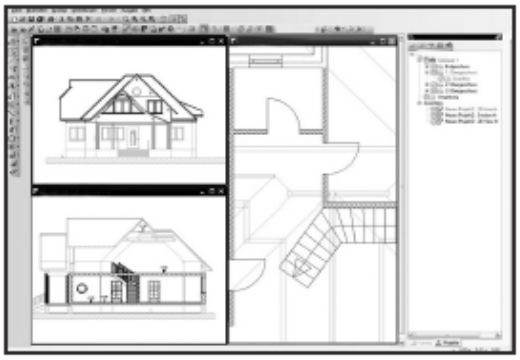

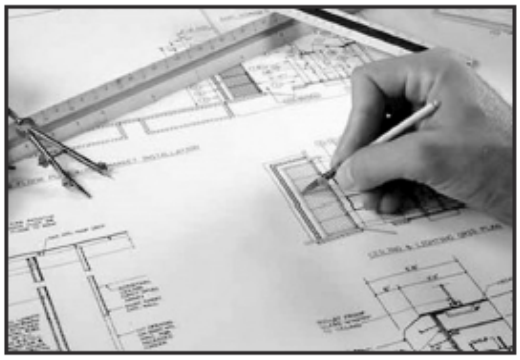