Spring Shopping

Work out how much change you would get if you bought these items.

You buy	You Pay	Change
£1.00 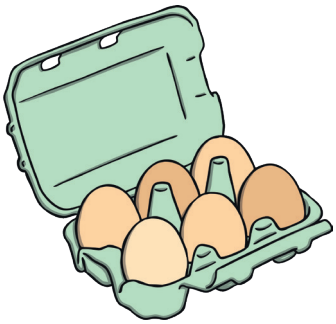	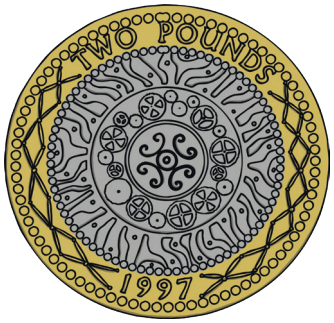	
80p 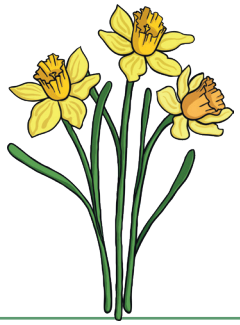	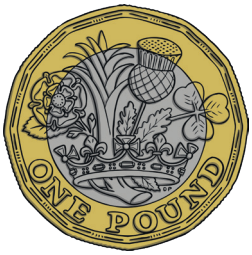	
20p 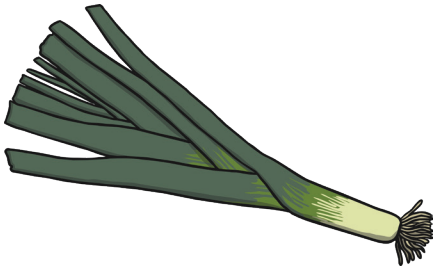	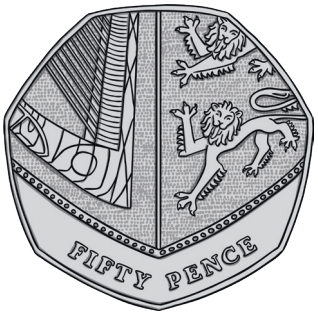	
60p 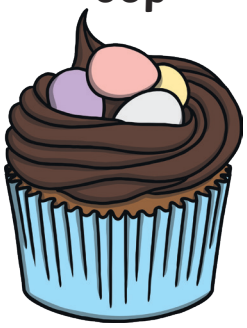	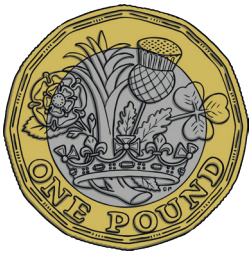	

Challenge: Which coins could you get for your change?