Telling the Time

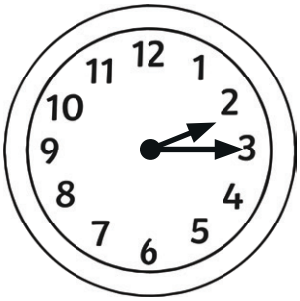

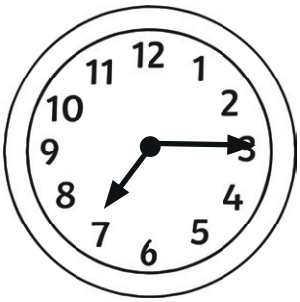

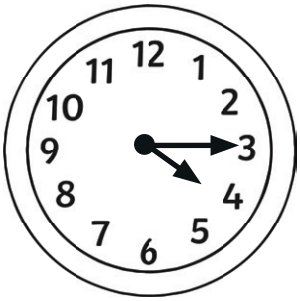

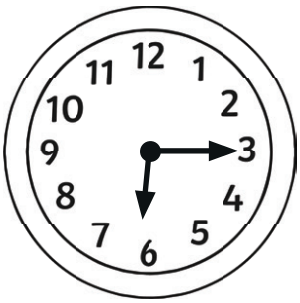

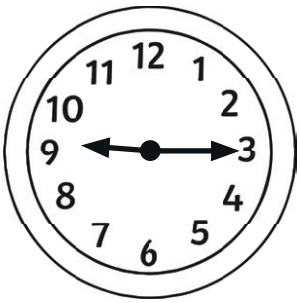

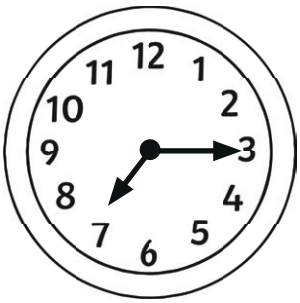

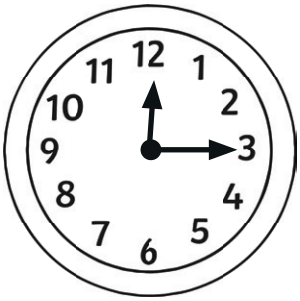

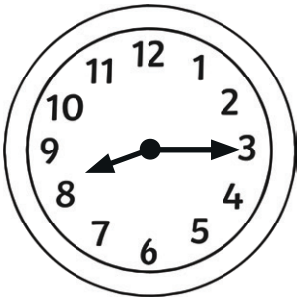

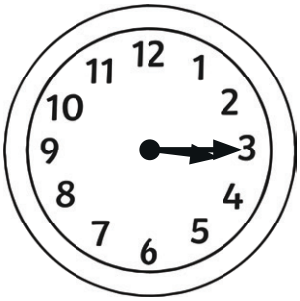

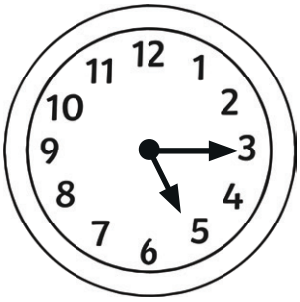

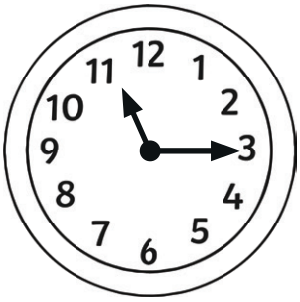

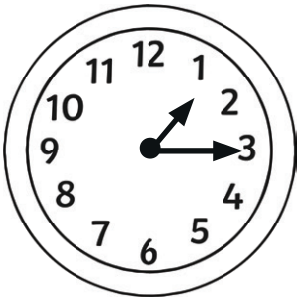

Write down the time each clock is showing on the line underneath.

visit twinkl.com

Telling the Time

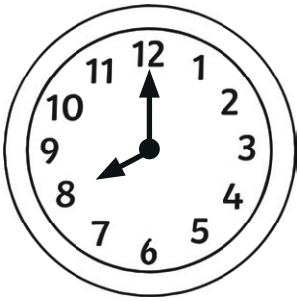

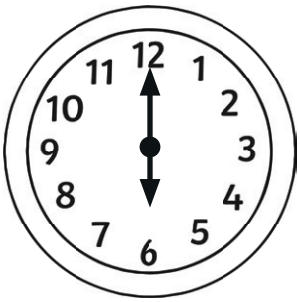

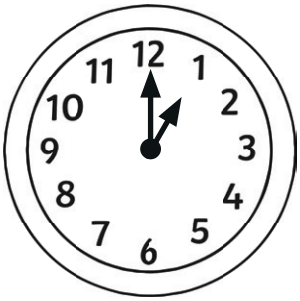

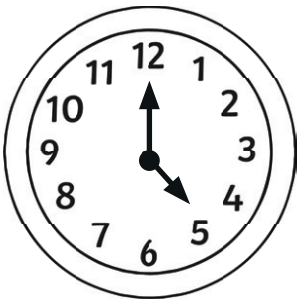

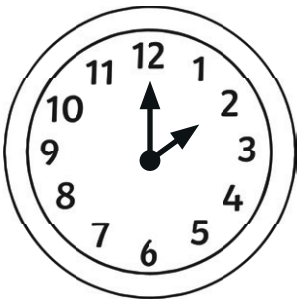

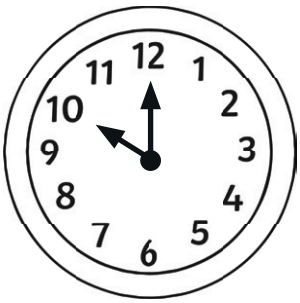

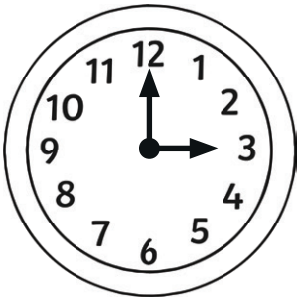

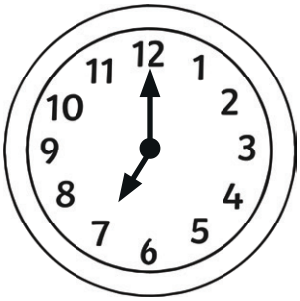

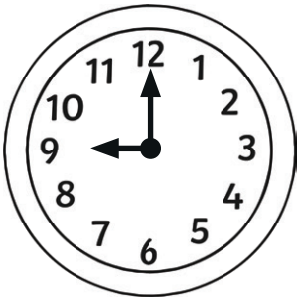

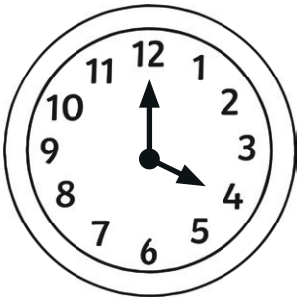

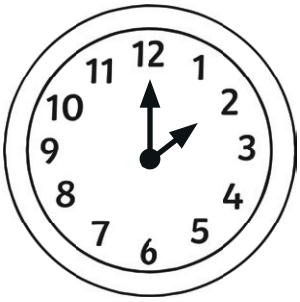

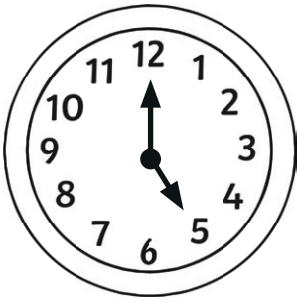

Write down the time each clock is showing on the line underneath.

visit twinkl.com

Telling the Time

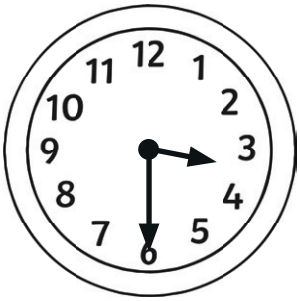

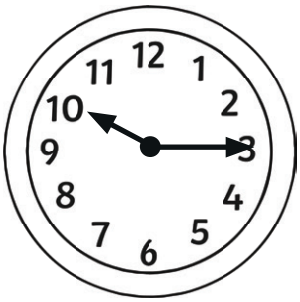

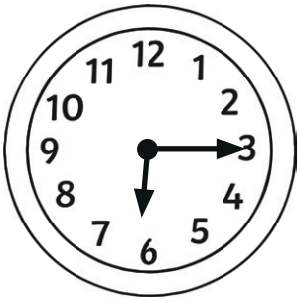

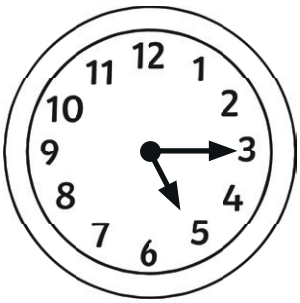

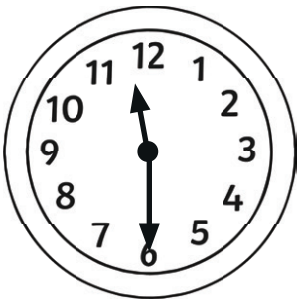

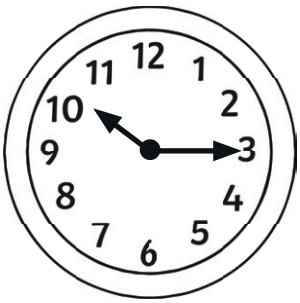

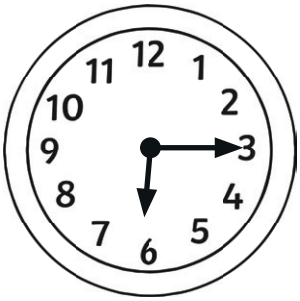

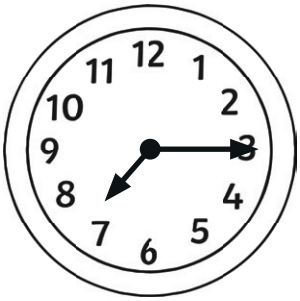

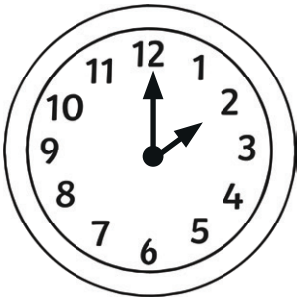

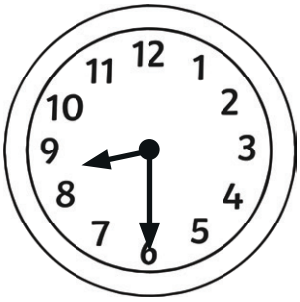

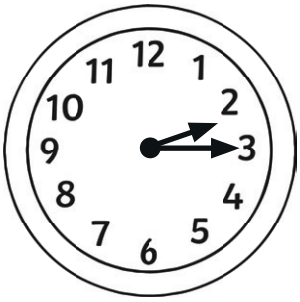

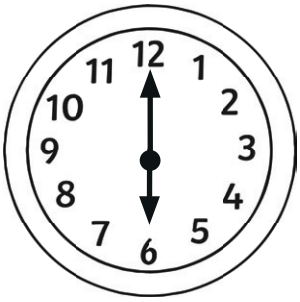

Write down the time each clock is showing on the line underneath.

visit twinkl.com

Telling the Time

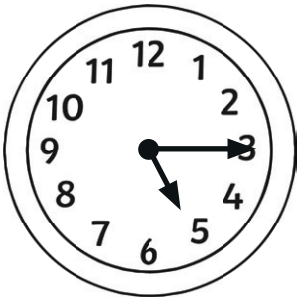

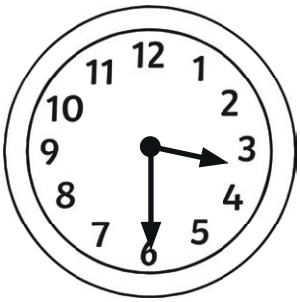

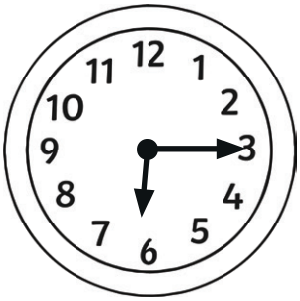

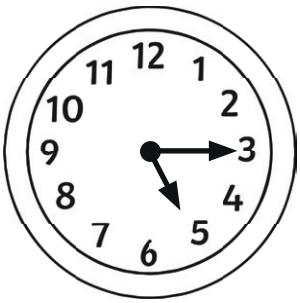

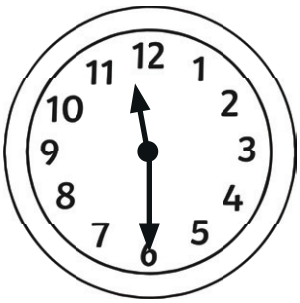

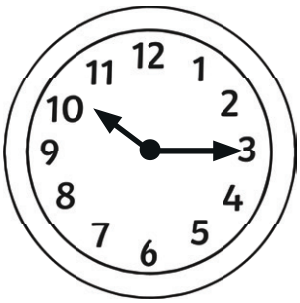

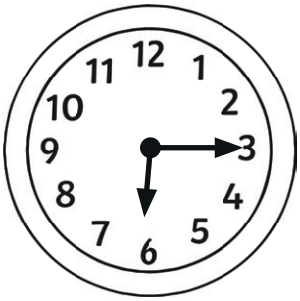

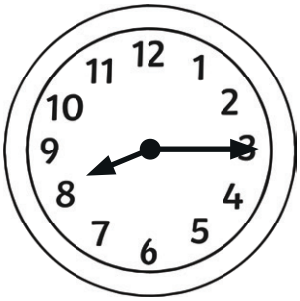

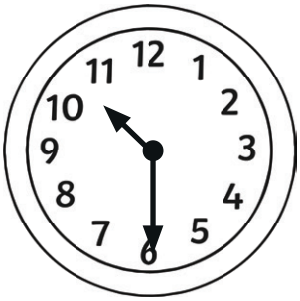

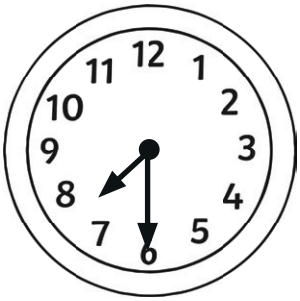

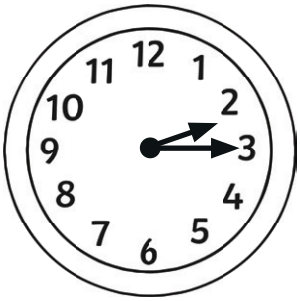

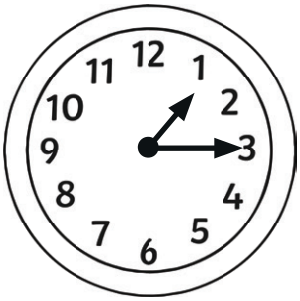

Write down the time each clock is showing on the line underneath.

visit twinkl.com

Telling the Time **Answers**

Write down the time each clock is showing on the line underneath.

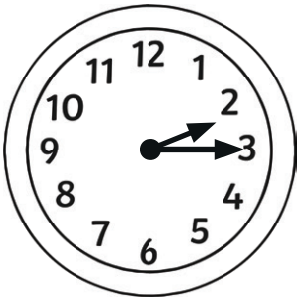 Quarter past 2	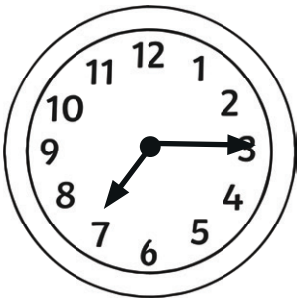 Quarter past 7	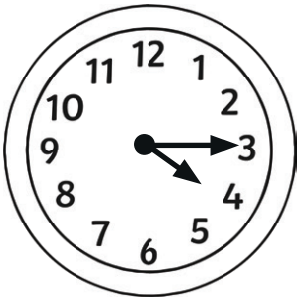 Quarter past 4
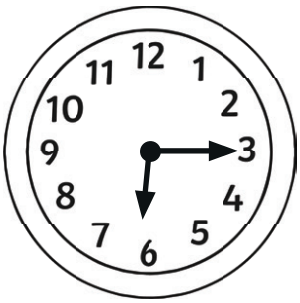 Quarter past 6	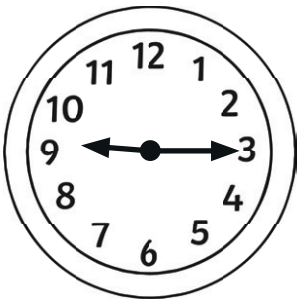 Quarter past 9	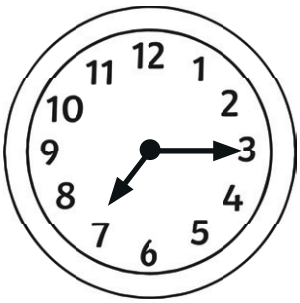 Quarter past 7
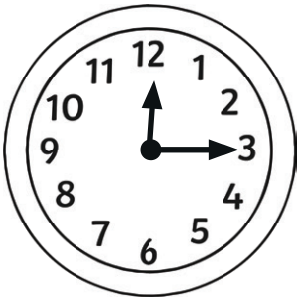 Quarter past 12	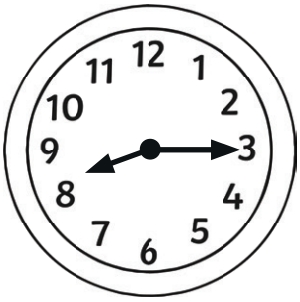 Quarter past 8	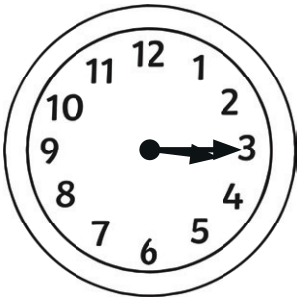 Quarter past 3
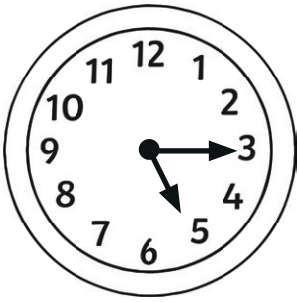 Quarter past 5	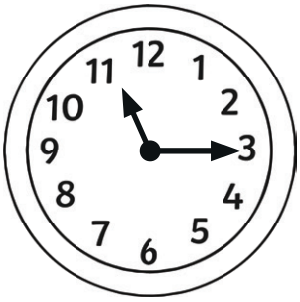 Quarter past 11	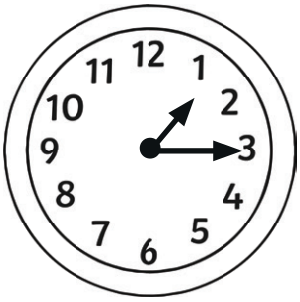 Quarter past 1

visit twinkl.com

Telling the Time **Answers**

Write down the time each clock is showing on the line underneath.

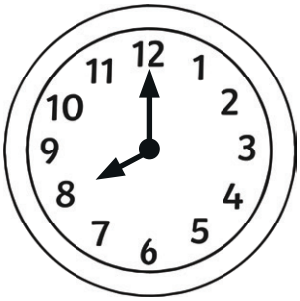 8 O'clock	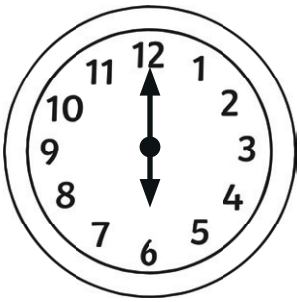 6 O'clock	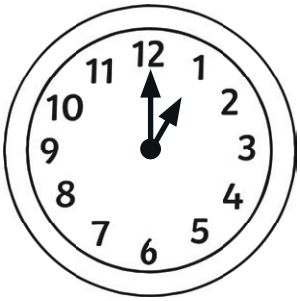 1 O'clock
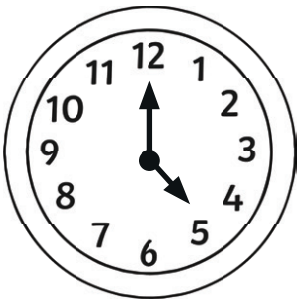 5 O'clock	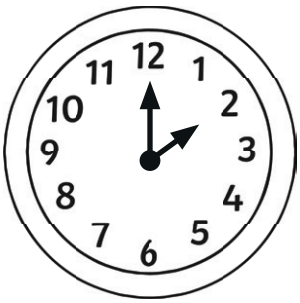 2 O'clock	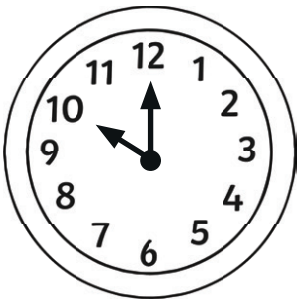 10 O'clock
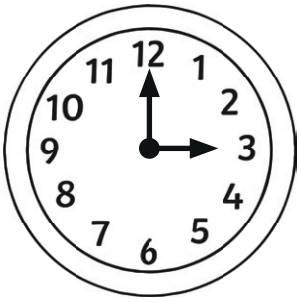 3 O'clock	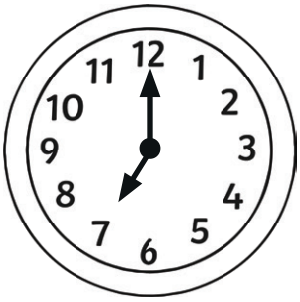 7 O'clock	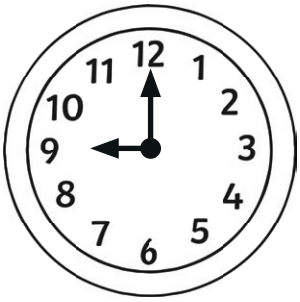 9 O'clock
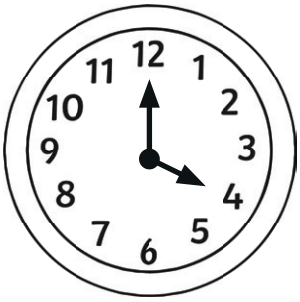 4 O'clock	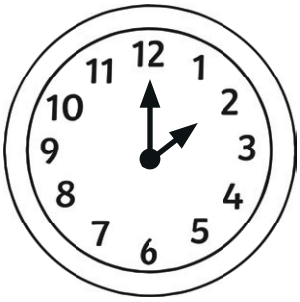 2 O'clock	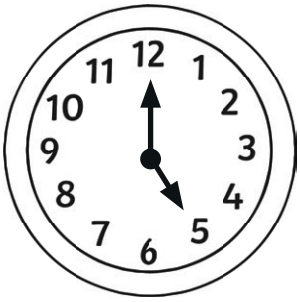 5 O'clock

visit twinkl.com

Telling the Time **Answers**

Write down the time each clock is showing on the line underneath.

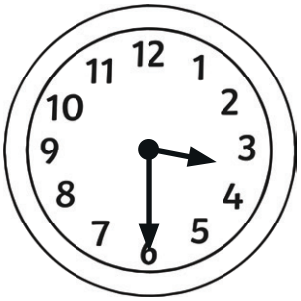 Half past 3	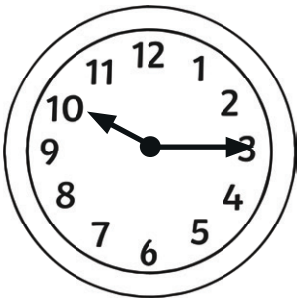 Quarter past 10	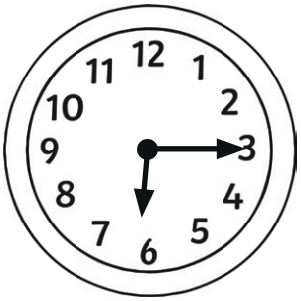 Quarter past 6
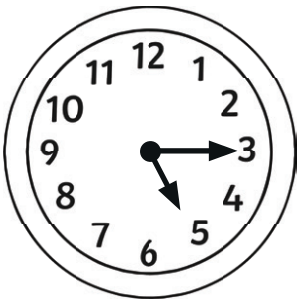 Quarter past 5	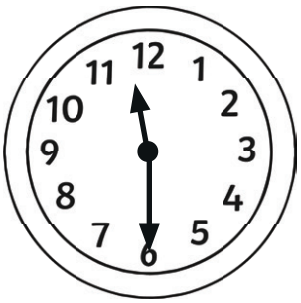 Half past 11	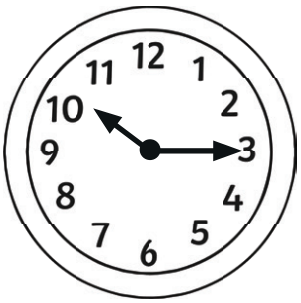 Quarter past 10
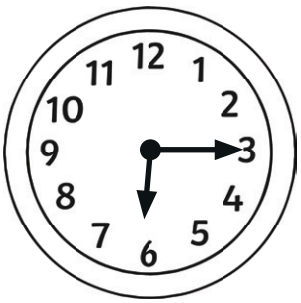 Quarter past 6	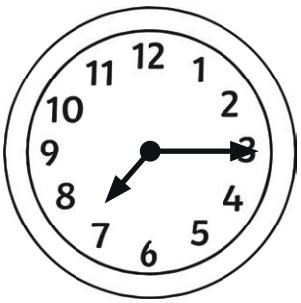 Quarter past 7	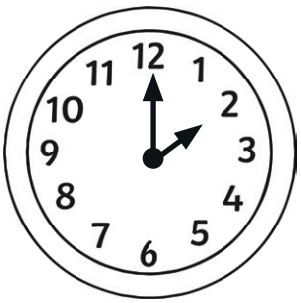 2 O'clock
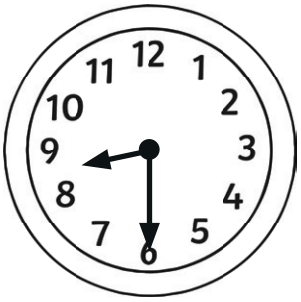 Half past 8	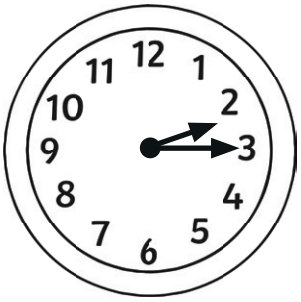 Quarter past 2	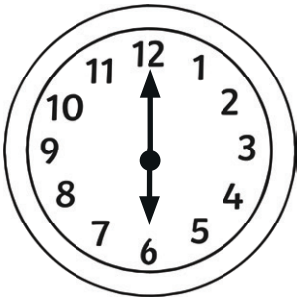 6 O'clock

visit twinkl.com

Telling the Time **Answers**

Write down the time each clock is showing on the line underneath.

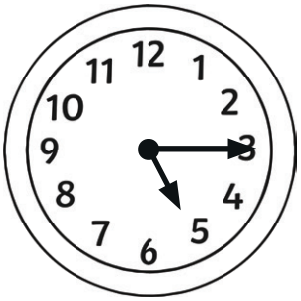 Quarter past 5	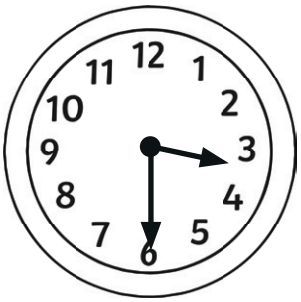 Half past 3	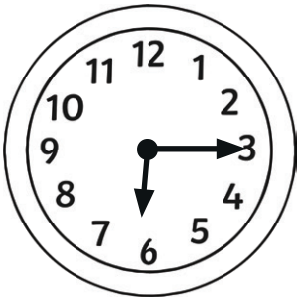 Quarter past 6
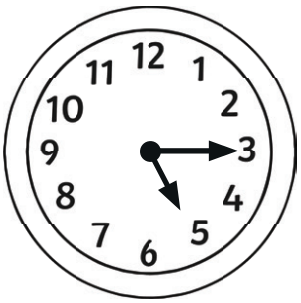 Quarter past 5	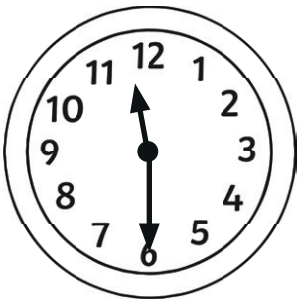 Half past 11	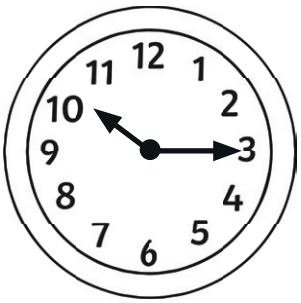 Quarter past 10
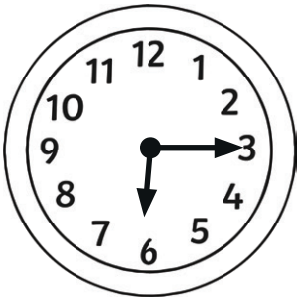 Quarter past 6	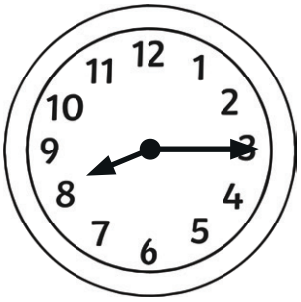 Quarter past 8	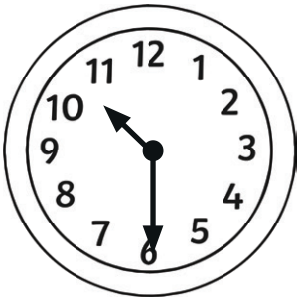 Half past 10
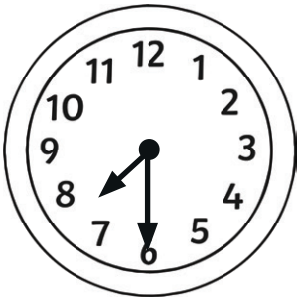 Half past 7	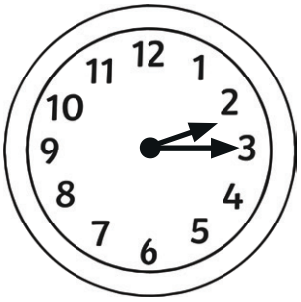 Quarter past 2	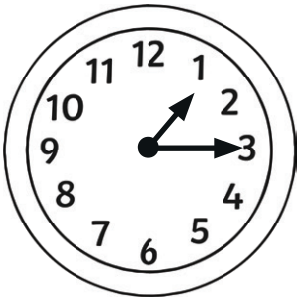 Quarter past 1

visit twinkl.com