Five Minutes Past the Hour

1. Underneath each clock, write the time shown in words.

a.

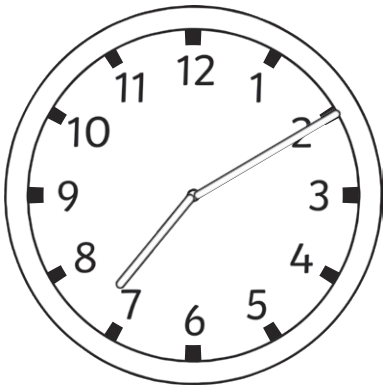

_____ minutes past seven

b.

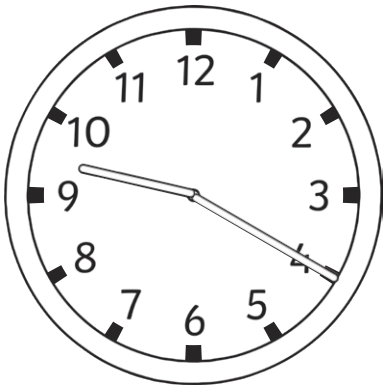

twenty minutes past _____

c.

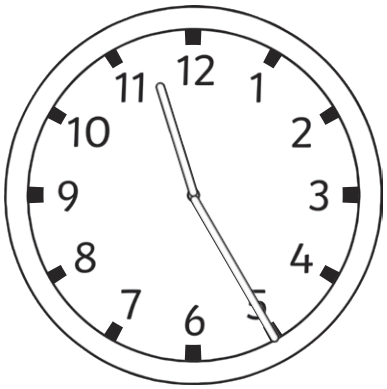

twenty-five minutes past _____

d.

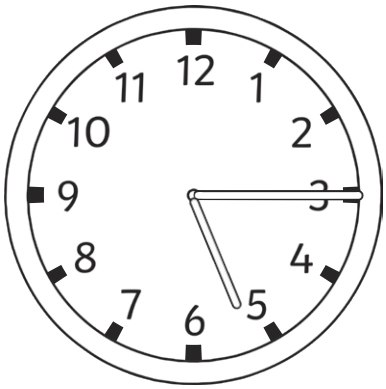

_____ past five

e.

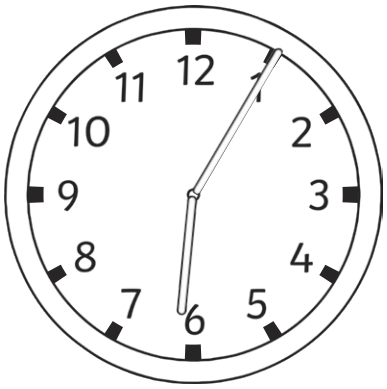

_____ minutes past _____

f.

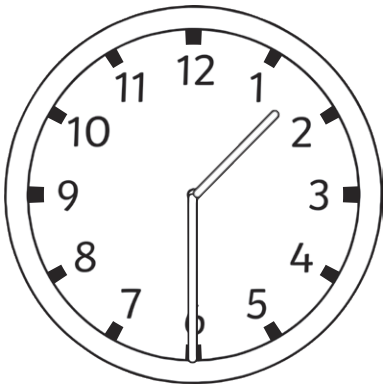

_____ past _____

visit twinkl.com

2. Use a ruler to draw hands on the clock faces to show these times. For some of the questions, the hour hand has been done for you

a.

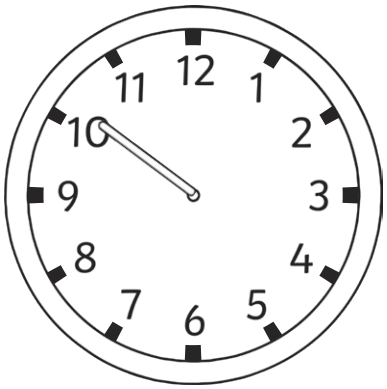

five minutes past ten

b.

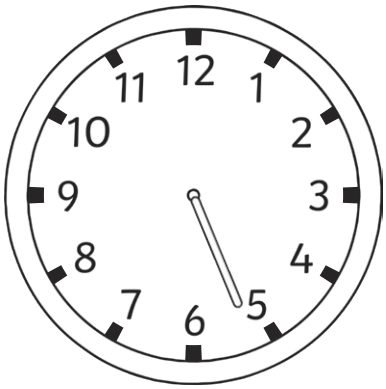

ten minutes past five

c.

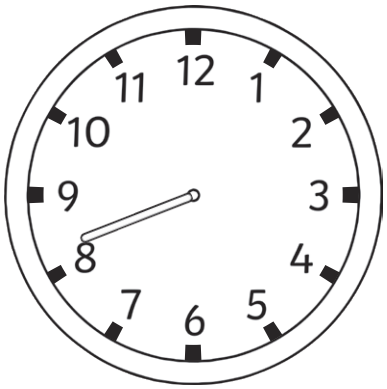

quarter past eight

d.

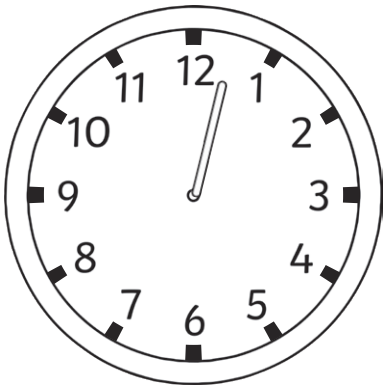

twenty minutes past twelve

e.

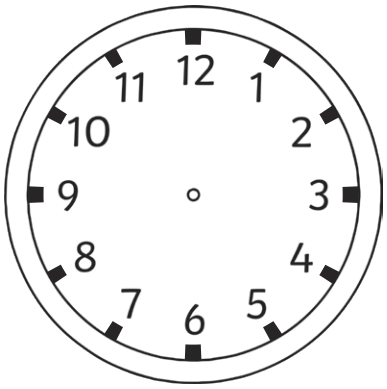

five minutes past five

f.

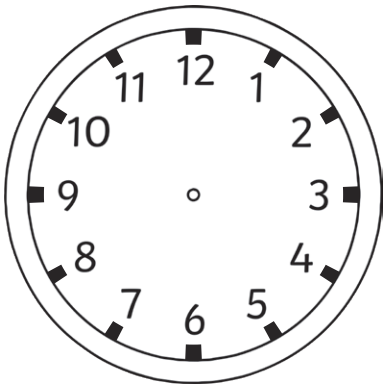

twenty-five minutes past seven

visit twinkl.com

Five Minutes Past the Hour

1. Underneath each clock, write the time shown in words.

a.

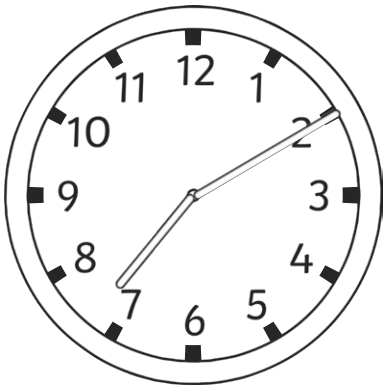

_____ minutes past _____

b.

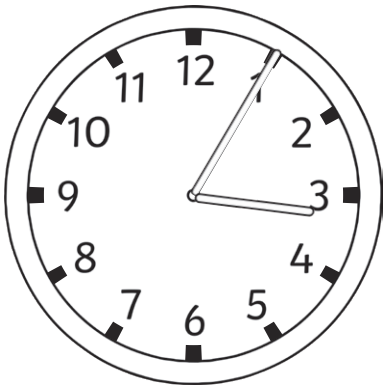

_____ minutes past _____

c.

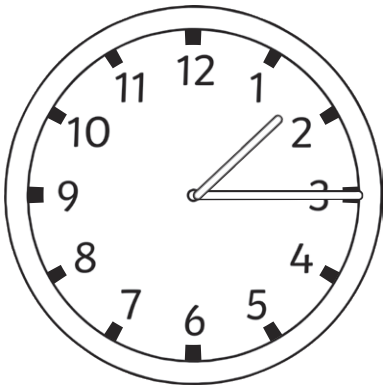

_____ past _____

d.

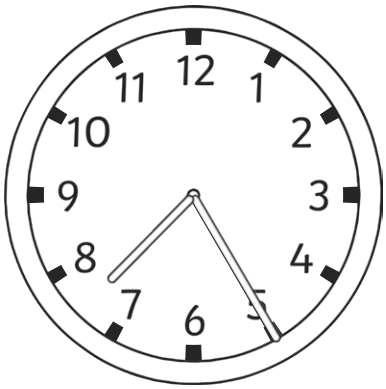

_____ minutes past _____

e.

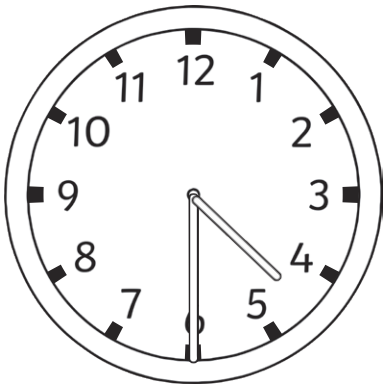

_____ past _____

f.

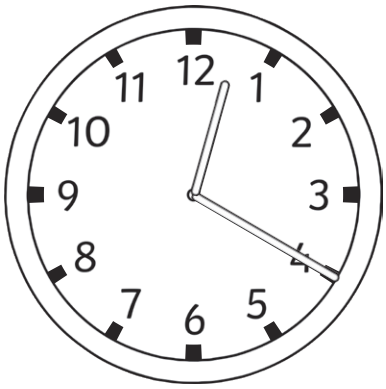

_____ minutes past _____

visit twinkl.com

2. Use a ruler to draw hands on the clock faces to show these times.

a.

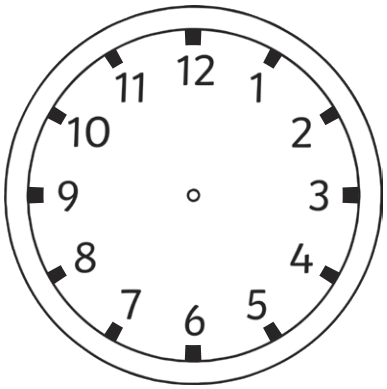

five minutes past twelve

b.

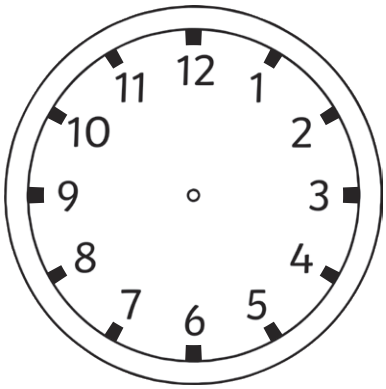

quarter past six

c.

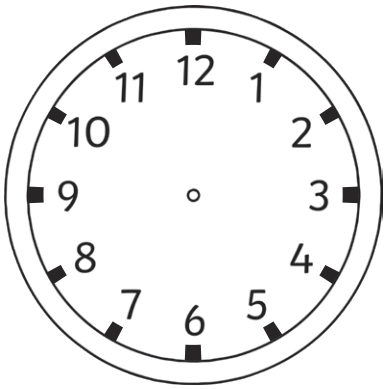

twenty minutes past eleven

d.

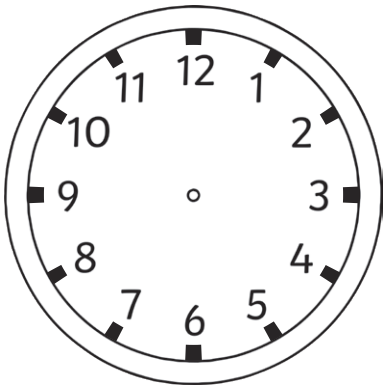

ten minutes past eight

e.

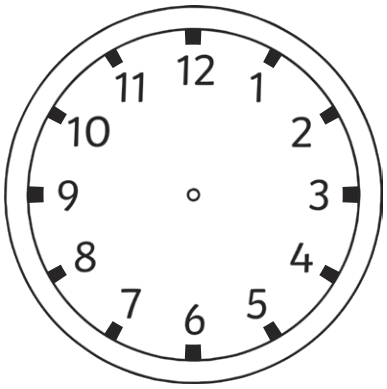

twenty-five minutes past three

f.

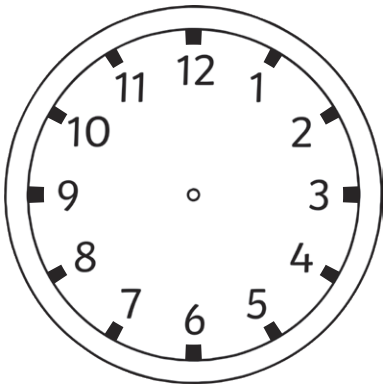

half past two

visit twinkl.com

Five Minutes Past the Hour

1. Underneath each clock, write the time shown in words.

a.

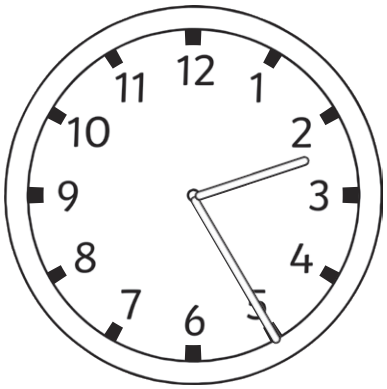

_____

b.

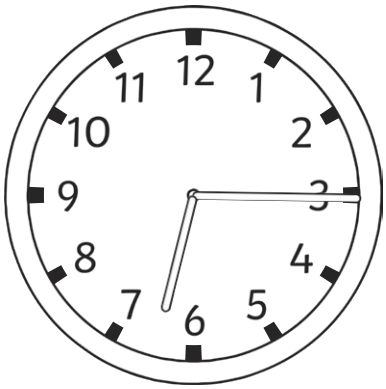

_____

c.

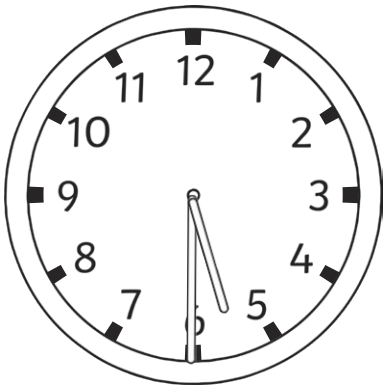

_____

d.

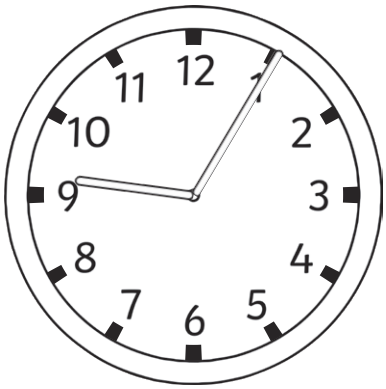

_____

e.

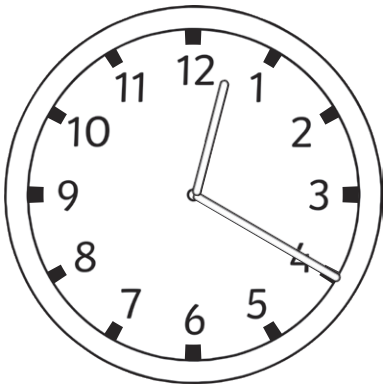

_____

f.

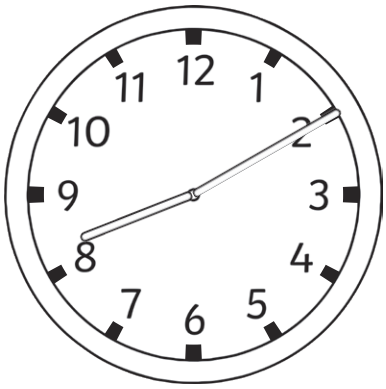

_____

visit twinkl.com

2. Use a ruler to draw hands on the clock faces to show these times.

a.

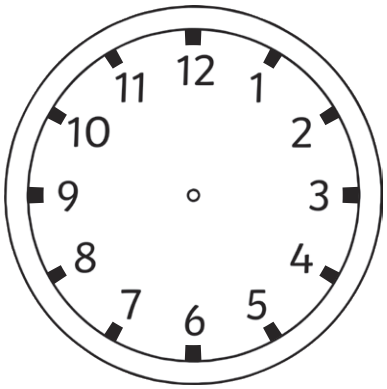

half past eight

b.

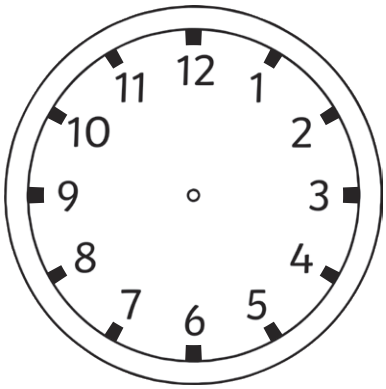

five minutes past ten

c.

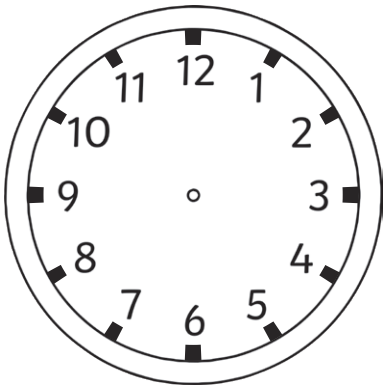

twenty minutes past one

d.

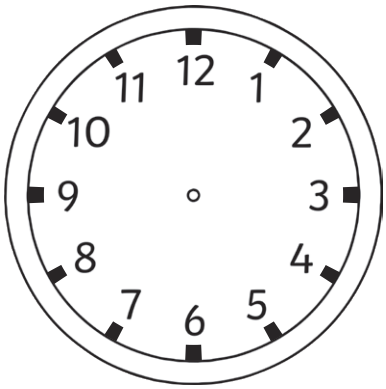

twenty minutes past seven

e.

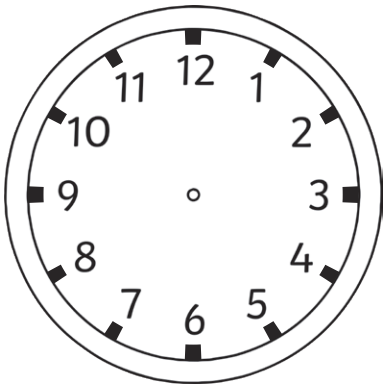

quarter past five

f.

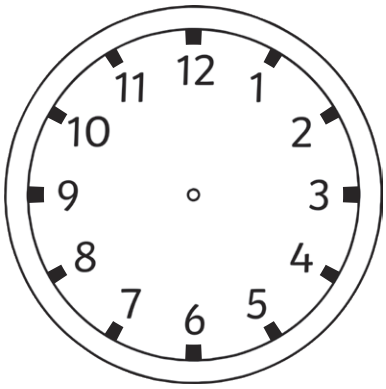

ten minutes past nine

visit twinkl.com

Answers

1. Underneath each clock, write the time shown in words.

a.

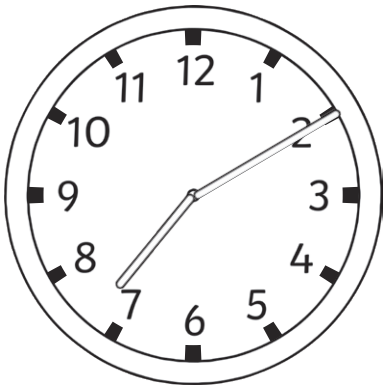

ten minutes past seven

b.

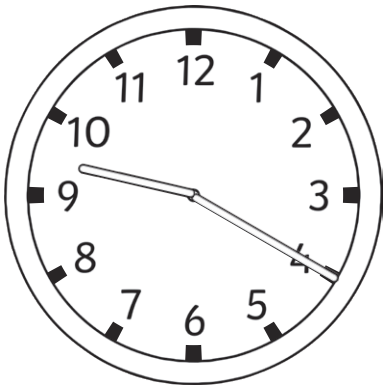

twenty minutes past **nine**

c.

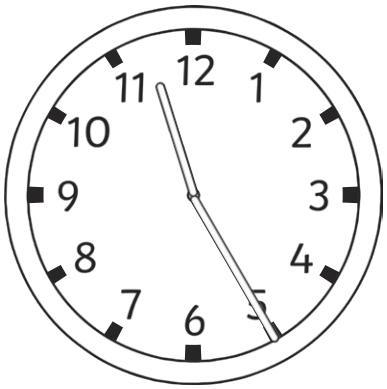

twenty-five minutes past **eleven**

d.

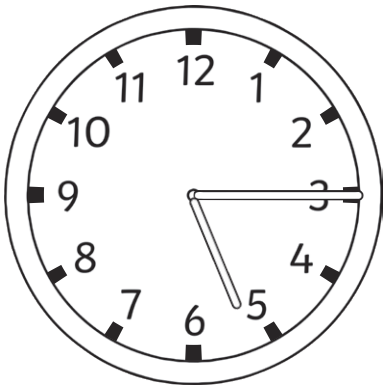

quarter past five

e.

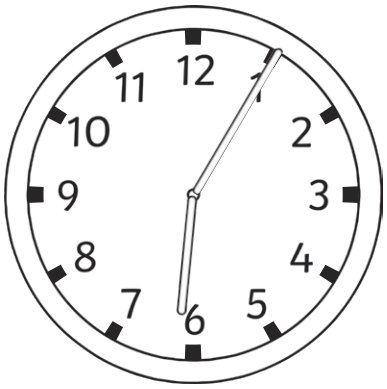

five minutes past **six**

f.

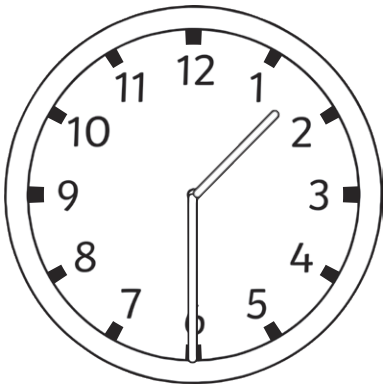

half past **one**

visit twinkl.com

Answers

2. Use a ruler to draw hands on the clock faces to show these times. For some of the questions, the hour hand has been done for you

a.

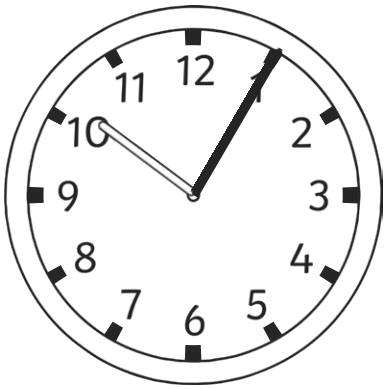

five minutes past ten

b.

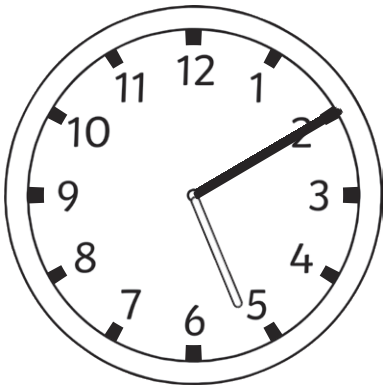

ten minutes past five

c.

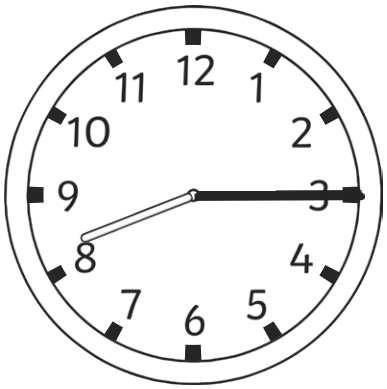

quarter past eight

d.

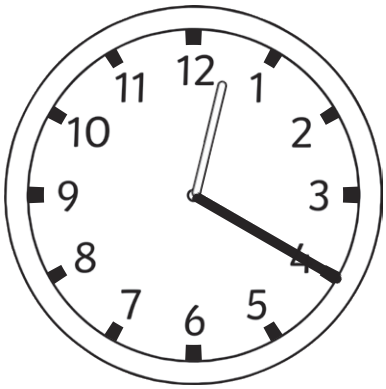

twenty minutes past twelve

e.

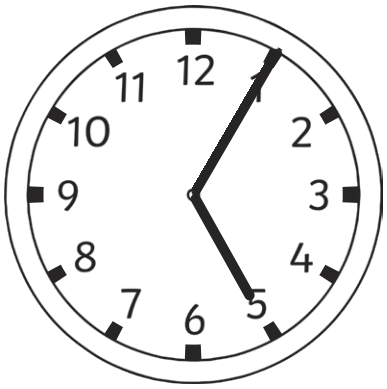

five minutes past five

f.

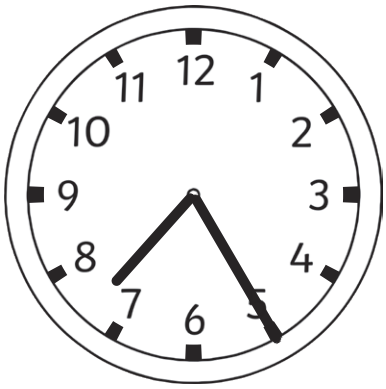

twenty-five minutes past seven

visit twinkl.com

Answers

1. Underneath each clock, write the time shown in words.

a.

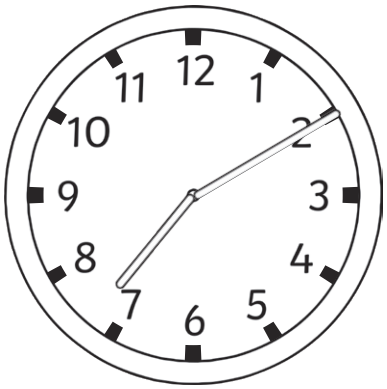

ten minutes past **seven**

b.

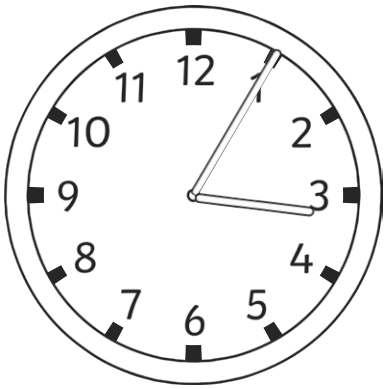

five minutes past **three**

c.

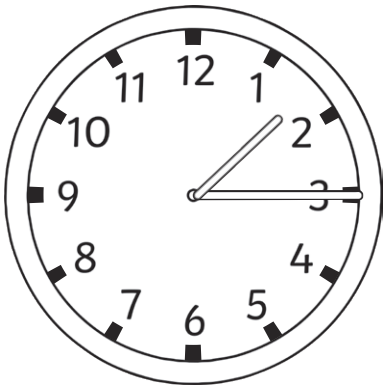

quarter past **one**

d.

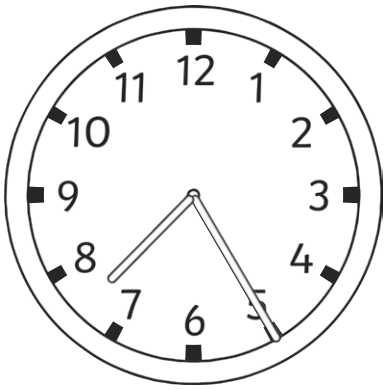

twenty-five minutes past **seven**

e.

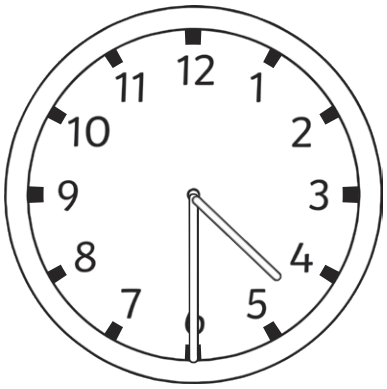

half past **four**

f.

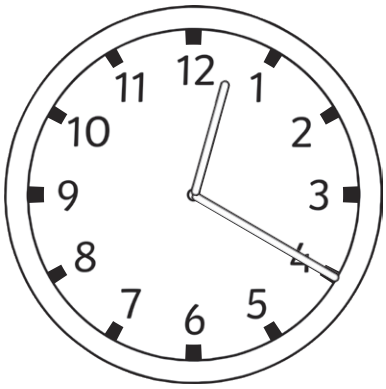

twenty minutes past **twelve**

visit twinkl.com

Answers

2. Use a ruler to draw hands on the clock faces to show these times.

a.

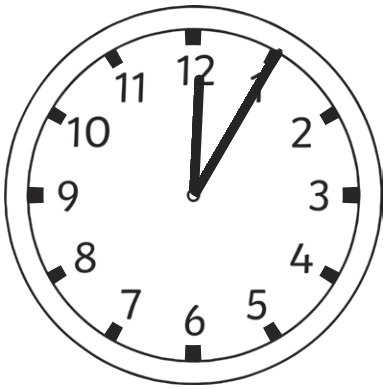

five minutes past twelve

b.

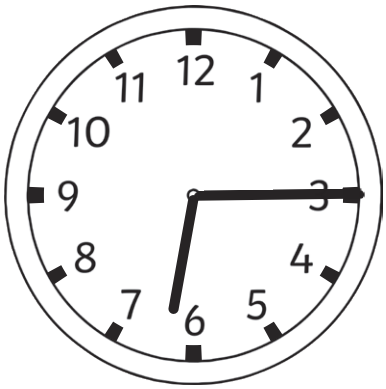

quarter past six

c.

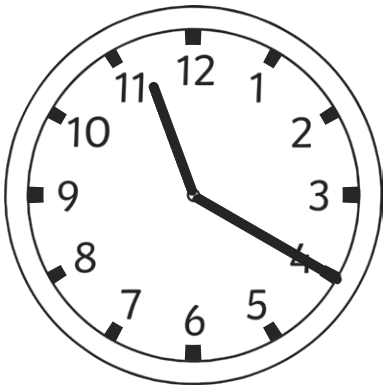

twenty minutes past eleven

d.

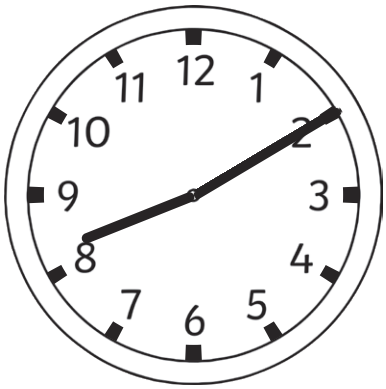

ten minutes past eight

e.

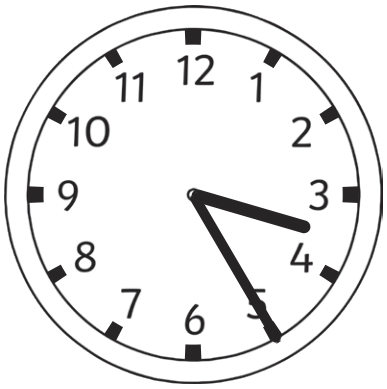

twenty-five minutes past three

f.

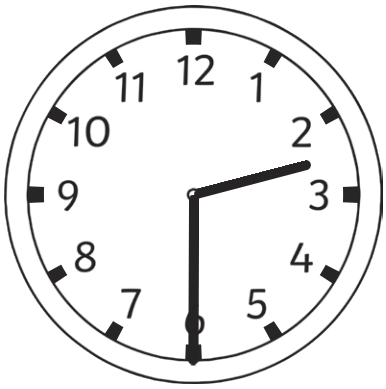

half past two

visit twinkl.com

Answers

1. Underneath each clock, write the time shown in words.

a.

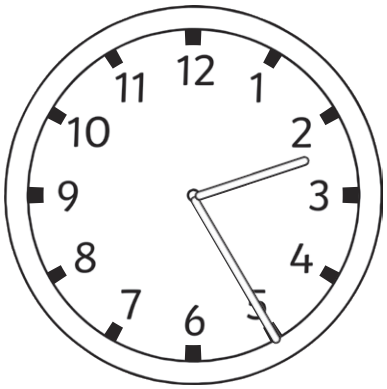

twenty-five minutes past two

b.

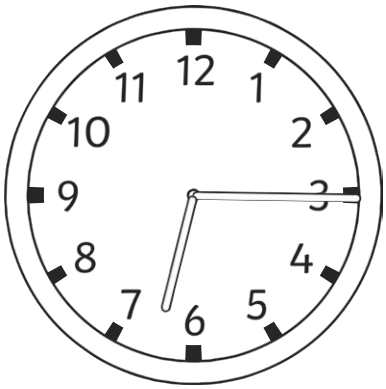

quarter past six

c.

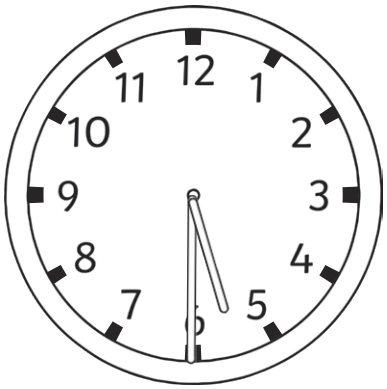

half past five

d.

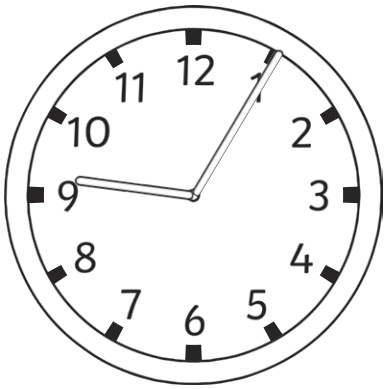

five minutes past nine

e.

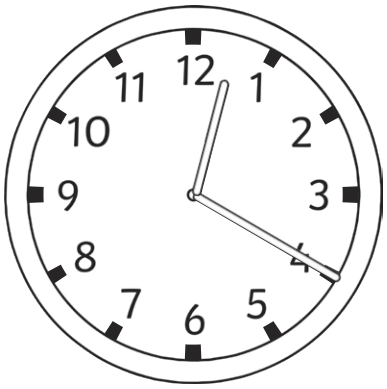

twenty minutes past twelve

f.

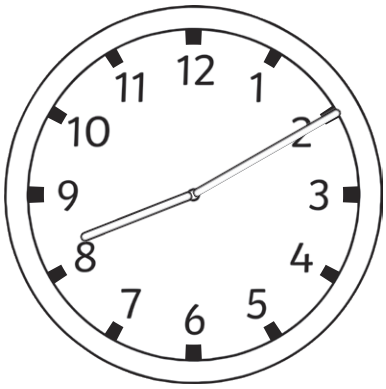

ten minutes past eight

visit twinkl.com

Answers

2. Use a ruler to draw hands on the clock faces to show these times.

a.

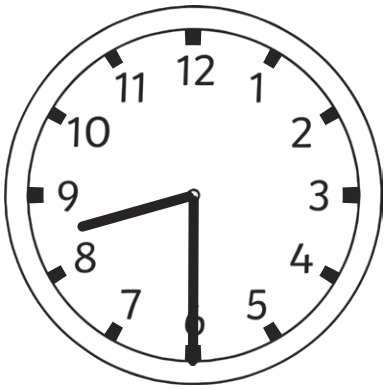

half past eight

b.

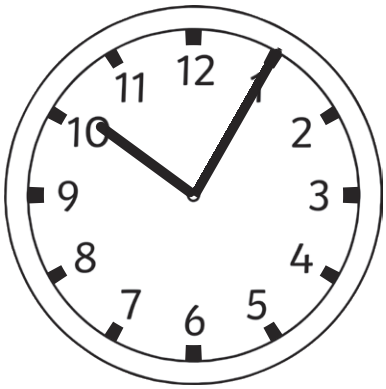

five minutes past ten

c.

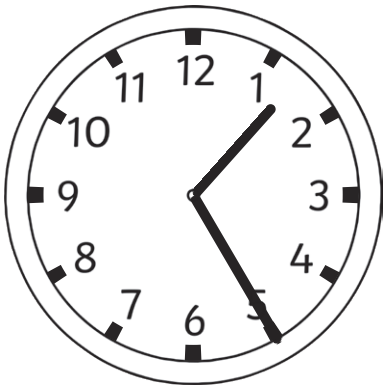

twenty minutes past one

d.

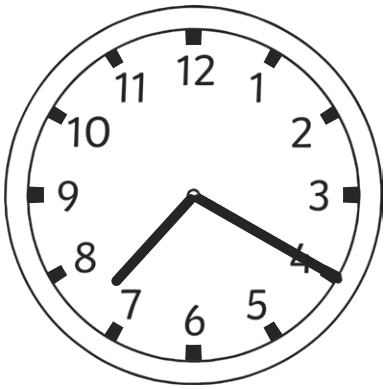

twenty minutes past seven

e.

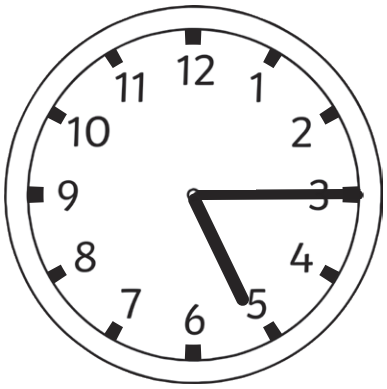

quarter past five

f.

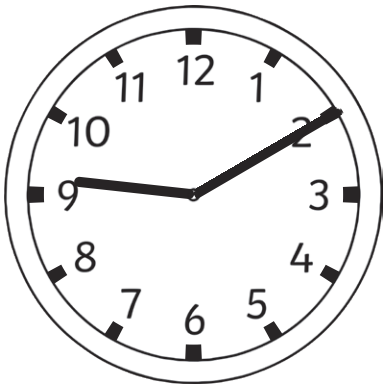

ten minutes past nine

visit twinkl.com