Identifying Fraction Location on a Number Line

Name:

Mark each location described.

1)

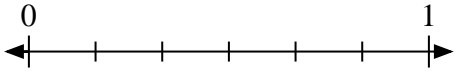

Mark the location of $^{0}/_{6}$

2)

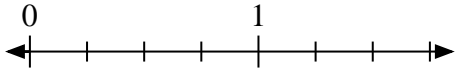

Mark the location of $^{1}/_{4}$

3)

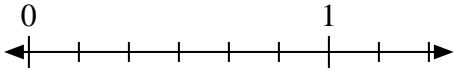

Mark the location of $^{4}/_{6}$

4)

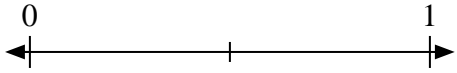

Mark the location of $^{2}/_{2}$

5)

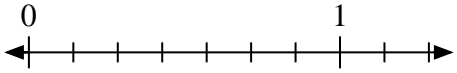

Mark the location of $^{7}/_{7}$

6)

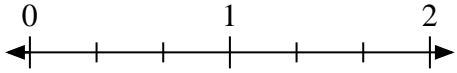

Mark the location of $^{0}/_{3}$

7)

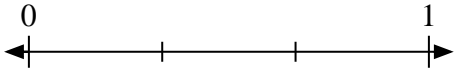

Mark the location of $^{2}/_{3}$

8)

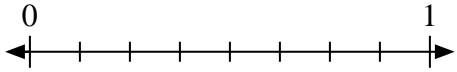

Mark the location of $^{3}/_{8}$

9)

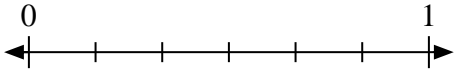

Mark the location of $^{2}/_{6}$

10)

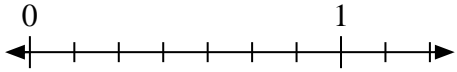

Mark the location of $^{0}/_{7}$

11)

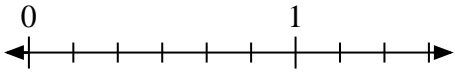

Mark the location of $^{3}/_{6}$

12)

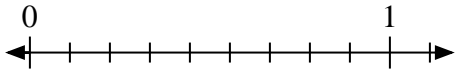

Mark the location of $^{8}/_{9}$

13)

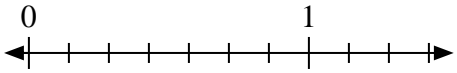

Mark the location of $^{6}/_{7}$

14)

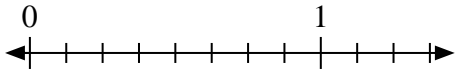

Mark the location of $^{5}/_{8}$

15)

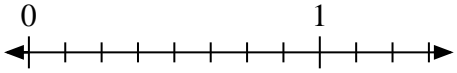

Mark the location of $^{8}/_{8}$

16)

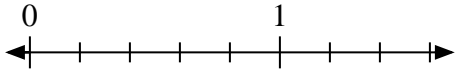

Mark the location of $^{4}/_{5}$

1-10	94	88	81	75	69	63	56	50	44	38
11-16	31	25	19	13	6	0				