Introducing Fractions

Finding Thirds

Shade **one third** of these shapes.

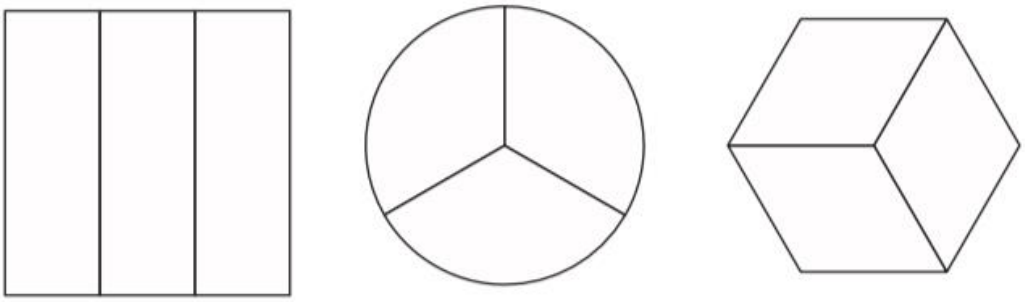

Shade **one third** of these shapes.

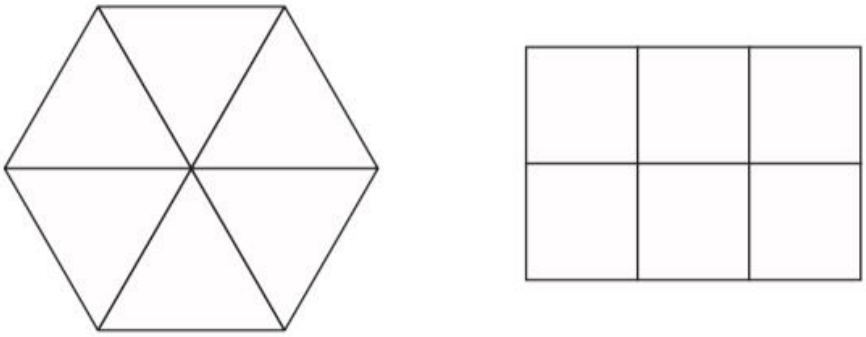

Find two ways to shade **one third** of this shape.

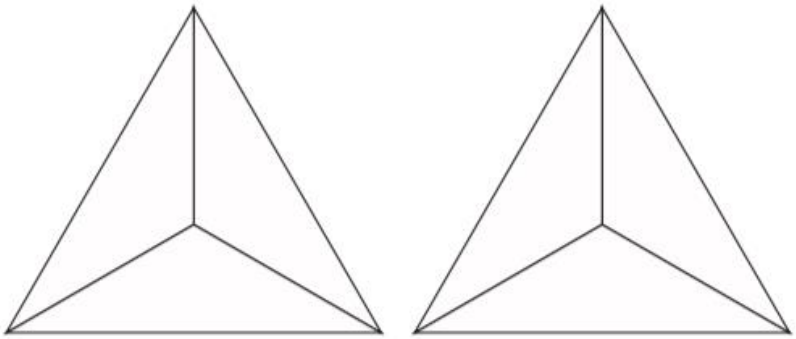

visit twinkl.com