Name: _____

Fifths

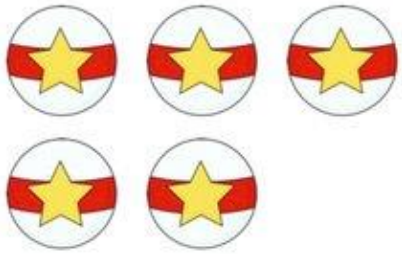

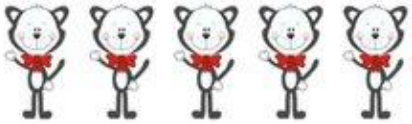

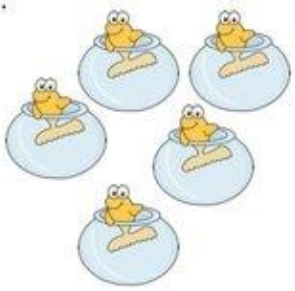

Directions: Circle 1/5 of each group. Write $\frac{1}{5}$ next to each object.

___ ___ ___

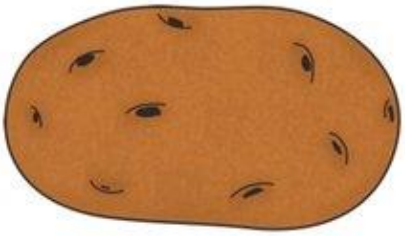

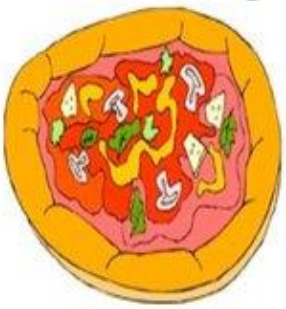

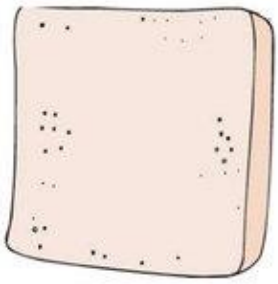

Directions: Cut each object into fifths to share. Write $\frac{1}{5}$ next to each object.

___ ___ ___

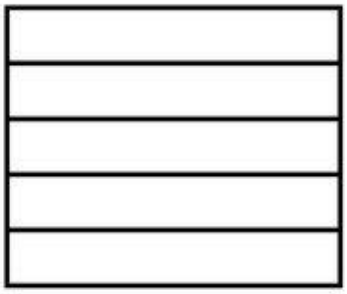

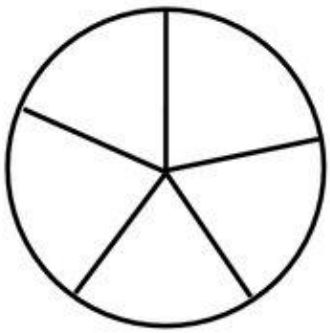

Directions: Color one fifth of each shape.

© www.HaveFunTeaching.com