Name: _____

Fractions of Shapes

Tell what fraction of each shape is shaded.

a.

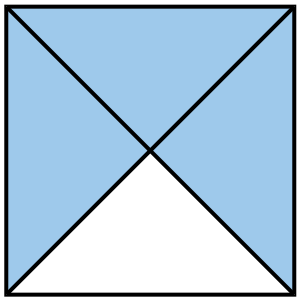

b.

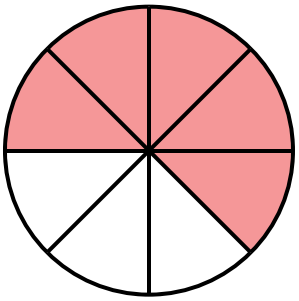

c.

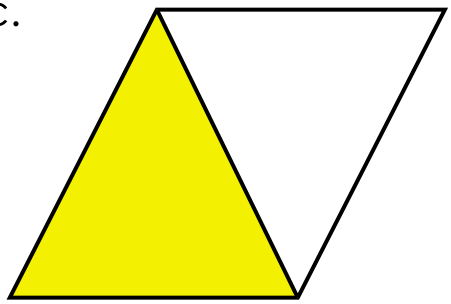

d.

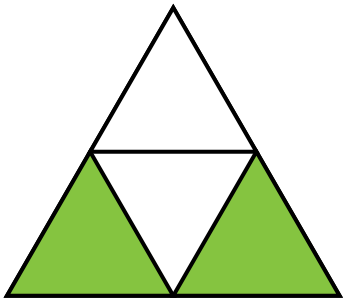

e.

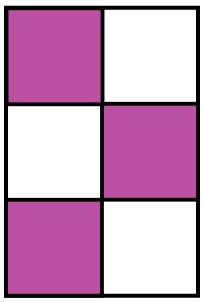

f.

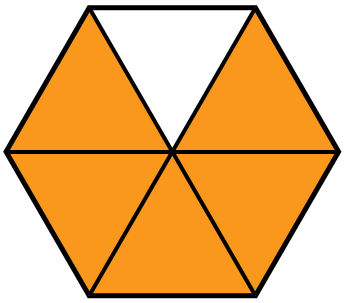

g.

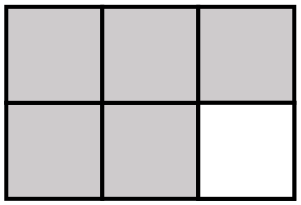

h.

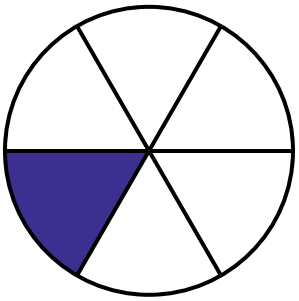

i.

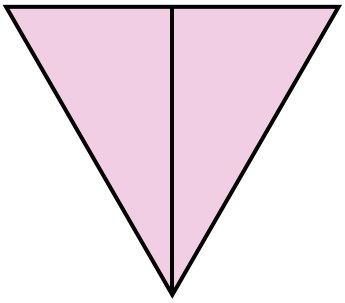

j.

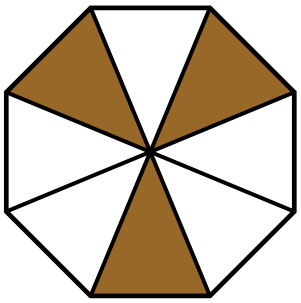

k.

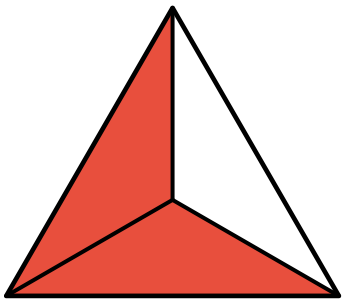

l.

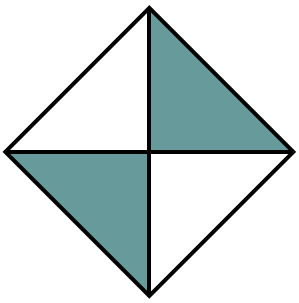

ANSWER KEY

Fractions of Shapes

Tell what fraction of each shape is shaded.

a.

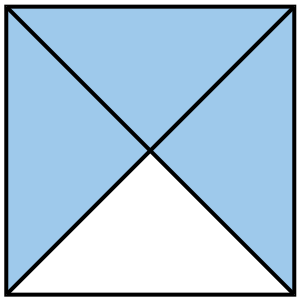

$\frac{3}{4}$

b.

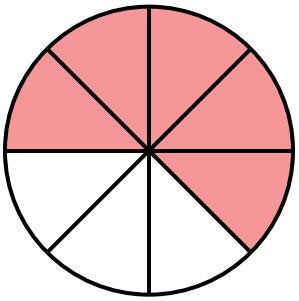

$\frac{5}{8}$

c.

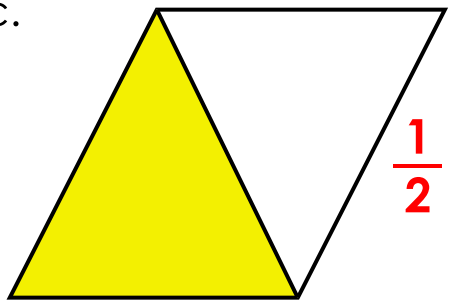

$\frac{1}{2}$

d.

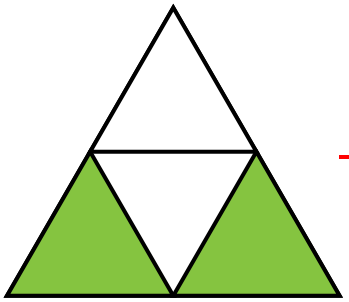

$\frac{2}{4}$

e.

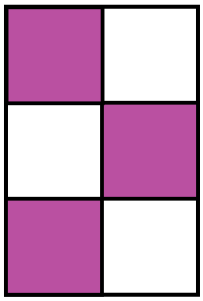

$\frac{3}{6}$

f.

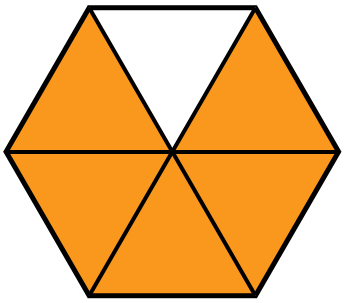

$\frac{5}{6}$

g.

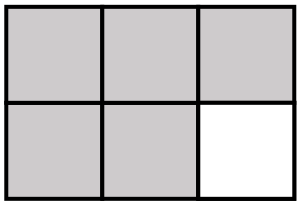

$\frac{5}{6}$

h.

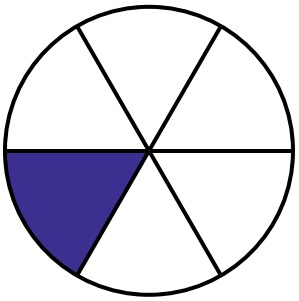

$\frac{1}{6}$

i.

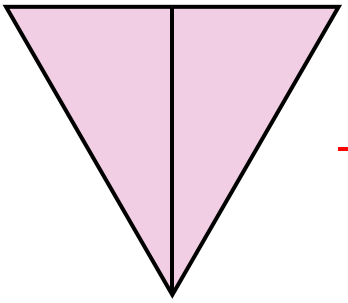

$\frac{2}{2}$

j.

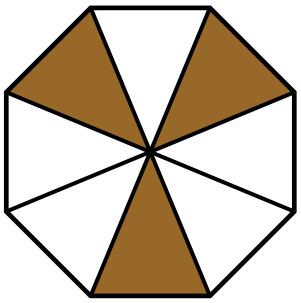

$\frac{3}{8}$

k.

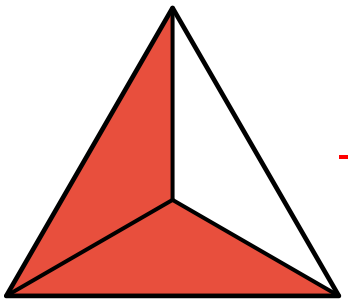

$\frac{2}{3}$

l.

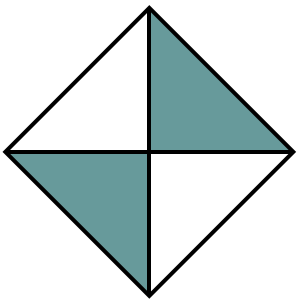

$\frac{2}{4}$