Find the change

Can you find the change from 20p?

20p	−	5p	=	15P
20p	−	2p	=	
20p	−	7p	=	
20p	−	1p	=	
20p	−	9p	=	
20p	−	3p	=	
20p	−	6p	=	
20p	−	8p	=	

Self-assess your work today. Colour in one of the faces.			

Teacher assessment of your work	