Quelle heure et-il?

Draw the time on each clock.

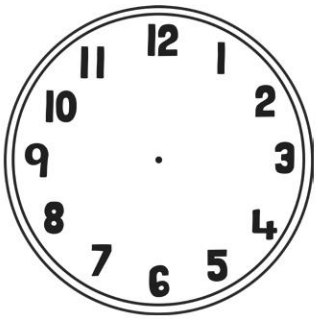

Il est neuf heures.

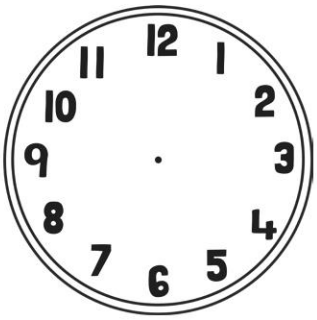

Il est trois heures.

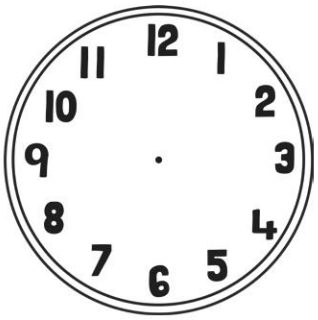

Il est cinq heures.

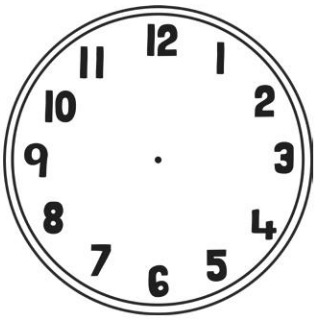

Il est deux heures.

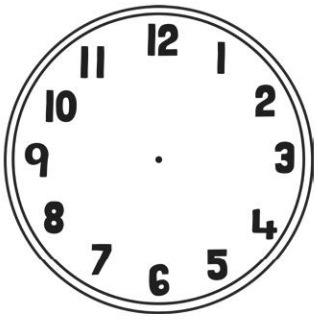

Il est sept heures.

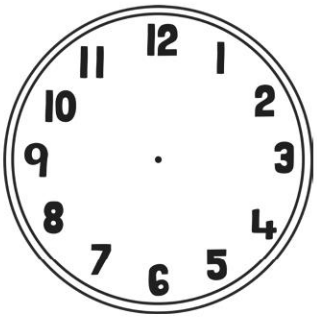

Il est huit heures.

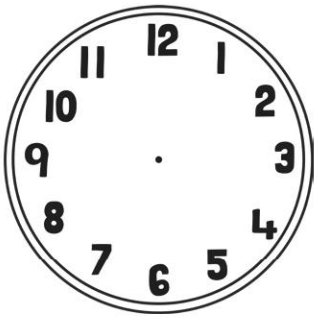

Il est dix heures.

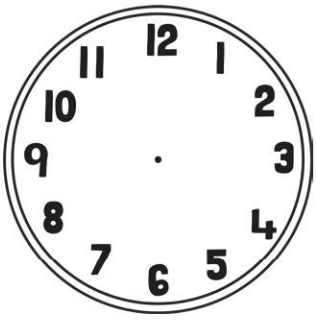

Il est une heure.

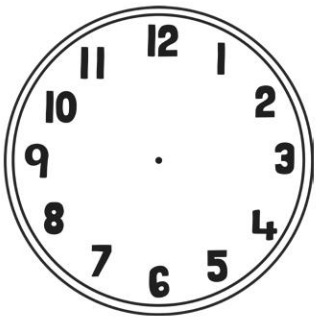

Il est quatre heures.

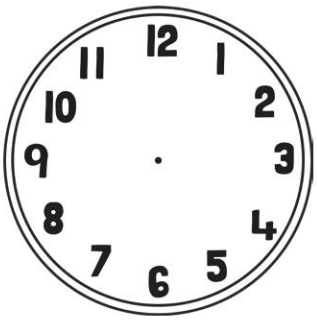

Il est onze heures.

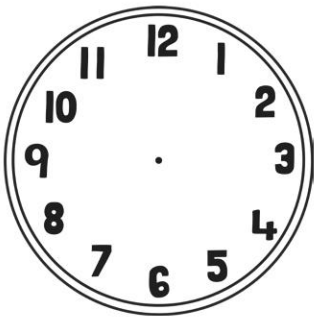

Il est six heures.

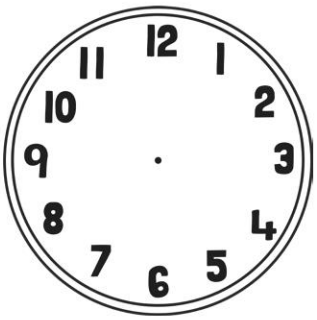

Il est minuit/midi.