Thursday 4th February 2021

I can write fractions of shapes

Beside each shape, write down the fraction that has been coloured. First, count the number of pieces that the shape has been cut into. This will be the bottom number of your fraction. Then, count the number of coloured pieces. This will be the top number of your fraction

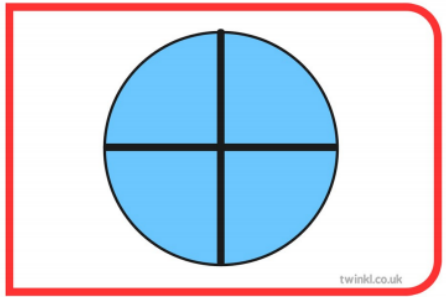

$\frac{4}{4}$

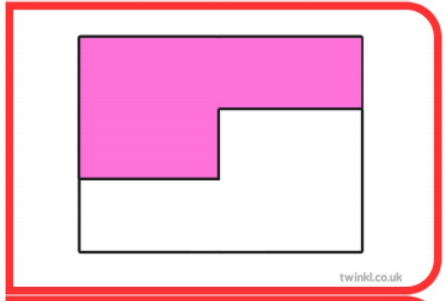

$\frac{\quad}{2}$

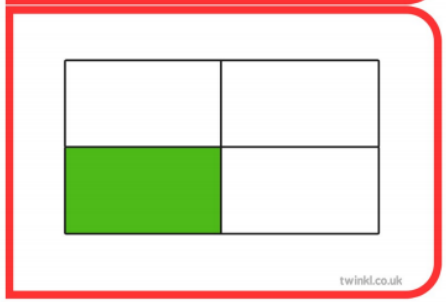

$\frac{\quad}{\quad}$

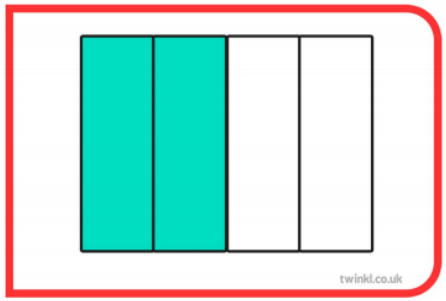

$\frac{\quad}{\quad}$

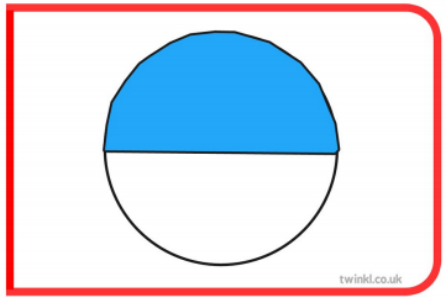

$\frac{\quad}{\quad}$

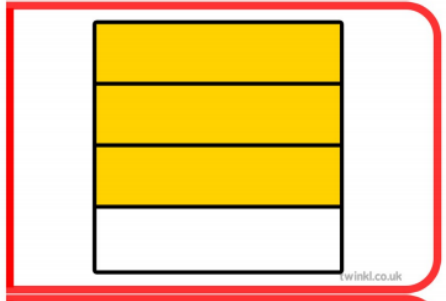

$\frac{\quad}{\quad}$

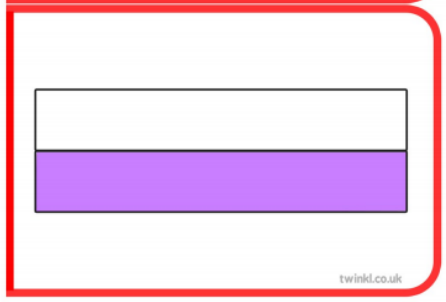

$\frac{\quad}{\quad}$

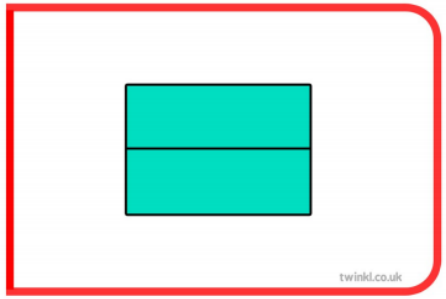

$\frac{\quad}{\quad}$