Analogue Time – Half Past

What's the time?

Draw hands on the clocks to show the time. Remember to draw a short hand to show hours and a long hand to show minutes. Try to point the hands as accurately as you can.

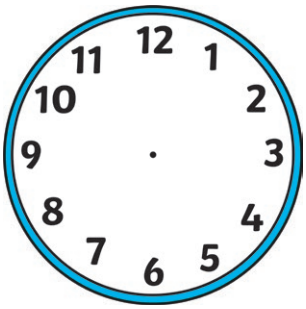
half past 2

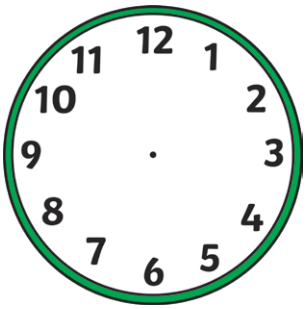
half past 5

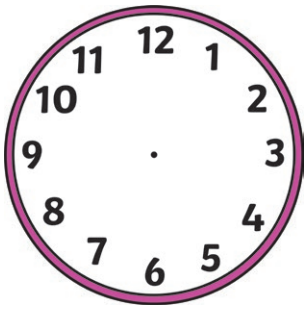
half past 10

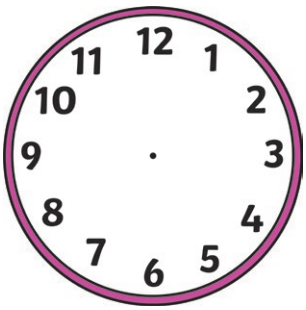
half past 8

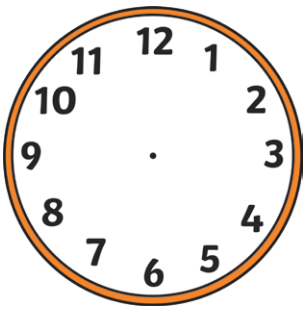
half past 12

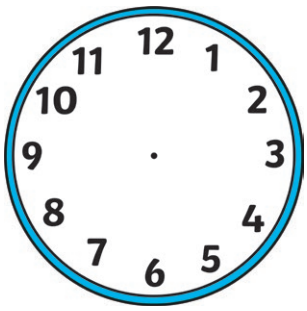
half past 3

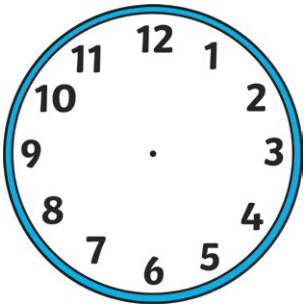
half past 9

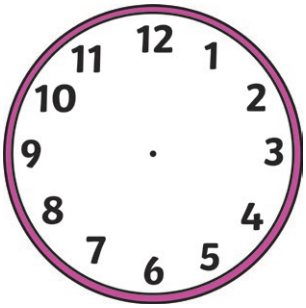
half past 7

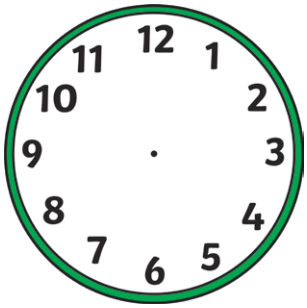
half past 1

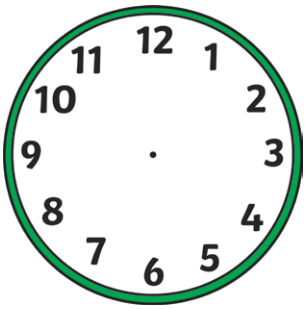
half past 4

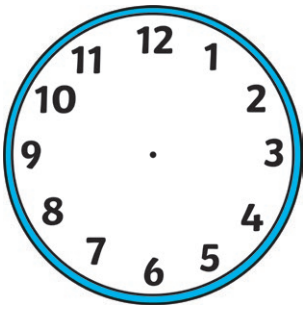
half past 11

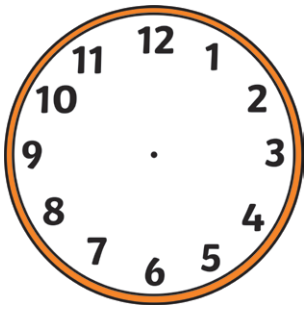
half past 6

Analogue Time – Half Past **Answers**

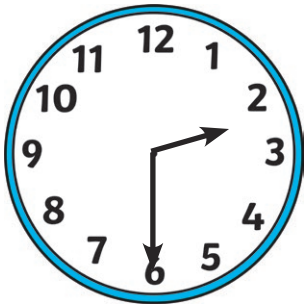
half past 2

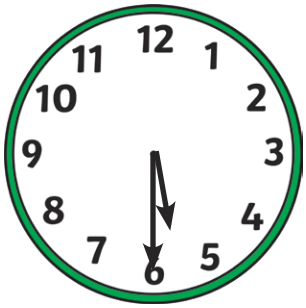
half past 5

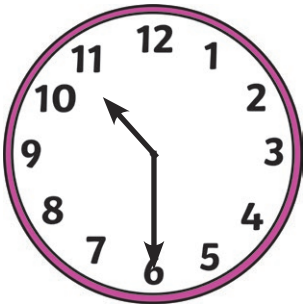
half past 10

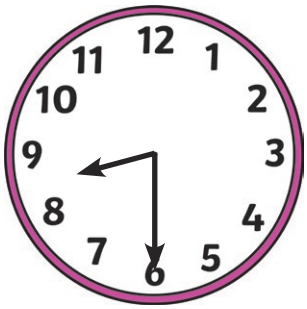
half past 8

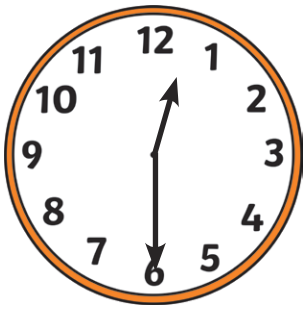
half past 12

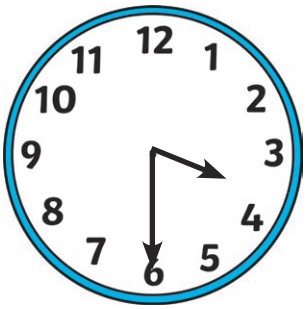
half past 3

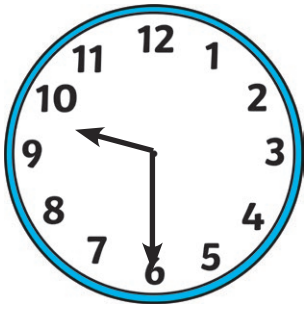
half past 9

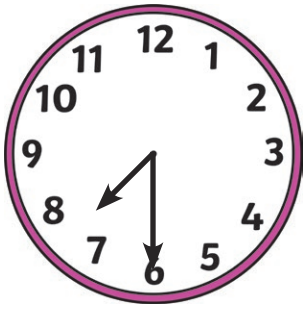
half past 7

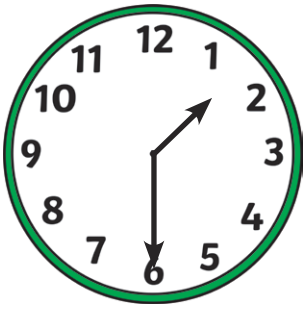
half past 1

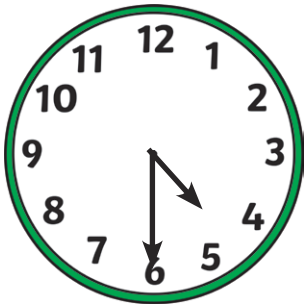
half past 4

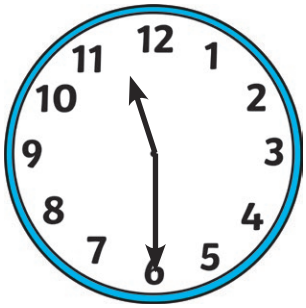
half past 11

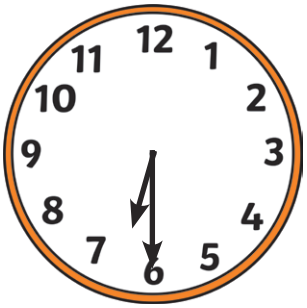
half past 6