Ladybird Halving to 10

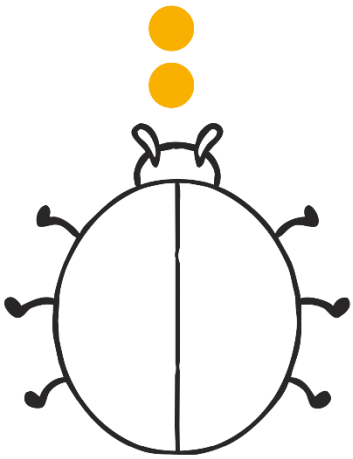

Half of 2 is _____

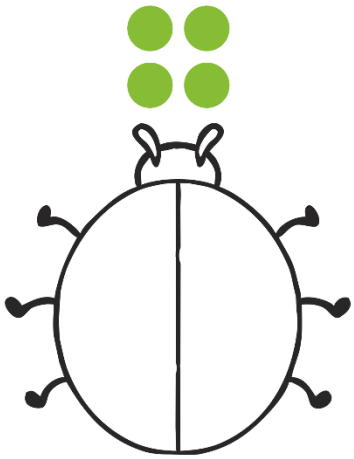

Half of 4 is _____

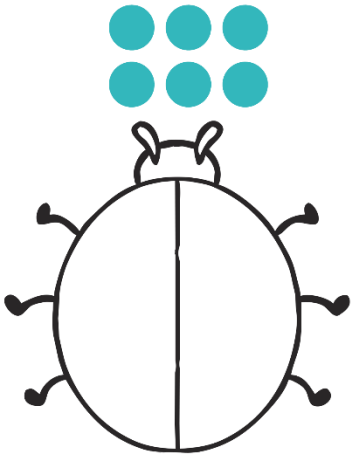

Half of 6 is _____

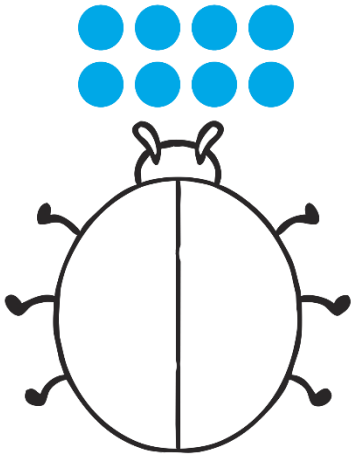

Half of 8 is _____

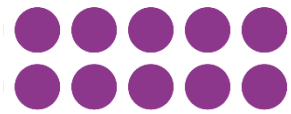

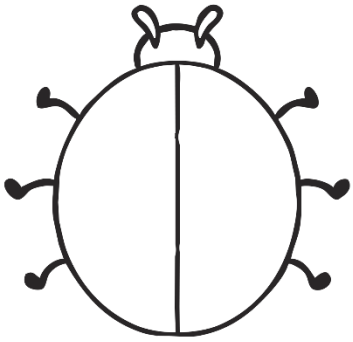

Half of 10 is _____

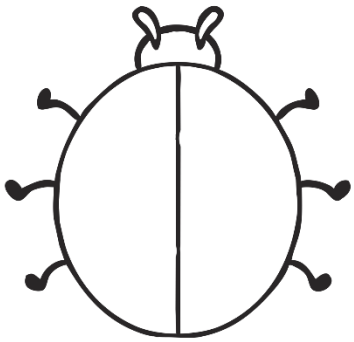

Ladybird Halving to 20

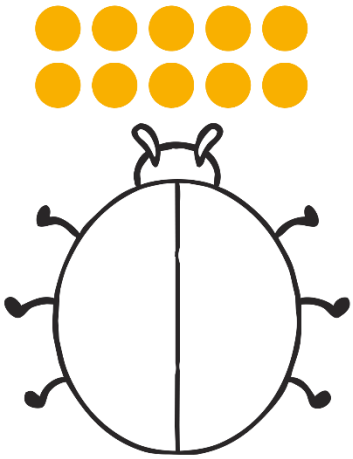

Half of 10 is _____

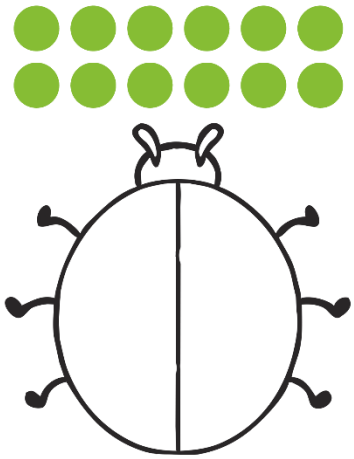

Half of 12 is _____

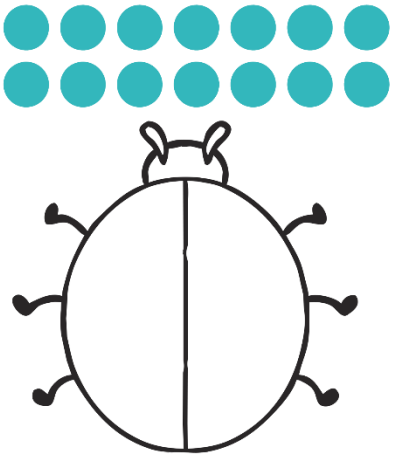

Half of 14 is _____

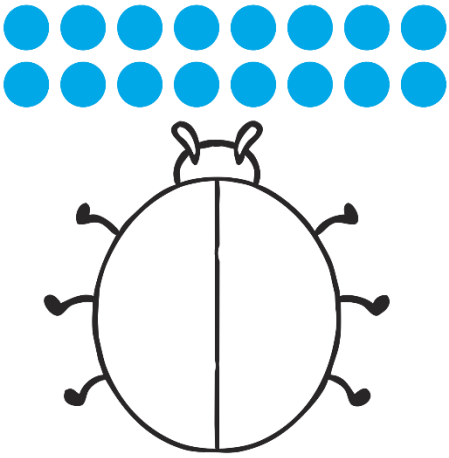

Half of 16 is _____

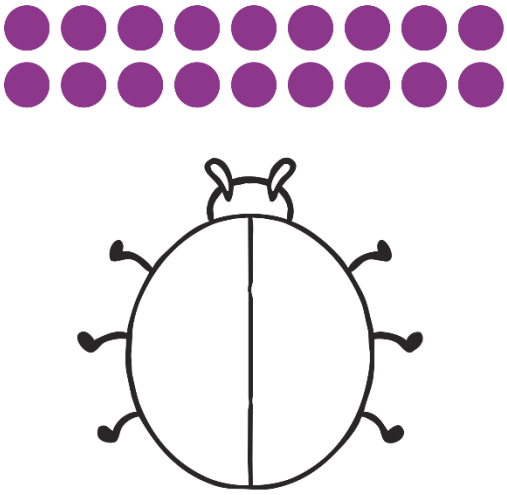

Half of 18 is _____

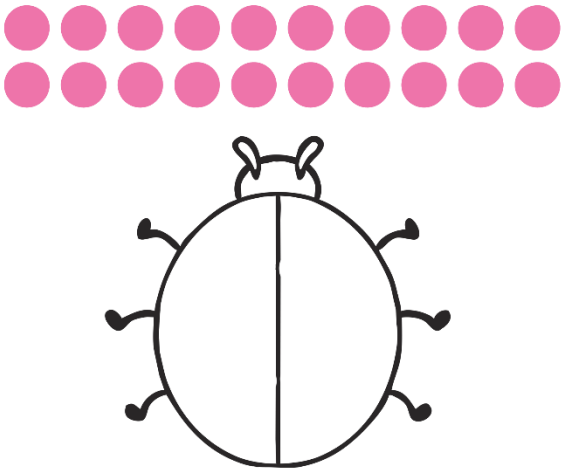

Half of 20 is _____