Rectilinear Areas

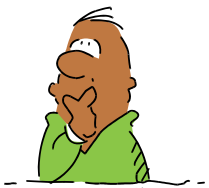

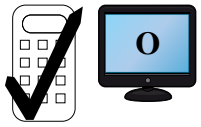

A). Find the area of these shapes. You have seen them all before.
Remember to give the units for each answer.

1). 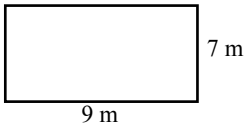

2). 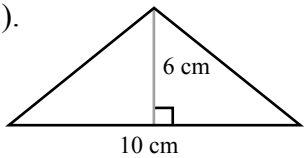

3). 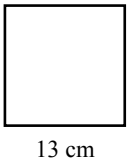

4). 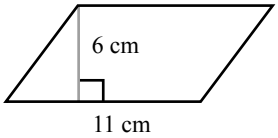

5). 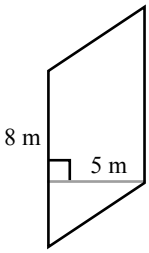

6). 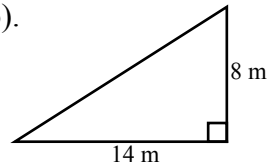

7). 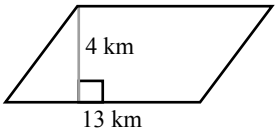

8). 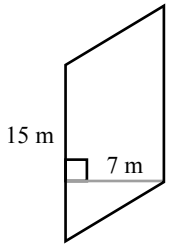

9). 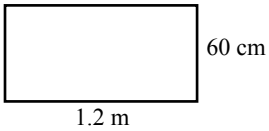

10). 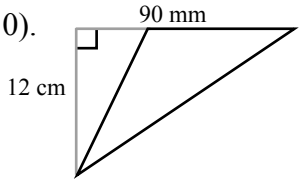

11). 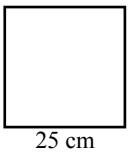

12). 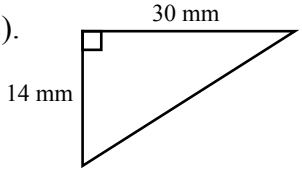

13). 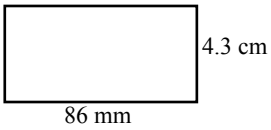

14). 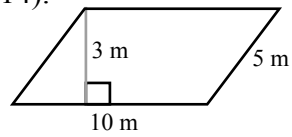

15). 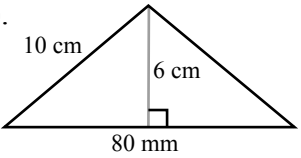

16). 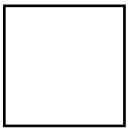

17). 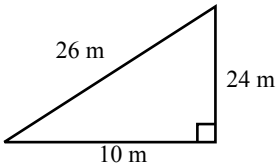

18). 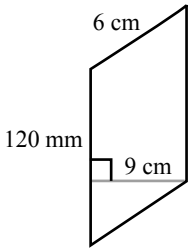

19). 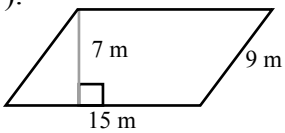

20). 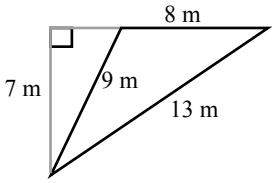

B). **The Rhombus and Kite**. Find the area of the following.

1). 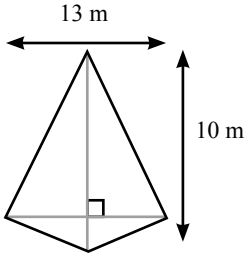

2). 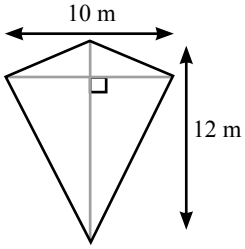

3). 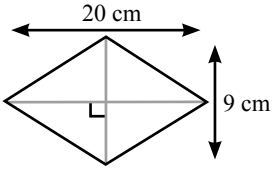

4). 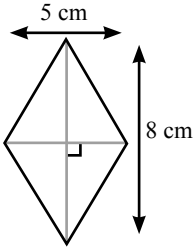

5). 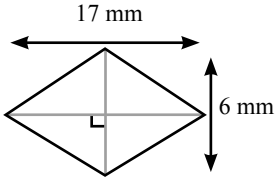

6). 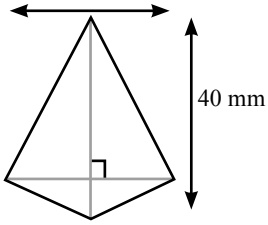

7). 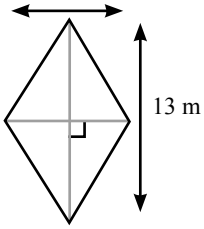

8). 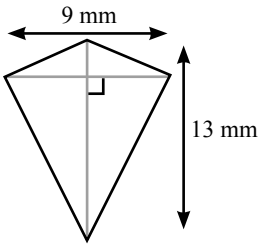

9). 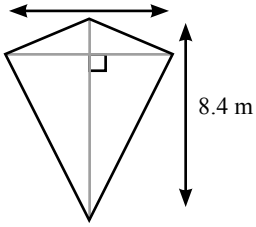

10). 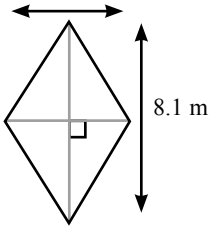

11). 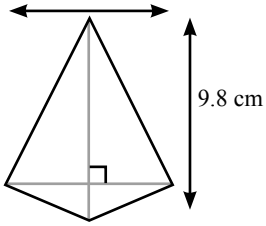

12). 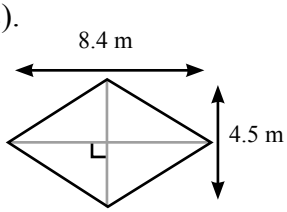