Nat 3 Ex 8

(Out of 16)

1)

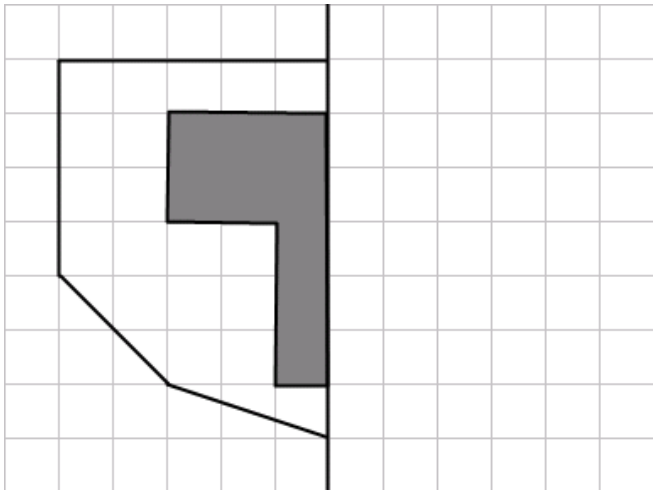

The badge of Greenfaulds Primary School is symmetrical.
   Copy and complete the badge so that the vertical line is a line of symmetry. (4)

2)

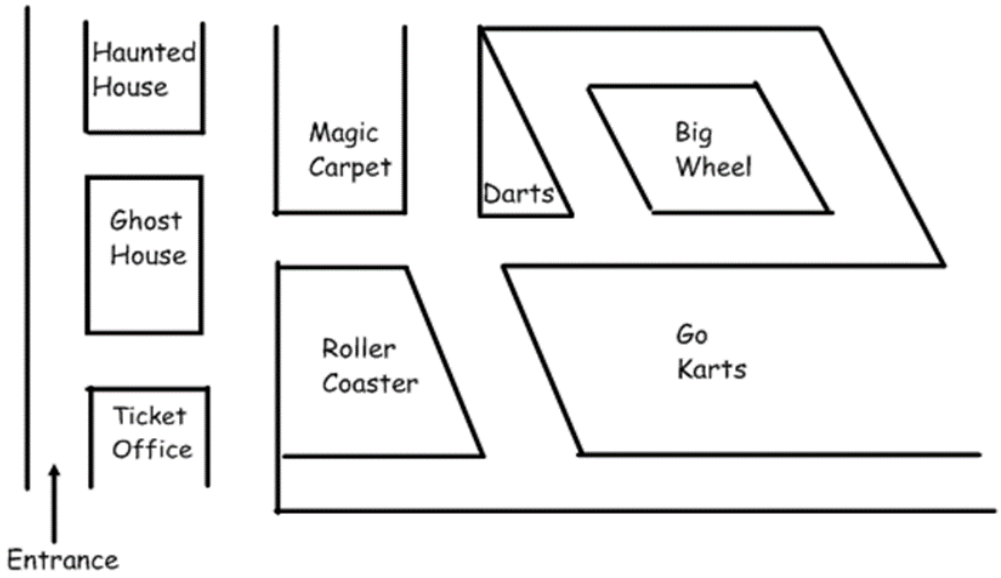

Here is a plan of D & M's Funfair. After Carly passes the ticket office she takes the second turn on the right, then first on the right, then first left and goes on the ride on her right hand side.
   a) Draw Carly's route (3)

b) What ride did Carly go on? (1)

3)

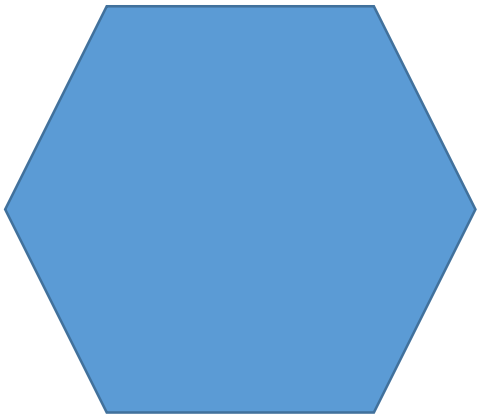

Draw in all the lines of symmetry

(3)

4) How many lines of symmetry do the following shapes have? (3)

a)

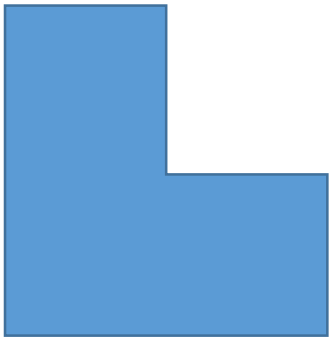

b)

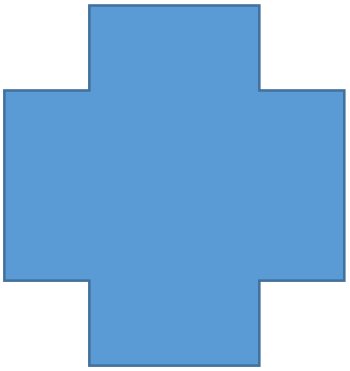

5) Make a tiling using the following shape.

(2)

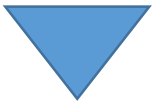