Nat 3 Ex 7

(Out of 21)

1)

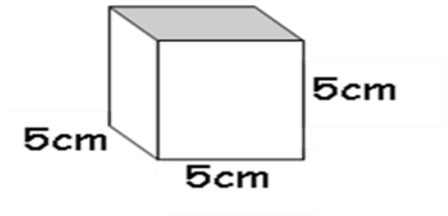

The diagram shows a cube with sides of 5cm. Calculate the volume. (3)

2)

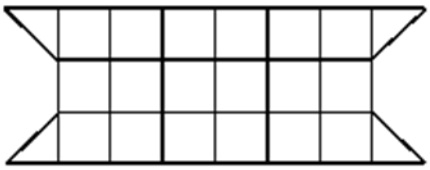

Find the area of the following shape (1)

3)

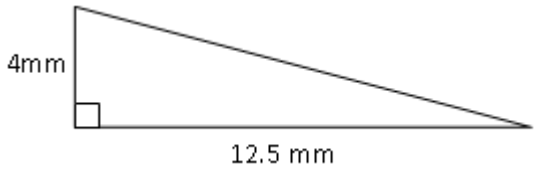

Calculate the area of the triangle (3)

4)

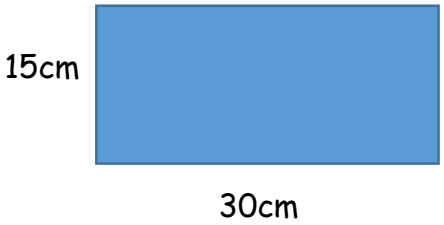

Shown is a rectangular picture frame.

Calculate a) the perimeter (2)

b) the area (3)

5)

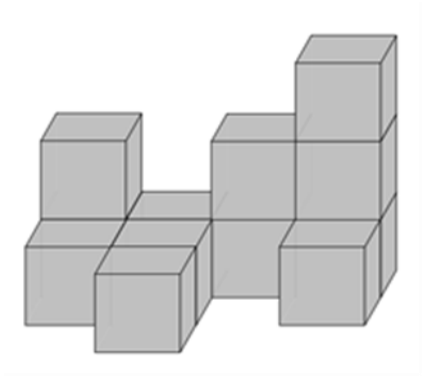

Find the volume of this shape each cube represents 1 cubic cm (2)

6)

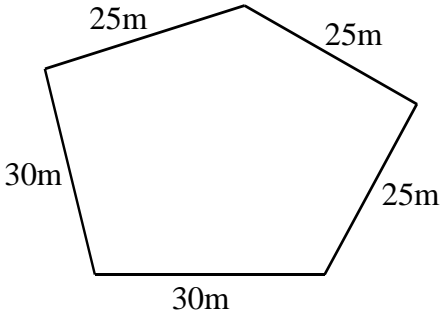

This is a sketch map of a school playground. Calculate the perimeter (2)

7)

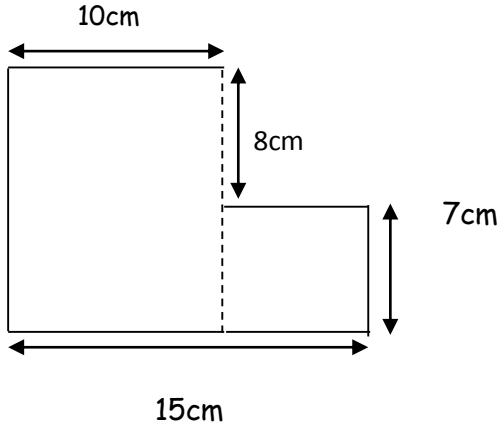

Calculate the area of this shape (5)

Perimeter, Area & Volume of a cuboid