National 4
Homework Exercise 10
Area

1. Complete all calculations below **without a calculator**. ***Show all working!***

   (a) 3.58 – 2.734 (b) 13.7 ÷ 4 (c) $\frac{3}{4}$ of 480g [4]

2.

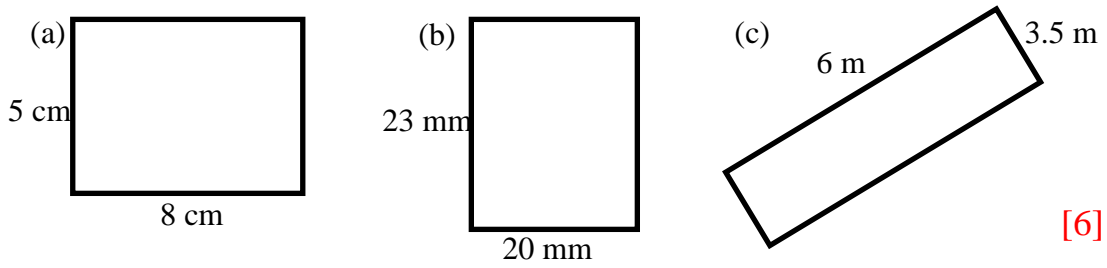

Calculate the area of each of the following rectangles:-
   (in each case, make a small "sketch" of the rectangle).

[6]

3.

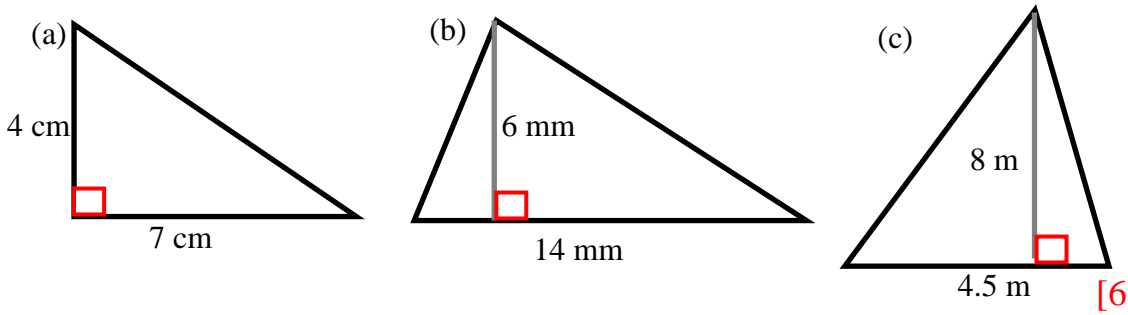

For the following triangles calculate the area, making a neat sketch of the shape:-

[6]

4.

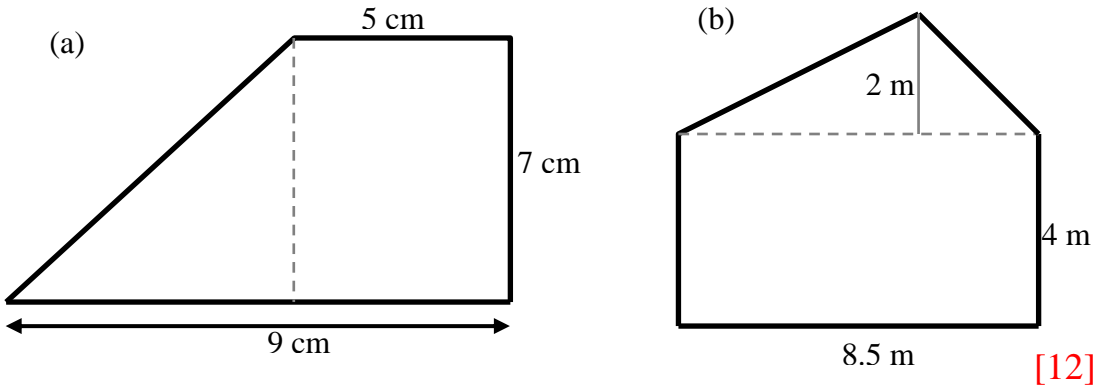

For each of the following shapes:- (i) Make a neat sketch
   (ii) Calculate the area of each part
   (iii) Calculate the total area of the shape.

[12]

5. The temperature recorded at 6 am in Aviemore was -15ºC.
   By 9 am, the temperature had risen to -7C.
   By how many degrees had the temperature risen? [2]