Ancient Egypt Landmarks

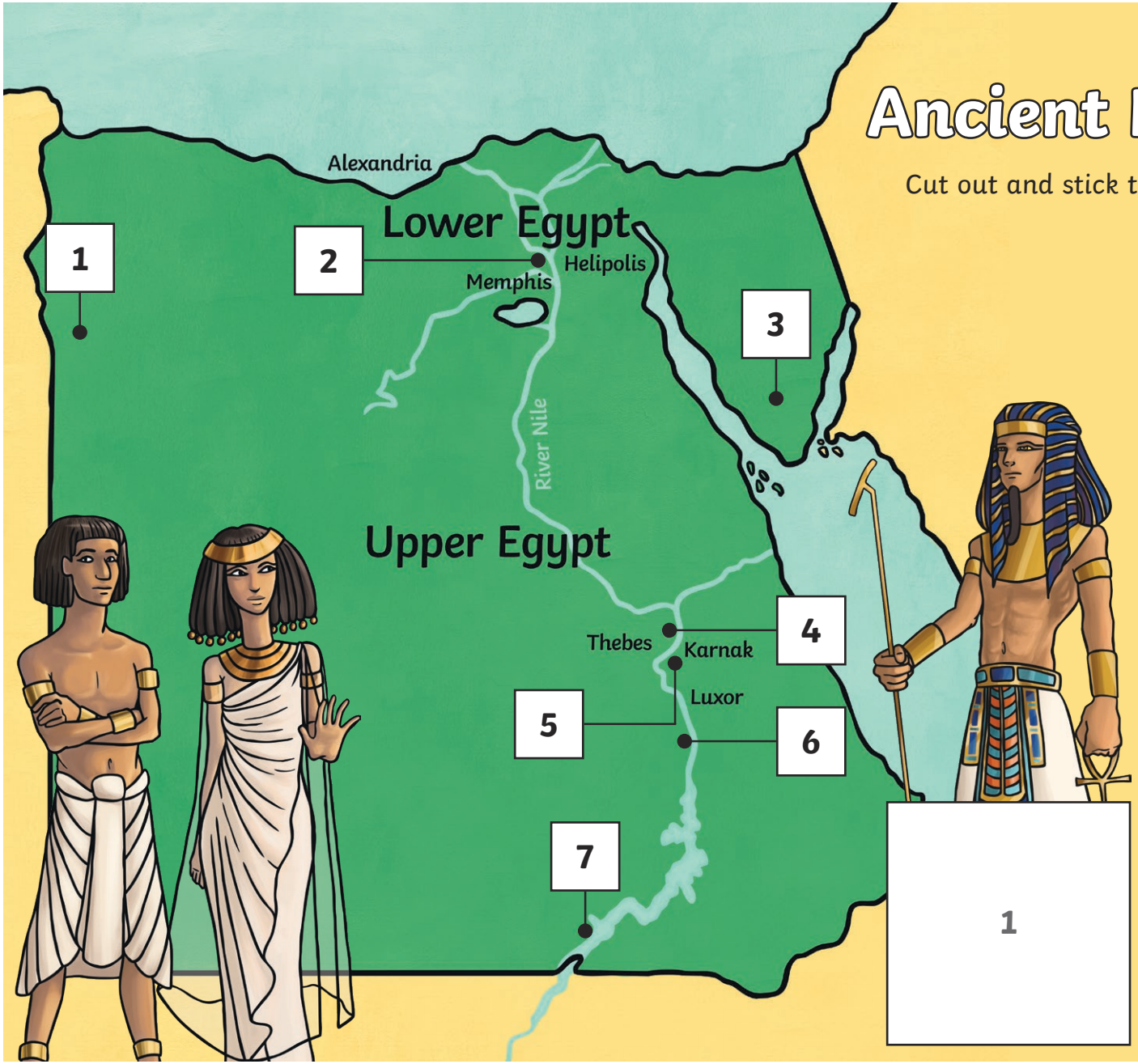

Cut out and stick the Ancient Egyptian landmarks on the map.

2	5
3	6
1	4
	7

visit twinkl.com

Ancient Egypt Landmarks

Cut out and stick the Ancient Egyptian landmarks on the map.

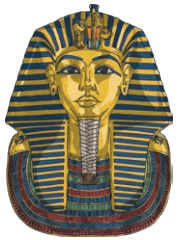

Valley of the Kings

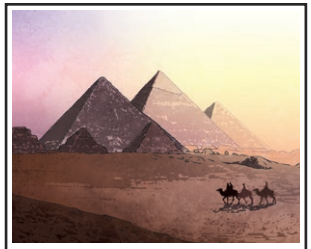

Pyramids of Giza

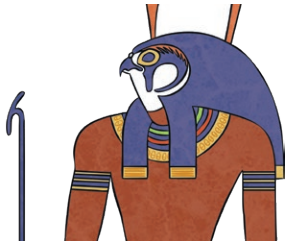

Temple of Horus

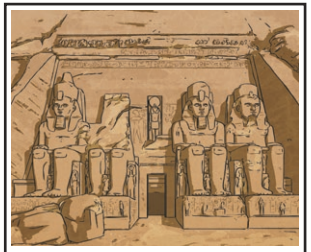

Abu Simbel

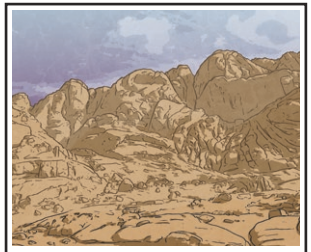

Mount Sinai

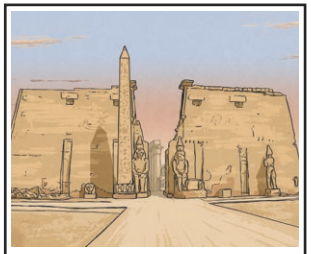

Temple of Luxor

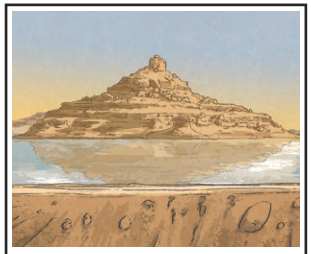

Siwa Oasis

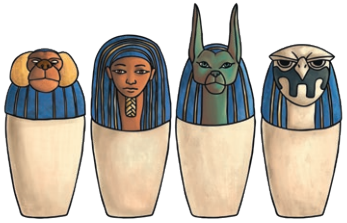

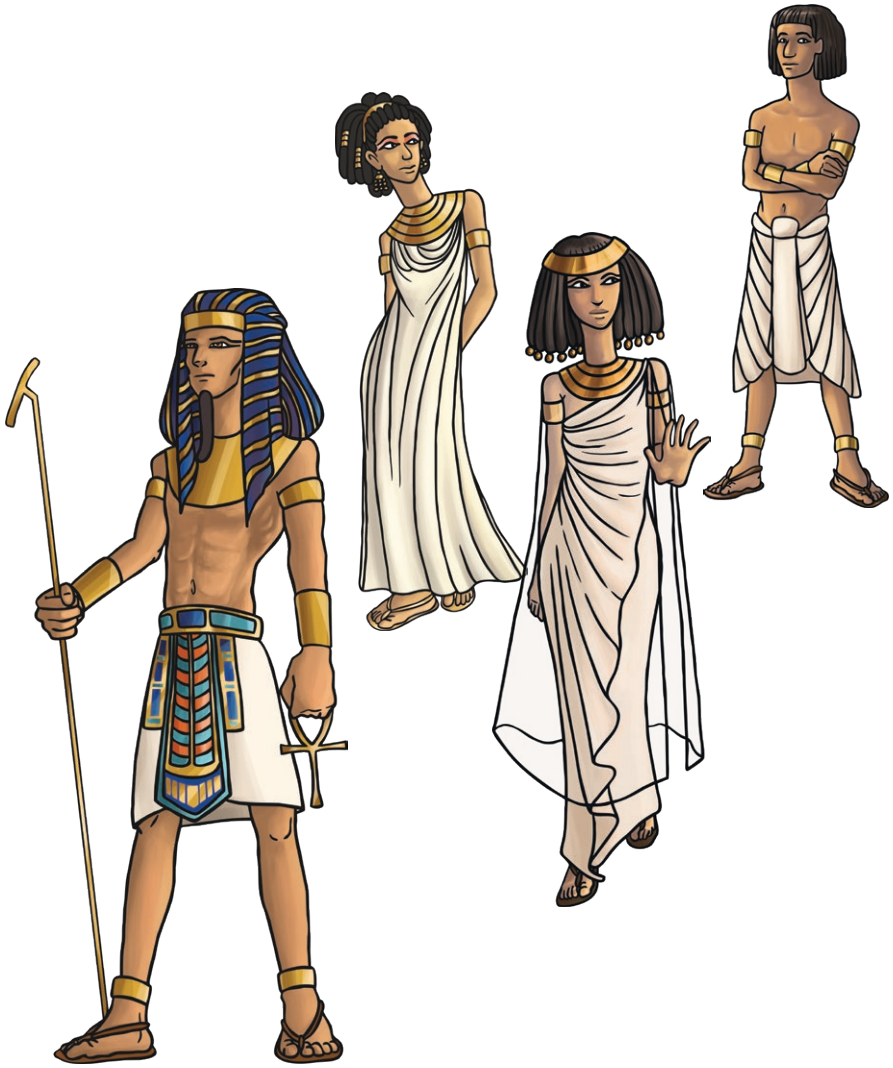

visit twinkl.com

Ancient Egypt Landmarks

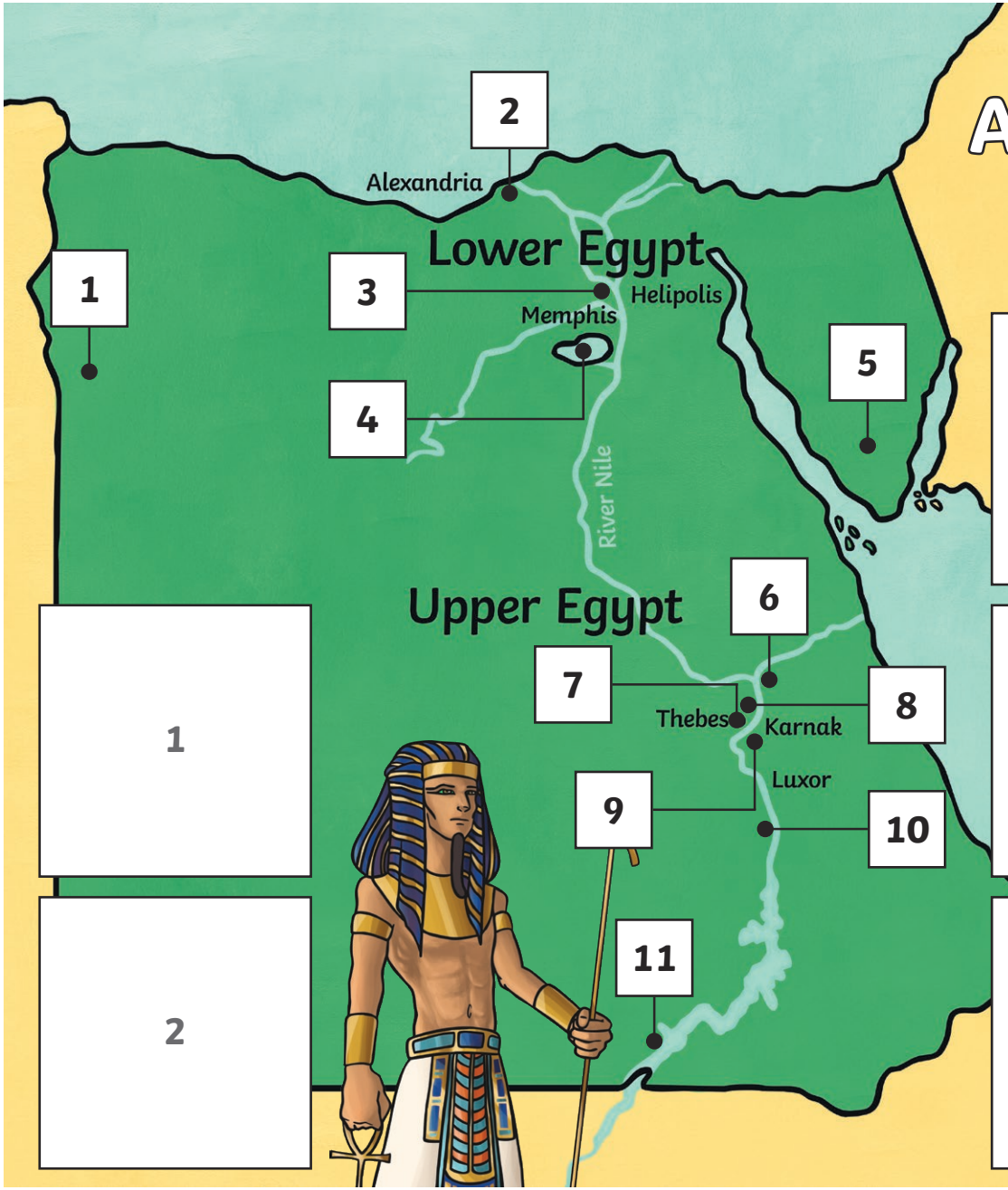

Cut out and stick the Ancient Egyptian landmarks on the map.

3	6	9
4	7	10
5	8	11

1	
2	

visit twinkl.com

Ancient Egypt Landmarks

Cut out and stick the Ancient Egyptian landmarks on the map.

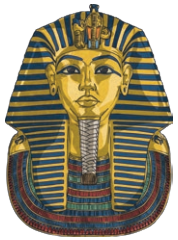

Valley of the Kings

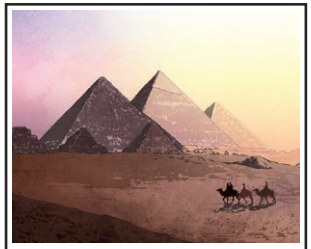

Pyramids of Giza

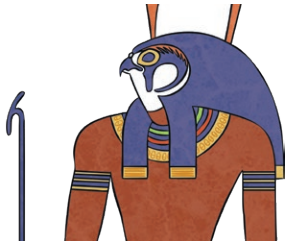

Temple of Horus

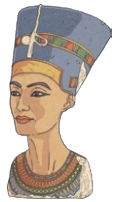

Valley of the Queens

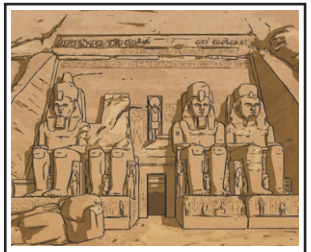

Abu Simbel

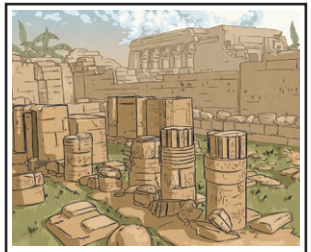

Qena

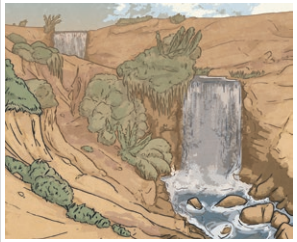

El Fayoum Oasis

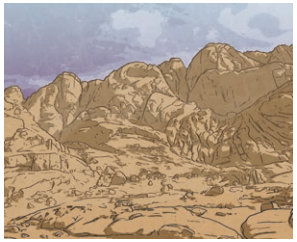

Mount Sinai

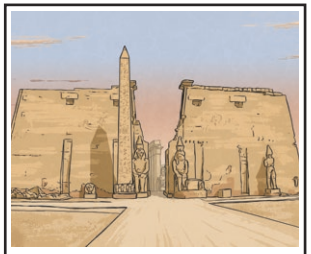

Temple of Luxor

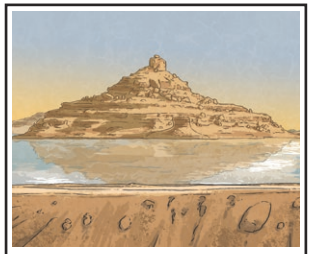

Siwa Oasis

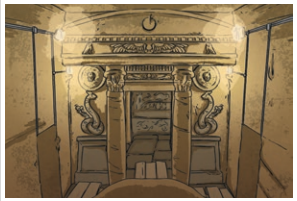

Catacombs of Kom El Shoqafa

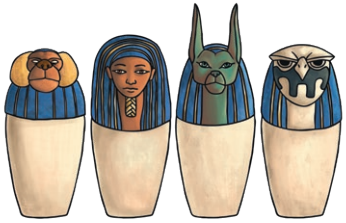

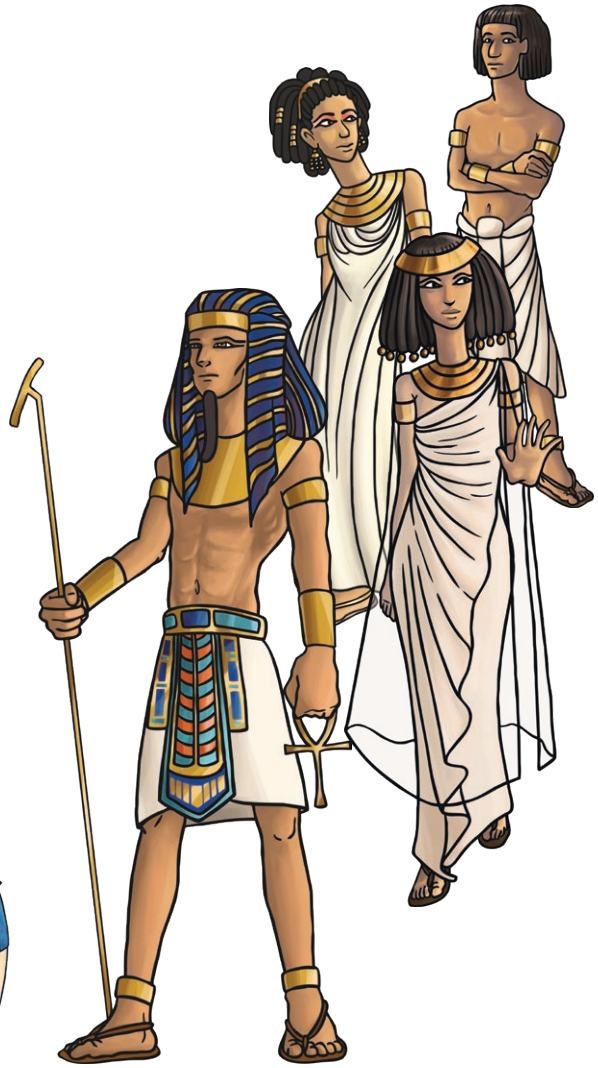

visit twinkl.com

Ancient Egypt Landmarks

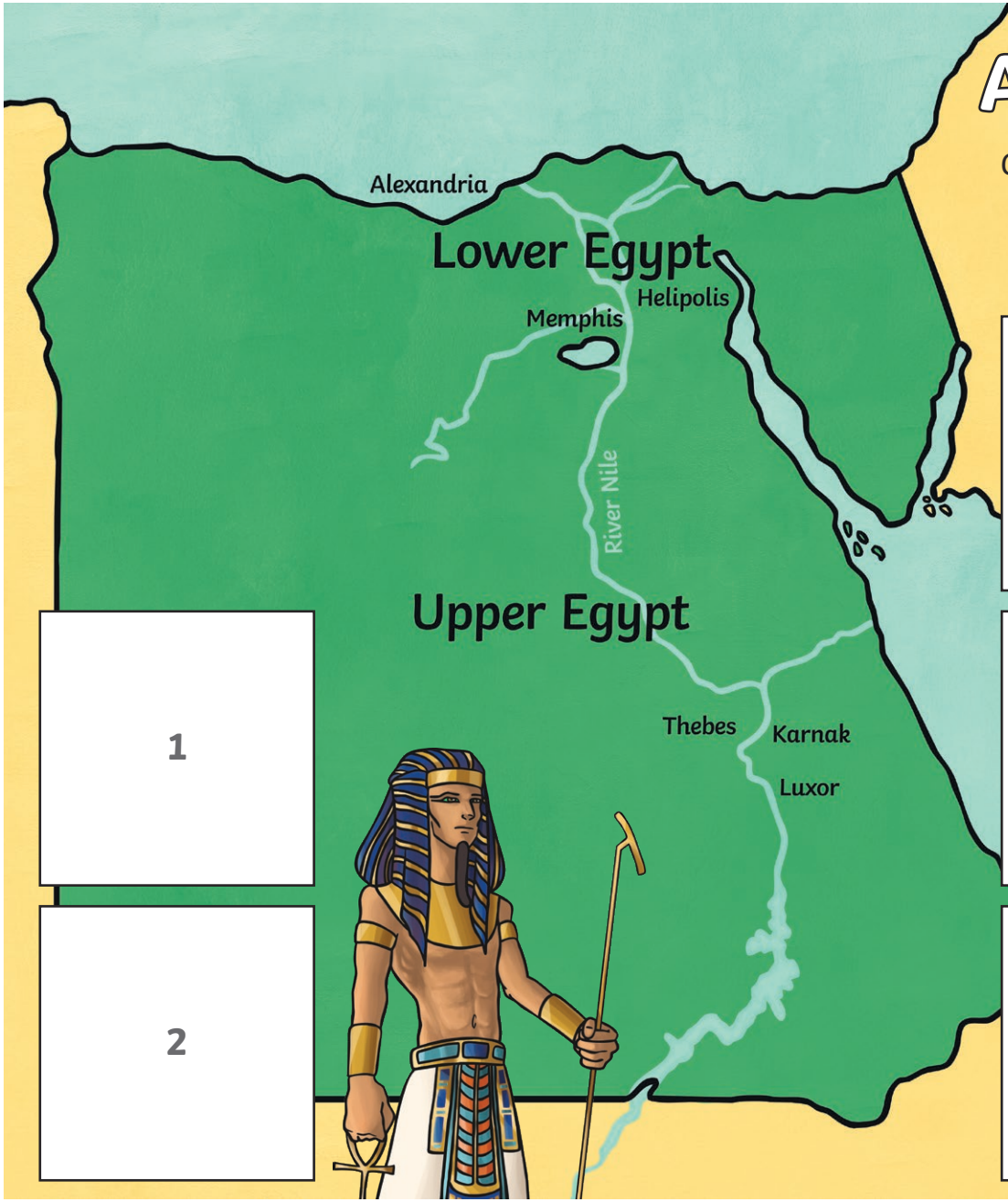

Cut out and stick the Ancient Egyptian landmarks on the map. You will need to research to find out where the landmarks need to go.

1	3	6	9
2	4	7	10
	5	8	11

visit twinkl.com

Ancient Egypt Landmarks

Cut out and stick the Ancient Egyptian landmarks on the map.

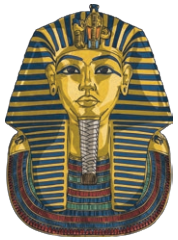

Valley of the Kings

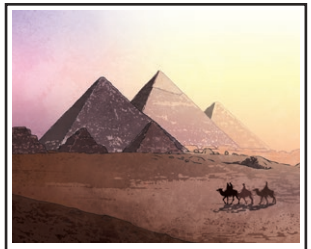

Pyramids of Giza

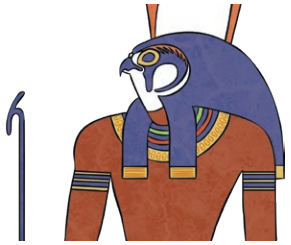

Temple of Horus

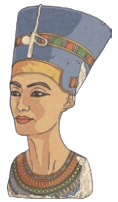

Valley of the Queens

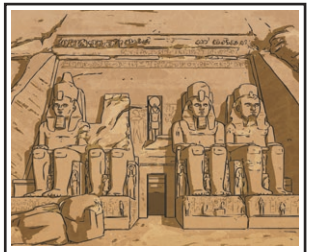

Abu Simbel

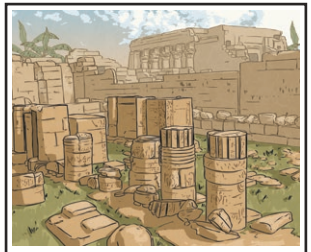

Qena

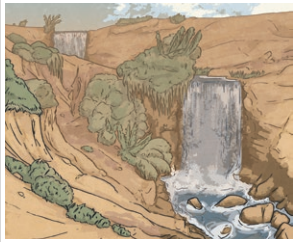

El Fayoum Oasis

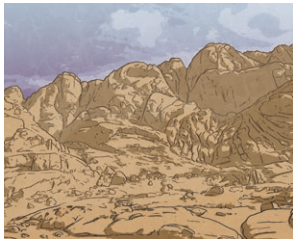

Mount Sinai

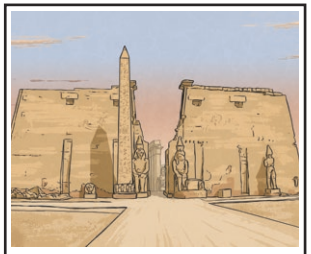

Temple of Luxor

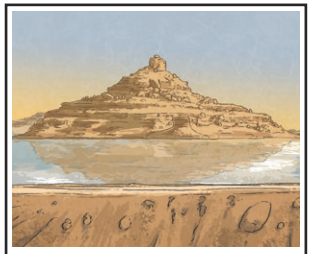

Siwa Oasis

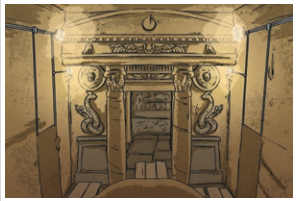

Catacombs of Kom El Shoqafa

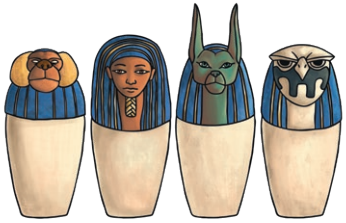

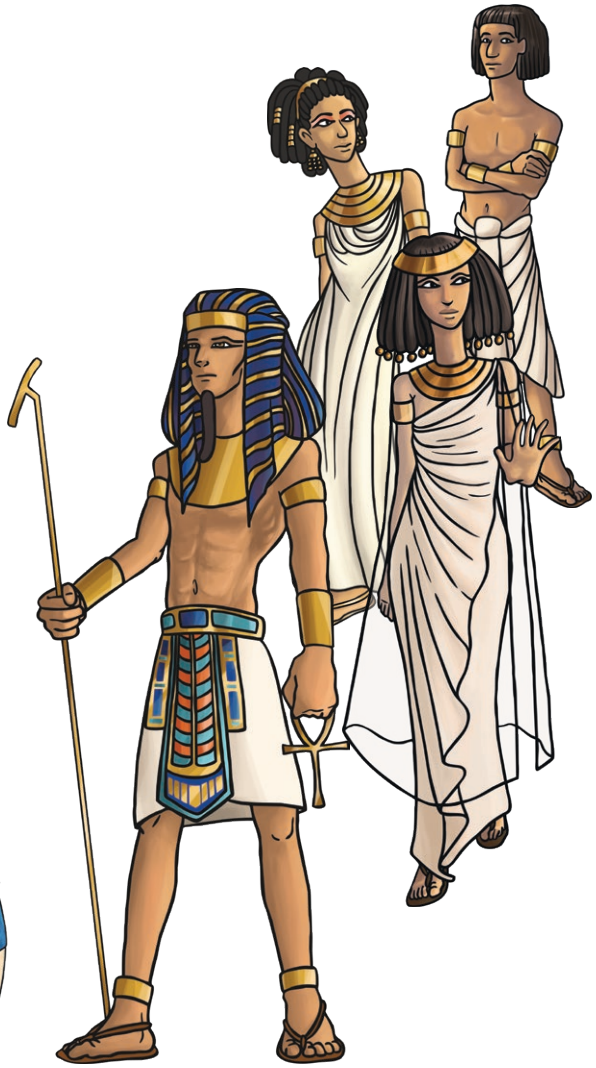

visit twinkl.com

Ancient Egypt Landmarks **Answers**

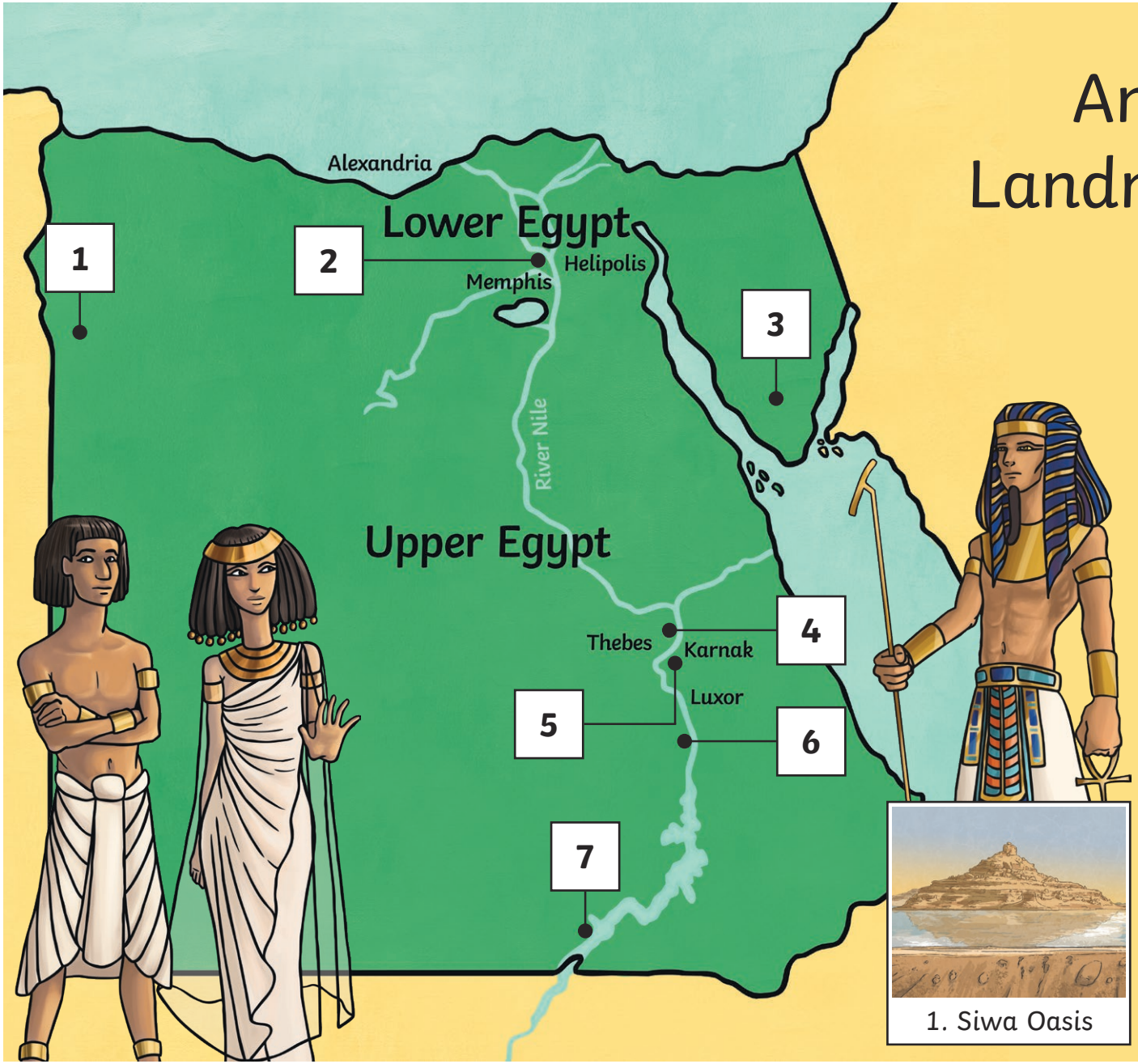

1.

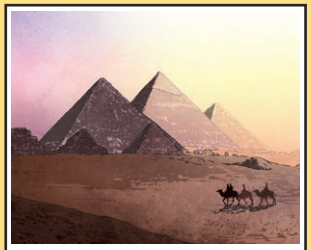

Siwa Oasis

2.

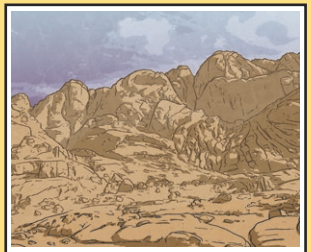

Pyramids of Giza

3.

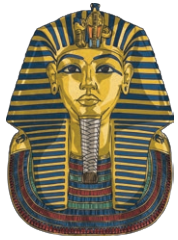

Mount Sinai

4.

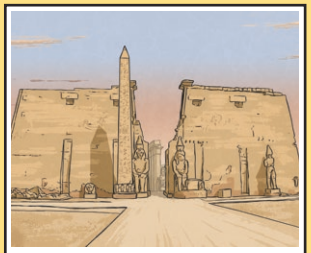

Valley of the Kings

5.

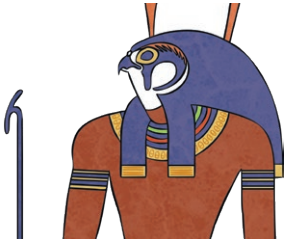

Temple of Luxor

6.

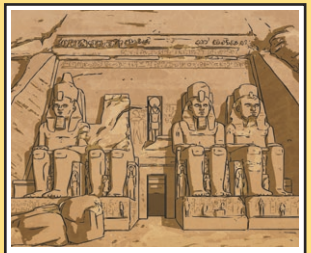

Temple of Horus

7. Abu Simbel

visit twinkl.com

Ancient Egypt Landmarks **Answers**

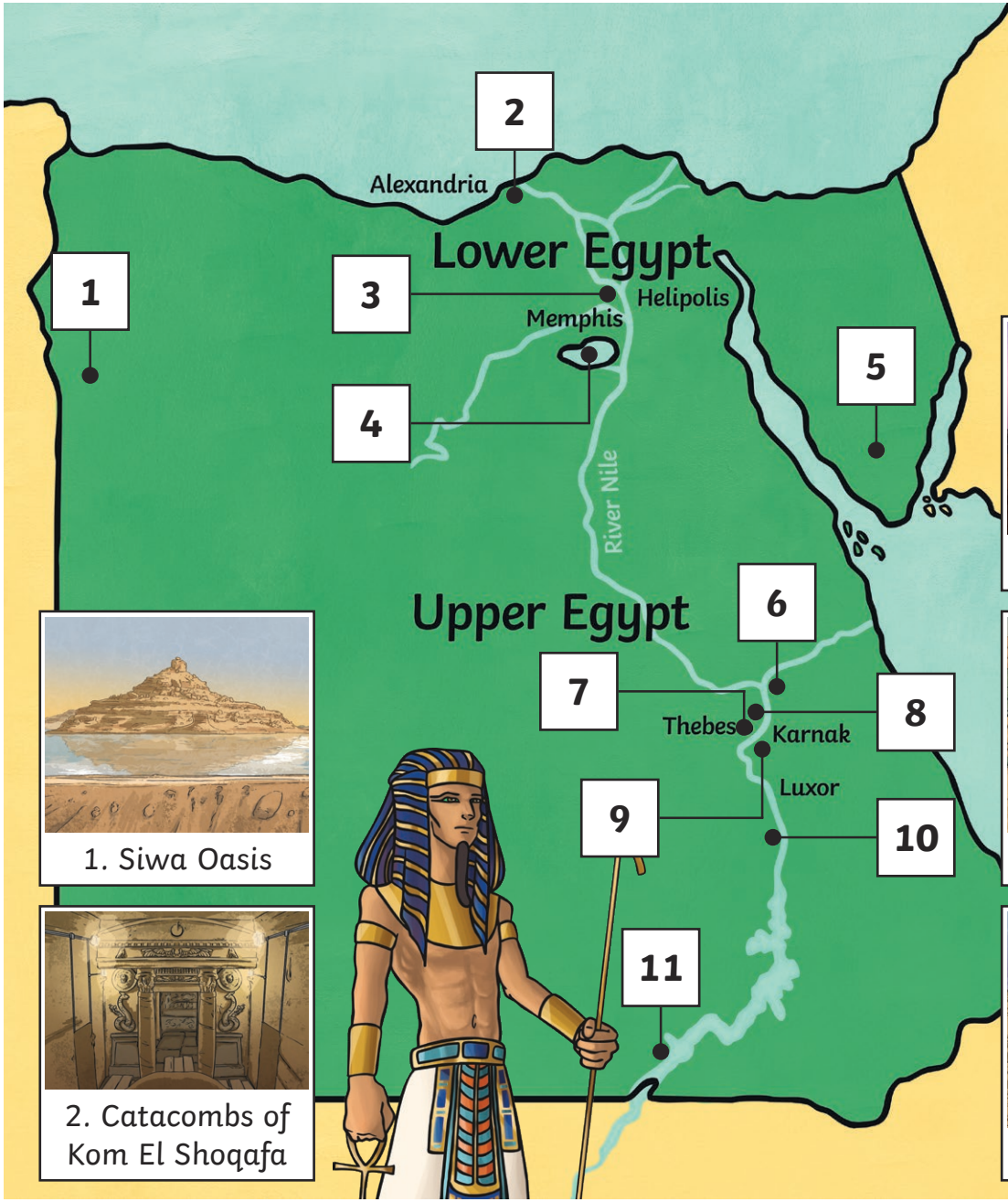

1. Siwa Oasis

2.

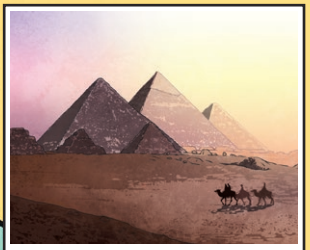

Catacombs of Kom El Shoqafa

3.

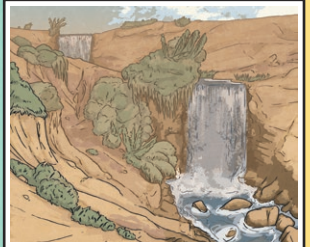

Pyramids of Giza

4.

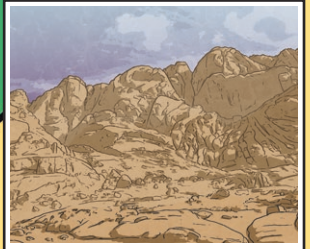

El Fayoum Oasis

5.

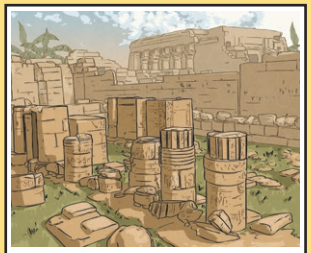

Mount Sinai

6.

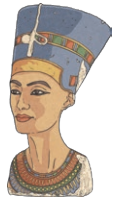

Qena

7.

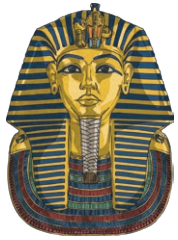

Valley of the Queens

8.

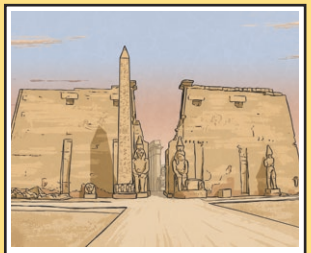

Valley of the Kings

9.

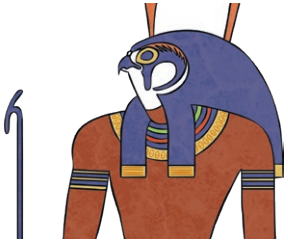

Temple of Luxor

10.

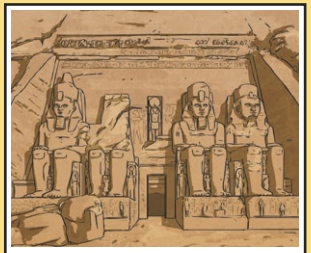

Temple of Horus

11. Abu Simbel

visit twinkl.com