Telling time - half hours

Grade 1 Time Worksheet

Write the time below each clock.

1.

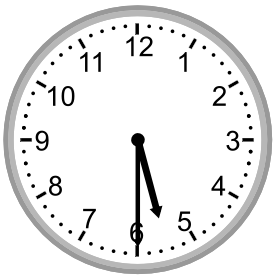

2.

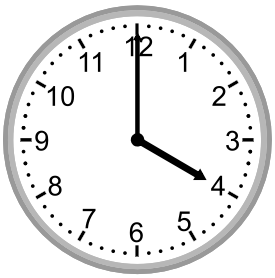

3.

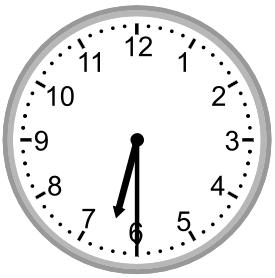

4.

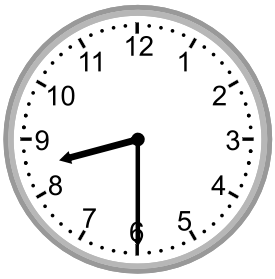

5.

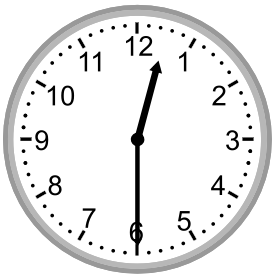

6.

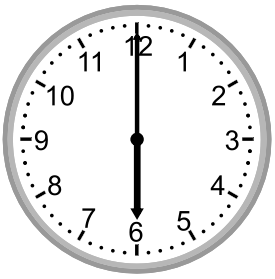

7.

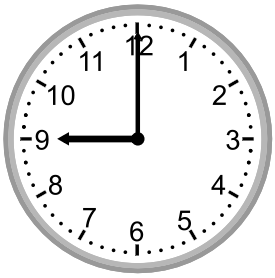

8.

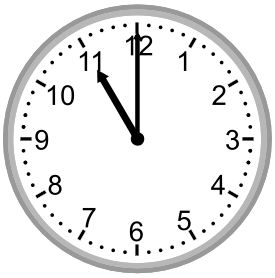

9.

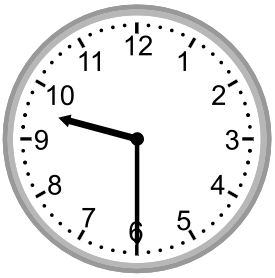

Telling time - half hours

Grade 1 Time Worksheet

Write the time below each clock.

1. 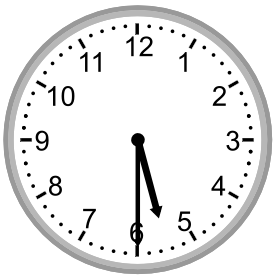

5:30

2. 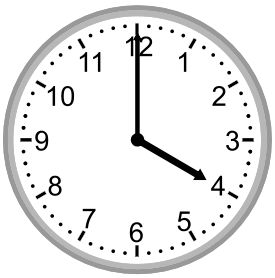

4:00

3. 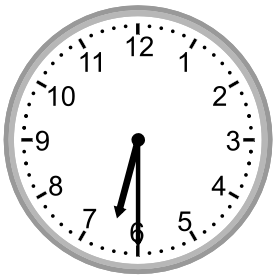

6:30

4. 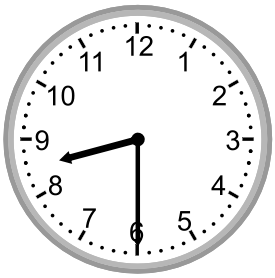

8:30

5. 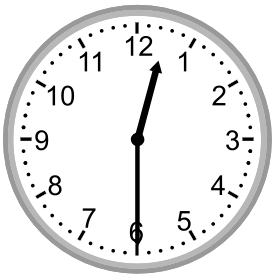

12:30

6. 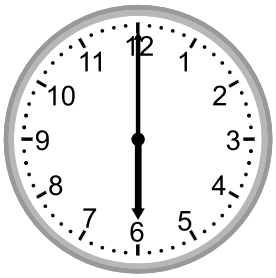

6:00

7. 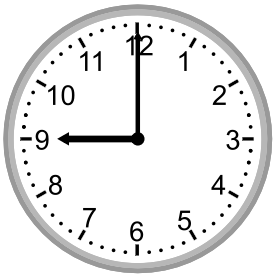

9:00

8. 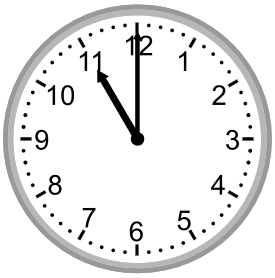

11:00

9. 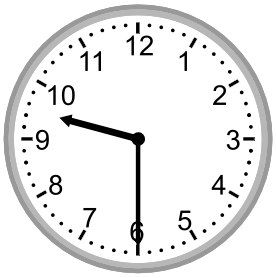

9:30