Telling time - half hours

Grade 1 Time Worksheet

Write the time below each clock.

1.

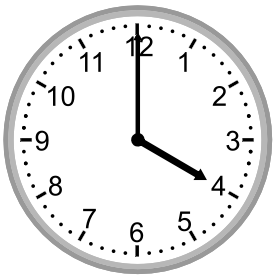

2.

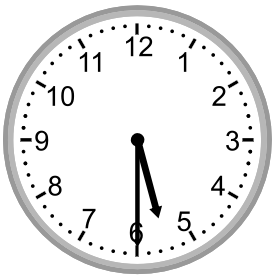

3.

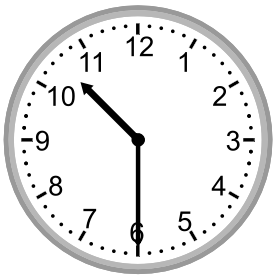

4.

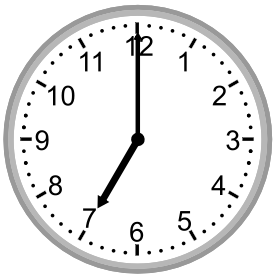

5.

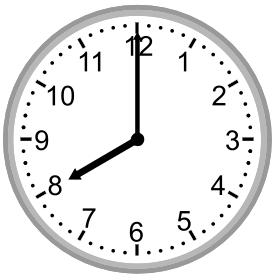

6.

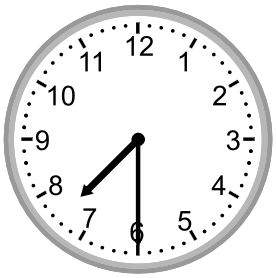

7.

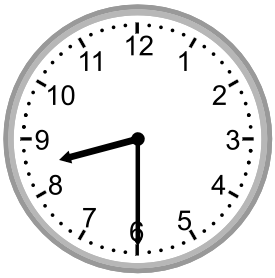

8.

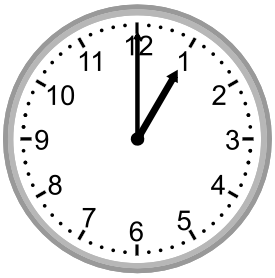

9.

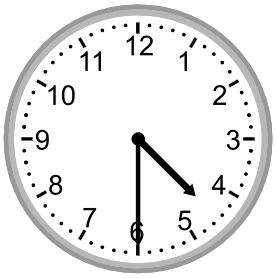

Telling time - half hours

Grade 1 Time Worksheet

Write the time below each clock.

1. 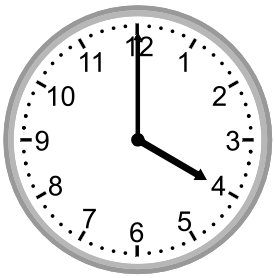

4:00

2. 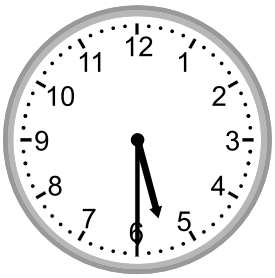

5:30

3. 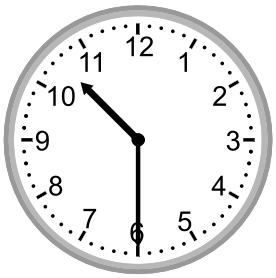

10:30

4. 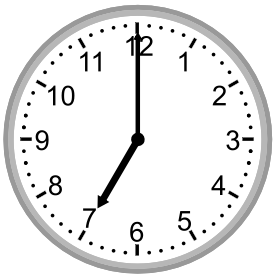

7:00

5. 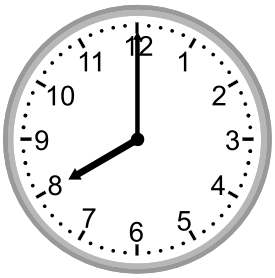

8:00

6. 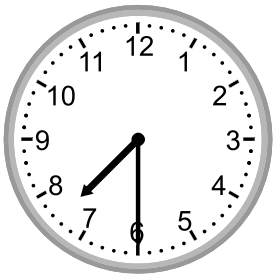

7:30

7. 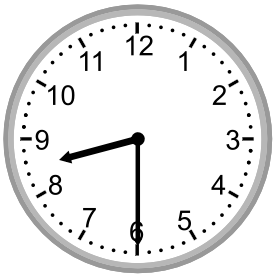

8:30

8. 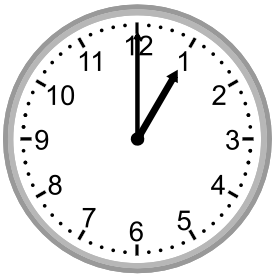

1:00

9. 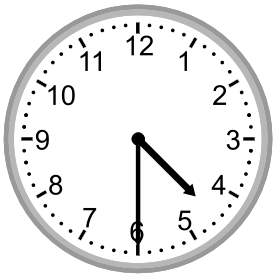

4:30