Telling time - half hours

Grade 1 Time Worksheet

Write the time below each clock.

1.

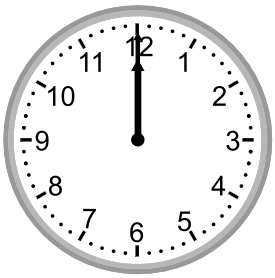

2.

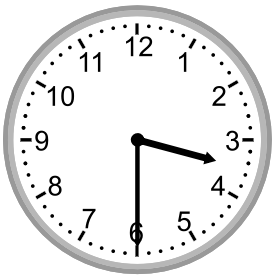

3.

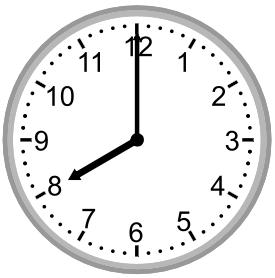

4.

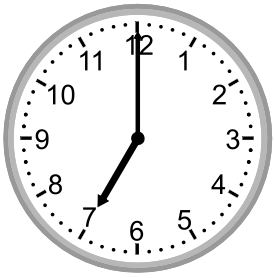

5.

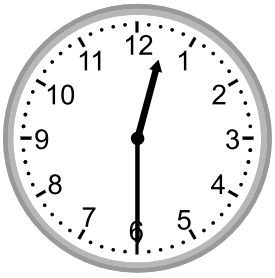

6.

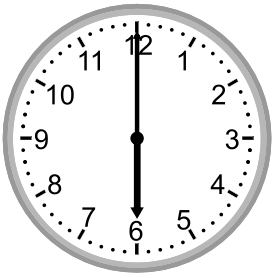

7.

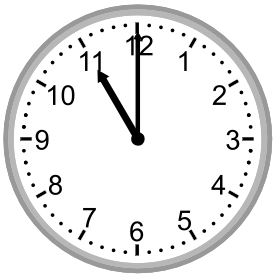

8.

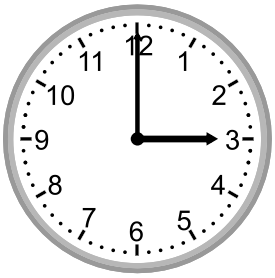

9.

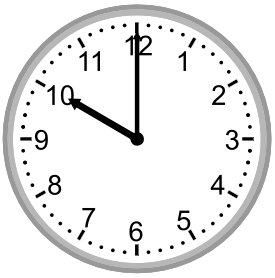

Telling time - half hours

Grade 1 Time Worksheet

Write the time below each clock.

1.

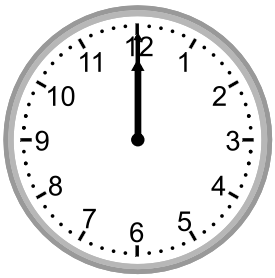

12:00

2.

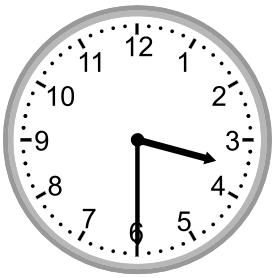

3:30

3.

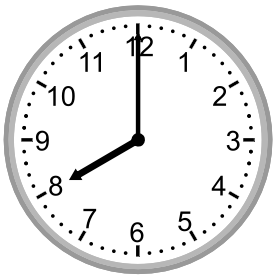

8:00

4.

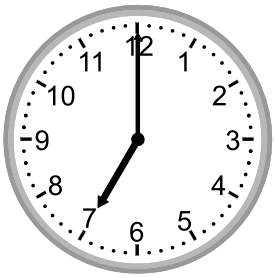

7:00

5.

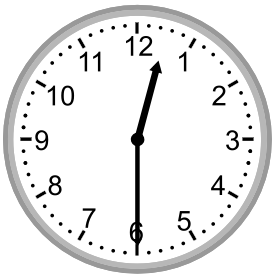

12:30

6.

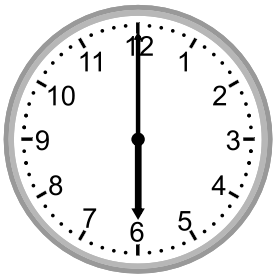

6:00

7.

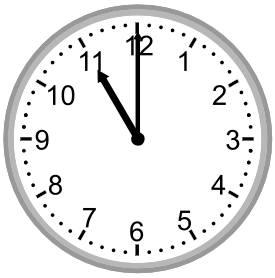

11:00

8.

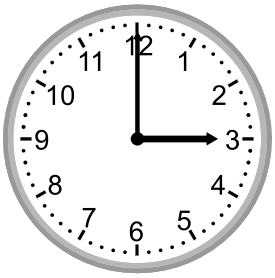

3:00

9.

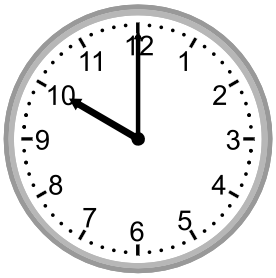

10:00