Telling time - whole hours

Grade 1 Time Worksheet

Write the time below each clock.

1.

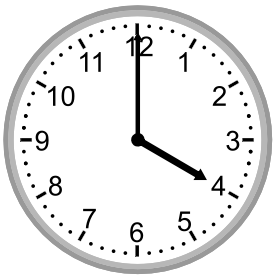

2.

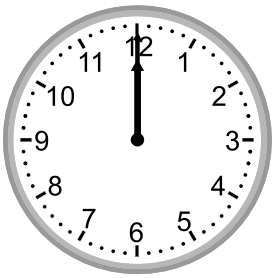

3.

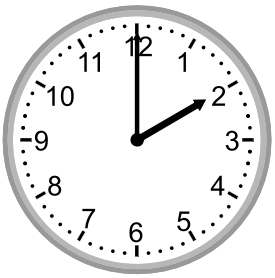

4.

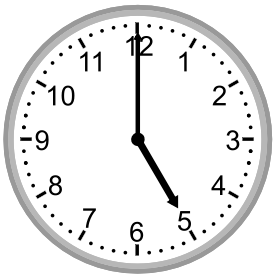

5.

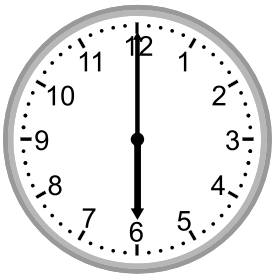

6.

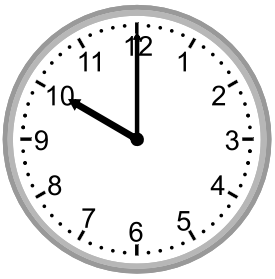

7.

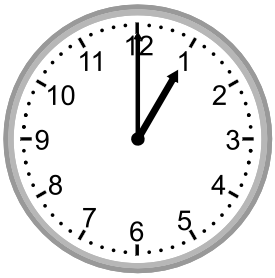

8.

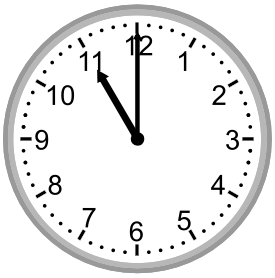

9.

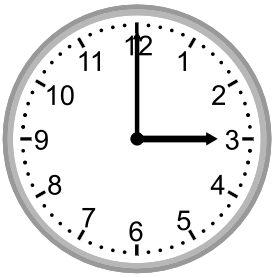

Telling time - whole hours

Grade 1 Time Worksheet

Write the time below each clock.

1. 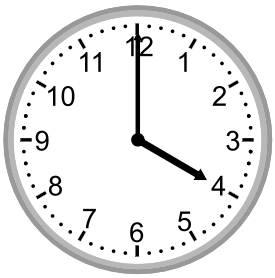

4:00

2. 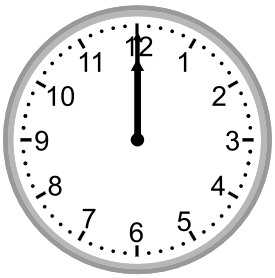

12:00

3. 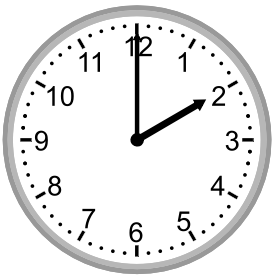

2:00

4. 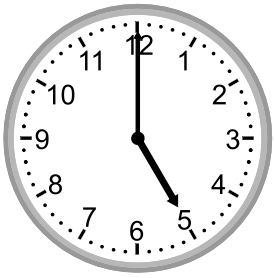

5:00

5. 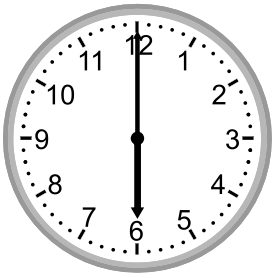

6:00

6. 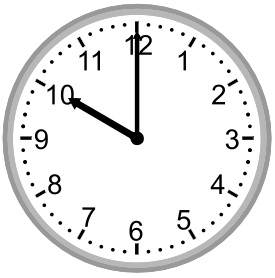

10:00

7. 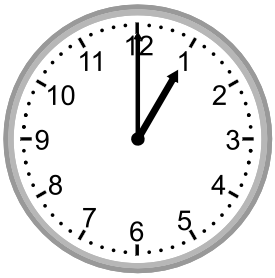

1:00

8. 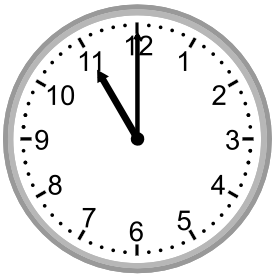

11:00

9. 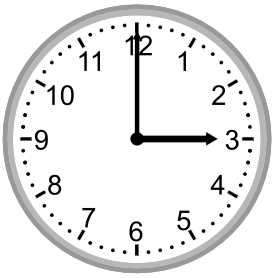

3:00