Telling time - whole hours

Grade 1 Time Worksheet

Write the time below each clock.

1. 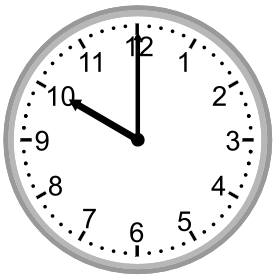

2. 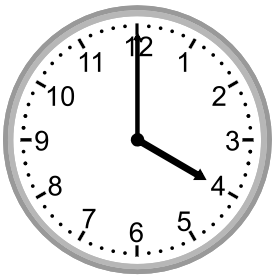

3. 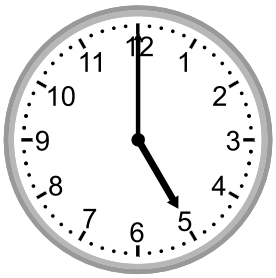

4. 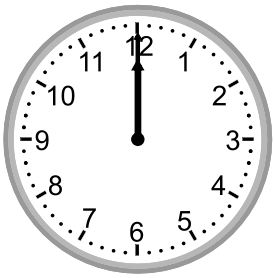

5. 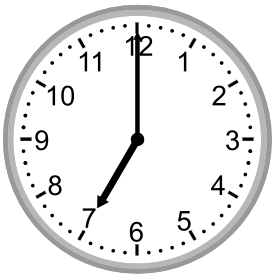

6. 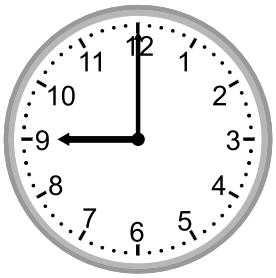

7. 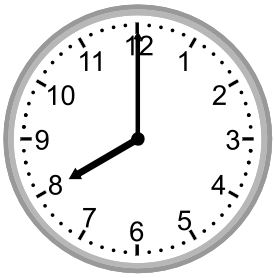

8. 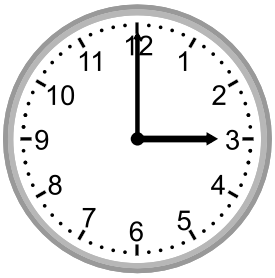

9. 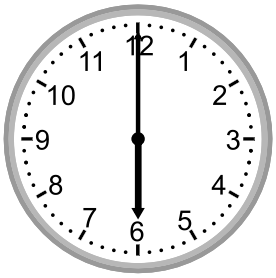

Telling time - whole hours

Grade 1 Time Worksheet

Write the time below each clock.

1. 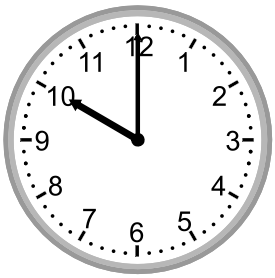

10:00

2. 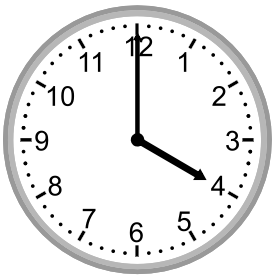

4:00

3. 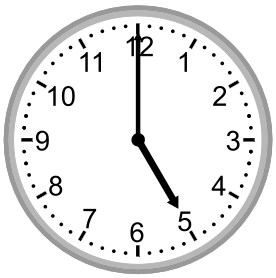

5:00

4. 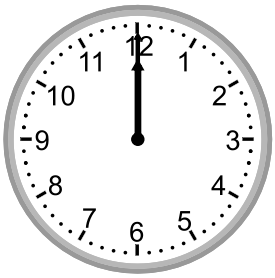

12:00

5. 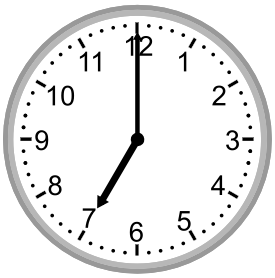

7:00

6. 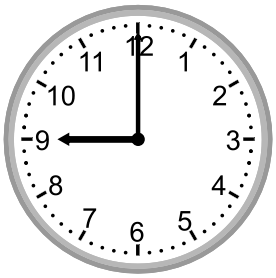

9:00

7. 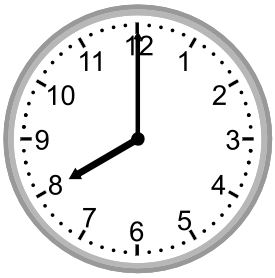

8:00

8. 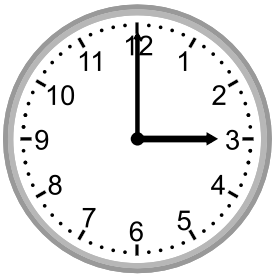

3:00

9. 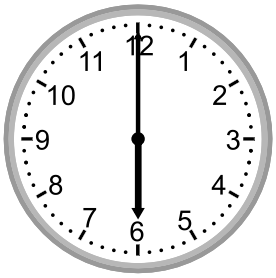

6:00