Question 1

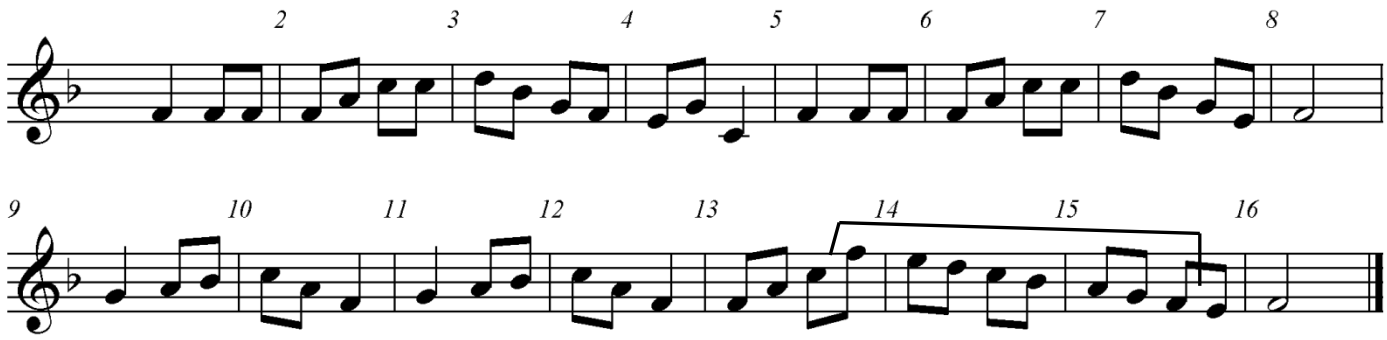

a. Name three bars which feature only notes of the chord of F. ____ ____ ____ 1

b. Name a bar in which the notes move entirely by step. _____ 1

c. Name the bar in which the notes are identical to bar 9. _____ 1

d. Insert the correct time signature at the correct place in the music. 1

e. The music is in the key of _____. 1

f. Give the letter name of the lowest note in the piece. _____ 1

g. Write **O** above where the oboe enters with the melody. 1

h. The notes bracketed at bars 13-15 make up a descending _____ scale. 1

i.

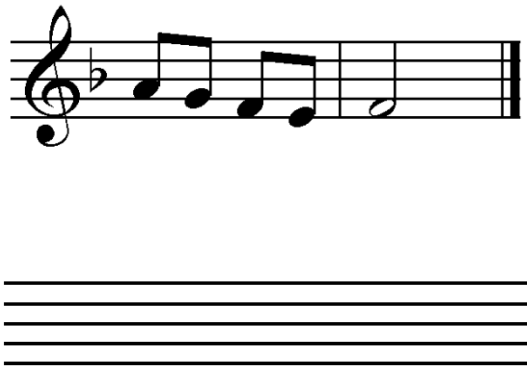

Transpose and transcribe: rewrite the last two bars an octave lower in the bass clef. 2

Total: 10

Question 2

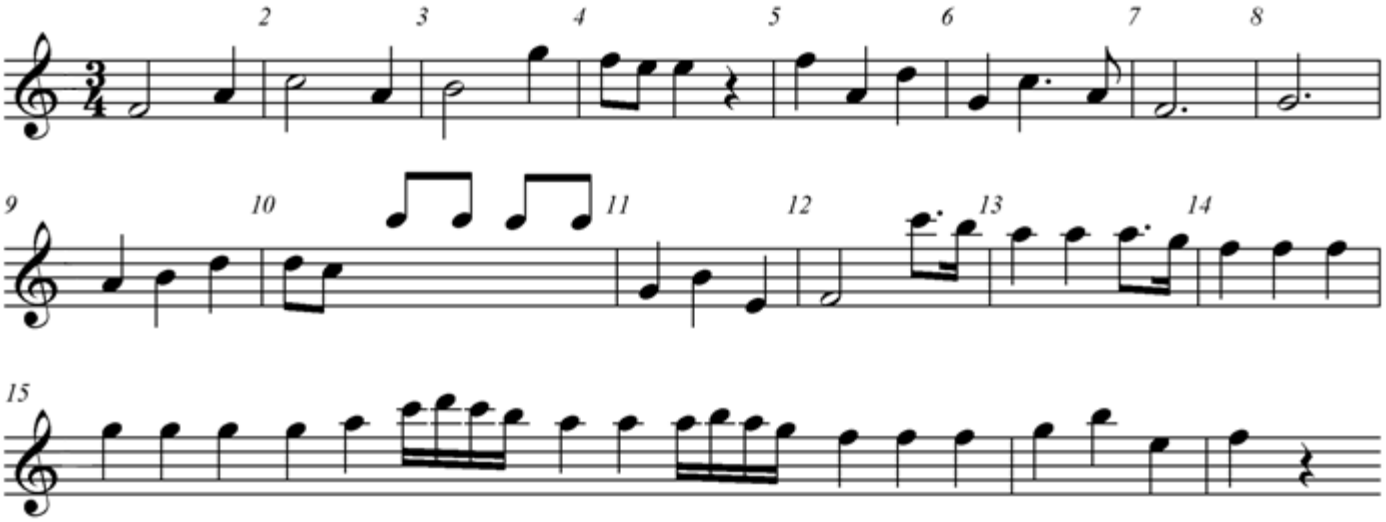

a. The piece is in F major – insert the key signature at the beginning of each line 1

b. Insert the missing bar lines in the third line. 1

c. Name the style of accompaniment in the first 4 bars _____ 1

d. Insert the missing notes in bar 10 – the rhythms have been given. 1

e. Write **O** above a bar where you hear an ornament. 1

f.

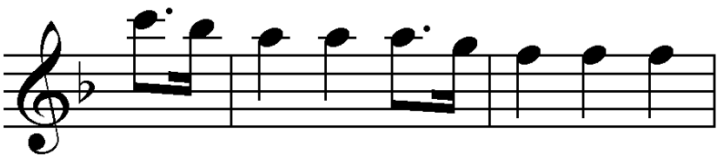

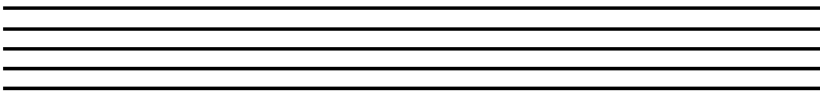

Rewrite the bars given below an octave lower, still using the treble clef. 3

Total: 8

Question 3

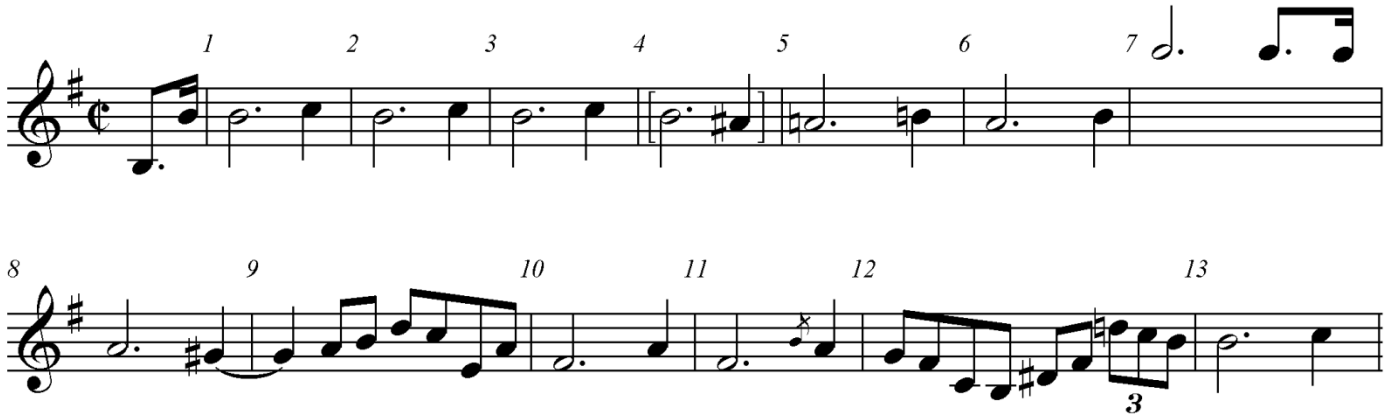

a. Name the key signature: _____ 1

b. Name the ornament in bar 11. _____ 1

c. Insert the missing notes in bar 7 – the rhythms have been given for you. 1

d. Insert an appropriate Italian tempo marking at the correct place. 1

e. The period of this piece is _____ 1

f. Name the interval formed by the two notes in brackets in bar 4. _____ 1

g. The left hand is made up of: (tick one box) 1

- ☐ Chords
- ☐ Broken chords
- ☐ Pedal
- ☐ Ground bass

h.

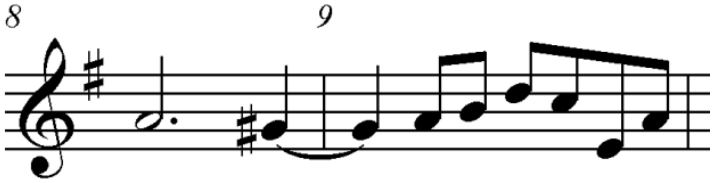

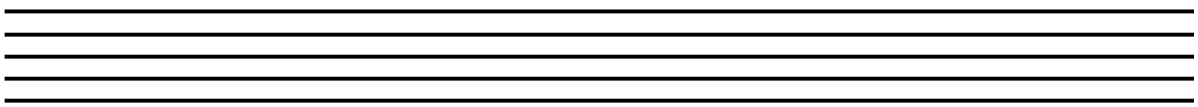

Rewrite bars 8-9 an octave lower, in the bass clef. 3

Total: 10

Question 4

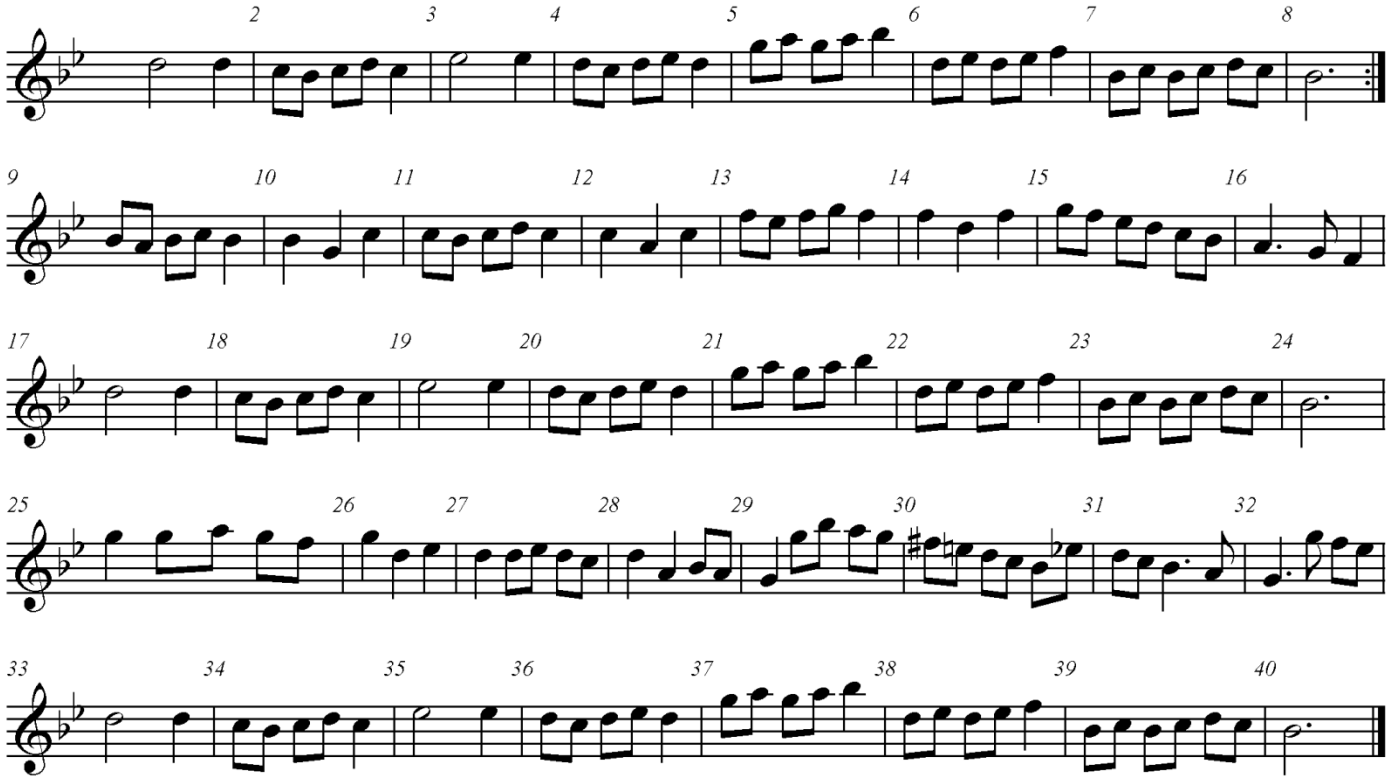

a. Given each 8-bar phrase is a section of the music, name the structure of the piece. 1

b. Insert the missing time signature at the correct place in the music. 1

c. Insert the missing accidental in bar 25. 1

d. In which line does the tonality change to minor? _____ 1

e. State the melodic concept which best describes how bars 1-2 and 3-4 are related. 1

f.

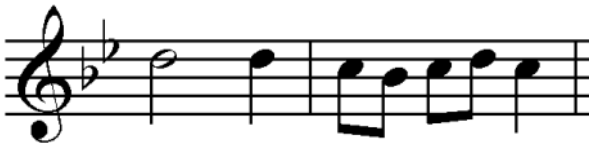

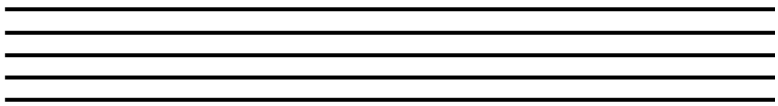

Rewrite bars 33-34 an octave lower. 3

Total: 8

Question 5

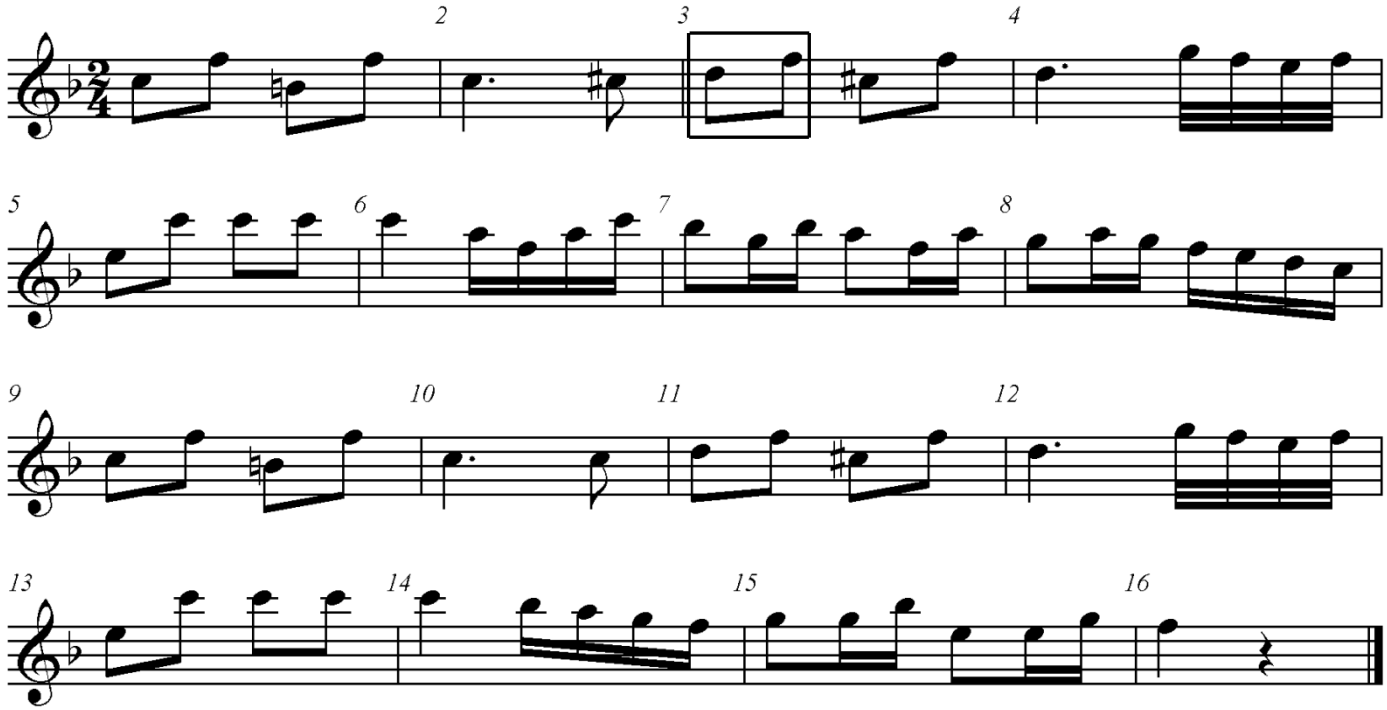

a. Name a bar which features a sequence. _____ 1

b. Name a bar in which the notes move entirely by step. _____ 1

c. Name a bar which features a broken chord. _____ 1

d. Insert the missing accidental in bar 10. 1

e. Name the final cadence of the excerpt. _____ 1

f. Name the interval between the two notes in the box in bar 3. _____ 1

g.

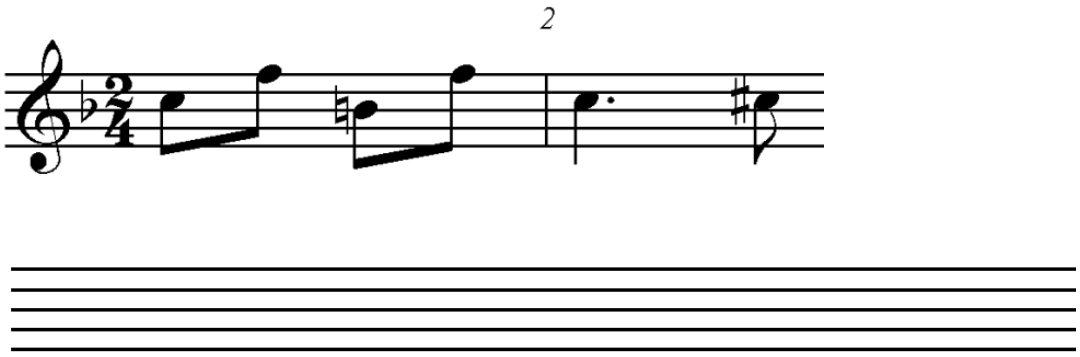

Rewrite bars 1-2 an octave lower, remaining in the treble clef. 2

Total: 8

Question 6

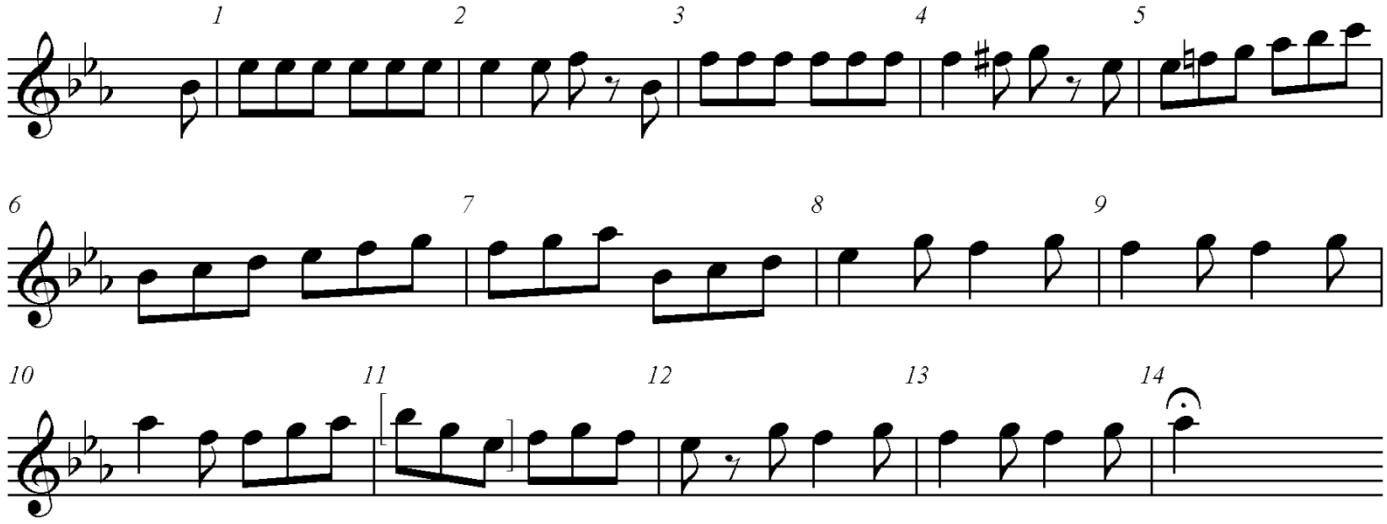

Listen to the extract and answer the questions below. The first 14 bars of the music are given.

a. Name the key of the extract _____ 1

b. Insert the missing time signature at the correct place. 1

c. Insert the accidental missing in bar 2. 1

d. Name a bar which is a sequence of bar 5. 1

e. The bracketed notes in bar 11 form a _____ chord. 1

f. The symbol above the final note is called a _____ 1

g. The solo instrument is a _____ 1

h. The style/form of the composition is a _____ 1

i.

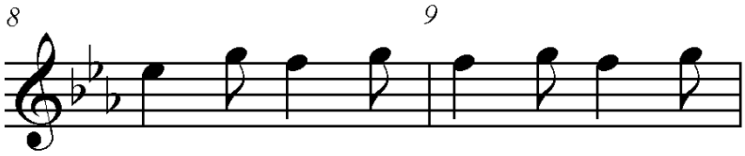

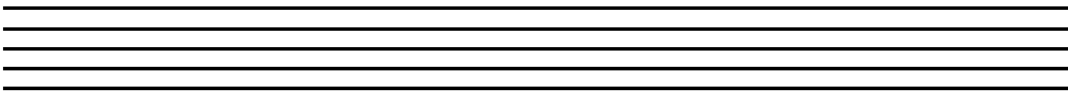

Rewrite bars 8-9 an octave lower, still in the treble clef. 2

Total: 10

Question 7

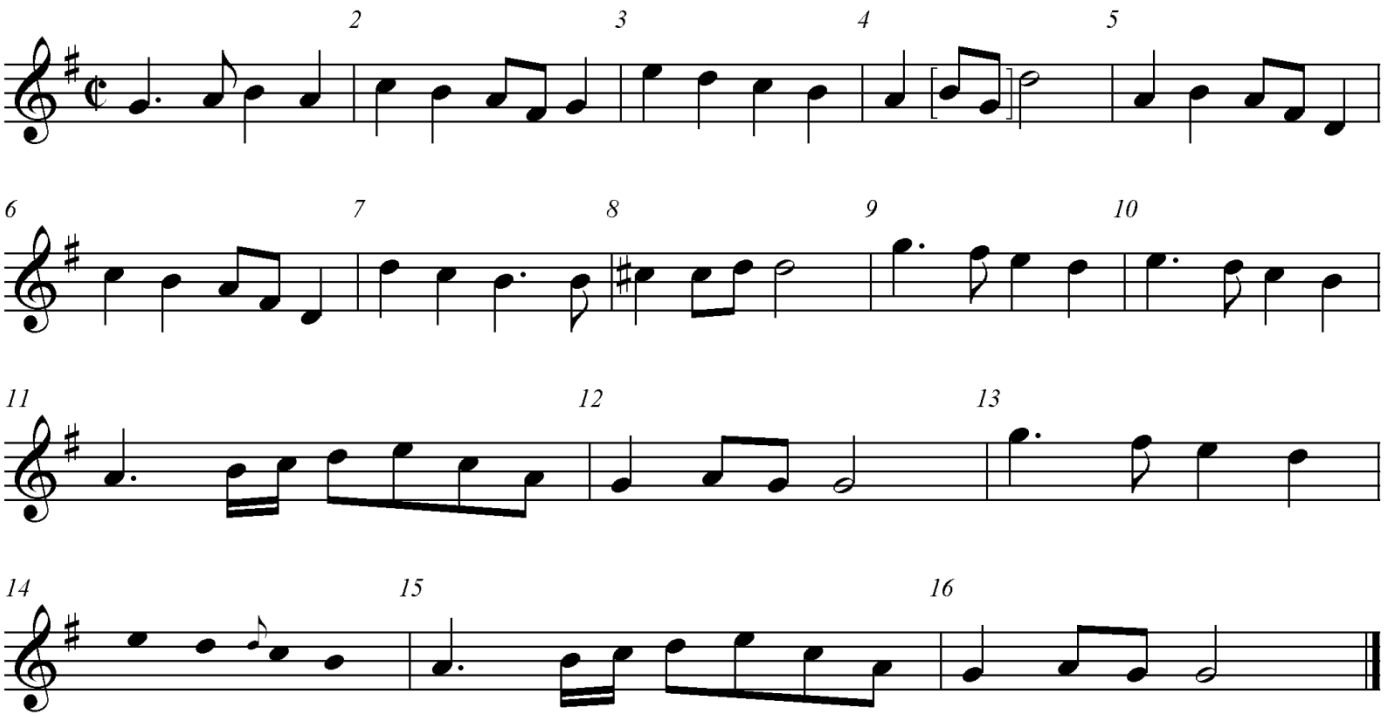

a. A repeat sign is missing. Add in the repeat sign at the correct place so the music matches the excerpt. 1

b. Complete the missing rhythms in bar 14. The pitches and ornament have been given for you. 1

c. Name the key of the excerpt. _____ 1

d. Name a bar which features semiquavers. _____ 1

e. Circle an example of an octave leap. 1

f. Name the interval formed by the two notes in brackets in bar 4. _____ 1

g. Write **M** above the bar there a modulation occurs. 1

h.

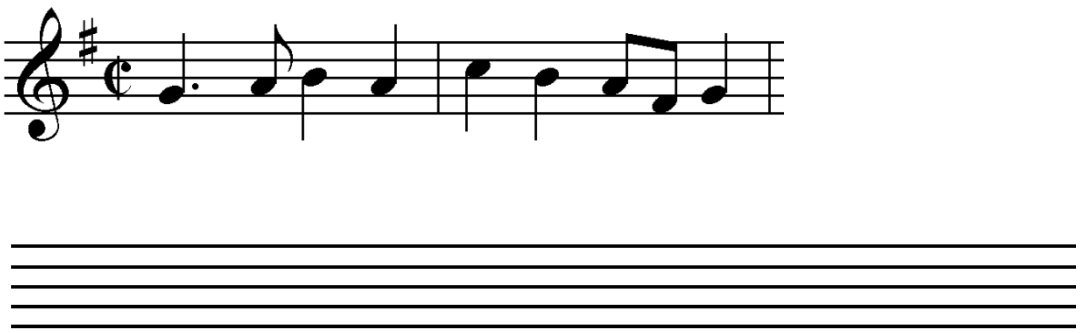

Transpose and transcribe: rewrite the first two bars an octave lower, in the bass clef. 3

Total: 10

Question 8

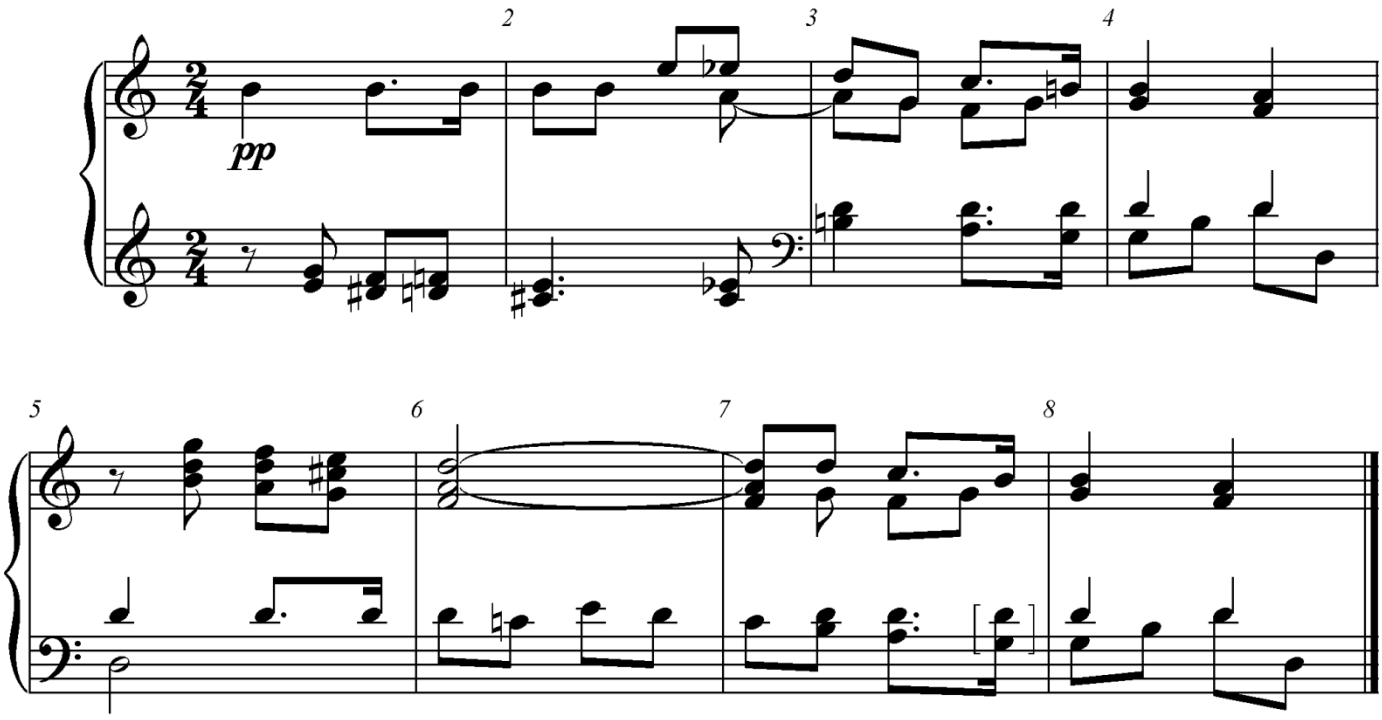

a. The piece is in G major / E minor. Insert the key signature at the correct place. 1

b. Name the scale used in the left hand (lower stave) in bars 1-2 _____ 1

c. Insert the missing accidental in the right hand (upper stave) in bar 2. 1

d. Name the interval in brackets in bar 7. _____ 1

e. Insert the dynamic marking for quiet in bar 5. 1

f. What is the rhythmic concept which describes the changes in tempo in the piece? 1

Total: 6