Digital Time – Quarter Past

What is the time?

Write digits in the clocks to show the time. The first one has been done for you.

02:15	:	:
quarter past 2	quarter past 5	quarter past 10
:	:	:
quarter past 8	quarter past 12	quarter past 3
:	:	:
quarter past 9	quarter past 7	quarter past 1
:	:	:
quarter past 4	quarter past 11	quarter past 6