Puzzle page

CHILD HELP

1 Complete these patterns.

(a) $(2 \times 1) + 1 =$ 3
$(2 \times 2) + 2 =$ 6
$(2 \times 3) + 3 =$ 9
$(2 \times 4) + 4 =$ 12
$(2 \times 5) + 5 =$ 15
$(2 \times 6) + 6 =$ 18

What do you notice about your answers?
They are numbers in the 3 times table.

(b) $(5 \times 1) - 1 =$ 4
$(5 \times 2) - 2 =$ 8
$(5 \times 3) - 3 =$ 12
$(5 \times 4) - 4 =$ 16
$(5 \times 5) - 5 =$ 20
$(5 \times 6) - 6 =$ 24

What do you notice about your answers?
They are numbers in the 4 times table.

2 (a) Complete this pattern for the 5 times table.

5, 10, 15, 20, 25, 30, 35, 40, 45, 50

(b) Double each of your answers.

10, 20, 30, 40, 50, 60, 70, 80, 90, 100

What table is this? *10 times table*

3

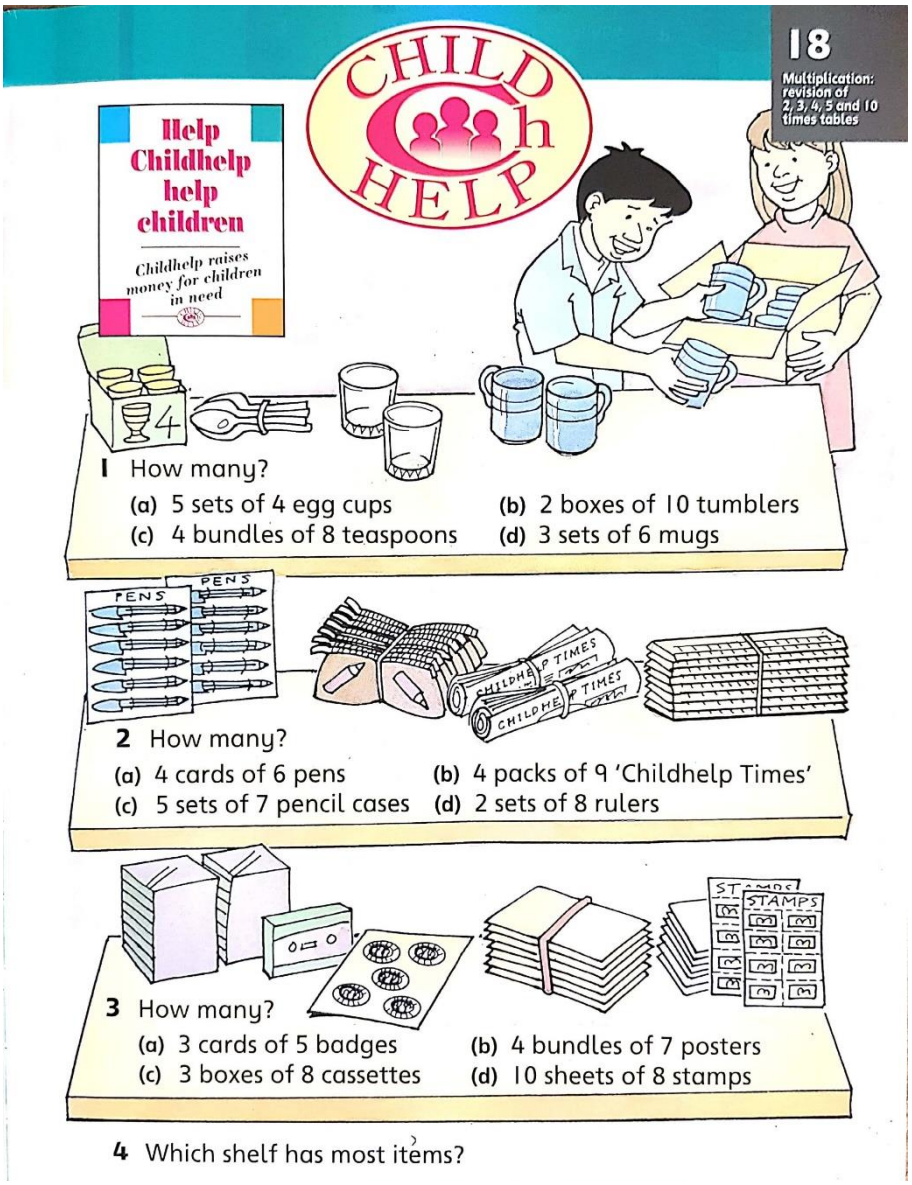

PRESS + 2 = = = = =

The numbers you see are part of the 2 times table.
Which keys do you press to get the answers for

(a) the 3 times table + 3 = = = = =

(b) the 4 times table? + 4 = = = = =

Mild Task 1 – Answers above.

5 Textbook

18 Childhelp

1 (a) 20 egg cups (b) 20 tumblers
(c) 32 teaspoons (d) 18 mugs

2 (a) 24 pens (b) 36 'Childhelp Times'
(c) 35 pencil cases (d) 16 rulers

3 (a) 15 badges (b) 28 posters
(c) 24 cassettes (d) 80 stamps

4 The bottom shelf : 147 items.

(1) 20
20
32
18
90

(2) 24
36
35
16
2
111

(3) 15
28
24
80
147

Mild Task 2 – Answers above.

Magazines

18 Multiplication: tables facts

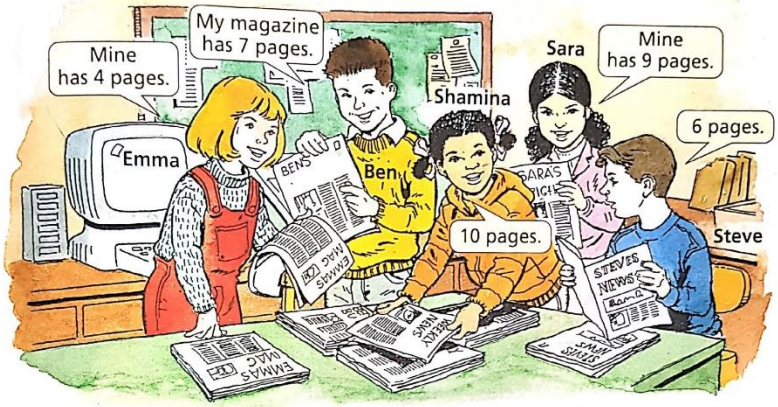

These children have made their own magazines.

1 Find mentally how many pages there are in these numbers of copies of

Emma's magazine	(a) 3	(b) 5	(c) 6	(d) 8
Ben's magazine	(e) 4	(f) 5	(g) 6	(h) 8
Shamina's magazine	(i) 4	(j) 6	(k) 7	(l) 9
Sara's magazine	(m) 2	(n) 3	(o) 7	(p) 10
Steve's magazine	(q) 2	(r) 7	(s) 9	(t) 10

2 Sara has 9 copies of her magazine.
Shamina has 8 copies of her magazine.
(a) Who has more pages? **(b)** How many more?

3 **(a)** A total of 36 pages is used for 4 copies of Sara's magazine.
36 pages ⟶ 4 copies of Sara's magazine
Find another **two** ways of having a total of 36 pages.

Problem solving

(b) Copy and complete.
49 pages ⟶ ___ copies of _____ magazine
38 pages ⟶ ___ copies of _____ magazine
and ___ copies of _____ magazine

Go to Workbook page 5.

Magazines 18

1 **(a)** 12 **(b)** 20 **(c)** 24 **(d)** 32
(e) 28 **(f)** 35 **(g)** 42 **(h)** 56
(i) 40 **(j)** 60 **(k)** 70 **(l)** 90
(m) 18 **(n)** 27 **(o)** 63 **(p)** 90
(q) 12 **(r)** 42 **(s)** 54 **(t)** 60

2 **(a)** Sara **(b)** 1 more

3 **(a)** 36 pages → 9 copies of Emma's magazine
or 6 copies of Steve's magazine
(b) 49 pages → 7 copies of Ben's magazine
38 pages → 2 copies of Sara's magazine
and 2 copies of Shamina's magazine
Other answers are possible for 38 pages.

Hot Task – Answers above.

Doubles and Trebles

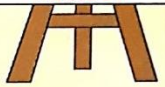

To **DOUBLE** a number, you simply **x by 2**.

To **TREBLE** a number, you simply **x by 3**.

double 9 —> **2** x 9 = 18 **double** 46 —> **2** x 46 = 92

treble 8 —> **3** x 8 = 24 **treble** 29 —> **3** x 29 = 87

Be able to double (x 2) or treble (x 3) any number

Exercise 7

1. What is :-

   a double 8 b double 15 c double 34 d double 67 ?

2. What is :-

   a treble 9 b treble 20 c treble 42 d treble 75 ?

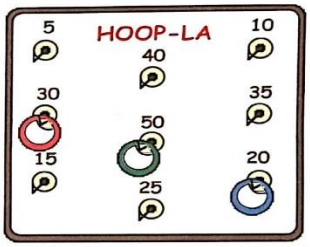

In this "funfair" game, you throw hoops at a board to win prizes.

A **green** hoop counts **SINGLE**

A **red** hoop counts **DOUBLE**

A **blue** hoop counts **TREBLE**

3. a What was the score from the **green** hoop ?

   b What was the score from the **red** hoop ? (**not** 30 !)

   c What was the score from the **blue** hoop ?

   d What was the **TOTAL** score ?

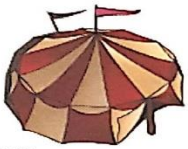

4.

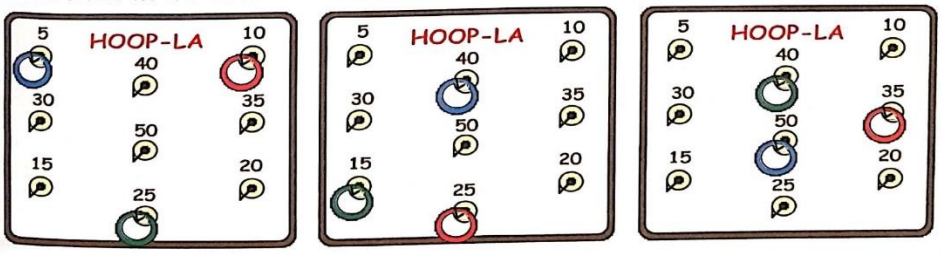

For each game, write down the score for each coloured hoop and then write down the **TOTAL** score.

Chapter 3 Exercise 7 (page 31)

1. 16 b 30 c 68
   d 134
2. 27 b 60 c 126
   d 225
3. a 50 b 60
   c 60 d 170
4. a 60 b 185 c 260

Hot Task 2 – Answers above.