Bus trips

Each 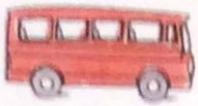 represents **5** buses.

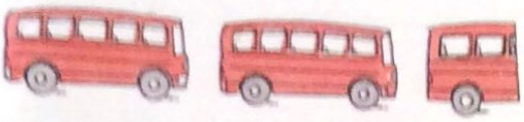 represents **between 10** and **15** buses.

Bus trips to Forest Park

Sun	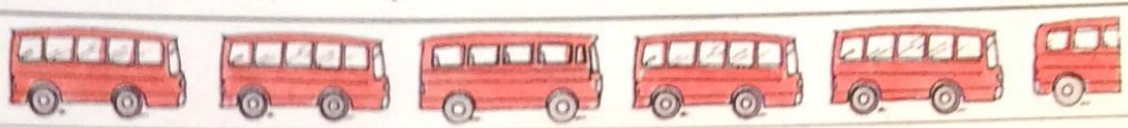
Mon	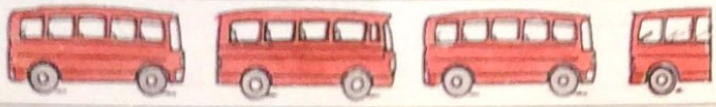
Tue	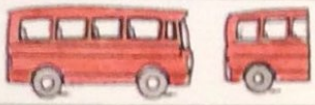
Wed	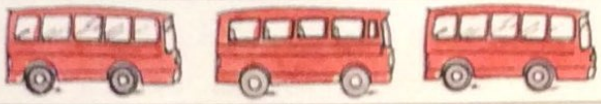
Thu	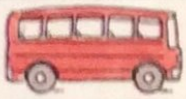
Fri	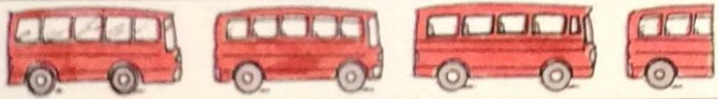
Sat	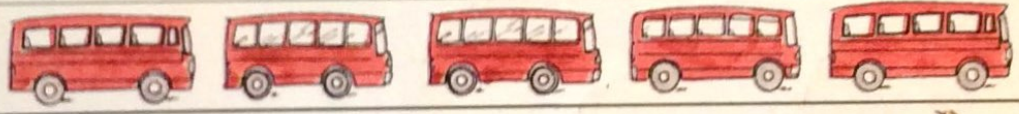

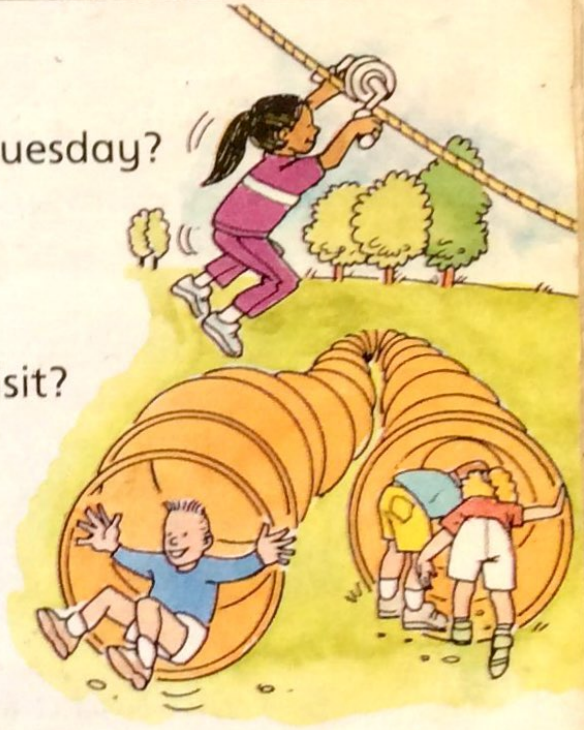

1 How many buses visited Forest Park on
(a) Wednesday (b) Saturday (c) Tuesday?

2 On which day did **between** 25 and 30 buses visit?

3 On which days did **fewer** than 10 buses visit?

4 On which days did **about the same** number of buses visit Forest Park?

5 Why do you think Saturday and Sunday were busier days?

Go to Shape and Handling data Workbook page 18.