# Wakey, Wakey
**Activity Sheet**

EducationCity.com

Name: _____ Class: _____

Draw the hands on the clocks.

1. 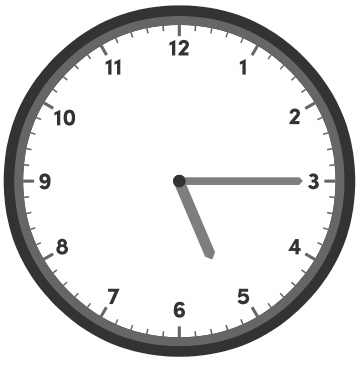
quarter past five

2. 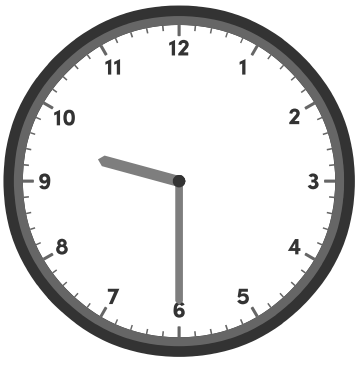
half past 9

3. 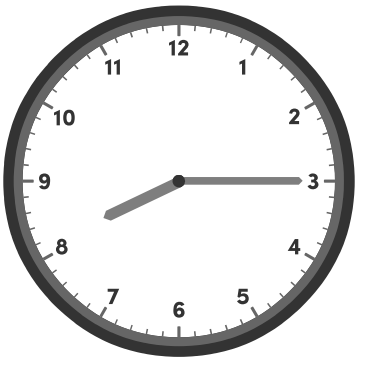
quarter past 8

4. 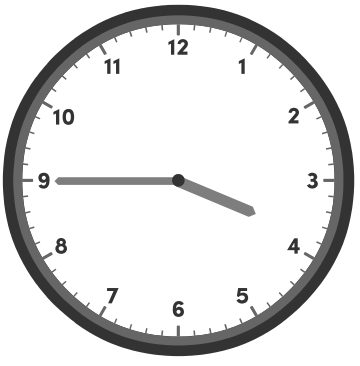
quarter to 4

5. 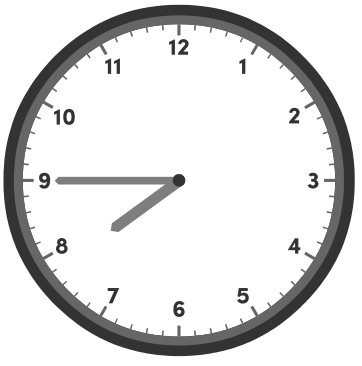
quarter to 8

6. 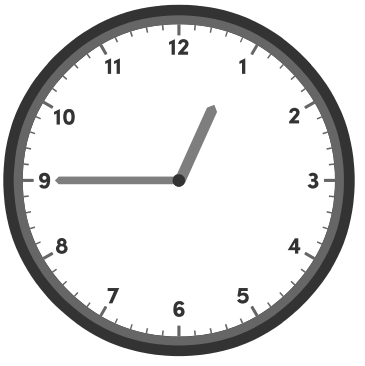
quarter to 1

Write the times that the clocks are showing.

7. 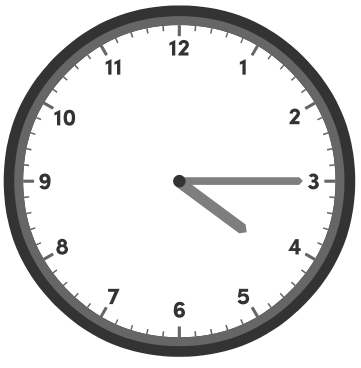
**quarter past 4**

8. 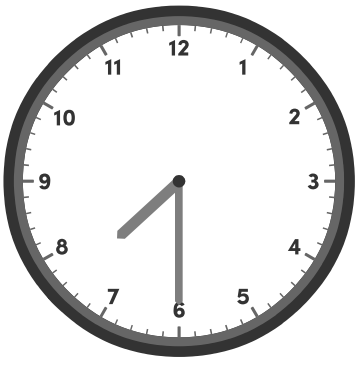
**half past 7**

9. 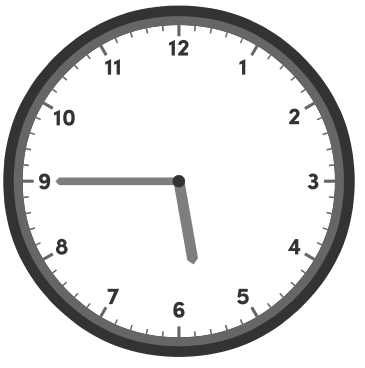
**quarter to 6**

10. 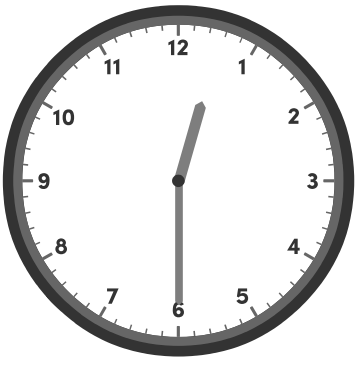
**half past 12**

11. 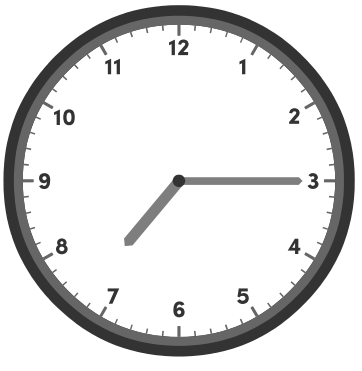
**quarter past 7**

12. 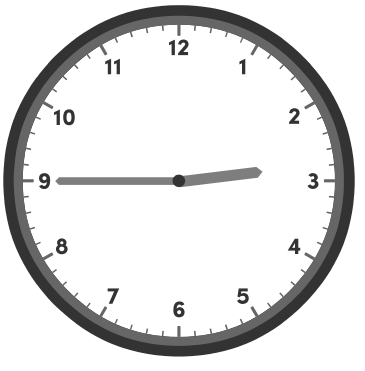
**quarter to 3**

© EducationCity.com
This may be reproduced for class use within current subscriber institutions.