In Safe Hands

Activity Sheet

EducationCity.com

Name: _____ Class: _____

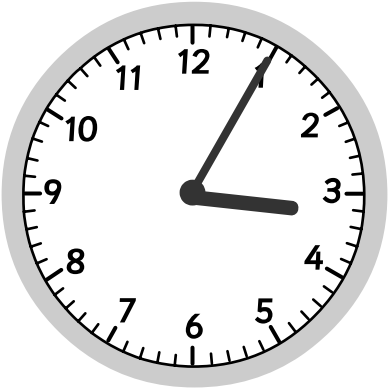

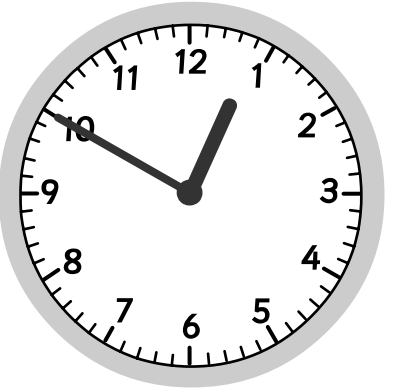

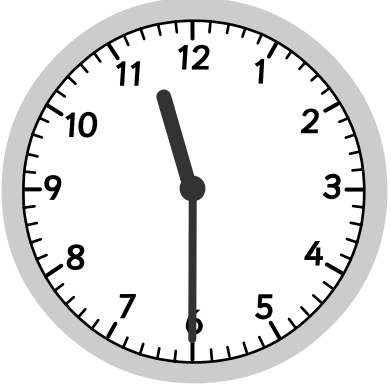

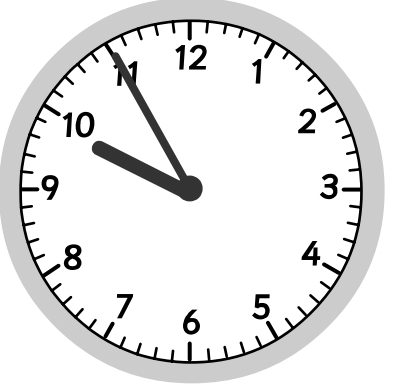

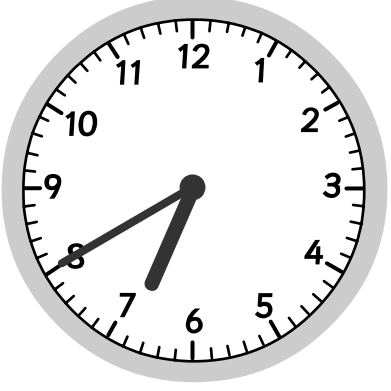

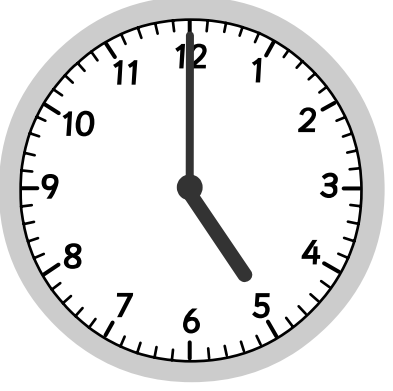

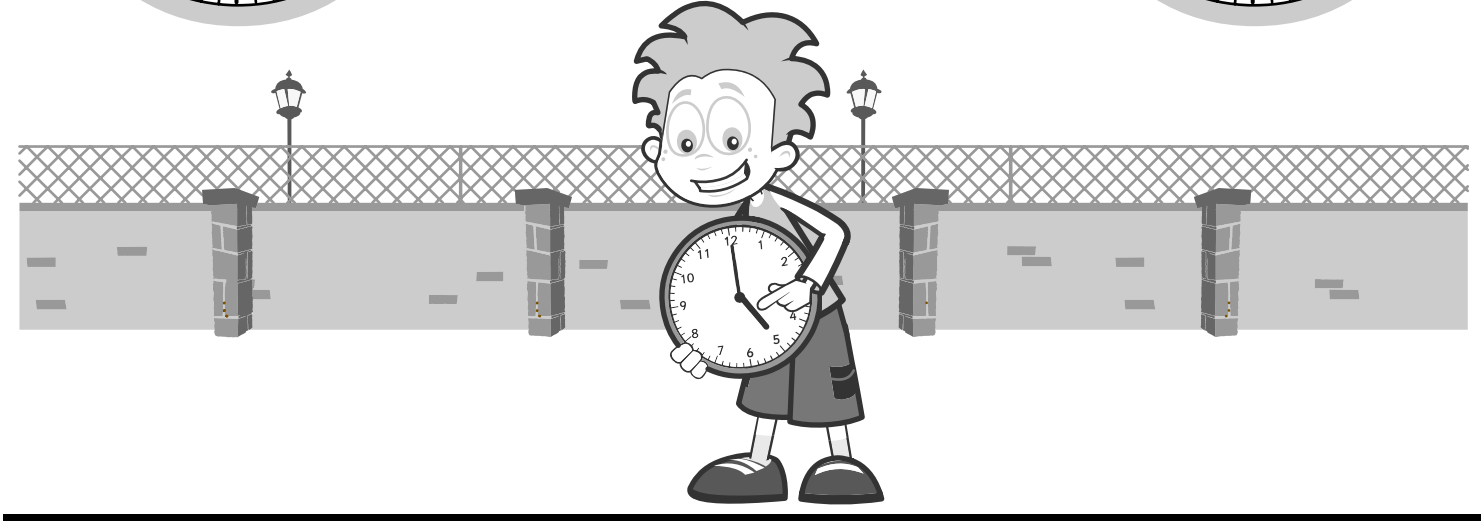

Draw a line to match each clock to its written time.

1. 9:55 a.m.
2. 11:30 p.m.
3. 3:05 a.m.
4. 5:00 p.m.
5. 6:40 p.m.
6. 12:50 a.m.

© EducationCity.com

This may be reproduced for class use within current subscriber institutions.