Snoozing Time

Activity Sheet

EducationCity.com

Name: _____ Class: _____

Draw the hands on the clocks.

1. 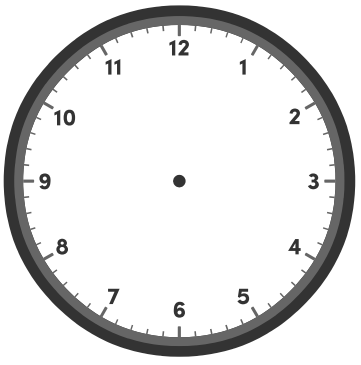

twenty past 5

2. 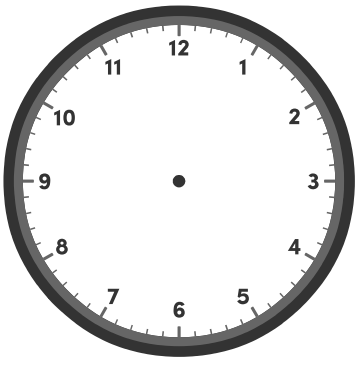

ten to 12

3. 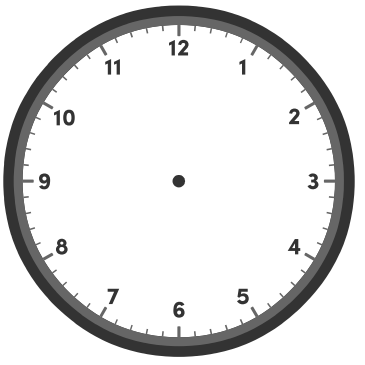

twenty-five past 1

4. 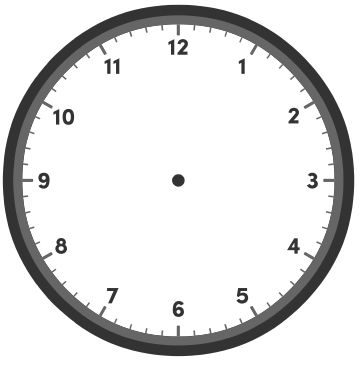

twenty to 3

5. 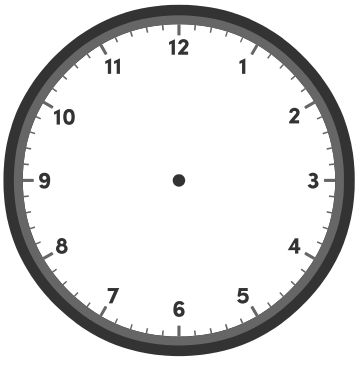

twenty-five to 4

6. 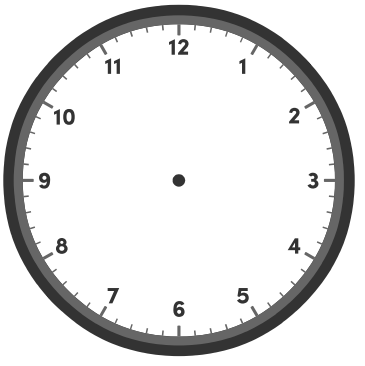

five past 7

Write the times that the clocks are showing.

7. 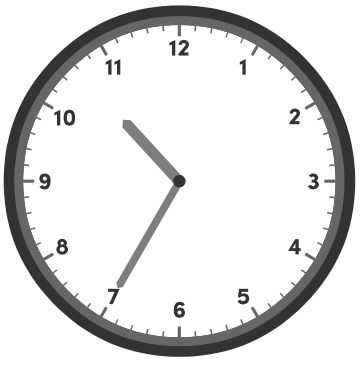

_____

8. 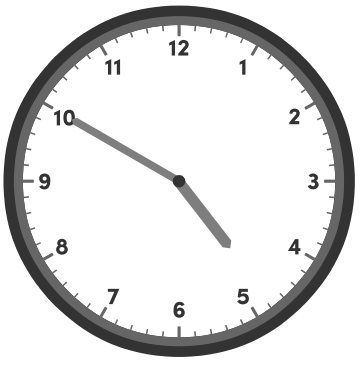

_____

9. 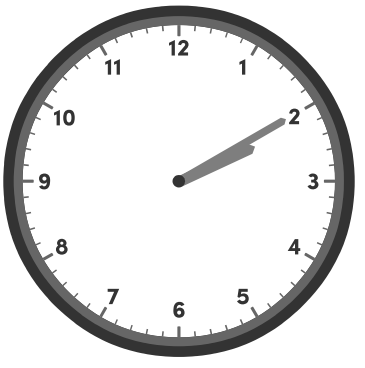

_____

10. 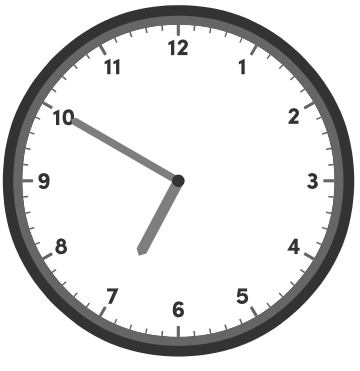

_____

11. 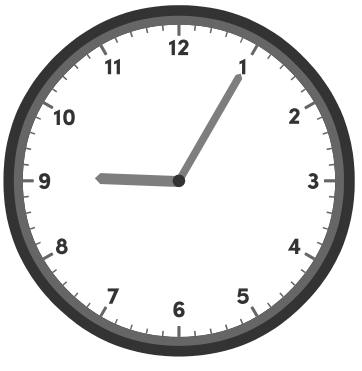

_____

12. 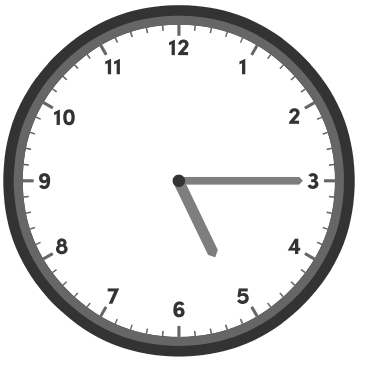

_____

© EducationCity.com

This may be reproduced for class use within current subscriber institutions.