Name: _____

L.I: To tell the time (quarter past and quarter to).

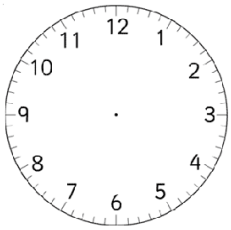	quarter to 5	4:45
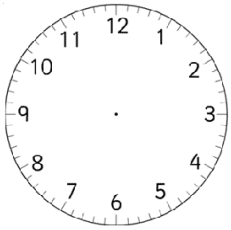		11:45
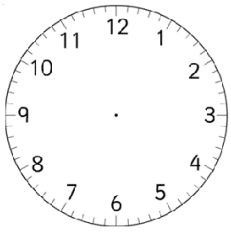	quarter past 11	
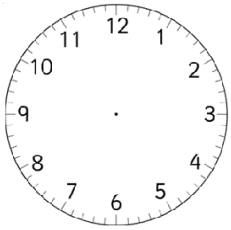		
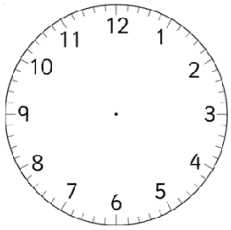	quarter past 3	
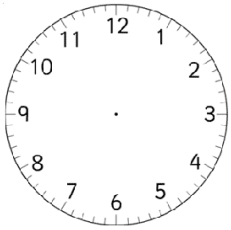		8:15

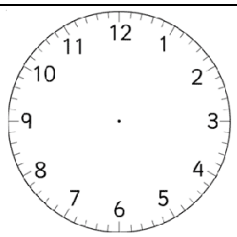	quarter past 5	5:15
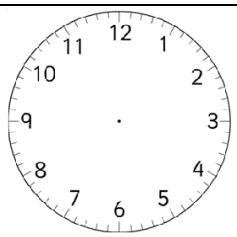		3:45
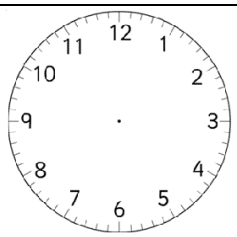	quarter past 4	
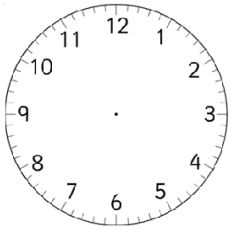		
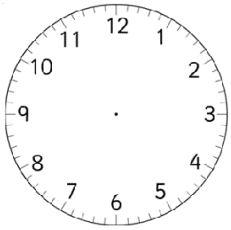	quarter past 2	
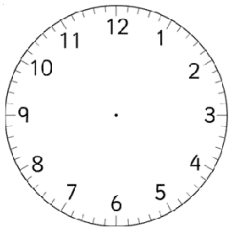	quarter to 11	