Activity 2: Symmetry

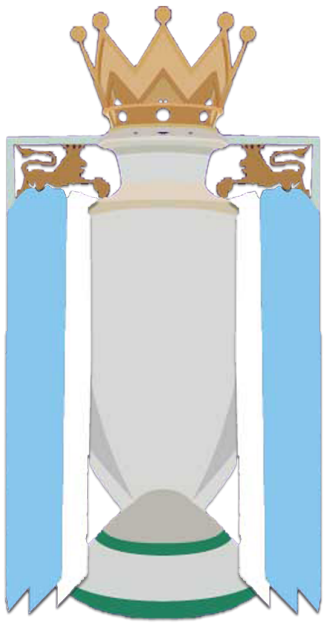

Can you identify the line of symmetry in the Premier League trophy? Draw a line to show this.

Can you complete the drawings below so that they are symmetrical about the mirror line within the time limit given on the Live Lesson?

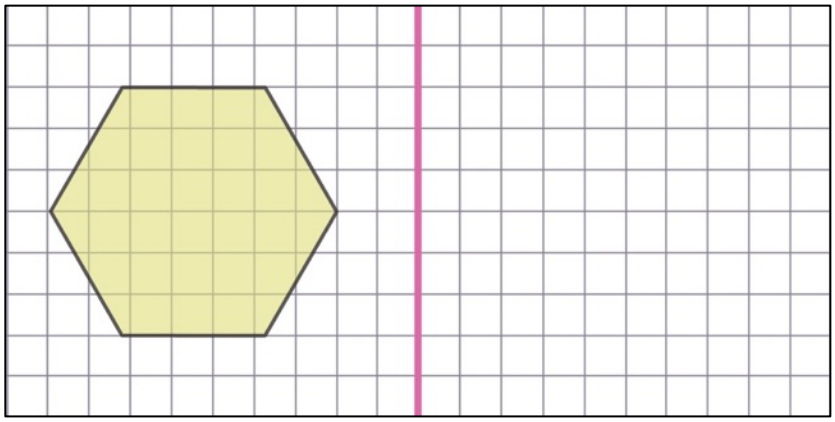

Figure 1:

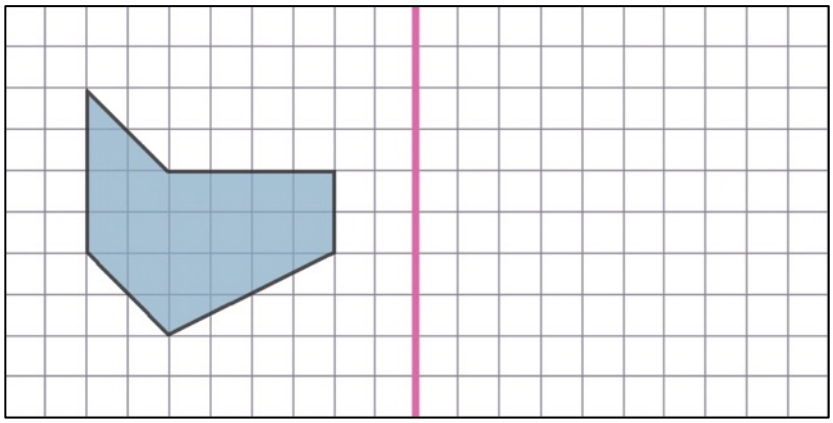

Figure 2:

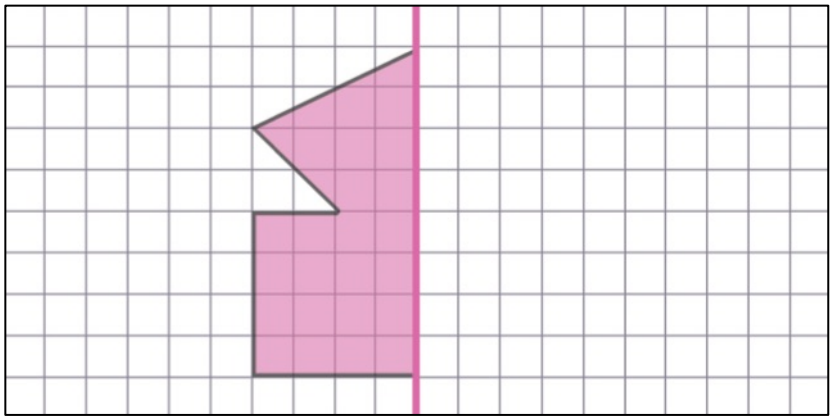

Figure 3:

Check your answers against the answers revealed on the Live Lesson and see if you got all three correct!