Primary Practice Questions

Corbettmaths

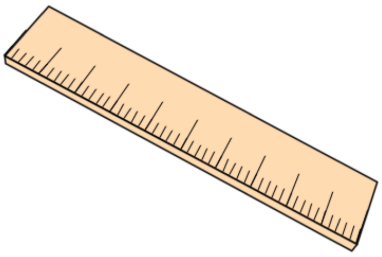

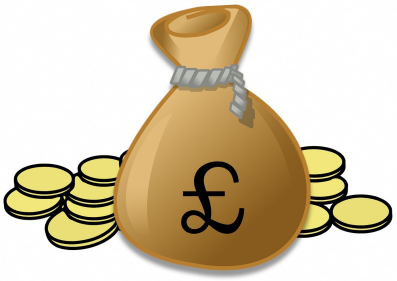

Multiplying and Dividing by 10, 100, 1000 etc

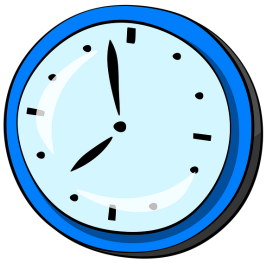

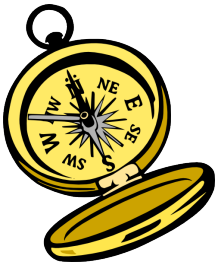

Tips

- Read each question carefully
- Attempt every question.
- Check your answers seem right.
- Always show your workings

Recap

Remember

- There are daily questions found at
  www.corbettmathsprimary.com/5-a-day/

© Corbettmaths 2018

1.

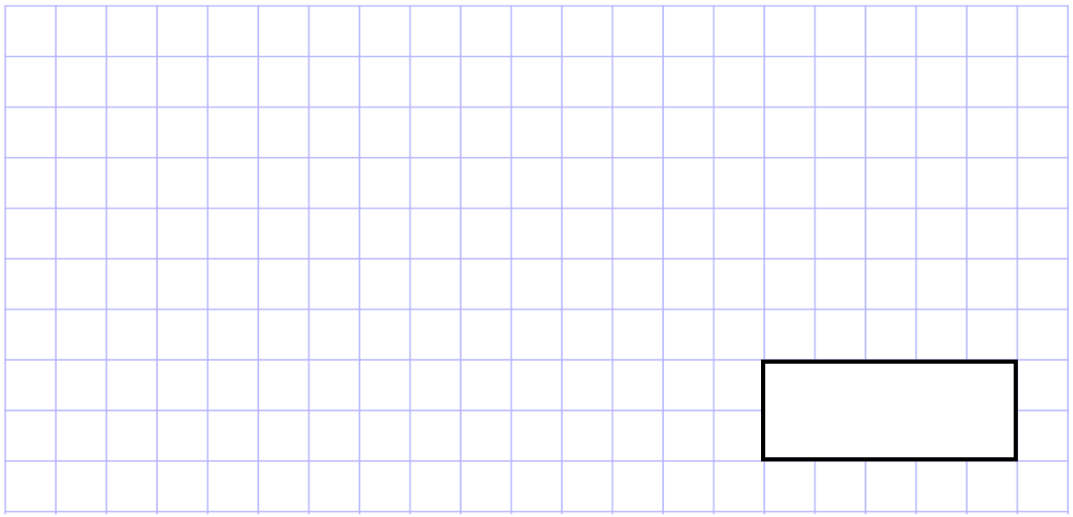

8×100

2.

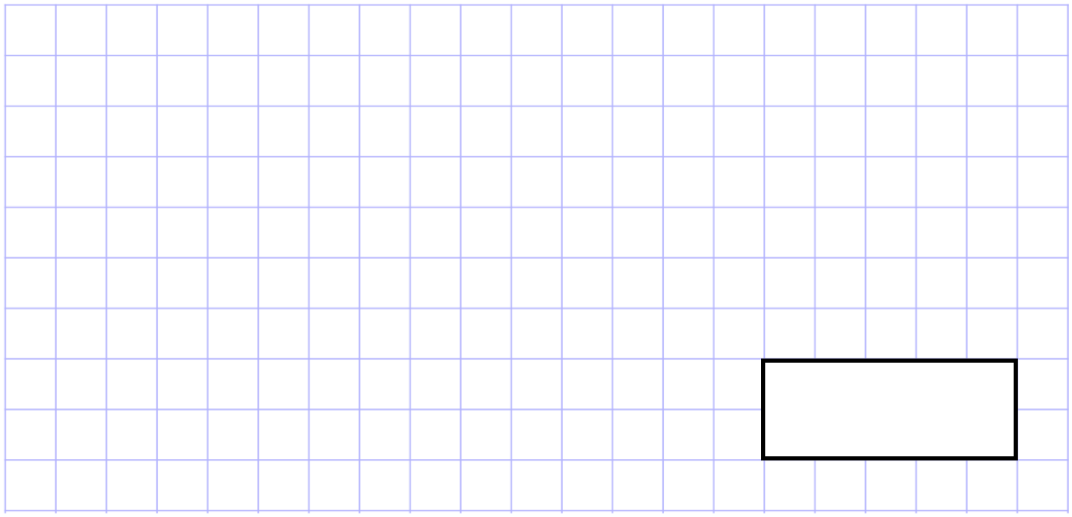

$1{,}000 \times 4$

3.

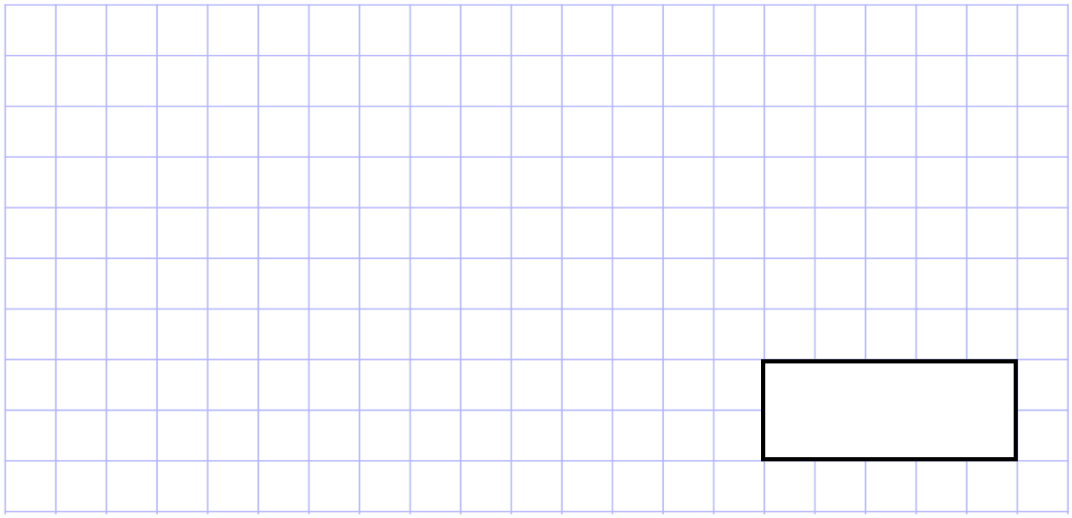

100×25

© Corbettmaths 2018

4. Circle the number that is 10 times smaller than 80

90 70 8 800

5.

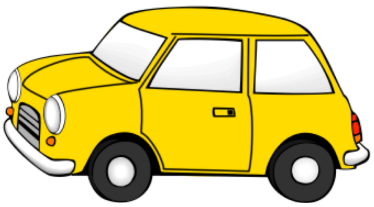

Natalie wants to buy a car.

She saves £100 a month.

How much money will she have saved after 11 months?

£

---

6. A box holds 10 eggs.

Martha buys 45 boxes of eggs.

How many eggs does Martha buy?

© Corbettmaths 2018

7. 610 ÷ 10

8. 900 ÷ 100

9. 4,000 ÷ 100

© Corbettmaths 2018

10. A ticket for a charity concert costs £10.

450 tickets are sold.

How much money is raised for charity?

£

---

11. Barry prints books that each have 100 pages.

In total, he prints 9,000 pages

How many books did Barry print?

---

12. Circle the number that is **10 times** greater than eight hundred and forty.

8,040 84 8,004 8,400 840

© Corbettmaths 2018

13. 100 x 296

14. 100 x 100

15. 38,000 ÷ 10

© Corbettmaths 2018

16. 1,432 x 100

17. 1,000 x 9,052

18. 150,000 ÷ 10,000

© Corbettmaths 2018

19. A box of staples holds 1,000 staples.

Georgia wants to buy 300,000 staples.

How many boxes of staples should Georgia order?

---

20. This table shows the area of two counties in England.

County	Area
Yorkshire	15,000 km^2
Huntingdonshire	1,000 km^2

The area of Yorkshire is larger than the area of Huntingdonshire

How many times larger is Yorkshire?

© Corbettmaths 2018

21. 0.8×10

22. 1.34×100

23. $61 \div 10$

© Corbettmaths 2018

24. $0.2 \div 10$

25. $1.25 \times 1{,}000$

26. $0.5 \div 100$

© Corbettmaths 2018

27. $40 \div 1{,}000$

28. $1{,}000 \times 41.05$

29. $0.83 \times 10{,}000$

© Corbettmaths 2018

30. Match the question and the correct answers

200 ÷ 10	0.2
0.2 ÷ 10	20
0.2 x 10	2
2 ÷ 10	0.02
2 ÷ 1000	0.002

31.

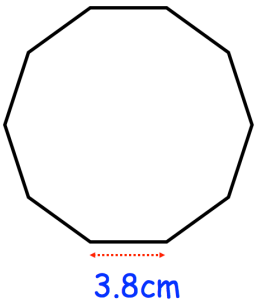

Here is a regular decagon.

Work out the perimeter of the decagon.

cm

© Corbettmaths 2018

32. A bakery makes 2,600 cupcakes in a week.

The cupcakes are placed into boxes of 10.
Each box of cupcakes is sold for £3.

How much money does the bakery make for selling the cupcakes?

£

---

33. Work out the missing numbers

$$2.8 \div \square = 0.028$$

$$2.8 \times \square = 2800$$

$$2.8 \div \square = 0.28$$

© Corbettmaths 2018