Corbettmaths
primary

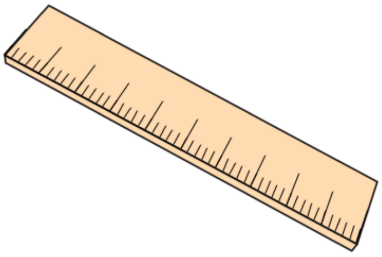

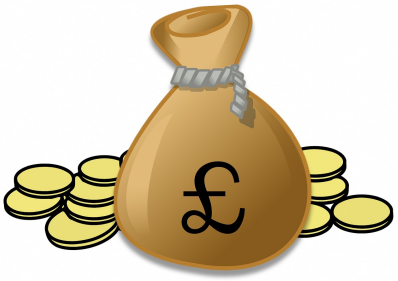

Addition

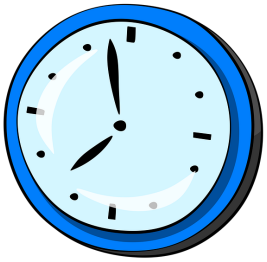

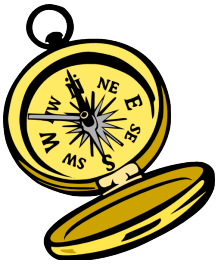

Tips

- Read each question carefully
- Attempt every question.
- Check your answers seem right.
- Always show your workings

Recap

Remember

- There are daily questions found at
  www.corbettmathsprimary.com/5-a-day/

© Corbettmaths 2018

1. 53 + 24

2. 39 + 17

3. 65 + 58

© Corbettmaths 2018

4. 430 + 180

5. 453 + 219

6. 27 + 81 + 44

© Corbettmaths 2018

7. 927 + 304

8. 606 + 1,525

9. ☐ = 2,600 + 700

© Corbettmaths 2018

10.

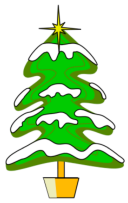

Stanley is posting Christmas cards.

On Monday he posted 34 Christmas cards.
On Tuesday he posted 28 Christmas cards.

How many Christmas cards has he posted altogether?

---

11. Write the two missing digits to make this **addition** correct

$$\begin{array}{r} \square\ 3 \\ +\ 1\ \square \\ \hline 9\ 8 \end{array}$$

---

12. Harry is 19 years old.
His grandad is 56 years older than Harry.

How old is Harry's grandad?

© Corbettmaths 2018

13. Write the missing number

170 $\xrightarrow{\text{is 40 more than}}$ 130

$\boxed{}$ $\xrightarrow{\text{is 40 more than}}$ 216

---

14. Jamie has £51
Spencer has £16 less than Jamie

How much money do they have in total?

£

---

15. Megan and her friends visit a café

Here is the menu.

Megan buys a tea, a hot chocolate and a water.

Menu	
Tea	£1.55
Coffee	£2.80
Water	75p
Lemonade	95p
Hot Chocolate	£1.90
Milkshake	£2.65

How much does Megan have to pay?

£

© Corbettmaths 2018

16. Write the three missing digits to make this **addition** correct

$$\begin{array}{r} 4\ \square\ 7 \\ +\ \square\ 5\ \square \\ \hline 6\ 8\ 2 \end{array}$$

17.

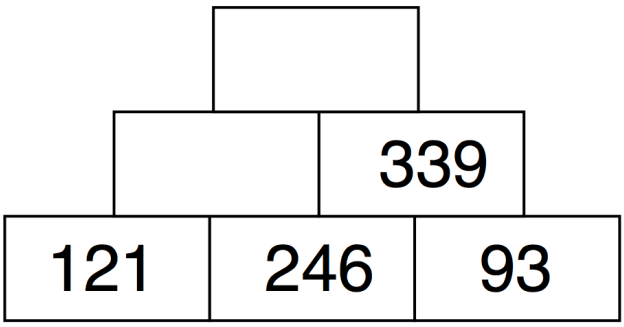

Below is an addition pyramid.

To find the number in a block, add the numbers in the two blocks below it.

Find the missing numbers in this addition pyramid

© Corbettmaths 2018

18.

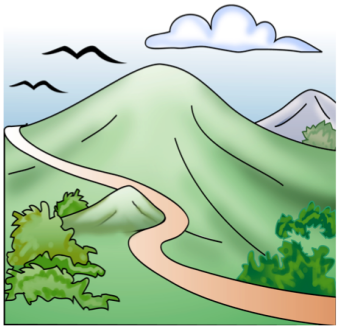

This table shows the heights of four hills.

Mountain	Height
Pen y Fan	886 metres
Scafell Pike	978 metres
Bowfell	902 metres
Ben Hope	927 metres

What is the combined height of the two tallest mountains?

m

---

19. Find the **sum** of 1,608 and 777

© Corbettmaths 2018

20. 1,792 + 2,163

21. 78,885 + 6,129

22. 161,030 + 42,773

© Corbettmaths 2018

23.

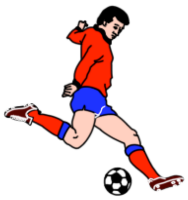

At a football match, there are 2,194 United fans and 7,857 City fans.

How many fans went to match in total?

---

24. Holly is saving money.

In January she saves £17.82
In February she saves £26.33
In March she saves £9.87

Work out how much money Holly has saved in total

£

© Corbettmaths 2018

25. Write down the number **ten thousand more than** 199,900

26. 33,508 people live in Trowbridge

26,949 people live in Frome

What is the total number of people that live in Trowbridge and Frome?

27. Work out the **sum** of 234,567 and 765,432

© Corbettmaths 2018

28. This table shows the number of people living in various cities in England.

City	Population
Brighton	273,369
Preston	190,687
Birmingham	1,224,136
Telford	166,641

How many more people live in Birmingham than the combined population of the other three cities?

© Corbettmaths 2018