Corbettmaths
primary

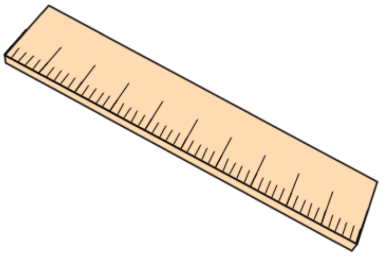

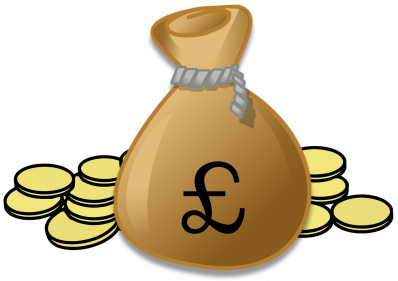

Subtraction

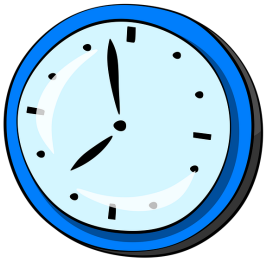

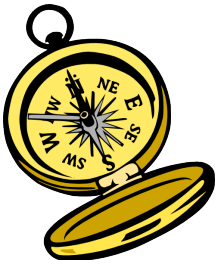

Tips

- Read each question carefully
- Attempt every question.
- Check your answers seem right.
- Always show your workings

Recap

Remember

- There are daily questions found at
  www.corbettmathsprimary.com/5-a-day/

© Corbettmaths 2018

1. 78 - 51

2. 72 - 16

3. 90 - 23

© Corbettmaths 2018

4. 580 - 149

5. 245 - 82

6. 838 - 159

© Corbettmaths 2018

7. 900 - 663

8. 2,512 - 740

9. ☐ = 5,200 - 1,800

© Corbettmaths 2018

10.

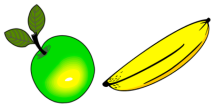

Chris buys an apple for 41p and a banana for 27p.

How much more does the apple cost than the banana?

p

---

11. Emma is 14 years old.
Her grandmother is 70 years old.

How many years younger is Emma than her grandmother?

© Corbettmaths 2018

12. Write the two missing digits to make this **subtraction** correct

$$\begin{array}{r} 9\ \square \\ -\ \square\ 2 \\ \hline 5\ 4 \end{array}$$

---

13. Write the missing number

155 $\xrightarrow{\text{is 40 more than}}$ 115

212 $\xrightarrow{\text{is 40 more than}}$ $\square$

© Corbettmaths 2018

14. Grayson has 58 marbles.
Mason has 312 marbles.

How many more marbles does Mason have than Grayson?

15. Write the number six less than **nine hundred and three**

© Corbettmaths 2018

16. Work out the **difference** between 4,500 and 750

---

17. Aiden has £95
Riley has £26 less than Aiden.
Alice has £17 less than Riley.

How much money do they have in total?

£

© Corbettmaths 2018

18. Write the three missing digits to make this **subtraction** correct

$$\begin{array}{r} 5\ \square\ 7 \\ -\ \square\ 8\ \square \\ \hline 2\ 4\ 3 \end{array}$$

---

19. This table shows the lengths of three rivers.

River	Length in kilometres
Nile	6,853
Thames	346
Mississippi	3,734

How much longer is the Nile than the combined lengths of the other two rivers?

kilometres

© Corbettmaths 2018

20. 5,712 - 4,163

21. 28,805 - 6,129

22. 161,030 - 42,132

© Corbettmaths 2018

23.

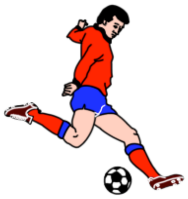

At a football match, there are 7,194 United fans and 16,057 City fans.

How many more fans do City have?

---

24. Grace is saving money for a new guitar.

The guitar costs £149.50

In January she saved £37.75
In February she saved £18.11

Work out how much more money Grace needs to save

£

© Corbettmaths 2018

25. Write down the number fifty less than **one million**

26. Work out the **difference** between of 234,567 and 705,426

© Corbettmaths 2018

27. This table shows the number of people living in various cities in England.

City	Population
Brighton	273,369
Preston	190,687
Birmingham	1,224,136
Telford	166,641

How many more people live in Birmingham than Brighton?

© Corbettmaths 2018