


Donkey Rides

Write down how many minutes past the hour these clocks are telling you. Look out for **quarter** and **half past**!

1.



2.



3.



4.



5.

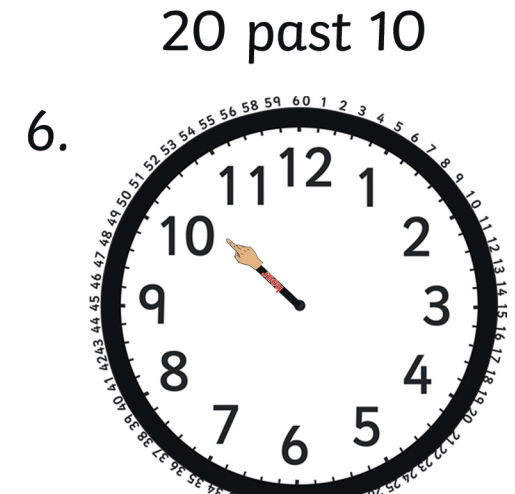

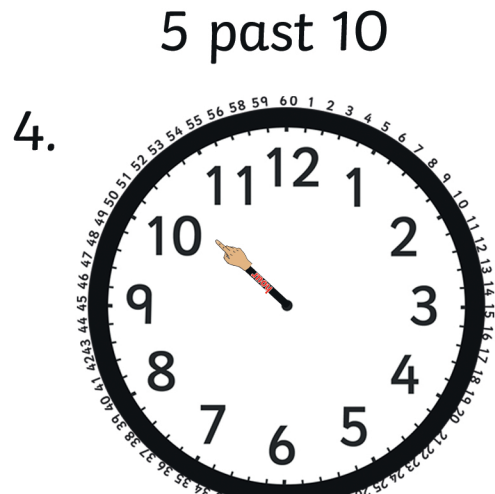
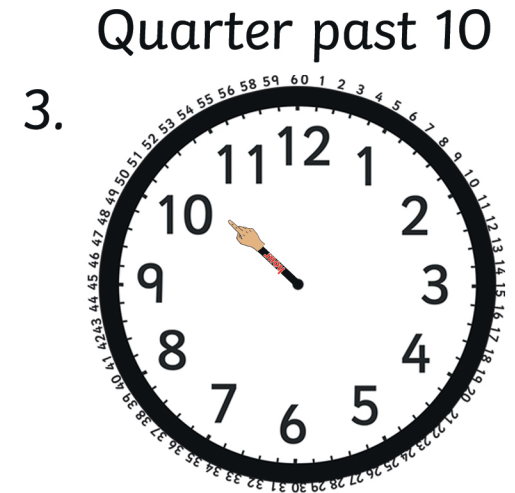
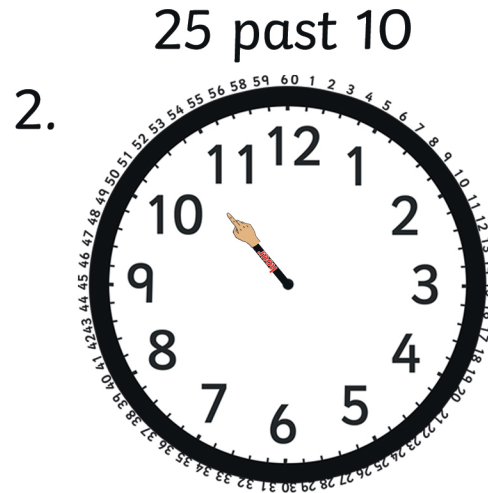
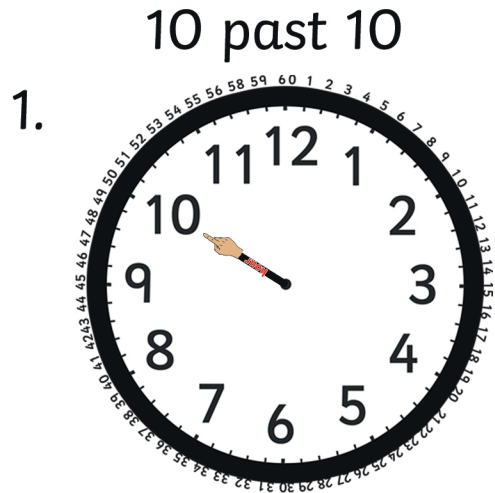


6.



Donkey Rides

Draw the minute hand on these clocks to show the written time:



Donkey Rides


Draw or write the correct times:

1.




Quarter to 8

2.




Quarter past 12

3.




Half past 4

4.




Quarter to 8

5.



Quarter past 12

6.



Donkey Rides

Draw a line to match the clocks to the correct times:

1.



20 past 5

2.



5 past 5

3.



Quarter past 8

6.



Half past 2