# Traffic Survey and Block Diagrams Activity

Name: ..... Date: .....

| | cars | buses or coaches | vans | lorries | motorbikes | bicycles |
|---|---|---|---|---|---|---|
| | 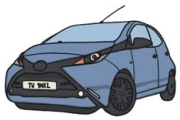 | 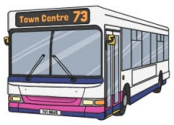 | 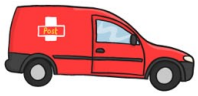 | 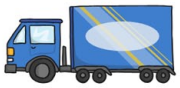 | 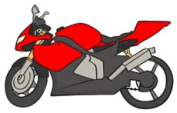 | 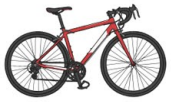 |
| Tally | | | | | | |
| Total | | | | | | |

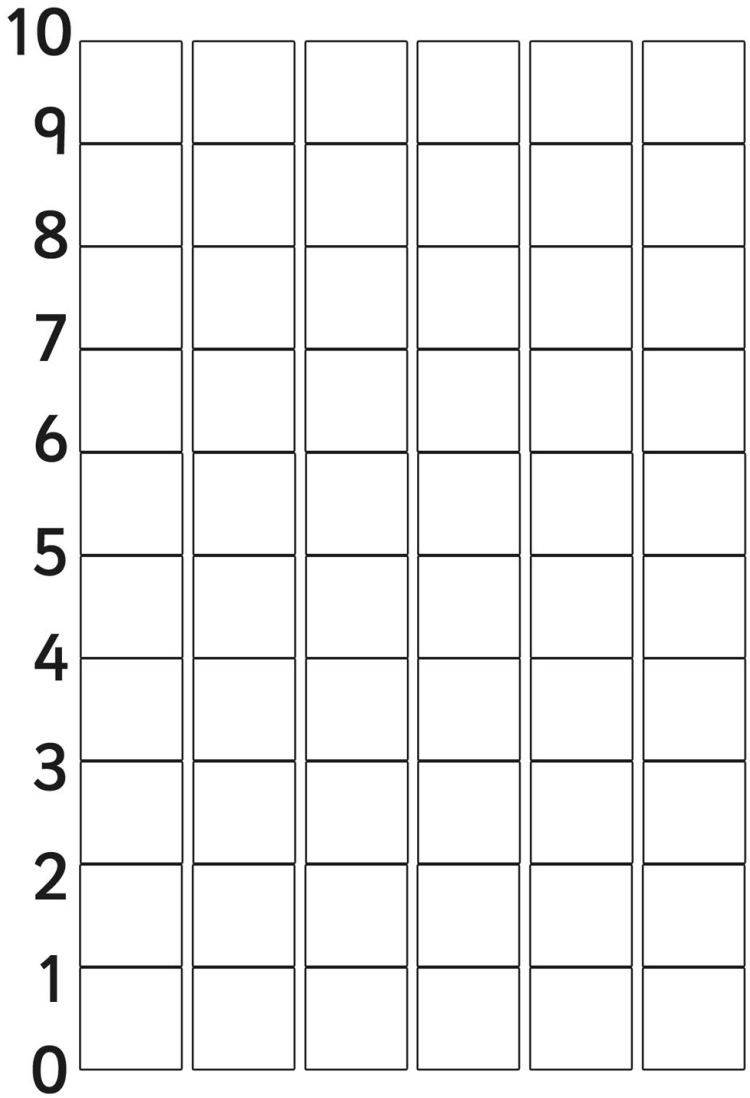


## Questions

1. Which one is the least?

_____

2. Which one is the greatest?

_____

3. Are any of them equal?

_____

4. What is the difference between the greatest and least?

_____