P/2 Numeracy MONDAY

L.I. - I can add 2 parts together.

1.

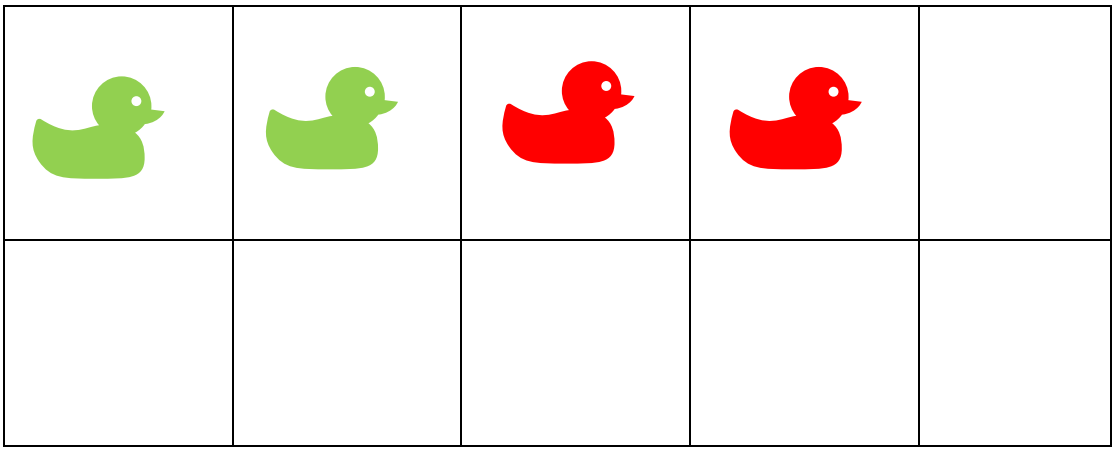

Look at the ten-frame. Can you write a number sentence to show the addition calculation?

_____ + _____ =

2.

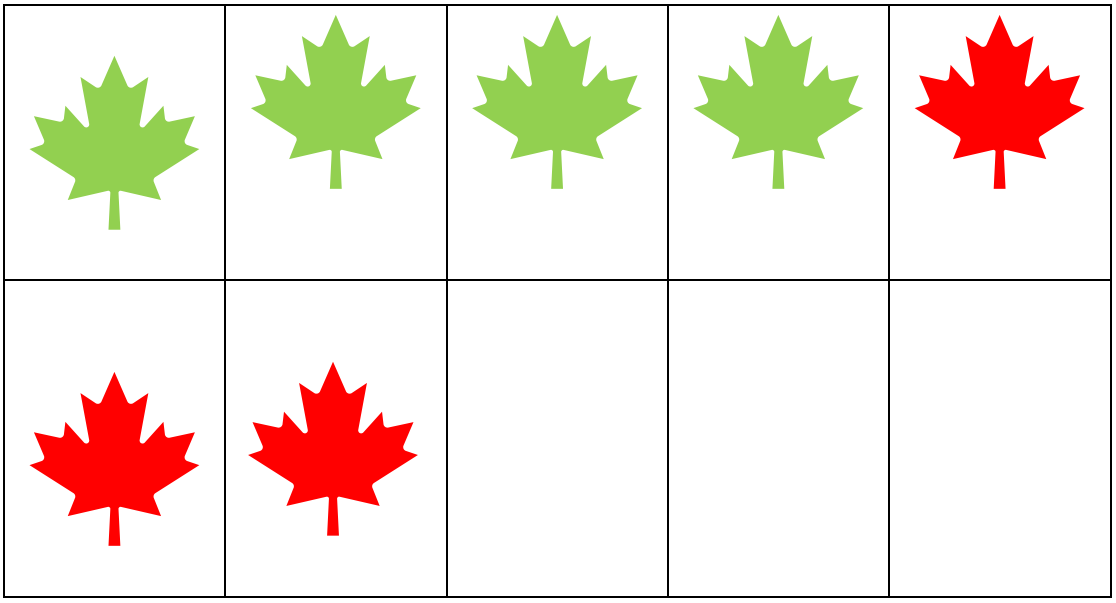

Can you write a number sentence for this ten-frame?

____ + _____ =

3. Can you answer this adding together question? Use the ten-frame to help you.
   Old MacDonald has 4 horses.

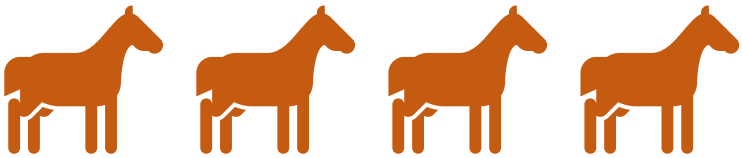

He also has 5 sheep.

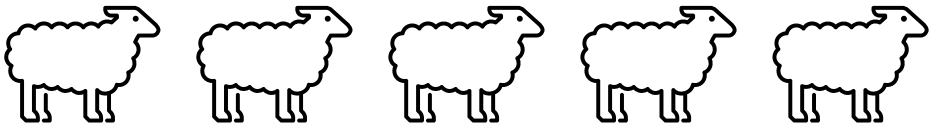

How many animals does Old MacDonald have altogether?

___ + ___ =