P1/2 numeracy Thursday

L.I: I can make systematic number bonds.

1.

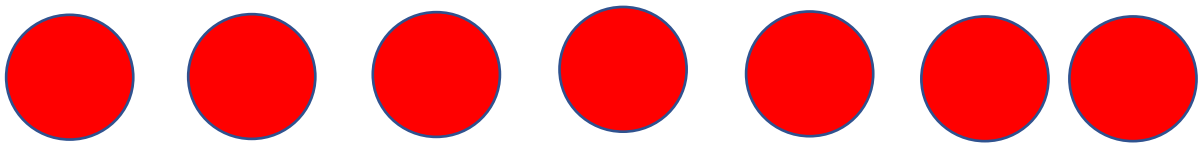

Can you work out the missing number bond from this set?

7 + 0

6 + 1

+

4 + 3

3 + 4

2 + 5

+

0 + 7

2. Can you find all of the number bonds for 8? Use a systematic approach. 😊

3.

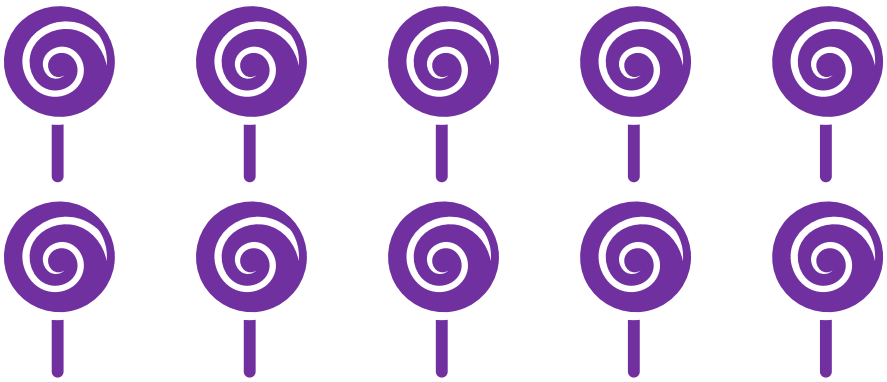

There are 10 lollipops.

If I give 4 to my friend, how many will I have left? Draw a circle around the 4 I am giving away, that will help you to see how many are left.