Digital and Analogue Clocks

Match the different ways of representing the same time.

Quarter past nine

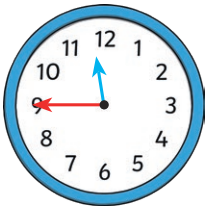

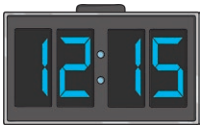

Quarter to five

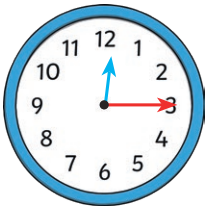

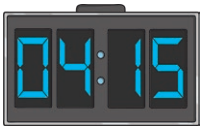

Quarter to twelve

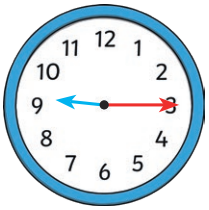

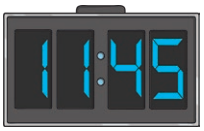

Quarter past six

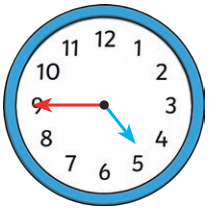

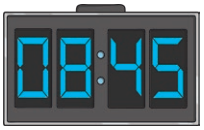

Quarter to nine

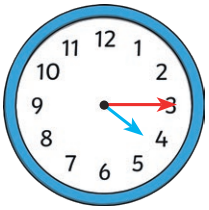

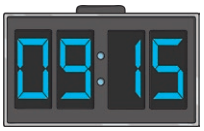

Quarter to seven

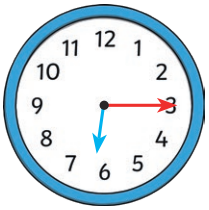

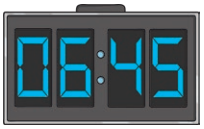

Quarter past four

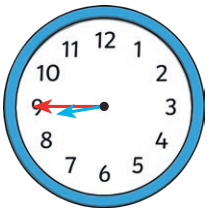

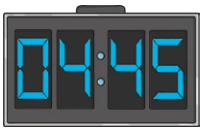

Quarter past twelve

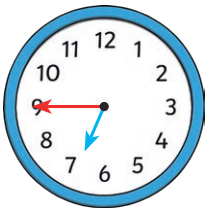

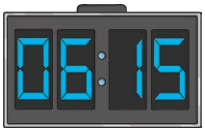

Digital and Analogue Clocks **Answers**

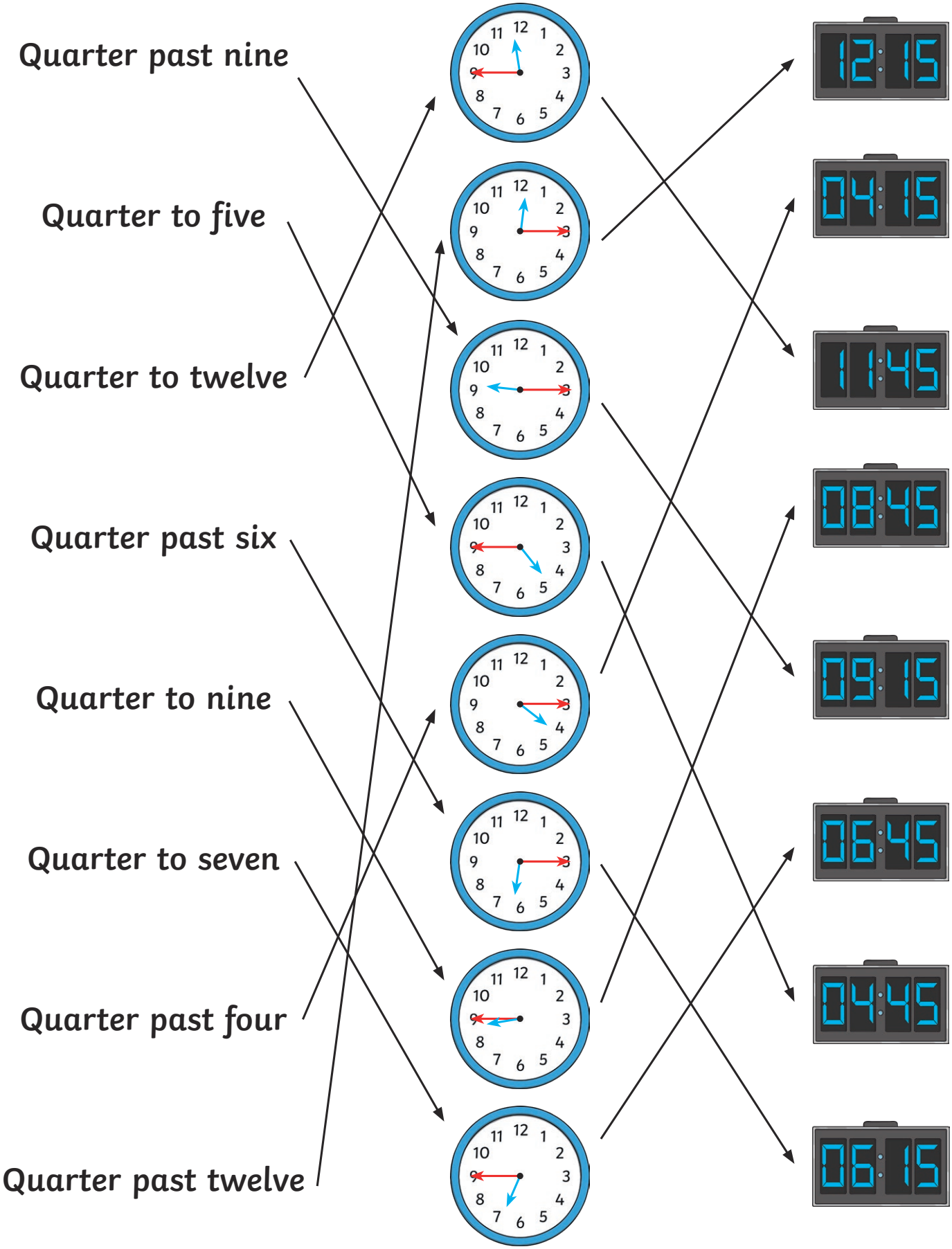

Match the different ways of representing the same time.