Quarter Past

Read the times and show them on the clock faces by drawing the minute hand and hour hand.

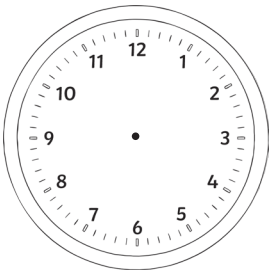

quarter past 12

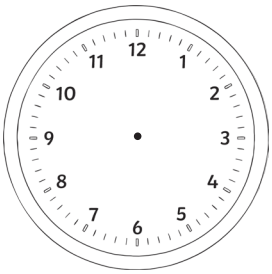

quarter past 1

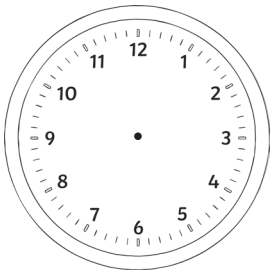

quarter past 10

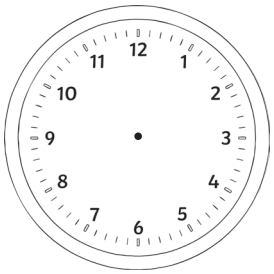

quarter past 3

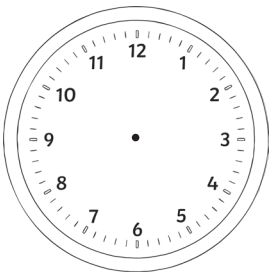

quarter past 8

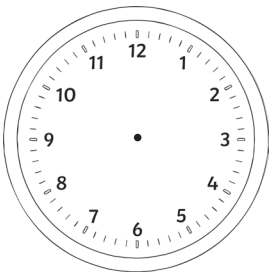

quarter past 7

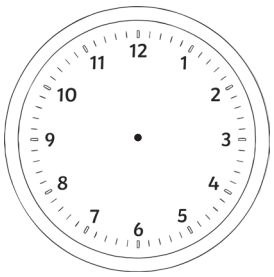

quarter past 9

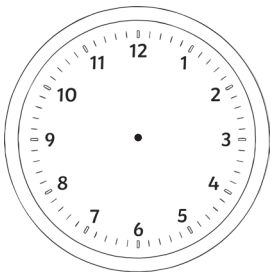

quarter past 2

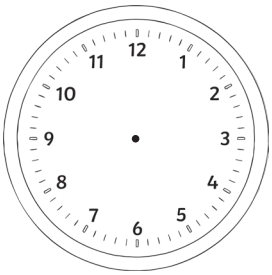

quarter past 4

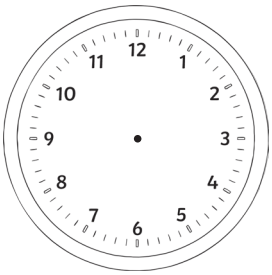

quarter past 5

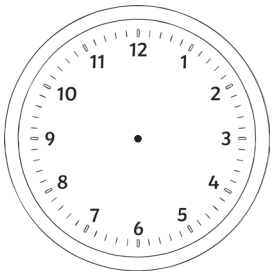

quarter past 6

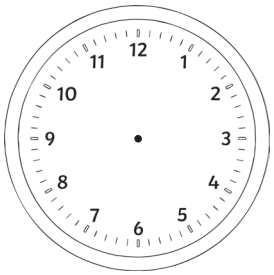

quarter past 11

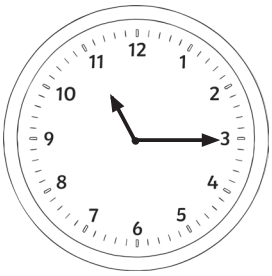

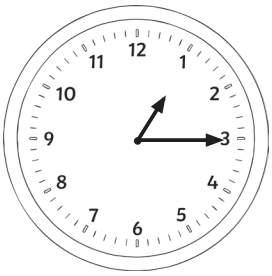

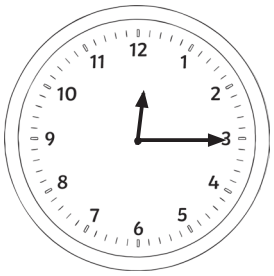

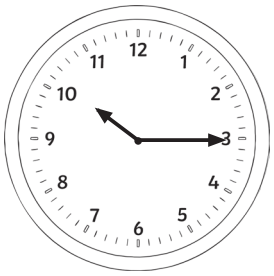

visit twinkl.com

Quarter Past - Answers

Read the times and show them on the clock faces by drawing the minute hand and hour hand.

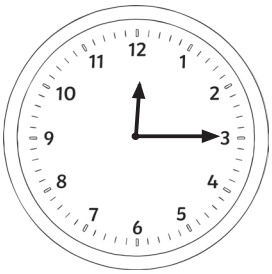

quarter past 12

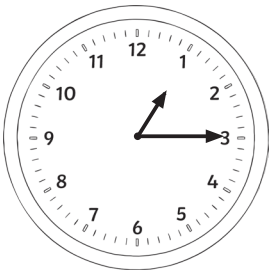

quarter past 1

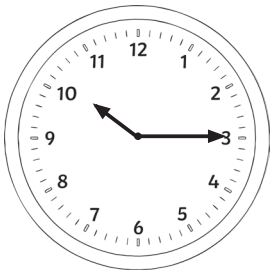

quarter past 10

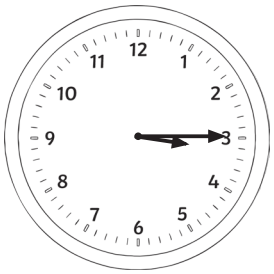

quarter past 3

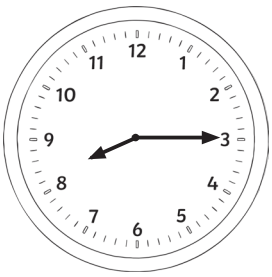

quarter past 8

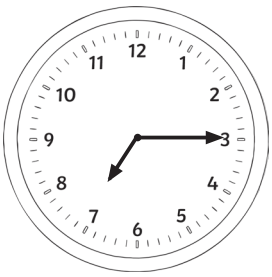

quarter past 7

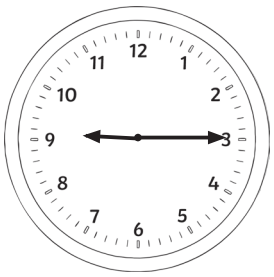

quarter past 9

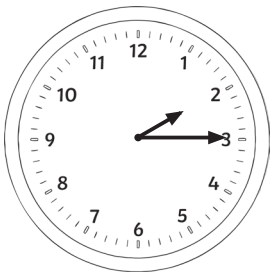

quarter past 2

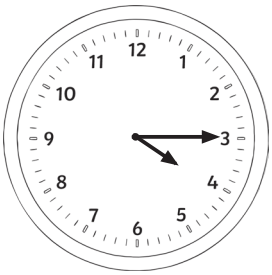

quarter past 4

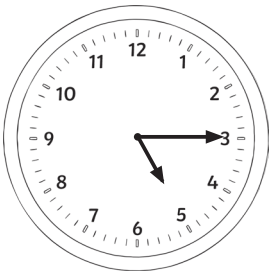

quarter past 5

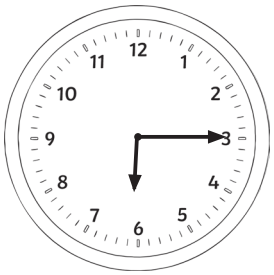

quarter past 6

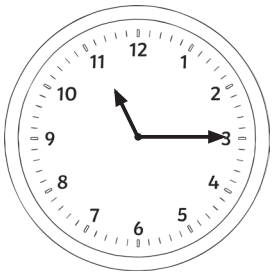

quarter past 11

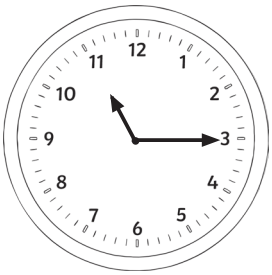

quarter past 11

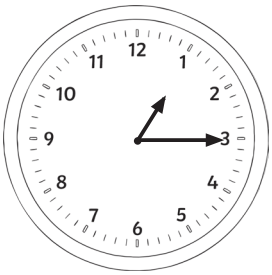

quarter past 1

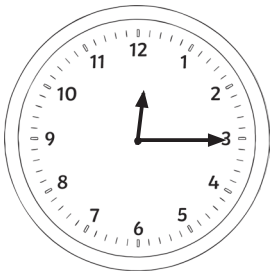

quarter past 12

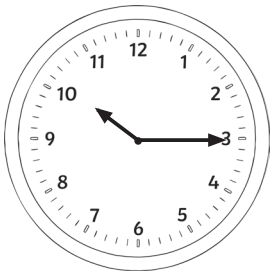

quarter past 10

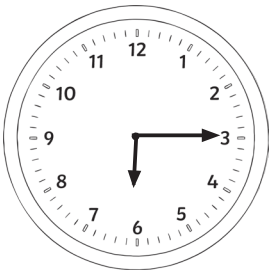

quarter past 6

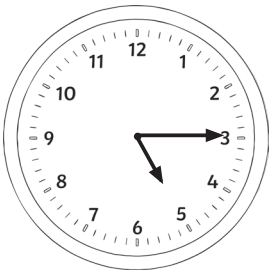

quarter past 5

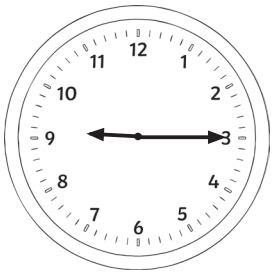

quarter past 9

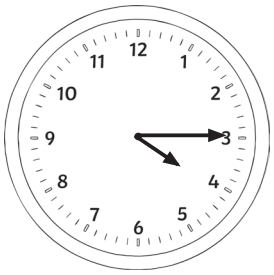

quarter past 4