Half Hours – Draw the hands (12 hour digital) 1

Name: **Date:**

- Draw the missing hands on each clock.

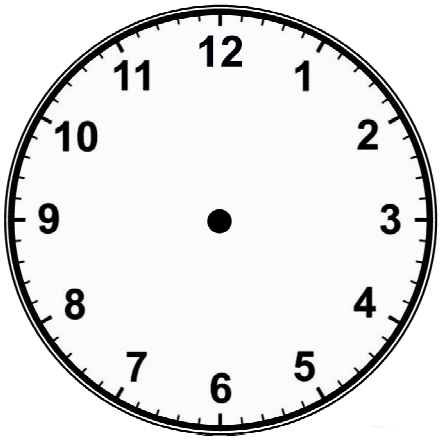	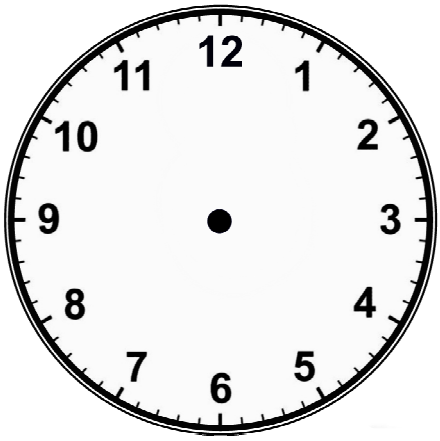	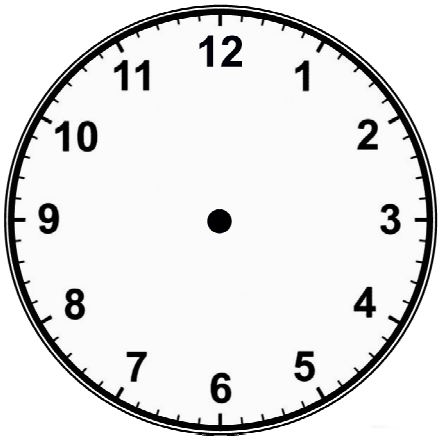
9:30	8:30	2:30
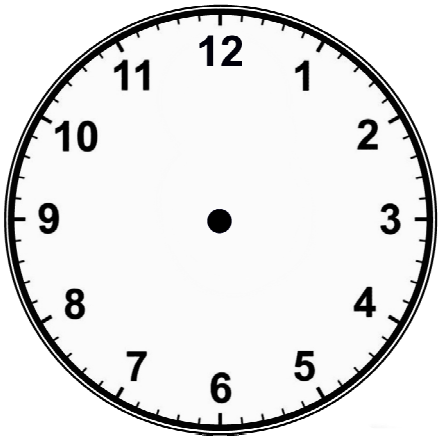	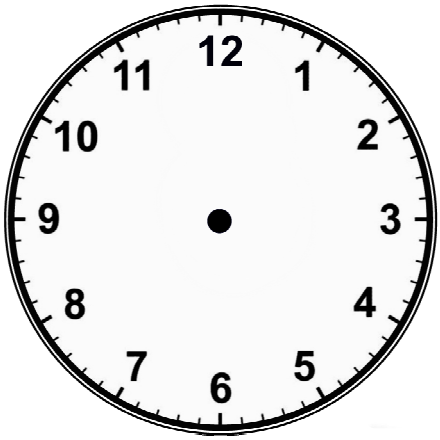	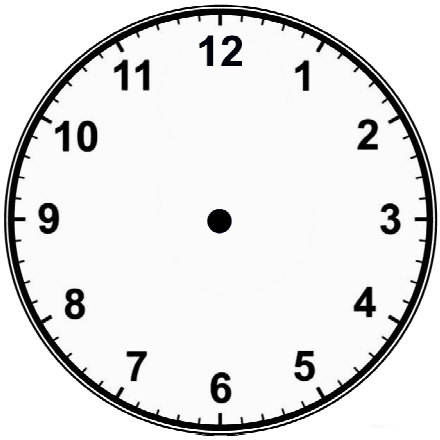
5:30	3:00	6:30
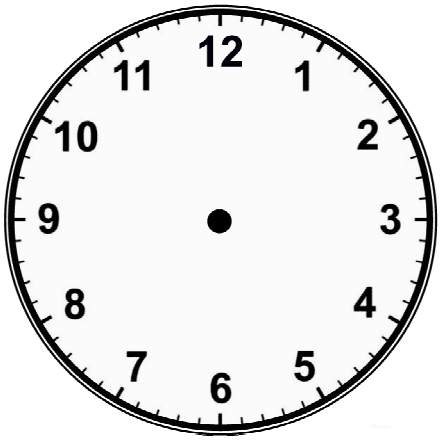	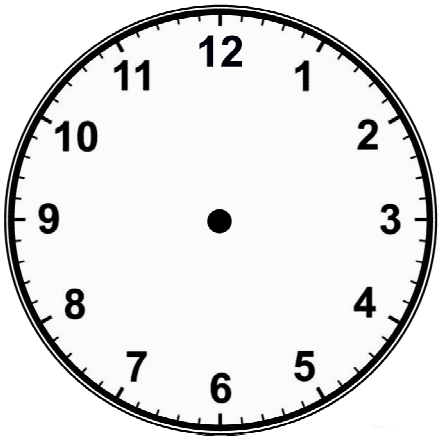	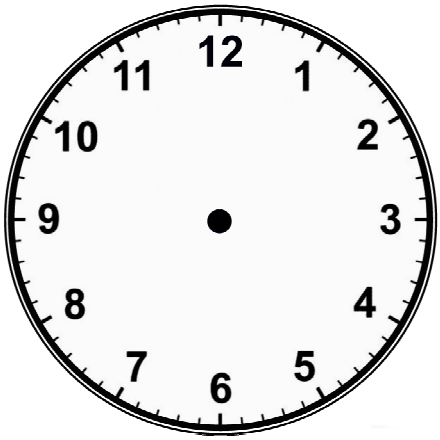
5:00	6:00	4:30

© www.snappymaths.com For non-commercial, educational use only.