Traffic Survey and Block Diagrams Activity

Name: ..... Date: .....

	cars	buses or coaches	vans	lorries	motorbikes	bicycles
	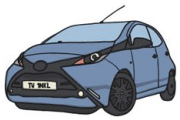	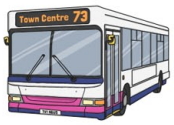	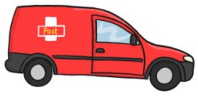	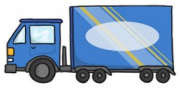	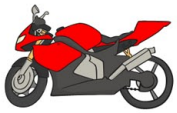	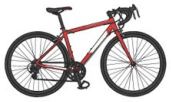
Tally						
Total						

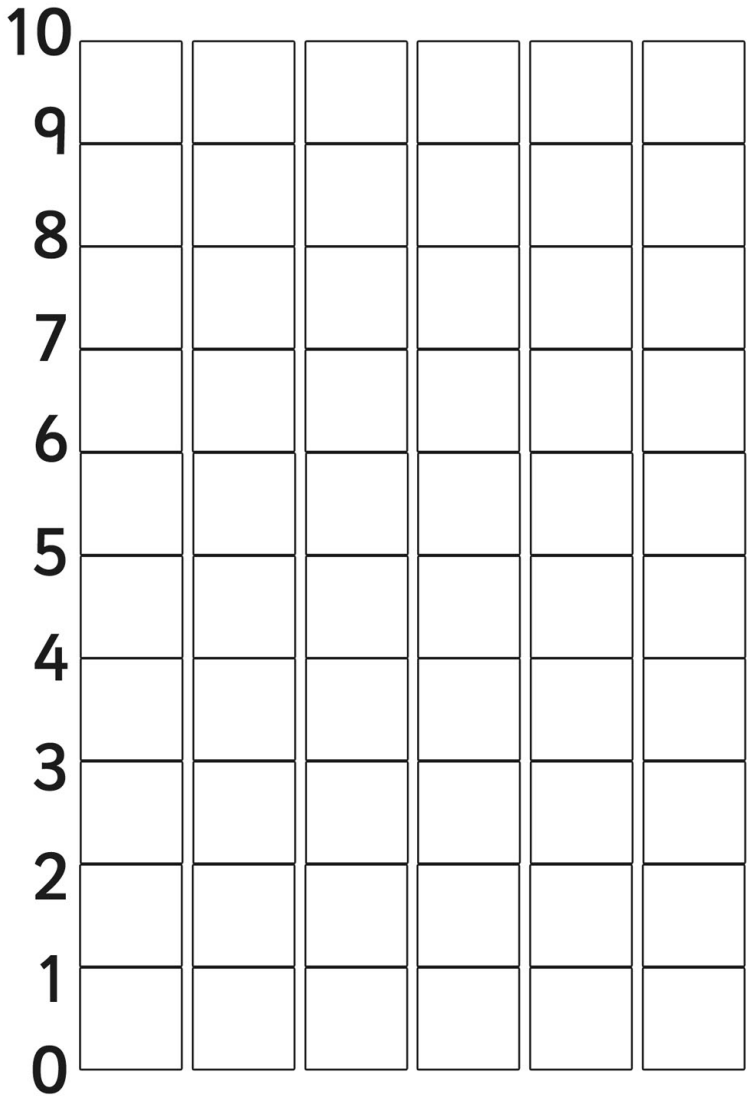

Questions

1. Which one is the least?

_____

2. Which one is the greatest?

_____

3. Are any of them equal?

_____

4. What is the difference between the greatest and least?

_____