Date_____ Name_____

# How much money is in my piggy bank?

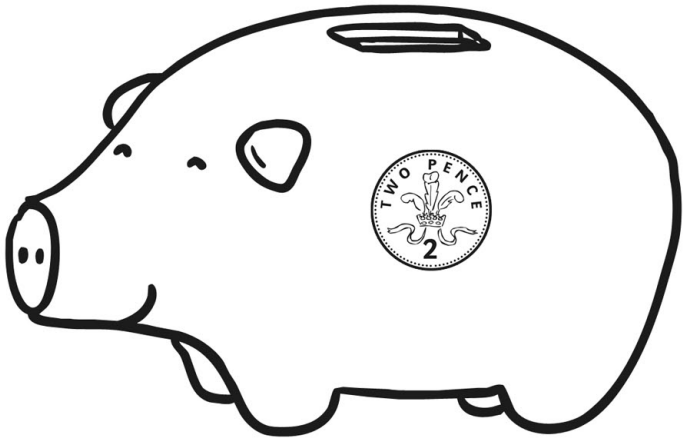


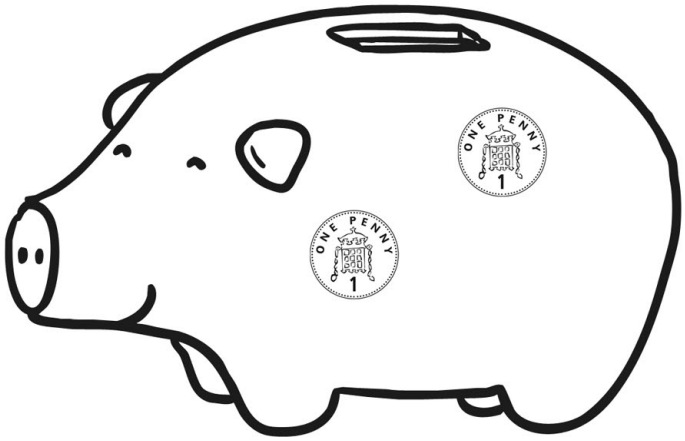



Copyright © Twinkl Ltd

Date_____ Name_____

# How much money is in my piggy bank?

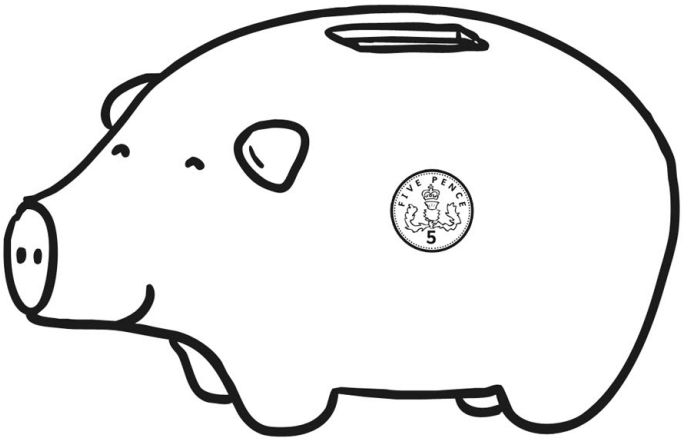


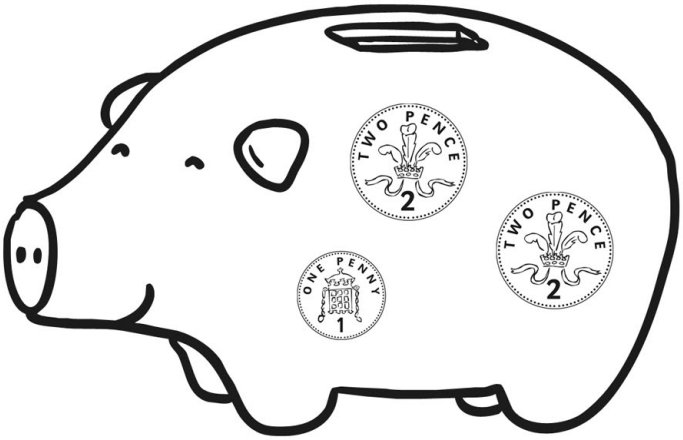


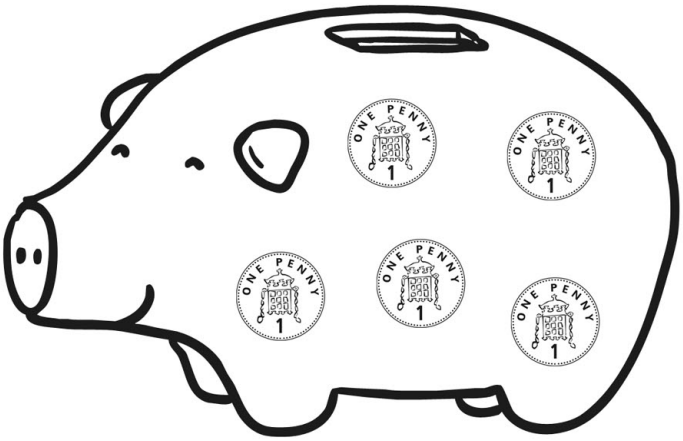



Copyright © Twinkl Ltd

Date_____ Name_____

# How much money is in my piggy bank?

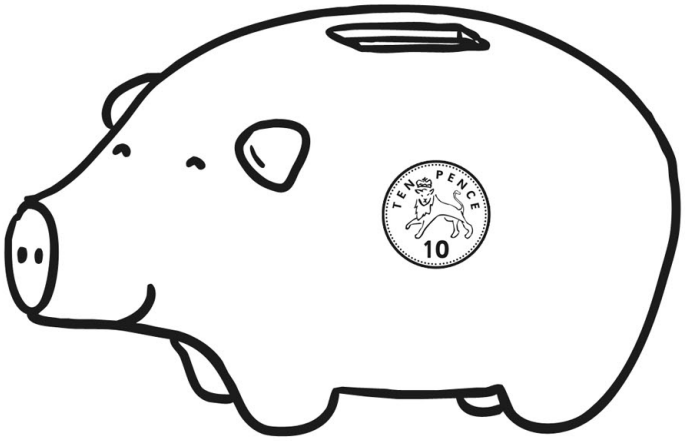


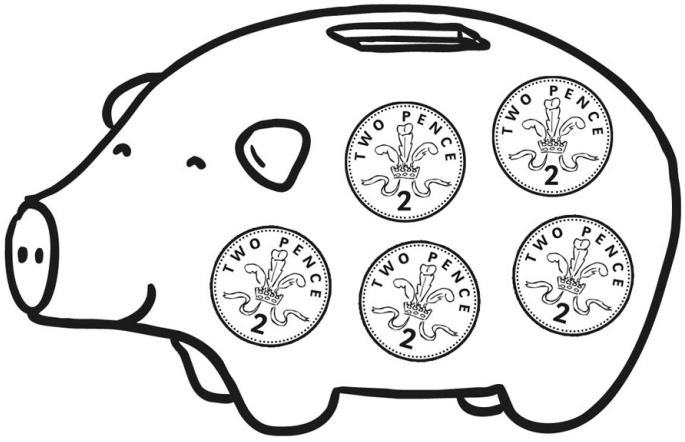


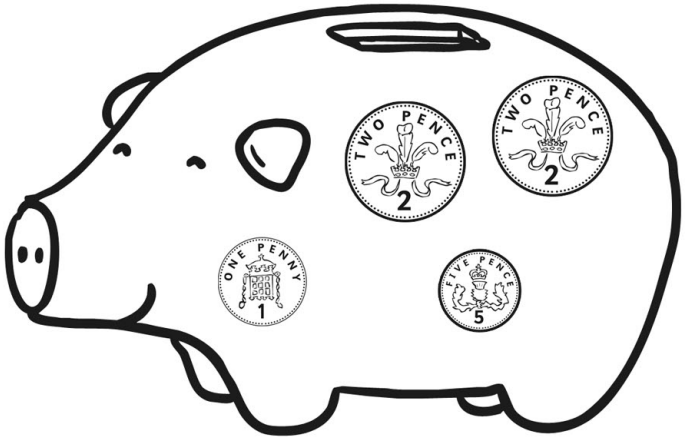



Copyright © Twinkl Ltd

Date_____ Name_____

# How much money is in my piggy bank?

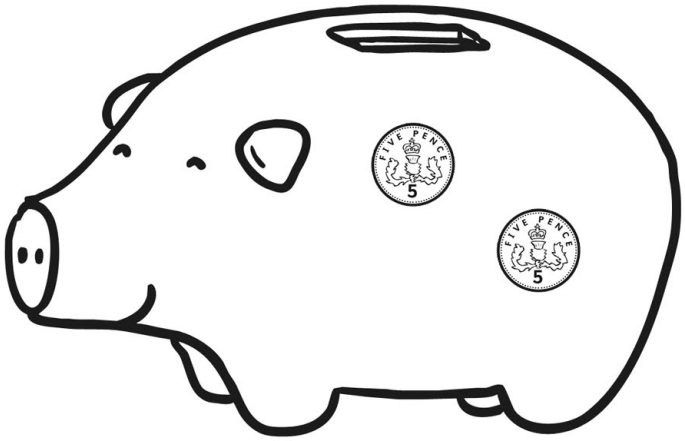


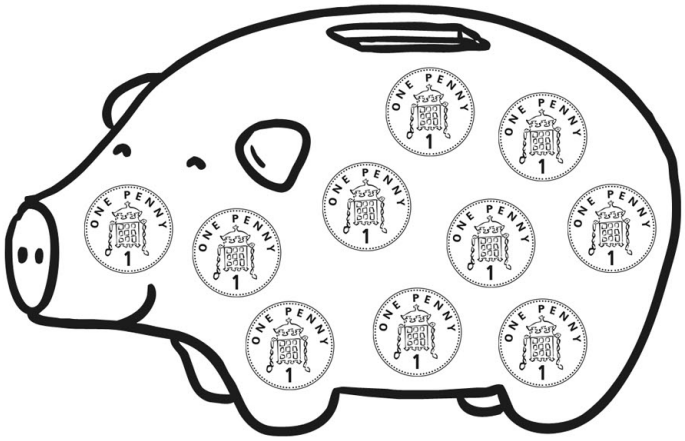


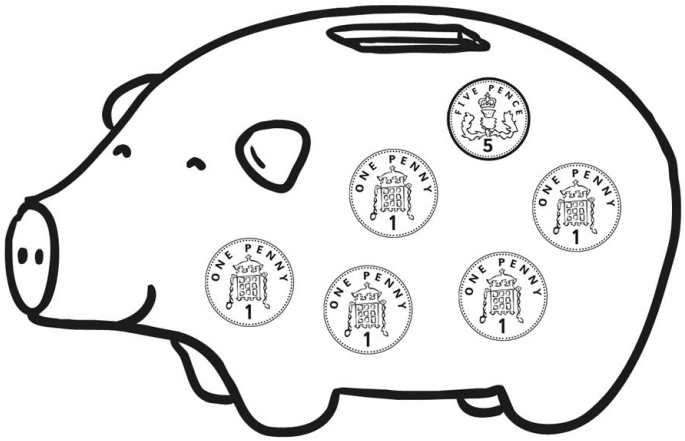



Copyright © Twinkl Ltd

Date_____ Name_____

# How much money is in my piggy bank?

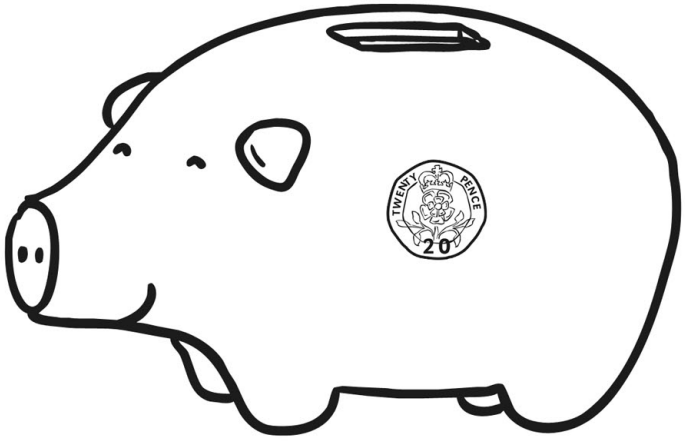


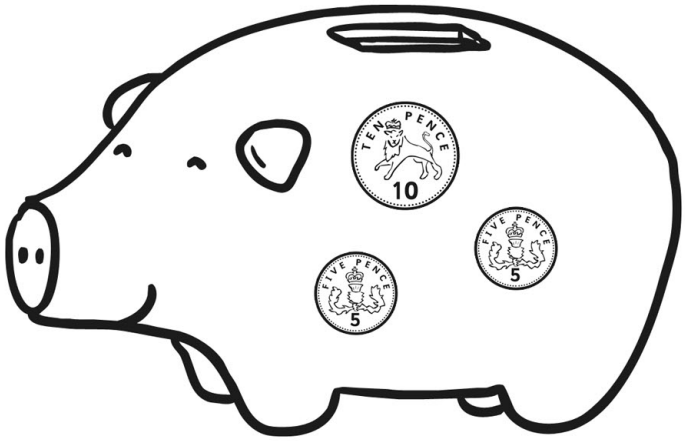


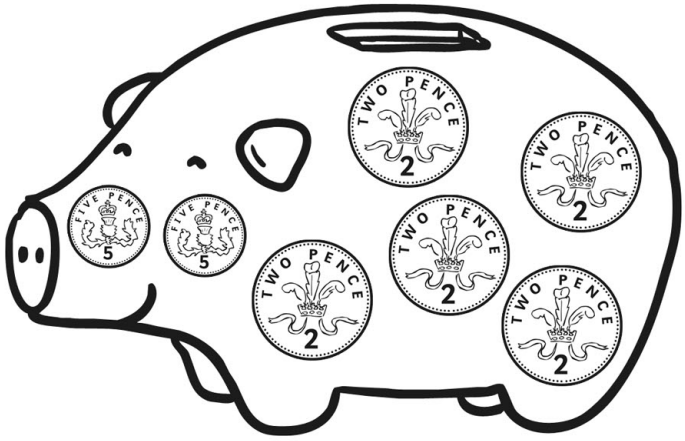



Copyright © Twinkl Ltd

Date_____ Name_____

# How much money is in my piggy bank?

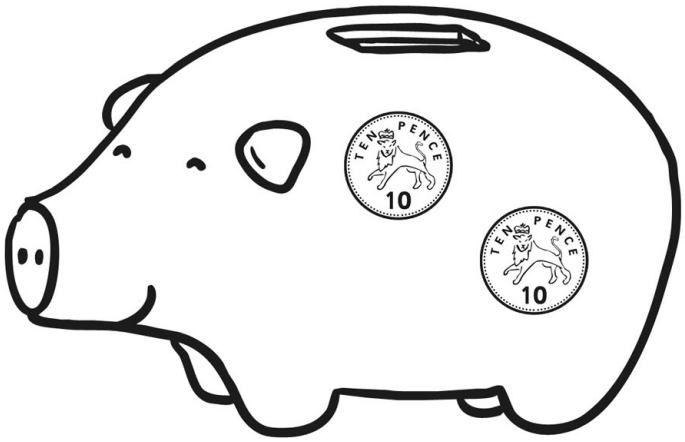


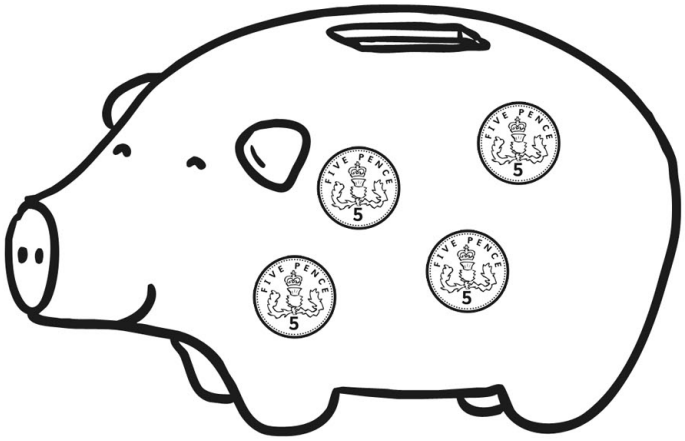


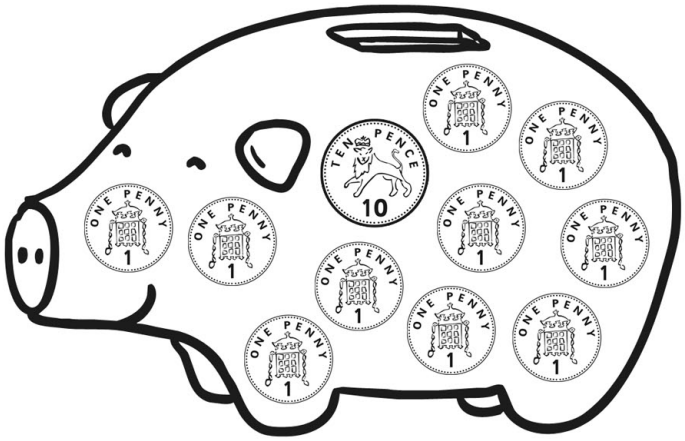



Copyright © Twinkl Ltd

Date_____ Name_____

# How much money is in my piggy bank?

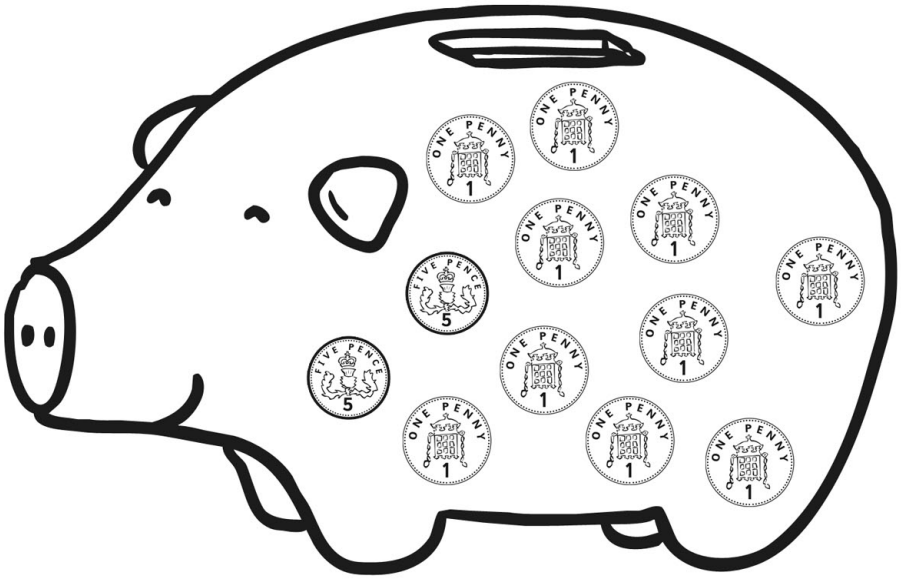


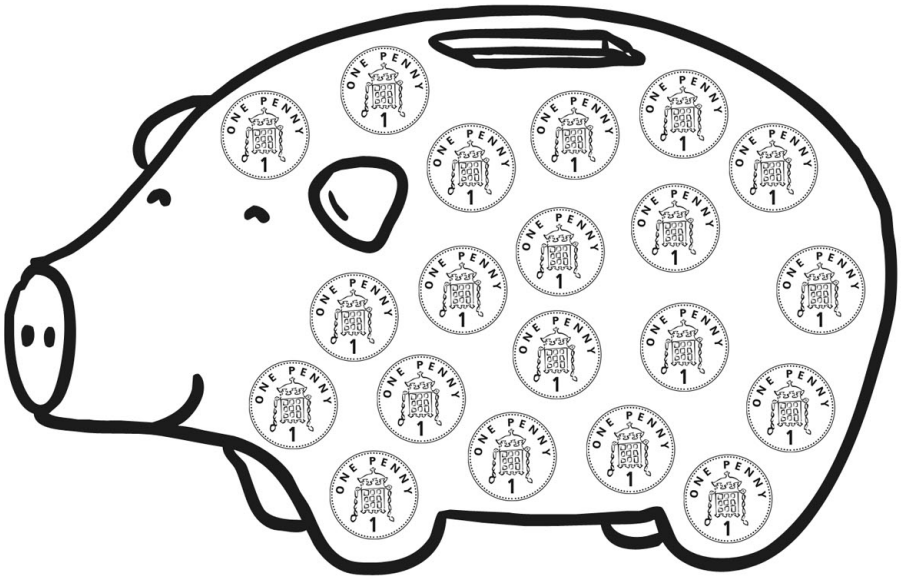


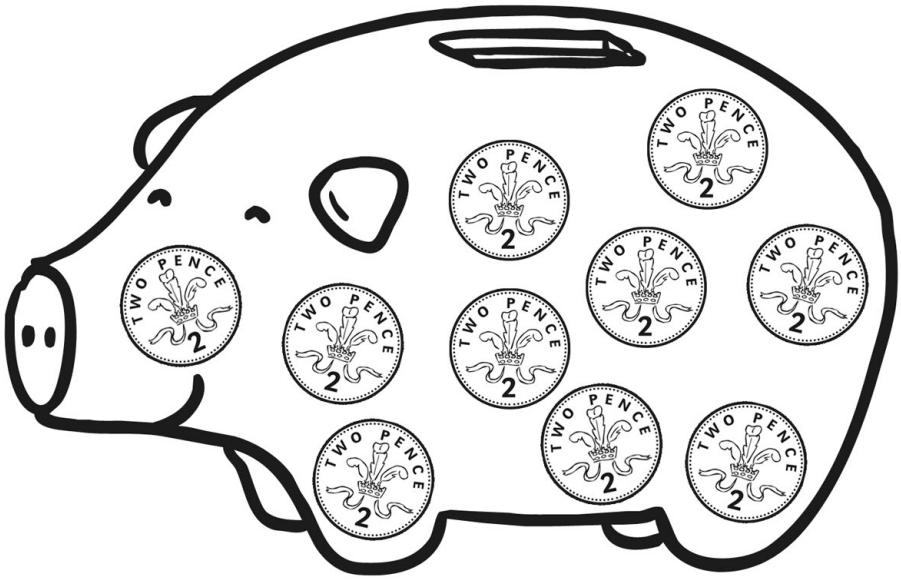



Copyright © Twinkl Ltd

Date_____ Name_____

# How much money is in my piggy bank?

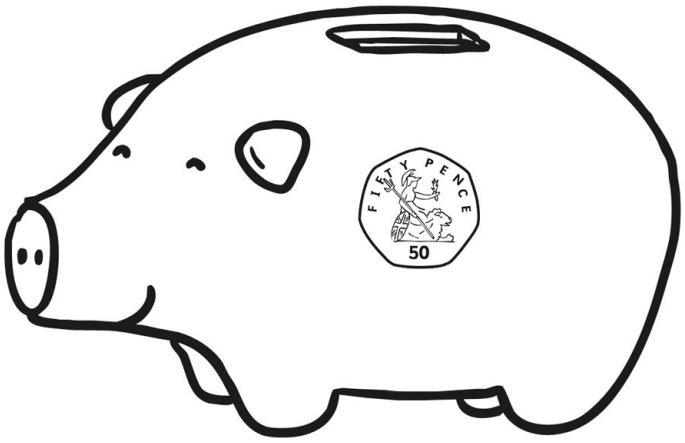


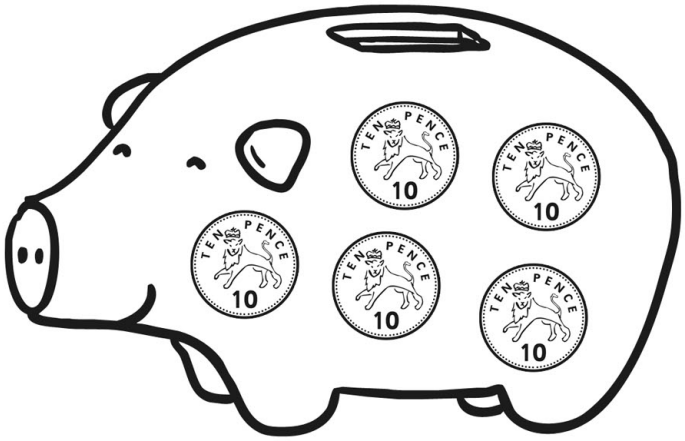


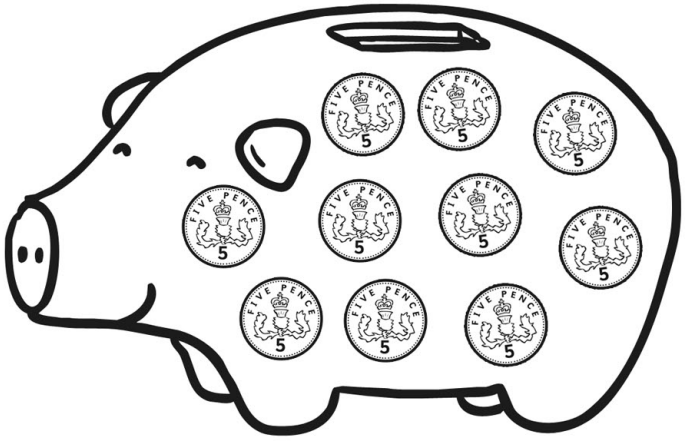



Copyright © Twinkl Ltd

Date_____ Name_____

# How much money is in my piggy bank?

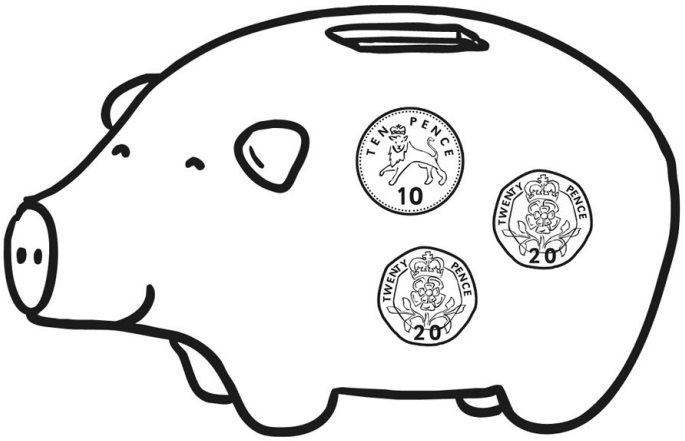


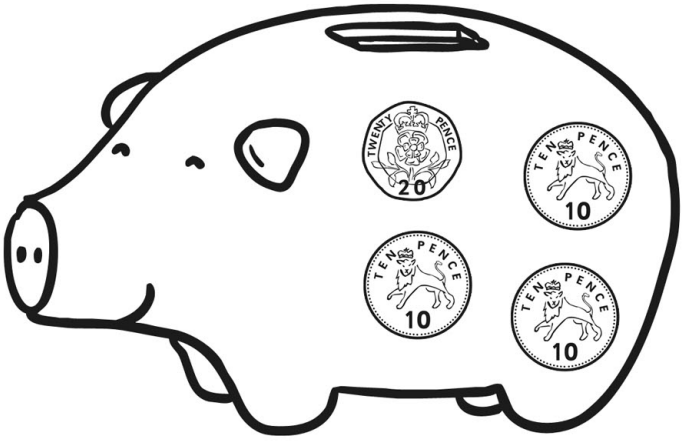


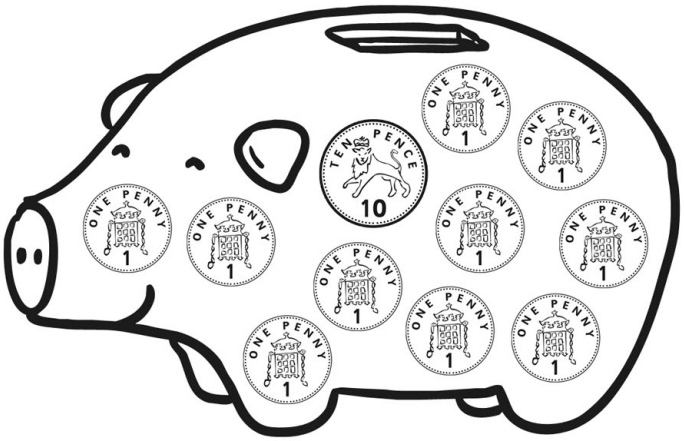



Copyright © Twinkl Ltd

Date_____ Name_____

# How much money is in my piggy bank?

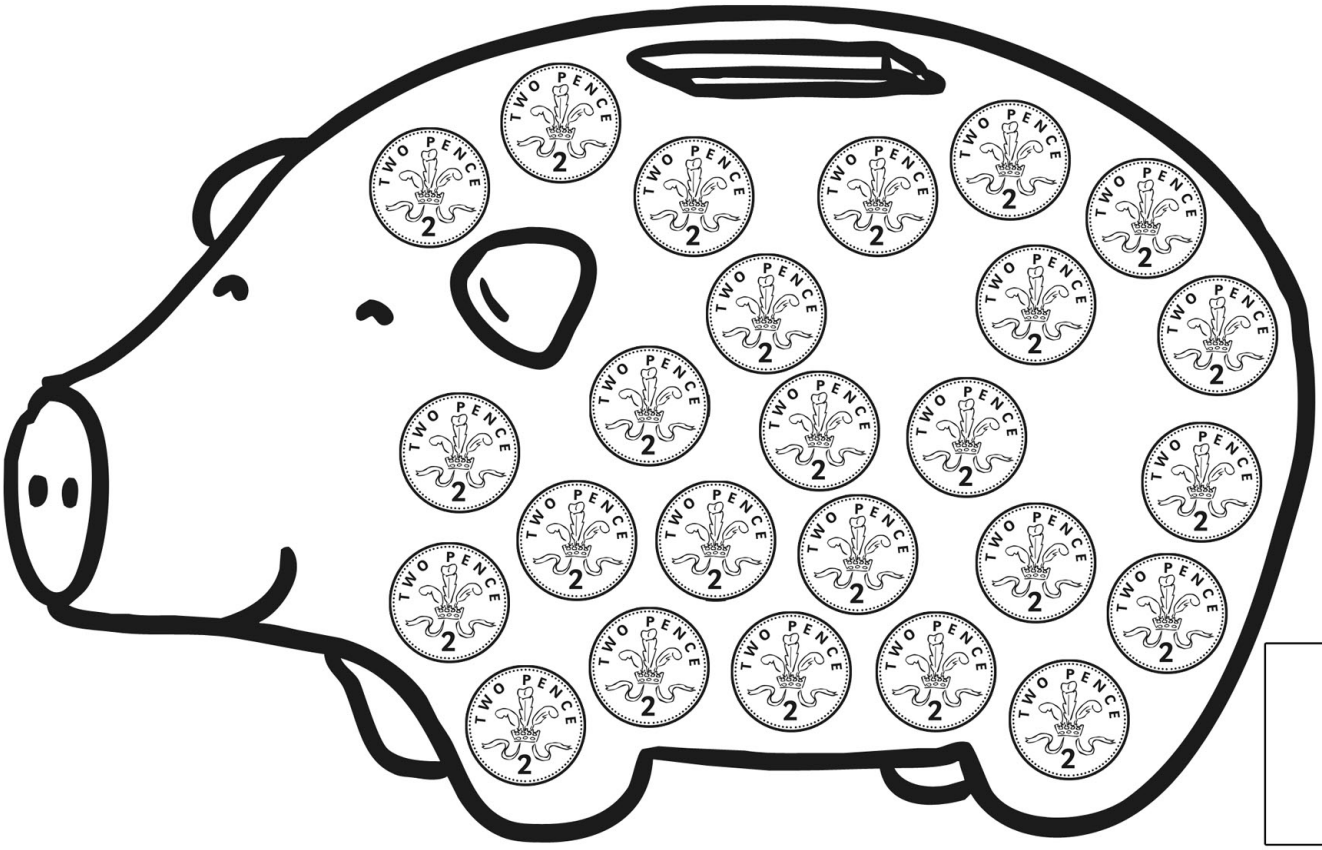


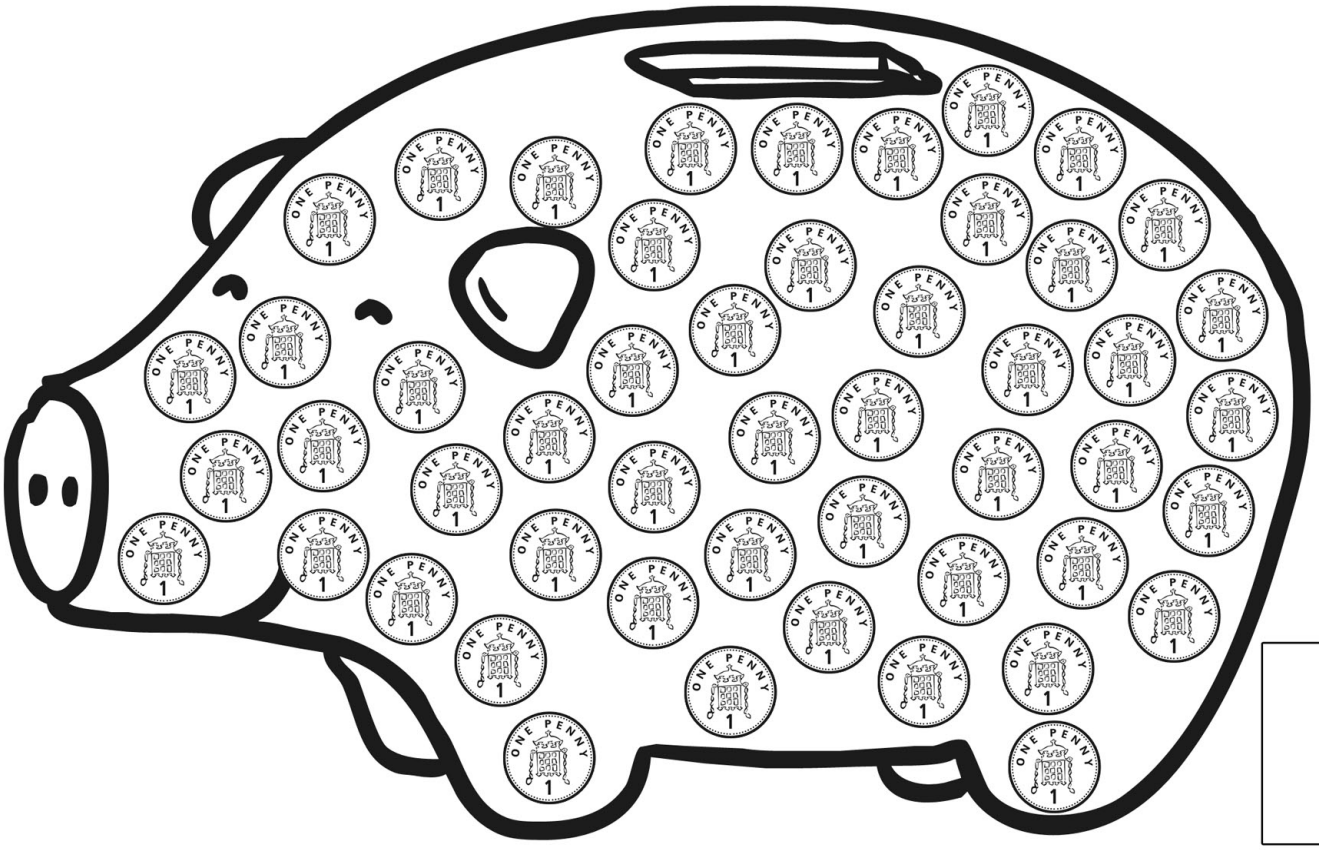



Copyright © Twinkl Ltd

Date_____ Name_____

# Using the cut out coins, how many ways can you make 2p?

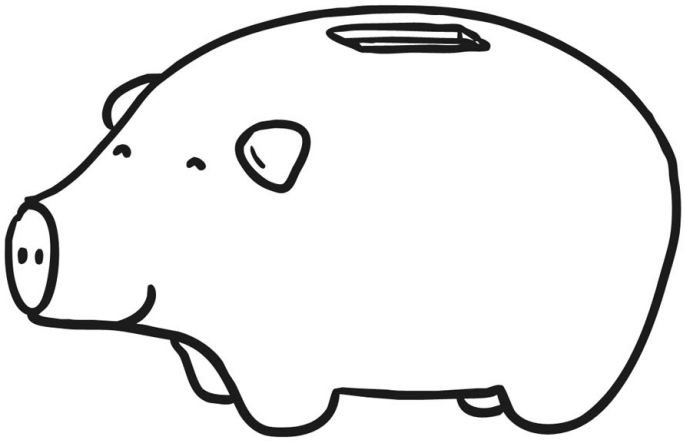

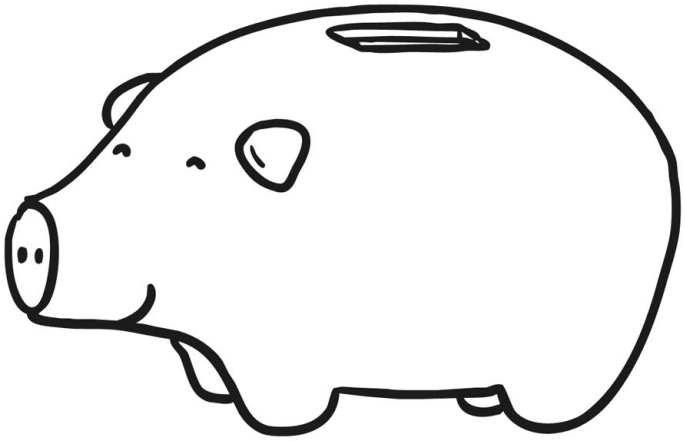


Copyright © Twinkl Ltd

Date_____ Name_____

# Using the cut out coins, how many ways can you make 5p?

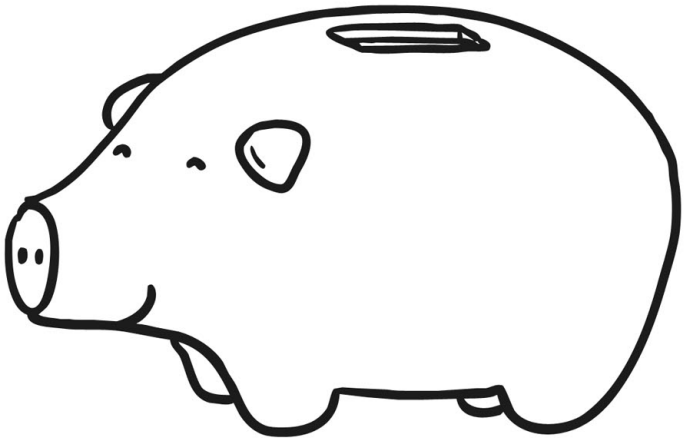

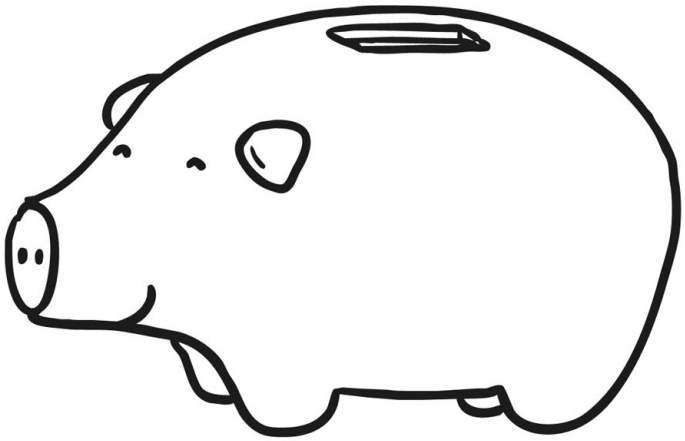

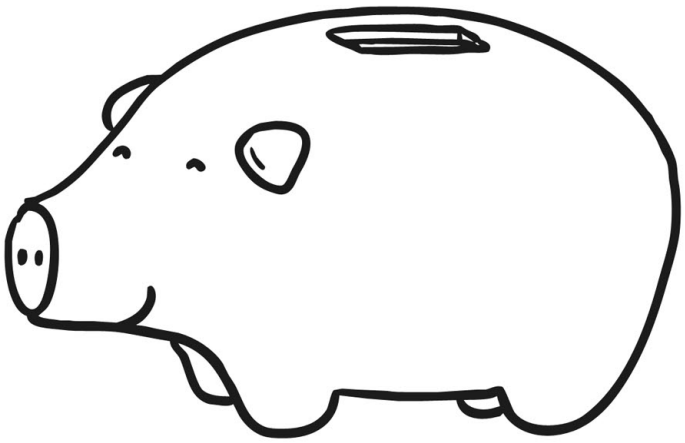


Copyright © Twinkl Ltd

Date_____ Name_____

# Using the cut out coins, how many ways can you make 10p?

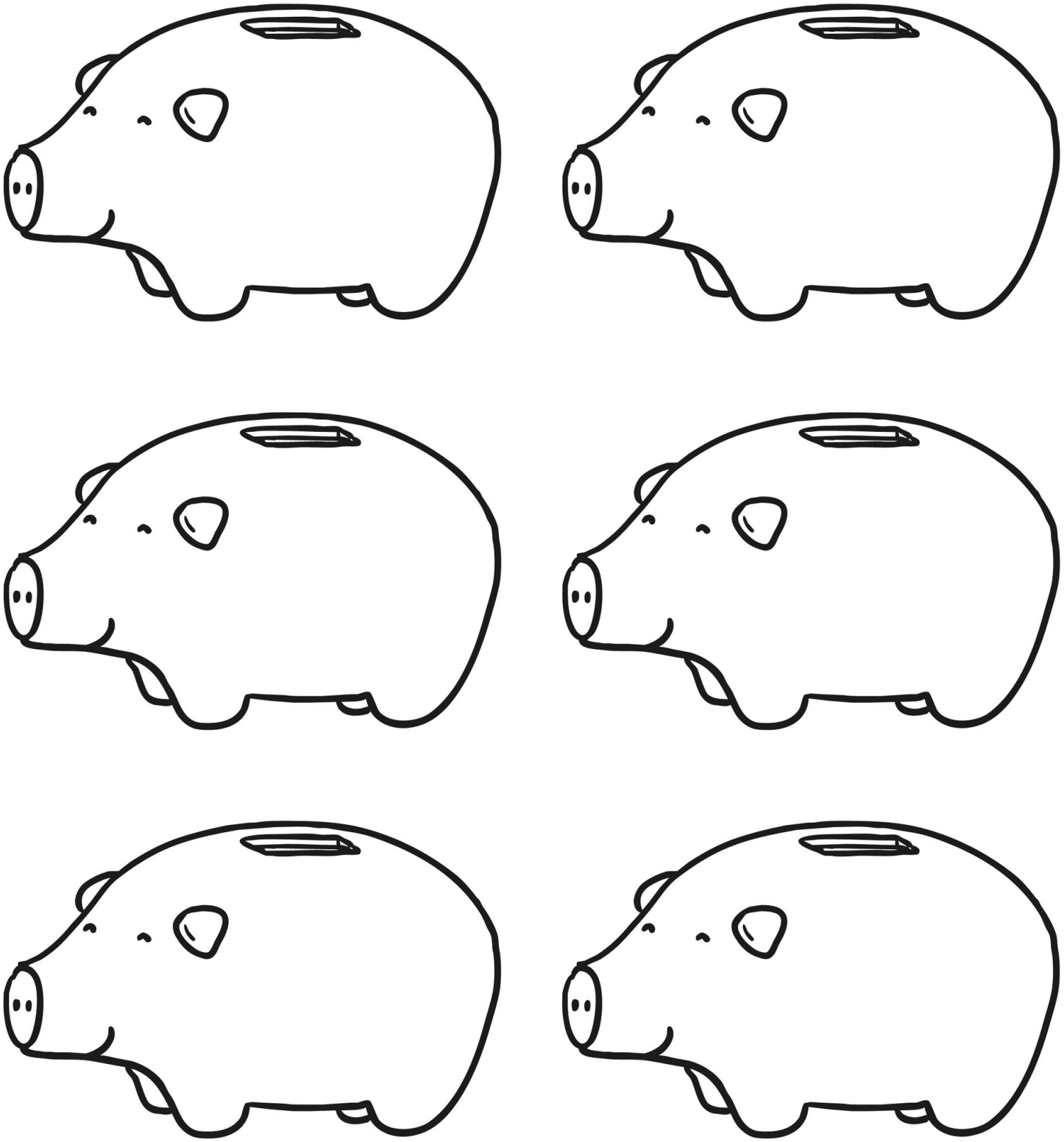


Copyright © Twinkl Ltd

Date_____ Name_____

# Using the cut out coins, how many ways can you make 20p?

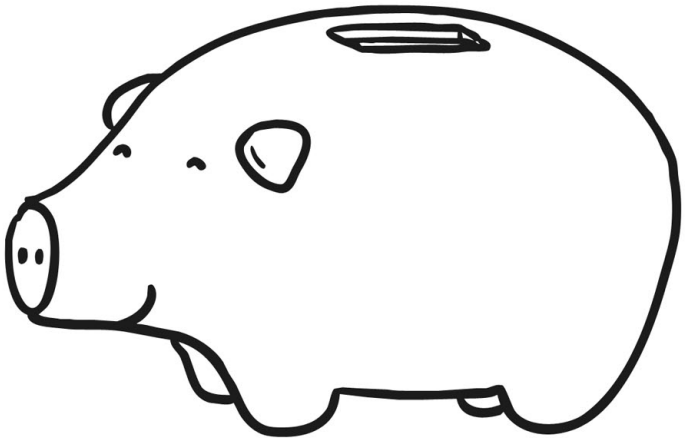

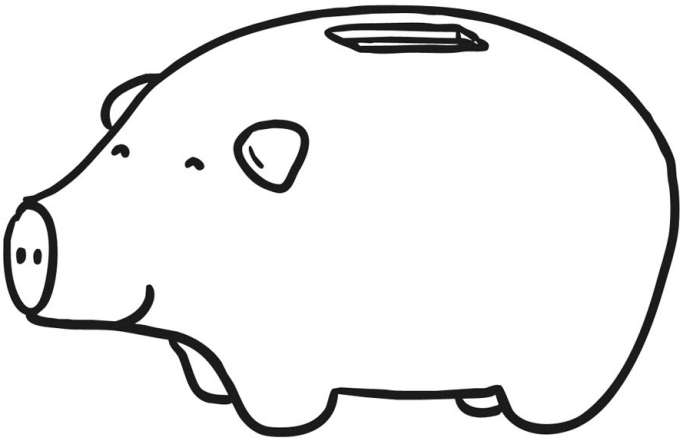

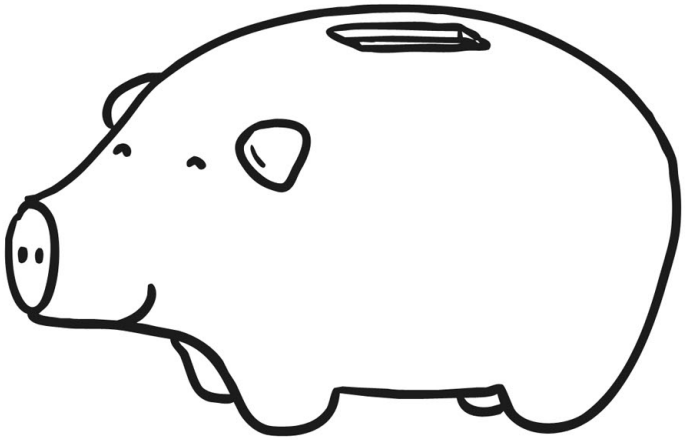

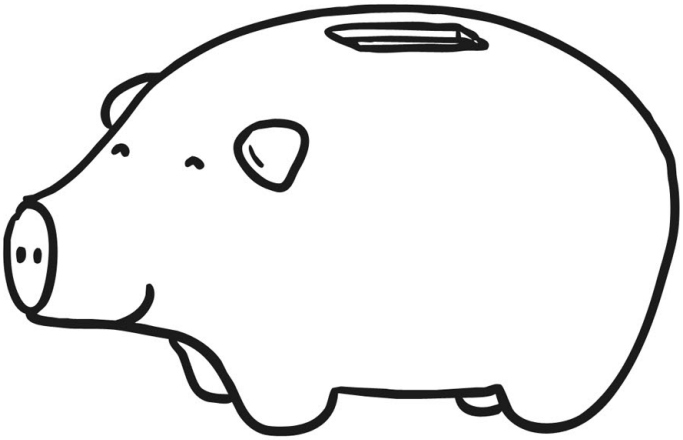

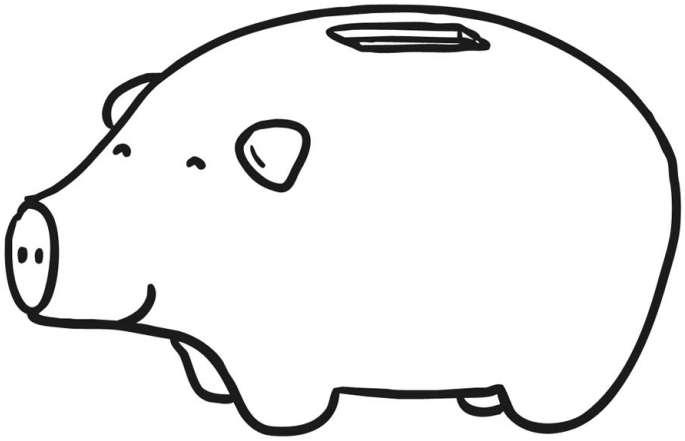

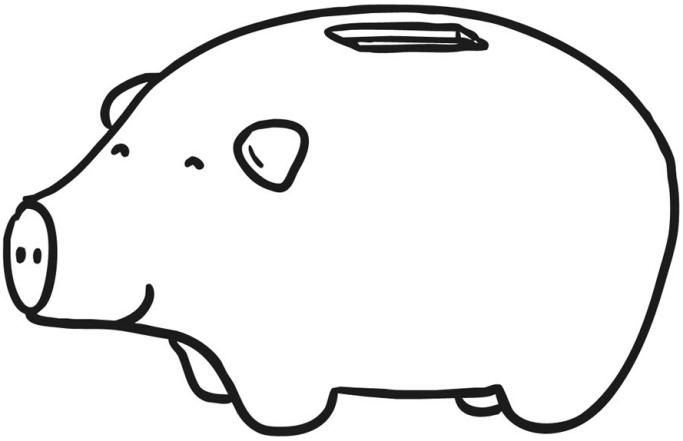


Copyright © Twinkl Ltd

Date_____ Name_____

# Using the cut out coins, how many ways can you make 50p?

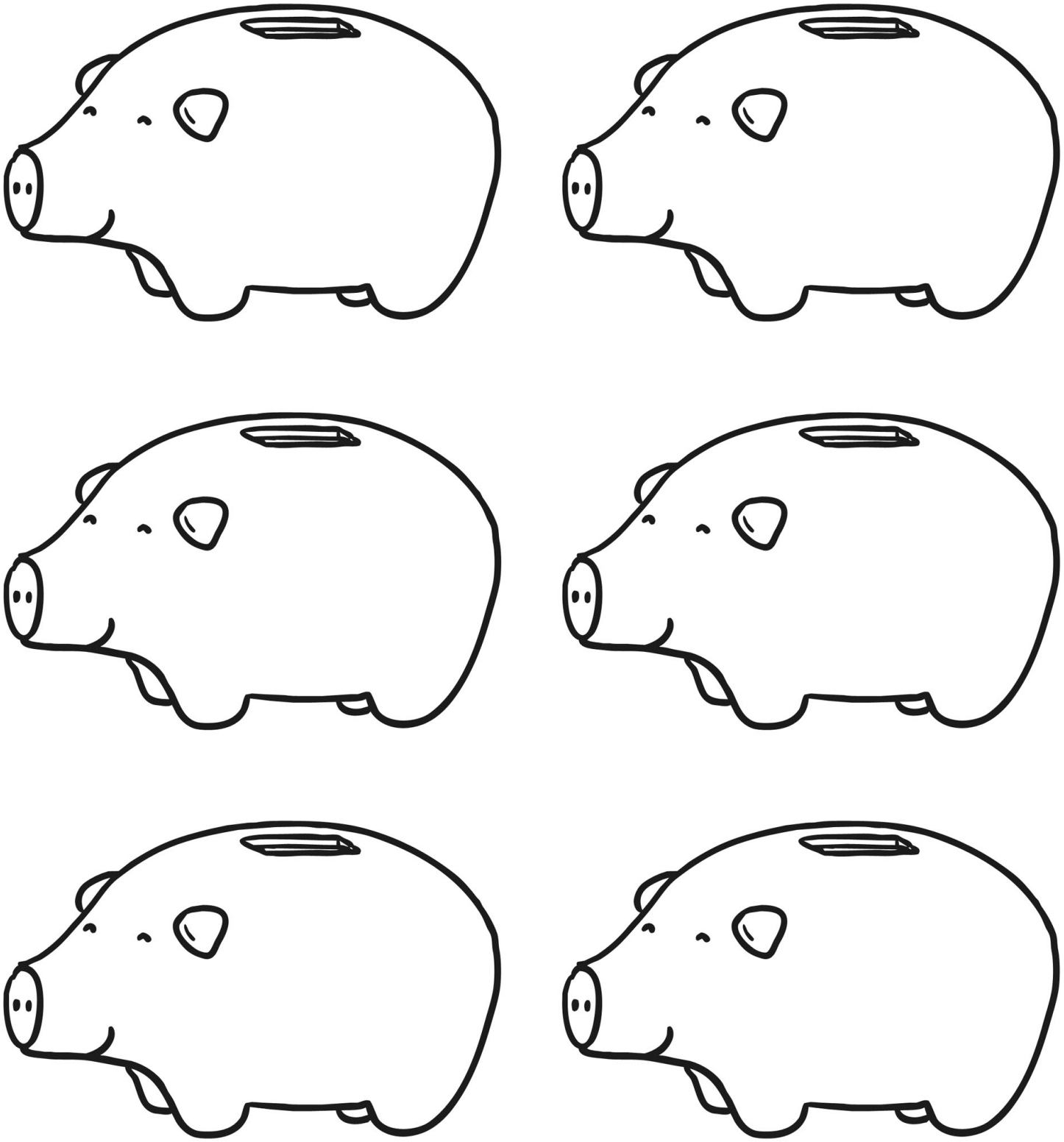


Copyright © Twinkl Ltd

Date_____ Name_____

# Using the cut out coins, how many ways can you make £1?

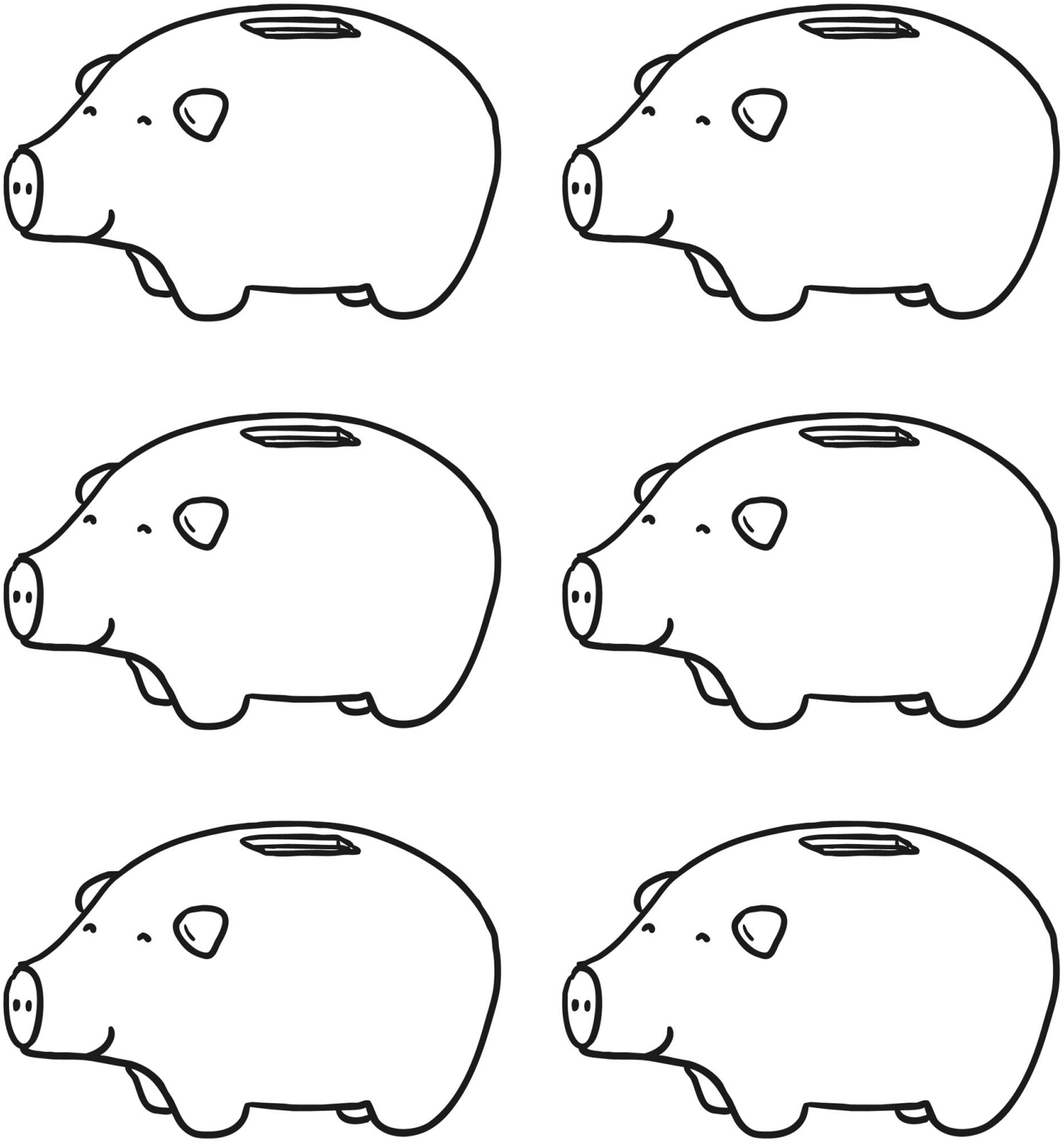


Copyright © Twinkl Ltd

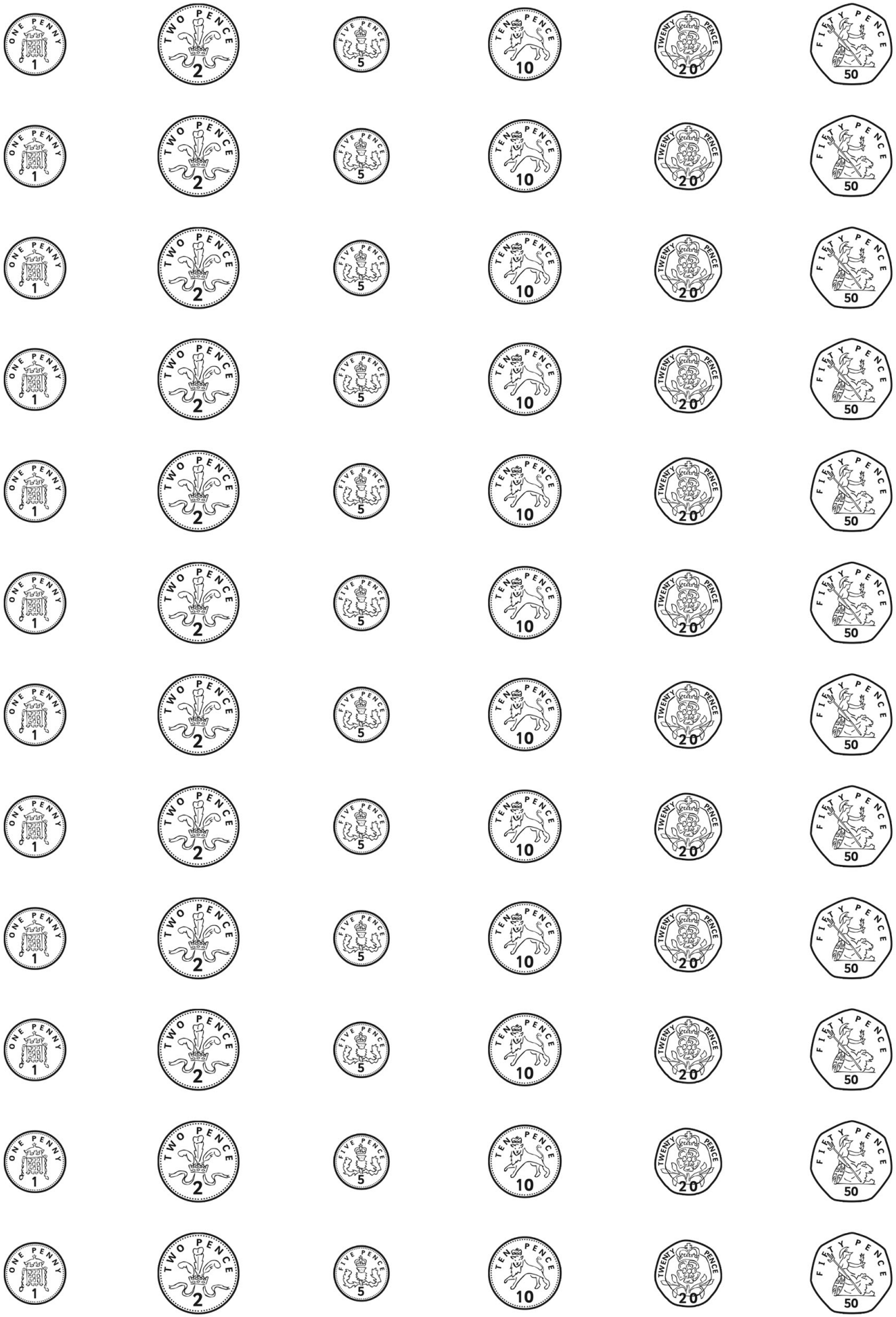


www.twinkl.co.uk Copyright © Twinkl Ltd

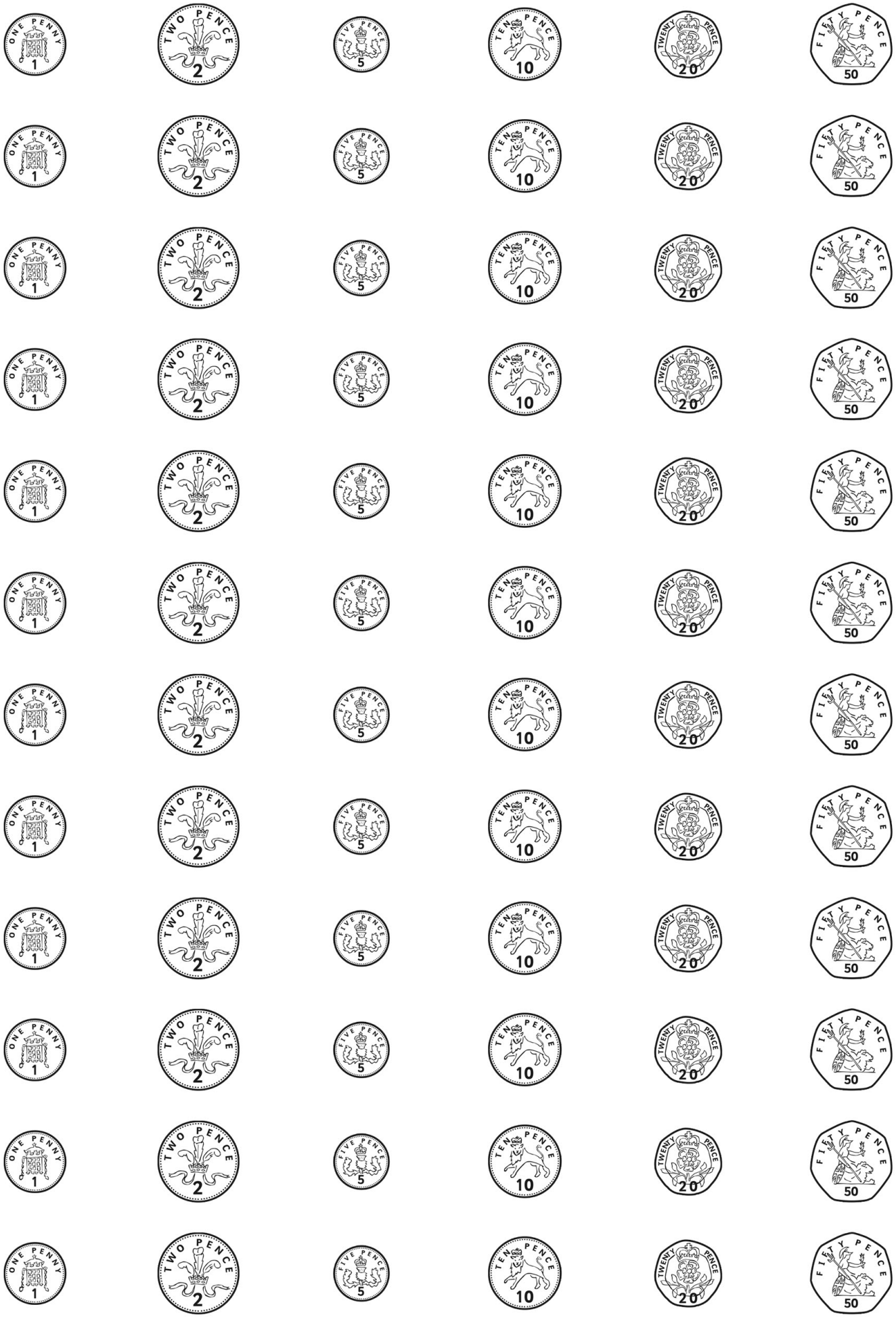


www.twinkl.co.uk Copyright © Twinkl Ltd