Hundredths

Write the fraction of the coloured part of each square.

1. $\frac{35}{100}$

1 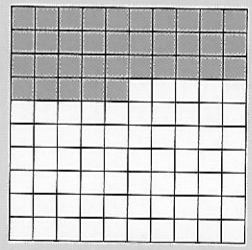

2 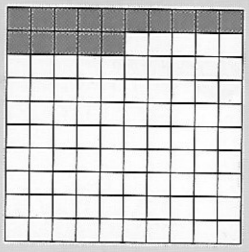

3 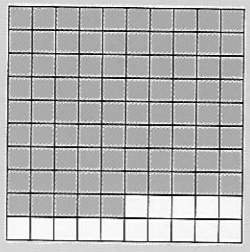

4 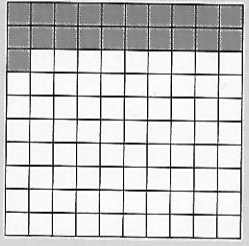

5 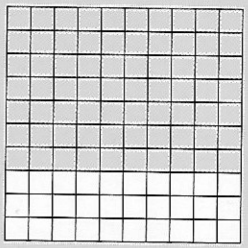

6 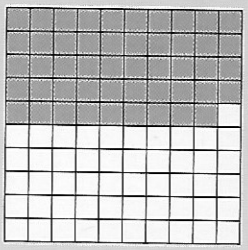

7 Which picture shows 75 hundredths?

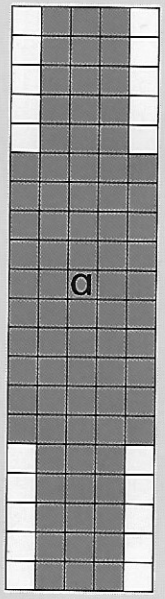

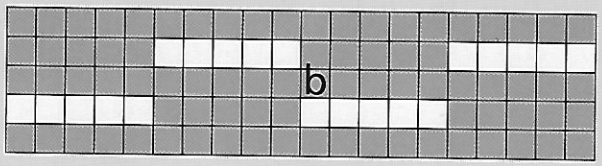

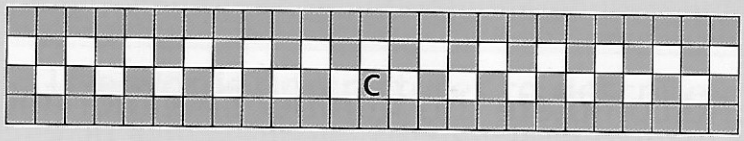

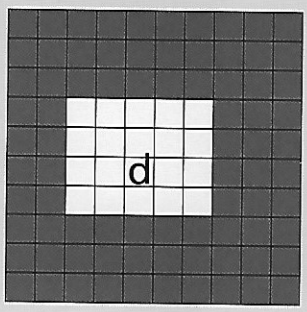

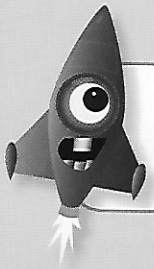

Use squared paper to draw some more shapes that show 75 hundredths.

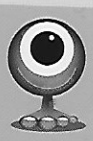

I can identify hundredths of a shape