Labelling Tenths

Tenths are created when a shape or a number is divided into ten equal sections. How many tenths are shaded in each of the following shapes?

1.

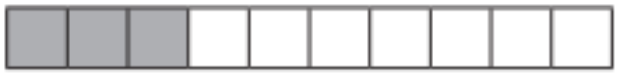

Answer:

6.

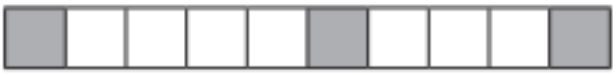

Answer:

2.

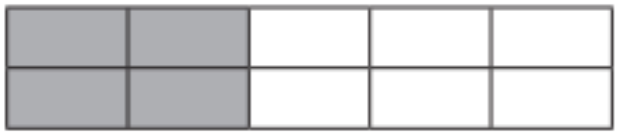

Answer:

7.

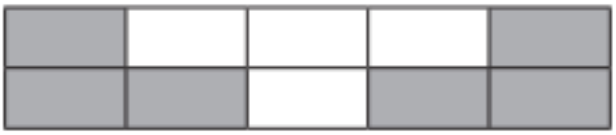

Answer:

3.

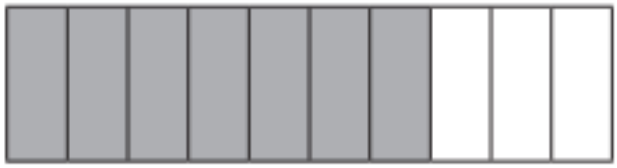

Answer:

8.

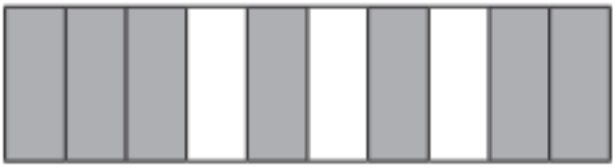

Answer:

4.

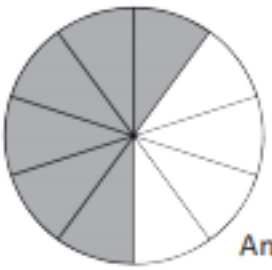

Answer:

9.

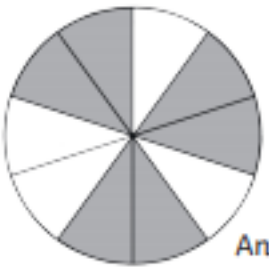

Answer:

5.

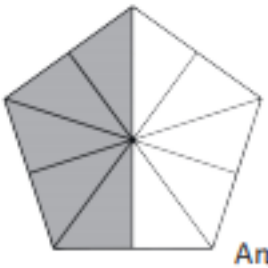

Answer:

10.

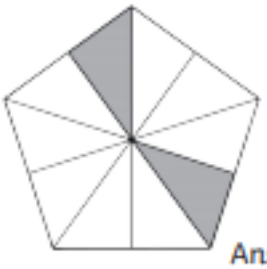

Answer: